1. The number of values of x satisfying $x+\frac{100}{x}>50$, where x is a natural number less than or equal to 100 is

(a) 51

(b) 53

(c) 55

(d) 57

2. What is the sum of digits of the least multiple of 13, which when divided by 6, 8 and 12 leaves 5, 7 and 11 respectively as the remainders ?

(a) 5

(b) 6

(c) 7

(d) 8

3. A milkman claims to sell milk at its cost price only. Still he is making a profit of 20% since he has mixed some amount of water in the milk. What is the percentage of milk in the mixture ?

(a) $\frac{200}{3}\%$

(b) 75%

(c) 80%

(d) $\frac{250}{3}\%$

4. What is $\sqrt{4+\sqrt{4-\sqrt{4+\sqrt{4-\ldots\ldots\ldots\ldots}}}}$ equal to ?

(a) 3

(b) $\frac{\sqrt{13}-1}{2}$

(c) $\frac{\sqrt{13}+1}{2}$

(d) 0

5. The largest natural number which divides every natural number of the form $(n^3-n)(n-2)$, where n is a natural number greater than 2 is

(a) 6

(b) 12

(c) 24

(d) 48

6. The average of m numbers is n^4 and the average of n numbers is m^4. The average of $(m+n)$ numbers is

(a) mn

(b) m^2+n^2

(c) $mn(m^2+n^2)$

(d) $mn(m^2+n^2-mn)$

7. The digit in the units place of the resulting number of the expression $(234)^{100}+(234)^{101}$ is

(a) 6

(b) 4

(c) 2

(d) 0

SSBCrackEXAMS
Let's Crack Defence Exams

8. If $x = \sqrt{3} + \sqrt{2}$, then the value of $x^3 + x + \frac{1}{x} + \frac{1}{x^3}$ is

(a) $10\sqrt{3}$

(b) $20\sqrt{3}$

(c) $10\sqrt{2}$

(d) $20\sqrt{2}$

9. The value of $\frac{1}{1\times4} + \frac{1}{4\times7} + \frac{1}{7\times10} + ... + \frac{1}{16\times19}$ is

(a) $\frac{5}{19}$

(b) $\frac{6}{19}$

(c) $\frac{8}{19}$

(d) $\frac{9}{19}$

10. Two trains are moving in the same direction at 1·5 km/minute and 60 km/hour respectively. A man in the faster train observes that it takes 27 seconds to cross the slower train. The length of the slower train is

(a) 225 m

(b) 230 m

(c) 240 m

(d) 250 m

11. A tin of oil was $\frac{4}{5}$ full. When 6 bottles of oil were taken out from this tin and 4 bottles of oil were poured into it, it was $\frac{3}{4}$ full. Oil of how many bottles can the tin contain ? (All bottles are of equal volume)

(a) 35

(b) 40

(c) 45

(d) 50

12. A number when divided by 7 leaves a remainder 3 and the resulting quotient when divided by 11 leaves a remainder 6. If the same number when divided by 11 leaves a remainder m and the resulting quotient when divided by 7 leaves a remainder n. What are the values of m and n respectively ?

(a) 1 and 4

(b) 4 and 1

(c) 3 and 6

(d) 6 and 3

SSBCrackEXAMS
Let's Crack Defence Exams

13. Consider the following in respect of the equation $y = \frac{\sqrt{(x-1)^2}}{x-1}$

1. $y = 1$ if $x > 1$
2. $y = -1$ if $x < 1$
3. y exists for all values of x

Which of the above statements is/are correct ?

(a) 1 only
(b) 2 only
(c) 1 and 2 only
(d) 1, 2 and 3

14. If $(x+1)$ is the HCF of $Ax^2 + Bx + C$ and $Bx^2 + Ax + C$ where $A \neq B$, then the value of C is

(a) A
(b) B
(c) $A - B$
(d) 0

15. The seven digit number $876p37q$ is divisible by 225. The values of p and q can be respectively

(a) 9, 0
(b) 0, 0
(c) 0, 5
(d) 9, 5

16. If a, b and c satisfy the equation $x^3 - 3x^2 + 2x + 1 = 0$ then what is the value of $\frac{1}{a} + \frac{1}{b} + \frac{1}{c}$?

(a) $-\frac{1}{2}$
(b) 2
(c) -2
(d) $\frac{1}{2}$

17. A and B are two taps which can fill a tank individually in 10 minutes and 20 minutes respectively. However, there is a leakage at the bottom, which can empty a filled tank in 40 minutes. If the tank is empty initially, how much time will both the taps take to fill the tank with leakage ?

(a) 2 minutes
(b) 4 minutes
(c) 5 minutes
(d) 8 minutes

18. Which one of the following is correct ?

(a) $\sqrt{2} < \sqrt[4]{6} < \sqrt[3]{4}$
(b) $\sqrt{2} > \sqrt[4]{6} > \sqrt[3]{4}$
(c) $\sqrt[4]{6} < \sqrt{2} < \sqrt[3]{4}$
(d) $\sqrt[4]{6} > \sqrt{2} > \sqrt[3]{4}$

SSBCrackEXAMS
Let's Crack Defence Exams

19. The value of a single discount on some amount which is equivalent to a series of discounts of 10%, 20% and 40% on the same amount, is equal to

(a) 43·2%

(b) 50%

(c) 56·8%

(d) 70%

20. If $k = x - y + 2z$ where $-2 \leq x \leq 1$, $-1 \leq y \leq 2$ and $3 \leq z \leq 6$, then which one of the following is correct ?

(a) $0 \leq k \leq 9$

(b) $5 \leq k \leq 11$

(c) $2 \leq k \leq 14$

(d) $2 \leq k \leq 11$

21. The number of pairs (x, y) where x, y are integers satisfying the equation $21x + 48y = 5$ is

(a) Zero

(b) One

(c) Two

(d) Infinity

22. Let x and y be positive integers such that x is prime and y is composite. Which of the following statements are correct ?

1. $(y - x)$ can be an even integer.
2. xy can be an even integer.
3. $0{\cdot}5(x + y)$ can be an even integer.

Select the correct answer using the code given below :

(a) 1 and 2 only

(b) 2 and 3 only

(c) 1 and 3 only

(d) 1, 2 and 3

23. Let x and y be positive integers such that $x > y$. The expressions $3x + 2y$ and $2x + 3y$ when divided by 5 leave remainders 2 and 3 respectively. What is the remainder when $(x - y)$ is divided by 5 ?

(a) 4

(b) 2

(c) 1

(d) 0

24. In a race A, B and C take part. A beats B by 30 m, B beats C by 20 m and A beats C by 48 m. Which of the following is/are correct ?

1. The length of the race is 300 m.
2. The speeds of A, B and C are in the ratio 50 : 45 : 42.

Select the correct answer using the code given below :

(a) 1 only

(b) 2 only

(c) Both 1 and 2

(d) Neither 1 nor 2

SSBCrackEXAMS
Let's Crack Defence Exams

25. If the roots of the quadratic equation $x^2 - 4x - \log_{10}N = 0$ are all real, then the minimum value of N is

(a) $\frac{1}{100}$

(b) $\frac{1}{1000}$

(c) $\frac{1}{10000}$

(d) 10000

26. A motor boat, whose speed is 15 km/hour in still water goes 30 km downstream and comes back in a total of 4 hour and 30 minutes. The speed of the stream is

(a) 4 km/hour

(b) 5 km/hour

(c) 6 km/hour

(d) 10 km/hour

27. If 4 men working 4 hours per day for 4 days complete 4 units of work, then how many units of work will be completed by 2 men working for 2 hours per day in 2 days ?

(a) 2

(b) 1

(c) $\frac{1}{2}$

(d) $\frac{1}{8}$

28. By increasing the speed of his car by 15 km/hour, a person covers 300 km distance by taking an hour less than before. The original speed of the car was

(a) 45 km/hour

(b) 50 km/hour

(c) 60 km/hour

(d) 75 km/hour

29. If m persons can paint a house in d days, how many days will it take for $(m+2)$ persons to paint the same house ?

(a) $md + 2$

(b) $md - 2$

(c) $\frac{m+2}{md}$

(d) $\frac{md}{m+2}$

30. If $a : b = 3 : 5$ and $b : c = 7 : 8$, then $2a : 3b : 7c$ is equal to

(a) 42 : 105 : 320

(b) 15 : 21 : 35

(c) 6 : 15 : 40

(d) 30 : 21 : 350

SSBCrackEXAMS
Let's Crack Defence Exams

31. Two trains, one is of 121 m in length at the speed of 40 km/hour and the other is of 99 m in length at the speed of 32 km/hour are running in opposite directions. In how much time will they be completely clear from each other from the moment they meet ?

(a) 10 s

(b) 11 s

(c) 16 s

(d) 21 s

32. Three athletes run a 4 km race. Their speeds are in the ratio 16 : 15 : 11. When the winner wins the race, then the distance between the athlete in the second position to the athlete in the third position is

(a) 1000 m

(b) 800 m

(c) 750 m

(d) 600 m

33. The sum of first 47 terms of the series $\frac{1}{4}+\frac{1}{5}-\frac{1}{6}-\frac{1}{4}-\frac{1}{5}+\frac{1}{6}+\frac{1}{4}+\frac{1}{5}-\frac{1}{6}$ ..... is

(a) 0

(b) $-\frac{1}{6}$

(c) $\frac{1}{6}$

(d) $\frac{9}{20}$

34. Which one of the following is correct ?

(a) $(x+2)$ is a factor of $x^4-6x^3+12x^2-24x+32$

(b) $(x+2)$ is a factor of $x^4+6x^3-12x^2+24x-32$

(c) $(x-2)$ is a factor of $x^4-6x^3+12x^2-24x+32$

(d) $(x-2)$ is a factor of $x^4+6x^3-12x^2+24x-32$

35. 20% of a number when added to 20 becomes the number itself, then the number is

(a) 20

(b) 25

(c) 50

(d) 80

36. Consider the following statements :

1. $\frac{1+\tan^2\theta}{1+\cot^2\theta}=\left(\frac{1-\tan\theta}{1-\cot\theta}\right)^2$ is true for all $0<\theta<\frac{\pi}{2}$, $\theta\neq\frac{\pi}{4}$.

2. $\cot\theta=\frac{1}{\tan\theta}$ is true for $\theta=45°$ only.

Which of the above statements is/are correct ?

(a) 1 only

(b) 2 only

(c) Both 1 and 2

(d) Neither 1 nor 2

SSBCrackEXAMS
Let's Crack Defence Exams

37. If $x = a\cos\theta$ and $y = b\cot\theta$, then $(ax^{-1} - by^{-1})(ax^{-1} + by^{-1})$ is equal to

(a) 0

(b) 1

(c) $\tan^2\theta$

(d) $\sin^2\theta$

38. $\dfrac{\cos\theta}{1-\sin\theta}$ is equal to $\left(\text{where } \theta \neq \dfrac{\pi}{2}\right)$

(a) $\dfrac{\tan\theta - 1}{\tan\theta + 1}$

(b) $\dfrac{1+\sin\theta}{\cos\theta}$

(c) $\dfrac{\tan\theta + 1}{\tan\theta - 1}$

(d) $\dfrac{1+\cos\theta}{\sin\theta}$

39. If

$$\tan(x+40)^\circ\tan(x+20)^\circ\tan(3x)^\circ\tan(70-x)^\circ\tan(50-x)^\circ = 1,$$

then the value of x is equal to

(a) 30

(b) 20

(c) 15

(d) 10

40. If θ is an acute angle and $\sin\theta\cos\theta = 2\cos^3\theta - 1{\cdot}5\cos\theta$, then what is $\sin\theta$ equal to ?

(a) $\dfrac{\sqrt{5}-1}{4}$

(b) $\dfrac{1-\sqrt{5}}{4}$

(c) $\dfrac{\sqrt{5}+1}{4}$

(d) $-\dfrac{\sqrt{5}+1}{4}$

41. Consider the following statements :

1. $\sin 66^\circ$ is less than $\cos 66^\circ$.
2. $\sin 26^\circ$ is less than $\cos 26^\circ$.

Which of the above statements is/are correct ?

(a) 1 only

(b) 2 only

(c) Both 1 and 2

(d) Neither 1 nor 2

42. If a and b are positive, then the relation $\sin\theta = \dfrac{2a+3b}{3b}$ is

(a) not possible

(b) possible only if $a = b$

(c) possible if $a > b$

(d) possible if $a < b$

SSBCrackEXAMS
Let's Crack Defence Exams

43. An aeroplane flying at a height of 3000 m passes vertically above another aeroplane at an instant when the angles of elevation of the two planes from some point on the ground are 60° and 45° respectively. Then the vertical distance between the two planes is

(a) $1000(\sqrt{3}-1)$ m

(b) $1000\sqrt{3}$ m

(c) $1000(3-\sqrt{3})$ m

(d) $3000\sqrt{3}$ m

44. A pole is standing erect on the ground which is horizontal. The tip of the pole is tied tight with a rope of length $\sqrt{12}$ m to a point on the ground. If the rope is making 30° with the horizontal, then the height of the pole is

(a) $2\sqrt{3}$ m

(b) $3\sqrt{2}$ m

(c) 3 m

(d) $\sqrt{3}$ m

45. If $\tan\theta + \sec\theta = 2$, then $\tan\theta$ is equal to

(a) $\frac{3}{4}$

(b) $\frac{5}{4}$

(c) $\frac{3}{2}$

(d) $\frac{5}{2}$

46. A's salary was increased by 40% and then decreased by 20%. On the whole A's salary is increased by

(a) 60%

(b) 40%

(c) 20%

(d) 12%

47. A number consists of two digits, whose sum is 7. If the digits are reversed, the number is increased by 27. The product of digits of the number is

(a) 6

(b) 8

(c) 10

(d) 12

48. In a race of 100 m, A beats B by 4 m and A beats C by 2 m. By how many metres (approximately) would C beat B in another 100 m race assuming C and B run with their respective speeds as in the earlier race ?

(a) 2

(b) 2·04

(c) 2·08

(d) 3·2

SSBCrackEXAMS
Let's Crack Defence Exams

49. In an election 10% of the voters on the voter list did not cast their vote and 60 voters cast their ballot papers blank. There were only two candidates. The winner was supported by 47% of total voters in the voter list and he got 308 votes more than his rival. The number of voters on the voter list is

(a) 3600

(b) 6200

(c) 6028

(d) 6400

50. Consider all positive two digit numbers each of which when divided by 7 leaves a remainder 3. What is their sum ?

(a) 661

(b) 666

(c) 676

(d) 777

51. A pipe with square cross-section is supplying water to a cistern which was initially empty. The area of cross-section is 4 cm^2 and the nozzle velocity of water is 40 m/s. The dimensions of the cistern are 10 m × 8 m × 6 m. Then the cistern will be full in

(a) 9·5 hours

(b) 9 hours

(c) 8 hours 20 minutes

(d) 8 hours

52. A hollow cylindrical drum has internal diameter of 30 cm and a height of 1 m. What is the maximum number of cylindrical boxes of diameter 10 cm and height 10 cm each that can be packed in the drum ?

(a) 60

(b) 70

(c) 80

(d) 90

53. The speeds of three buses are in the ratio 2 : 3 : 4. The time taken by these buses to travel the same distance will be in the ratio

(a) 2 : 3 : 4

(b) 4 : 3 : 2

(c) 4 : 3 : 6

(d) 6 : 4 : 3

54. A square and an equilateral triangle have equal perimeter. If the diagonal of the square is $12\sqrt{2}$ cm, then the area of the triangle is

(a) $24\sqrt{2}$ cm^2

(b) $24\sqrt{3}$ cm^2

(c) $48\sqrt{3}$ cm^2

(d) $64\sqrt{3}$ cm^2

SSBCrackEXAMS
Let's Crack Defence Exams

55. A boy is cycling such that the wheels of the cycle are making 140 revolutions per minute. If the radius of the wheel is 30 cm, the speed of the cycle is

(a) 15·5 km/hour

(b) 15·84 km/hour

(c) 16 km/hour

(d) 16·36 km/hour

56. There are 437 fruit plants in an orchard planted in rows. The distance between any two adjacent rows is 2 m and the distance between any two adjacent plants is 2 m. Each row has the same number of plants. There is 1 m clearance on all sides of the orchard. What is the cost of fencing the area at the rate of Rs. 100 per metre ?

(a) Rs. 15,600

(b) Rs. 16,800

(c) Rs. 18,200

(d) More information is required

57. $ABCD$ is a parallelogram with AB and AD as adjacent sides. If $\angle A = 60°$ and $AB = 2AD$, then the diagonal BD will be equal to

(a) $\sqrt{2}AD$

(b) $\sqrt{3}AD$

(c) $2AD$

(d) $3AD$

58. The point O is equidistant from the three sides of a triangle ABC. Consider the following statements :

1. $\angle OAC + \angle OCB + \angle OBA = 90°$
2. $\angle BOC = 2\angle BAC$
3. The perpendiculars drawn from any point on OA to AB and AC are always equal

Which of the above statements are correct ?

(a) 1 and 2 only

(b) 2 and 3 only

(c) 1 and 3 only

(d) 1, 2 and 3

59. Consider the following statements :

1. If the height of a cylinder is doubled, the area of the curved surface is doubled.
2. If the radius of a hemispherical solid is doubled, its total surface area becomes fourfold.

Which of the above statements is/are correct ?

(a) 1 only

(b) 2 only

(c) Both 1 and 2

(d) Neither 1 nor 2

SSBCrackEXAMS
Let's Crack Defence Exams

55BCrackEXAMS
Let's Crack Defence Exams

60. A large water tank has the shape of a cube. If 128 m^3 of water is pumped out, the water level goes down by 2 m. Then the maximum capacity of the tank is

(a) 512 m^3

(b) 480 m^3

(c) 324 m^3

(d) 256 m^3

61. The circumference of a circle is 100 cm. The side of the square inscribed in the circle is

(a) $50\sqrt{2}$ cm

(b) $\frac{100}{\pi}$ cm

(c) $\frac{50\sqrt{2}}{\pi}$ cm

(d) $\frac{100\sqrt{2}}{\pi}$ cm

62. From the solid gold in the form of a cube of side length 1 cm, spherical solid balls each having the surface area $\pi^{1/3}$ cm^2 are to be made. Assuming that there is no loss of the material in the process of making the balls, the maximum number of balls made will be

(a) 3

(b) 4

(c) 6

(d) 9

63. Water is filled in a container in such a manner that its volume doubles every 5 minutes. If it takes 30 minutes for the container to be full, in how much time will it be one-fourth full ?

(a) 7·5 minutes

(b) 15 minutes

(c) 20 minutes

(d) 17·5 minutes

64. 30 metallic cylinders of same size are melted and cast in the form of cones having the same radius and height as those of the cylinders.

Consider the following statements :

Statement I : A maximum of 90 cones will be obtained.

Statement II : The curved surface of the cylinder can be flattened in the shape of a rectangle but the curved surface of the cone when flattened has the shape of triangle.

Which one of the following is correct in respect of the above ?

(a) Both Statement I and Statement II are correct and Statement II is the correct explanation of Statement I

(b) Both Statement I and Statement II are correct and Statement II is ***not*** the correct explanation of Statement I

(c) Statement I is correct but Statement II is ***not*** correct

(d) Statement I is ***not*** correct but Statement II is correct

65. An equilateral triangle BOC is drawn inside a square $ABCD$. If angle $AOD = 2\theta$, what is $\tan\theta$ equal to ?

(a) $2-\sqrt{3}$

(b) $1+\sqrt{2}$

(c) $4-\sqrt{3}$

(d) $2+\sqrt{3}$

66. The diameter of a wheel that makes 452 revolutions to move 2 km and 26 decametre is equal to

(a) $1\frac{9}{22}$ m

(b) $1\frac{13}{22}$ m

(c) $2\frac{5}{11}$ m

(d) $2\frac{7}{11}$ m

67. If X is any point within a square $ABCD$ and on AX a square $AXYZ$ is described, which of the following is/are correct ?

1. $BX = DZ$ or $BZ = DX$
2. $\angle ABX = \angle ADZ$ or $\angle ADX = \angle ABZ$

Select the correct answer using the code given below :

(a) 1 only

(b) 2 only

(c) Both 1 and 2

(d) Neither 1 nor 2

68. The two adjacent sides of a cyclic quadrilateral are 2 cm and 5 cm and the angle between them is 60°. If the third side is 3 cm, then the fourth side is of length

(a) 2 cm

(b) 3 cm

(c) 4 cm

(d) 5 cm

69. Let A denote the set of quadrilaterals having two diagonals equal and bisecting each other. Let B denote the set of quadrilaterals having diagonals bisecting each other at 90°. Then $A \cap B$ denotes

(a) the set of parallelograms

(b) the set of rhombuses

(c) the set of squares

(d) the set of rectangles

70. A square is inscribed in a right triangle with legs x and y and has common right angle with the triangle. The perimeter of the square is given by

(a) $\dfrac{2xy}{x+y}$

(b) $\dfrac{4xy}{x+y}$

(c) $\dfrac{2xy}{\sqrt{x^2+y^2}}$

(d) $\dfrac{4xy}{\sqrt{x^2+y^2}}$

SSBCrackEXAMS
Let's Crack Defence Exams

71. From a rectangular sheet of sides 18 cm and 14 cm, a semicircular portion with smaller side as diameter is taken out. Then the area of the remaining sheet will be

(a) 98 cm^2

(b) 100 cm^2

(c) 108 cm^2

(d) 175 cm^2

72. $ABCD$ is a square. If the sides AB and CD are increased by 30%, sides BC and AD are increased by 20%, then the area of the resulting rectangle exceeds the area of the square by

(a) 50%

(b) 52%

(c) 54%

(d) 56%

73. A water tank, open at the top, is hemispherical at the bottom and cylindrical above it. The radius is 12 m and the capacity is 3312π m^3. The ratio of the surface areas of the spherical and cylindrical portions is

(a) 3 : 5

(b) 4 : 5

(c) 1 : 1

(d) 6 : 5

74. The areas of three mutually perpendicular faces of a cuboid are x, y, z. If V is the volume, then xyz is equal to

(a) V

(b) V^2

(c) $2V$

(d) $2V^2$

75. Let V be the volume of an inverted cone with vertex at origin and the axis of the cone is along positive y-axis. The cone is filled with water up to half of its height. The volume of water is

(a) $\frac{V}{8}$

(b) $\frac{V}{6}$

(c) $\frac{V}{3}$

(d) $\frac{V}{2}$

76. Three rectangles R_1, R_2 and R_3 have the same area. Their lengths x_1, x_2 and x_3 respectively are such that $x_1 < x_2 < x_3$. If V_1, V_2 and V_3 are the volumes of the cylinders formed from the rectangles R_1, R_2 and R_3 respectively by joining the parallel sides along the breadth, then which one of the following is correct ?

(a) $V_3 < V_2 < V_1$

(b) $V_1 < V_3 < V_2$

(c) $V_1 < V_2 < V_3$

(d) $V_3 < V_1 < V_2$

SSBCrackEXAMS
Let's Crack Defence Exams

77. If the surface area of a cube is 13254 cm^2, then the length of its diagonal is

(a) $44\sqrt{2}$ cm

(b) $44\sqrt{3}$ cm

(c) $47\sqrt{2}$ cm

(d) $47\sqrt{3}$ cm

78. The area of a trapezium is 336 cm^2. If its parallel sides are in the ratio 5 : 7 and the perpendicular distance between them is 14 cm, then the smaller of the parallel sides is

(a) 20 cm

(b) 22 cm

(c) 24 cm

(d) 26 cm

79. How many spherical bullets each of 4 cm in diameter can be made out of a cube of lead whose edge is 44 cm ?

(a) 2541

(b) 2551

(c) 2561

(d) 2571

80. A river 2·5 m deep and 45 m wide is flowing at the speed of 3·6 km/hour. The amount of water that runs into the sea per minute is

(a) 6650 m^3

(b) 6750 m^3

(c) 6850 m^3

(d) 6950 m^3

81.

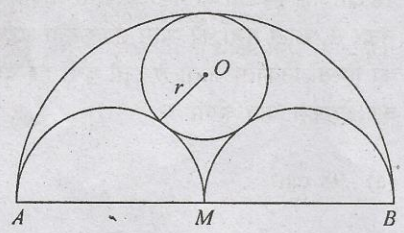

AB is a line segment of length $2a$, with M as mid-point. Semicircles are drawn on one side with AM, MB and AB as diameter as shown in the above figure. A circle with centre O and radius r is drawn such that this circle touches all the three semicircles. The value of r is

(a) $\frac{2a}{3}$

(b) $\frac{a}{2}$

(c) $\frac{a}{3}$

(d) $\frac{a}{4}$

82.

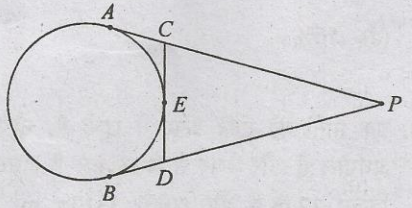

From an external point P tangents PA and PB are drawn to the circle as shown in the above figure. CD is the tangent to the circle at E. If $AP = 16$ cm, then the perimeter of the triangle PCD is equal to

(a) 24 cm

(b) 28 cm

(c) 30 cm

(d) 32 cm

SSBCrackEXAMS
Let's Crack Defence Exams

83.

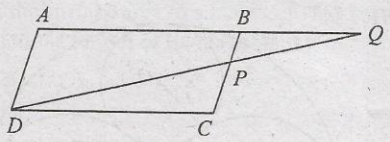

In the above figure, $ABCD$ is a parallelogram. P is a point on BC such that $PB : PC = 1 : 2$. DP and AB when both produced meet at Q. If area of triangle BPQ is 20 square unit, the area of triangle DCP is

(a) 20 square unit

(b) 30 square unit

(c) 40 square unit

(d) None of the above

84. Chord CD intersects the diameter AB of a circle at right angle at a point P in the ratio 1 : 2. If diameter of circle is d, then CD is equal to

(a) $\frac{\sqrt{2}d}{3}$

(b) $\frac{2d}{3}$

(c) $\frac{2\sqrt{2}d}{3}$

(d) $\frac{2\sqrt{3}d}{3}$

85. A circle of radius r is inscribed in a regular polygon with n sides (the circle touches all sides of the polygon). If the perimeter of the polygon is p, then the area of the polygon is

(a) $(p+n)r$

(b) $(2p-n)r$

(c) $\frac{pr}{2}$

(d) None of the above

86. The LCM of two numbers is 12 times their HCF. The sum of HCF and LCM is 403. If one of the numbers is 93, then the other number is

(a) 124

(b) 128

(c) 134

(d) 138

87. The value of $(0\cdot\overline{63}+0\cdot\overline{37})$ is

(a) 1

(b) $\frac{100}{91}$

(c) $\frac{100}{99}$

(d) $\frac{1000}{999}$

SSBCrackEXAMS
Let's Crack Defence Exams

88. A sum of Rs. 10,000 is deposited for 1 year at the rate of interest 10% compounded half yearly. What will be the interest at the end of one year ?

(a) Rs. 1000

(b) Rs. 1025

(c) Rs. 1050

(d) Rs. 1100

89. In a mixture of milk and water of volume 30 litre, the ratio of milk and water is 7 : 3. The quantity of water to be added to the mixture to make the ratio of milk and water 1 : 2 is

(a) 30

(b) 32

(c) 33

(d) 35

90. The difference of maximum values of the expressions $(6+5x-x^2)$ and $(y-6-y^2)$ for any real values of x and y is

(a) 16

(b) 17

(c) 18

(d) 19

91. A clock is started at noon. By 10 minutes past 5, through what angle, the hour hand moves ?

(a) 160°

(b) 145°

(c) 150°

(d) 155°

92. The minimum value of $\cos^2 x + \cos^2 y - \cos^2 z$ is

(a) –1

(b) 0

(c) 1

(d) 2

93. The value of

$$32\cot^2\left(\frac{\pi}{4}\right) - 8\sec^2\left(\frac{\pi}{3}\right) + 8\cos^3\left(\frac{\pi}{6}\right)$$

is equal to

(a) $\sqrt{3}$

(b) $2\sqrt{3}$

(c) 3

(d) $3\sqrt{3}$

94. If $x = \frac{91}{216}$, then the value of $3 - \frac{1}{(1-x)^{1/3}}$ is

(a) $\frac{9}{5}$

(b) $\frac{5}{9}$

(c) $\frac{4}{9}$

(d) $\frac{4}{5}$

SSBCrackEXAMS
Let's Crack Defence Exams

95. How many right angled triangles can be formed by joining the vertices of a cuboid ?

(a) 24

(b) 28

(c) 32

(d) None of the above

96. The average weight of students in a class is 43 kg. Four new students are admitted to the class whose weights are 42 kg, 36·5 kg, 39 kg and 42·5 kg respectively. Now the average weight of the students of the class is 42·5 kg. The number of students in the beginning was

(a) 10

(b) 15

(c) 20

(d) 25

97. Four years ago, the average age of A and B was 18 years. Now the average age of A, B and C is 24 years. After 8 years, the age of C will be

(a) 32 years

(b) 28 years

(c) 36 years

(d) 40 years

98. If a variable takes discrete values $a+4$, $a-3{\cdot}5$, $a-2{\cdot}5$, $a-3$, $a-2$, $a+0{\cdot}5$, $a+5$ and $a-0{\cdot}5$ where $a>0$, then the median of the data set is

(a) $a-2{\cdot}5$

(b) $a-1{\cdot}25$

(c) $a-1{\cdot}5$

(d) $a-0{\cdot}75$

99. If each of n numbers $x_i = i$ $(i = 1, 2, 3, ...n)$ is replaced by $(i+1)x_i$, then the new mean is

(a) $\frac{n+3}{2}$

(b) $\frac{n(n+1)}{2}$

(c) $\frac{(n+1)(n+2)}{3n}$

(d) $\frac{(n+1)(n+2)}{3}$

100. The weighted arithmetic mean of first 10 natural numbers whose weights are equal to the corresponding numbers is equal to

(a) 7

(b) 14

(c) 35

(d) 38·5

SSBCrackEXAMS
Let's Crack Defence Exams