Climatology MCQ’s

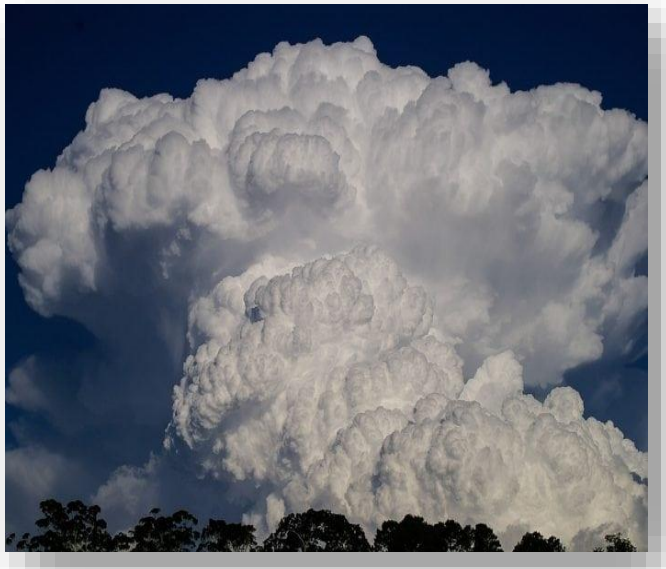

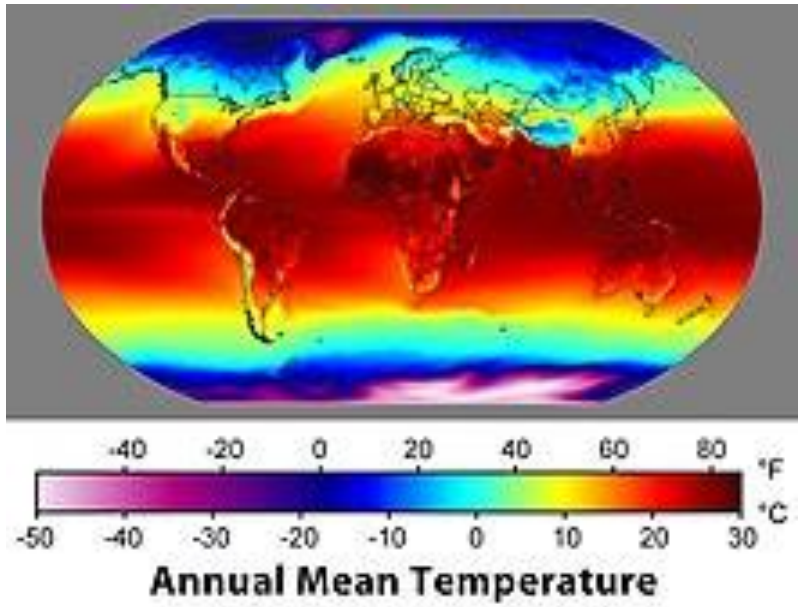

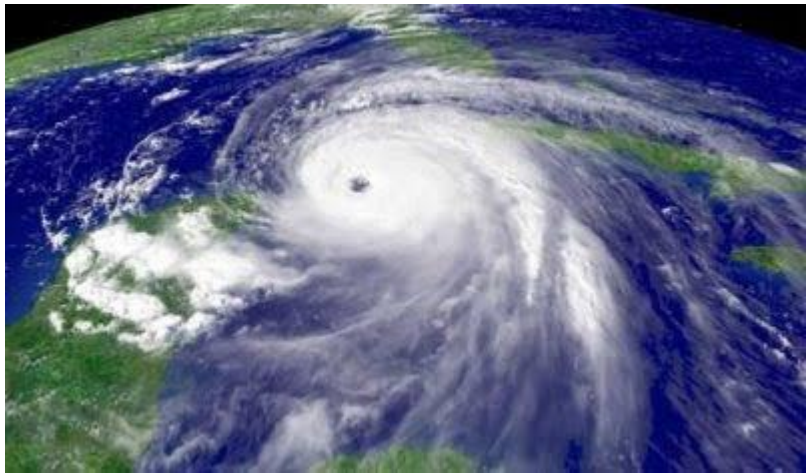

SSBCrack EXAMS

Which Of Following Local Winds Is Different From Other Three

A. Khamsin

B. Foehn

C. Sirocco

D. Mistral

SSBCrack EXAMS

Which Of Following Local Winds Is Different From Other Three

A. Khamsin

B. Foehn

C. Sirocco

D. Mistral

Mistral The Local Wind Is Different From The Others. The Mistral Is A Strong, Cold And Usually Dry Regional Wind In France, Coming From The North Or Northwest, Which Accelerates When It Passes Through The Valleys Of The Rhone And The Durance Rivers To The Coast Of The Mediterranean Around The Camargue Region.

SSBCrack EXAMS

Thunderstorms Are Associated With

A. Cumulus clouds

B. Cumulonimbus clouds

C. Cirrus clouds

D. Stratus clouds

SSBCrack EXAMS

Thunderstorms Are Associated With

A. Cumulus clouds

B. Cumulonimbus clouds

C. Cirrus clouds

D. Stratus clouds

SSBCrack EXAMS

A Hot Local Wind Blowing In Sahara Desert Is Known As

A. Haboob

B. Karaburan

C. Jooran

D. Harmattan

SSBCrack EXAMS

A Hot Local Wind Blowing In Sahara Desert Is Known As

A. Haboob

B. Karaburan

C. Jooran

D. Harmattan

A Hot Local Wind Blowing In Sahara Desert Is Known As Harmattan. The Harmattan Is A Dry And Dusty West African Trade Wind. This Northeasterly Wind Blows From The Sahara Into The Gulf Of Guinea Between The End Of November And The Middle Of March. The Temperatures Can Be As Low As 3 Degrees Celsius

SSBCrack EXAMS

Tropical Cyclones In Australia Are Called

A. Willy willy

B. Hurricanes

C. Easterly waves

D. Typhoons

SSBCrack EXAMS

Tropical Cyclones In Australia Are Called

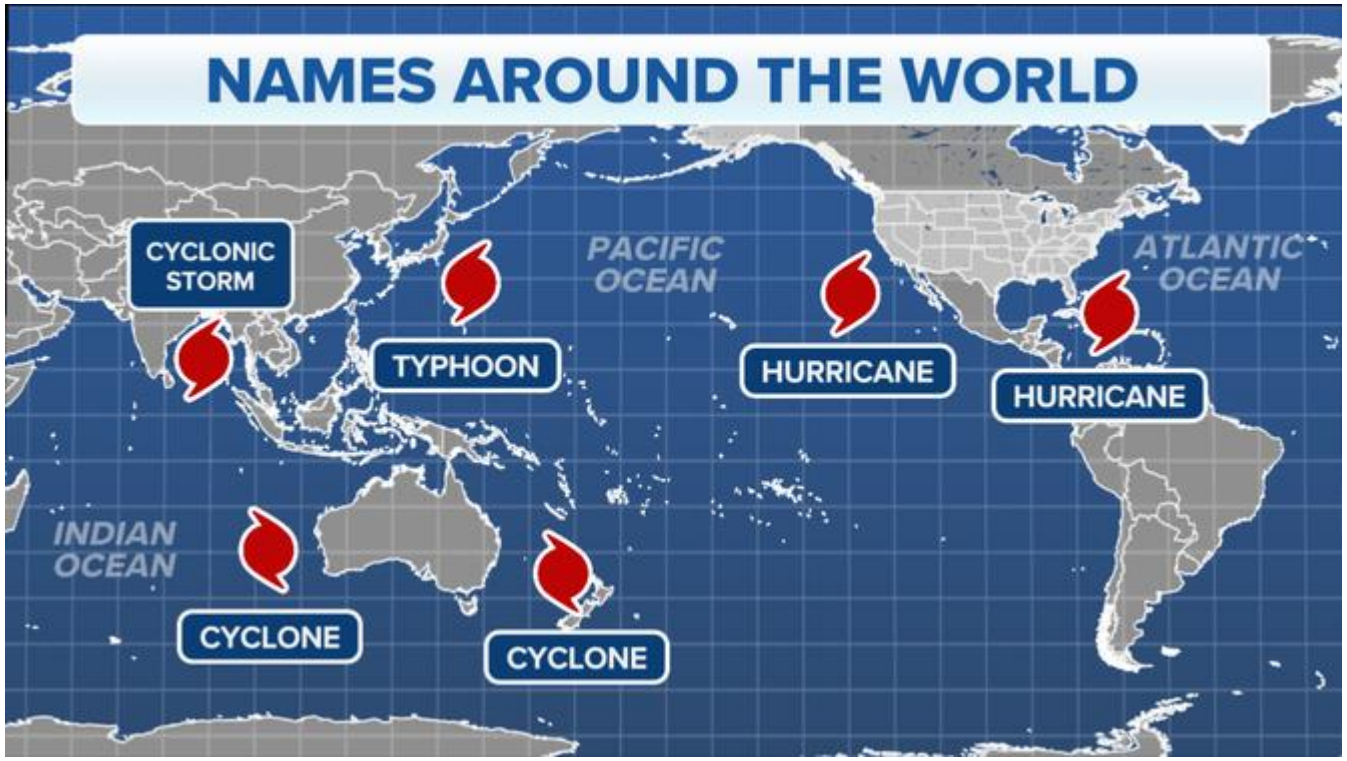

A. **Willy willy**

B. Hurricanes

C. Easterly waves

D. Typhoons

SSBCrack EXAMS

A Large Body Of Air Having Fairly Uniform Temperature And Humidity Etc. Is Called

A. A Cyclone

B. An Anticyclone

C. An Air Mass

D. An Air Parcel

SSBCrack EXAMS

A Large Body Of Air Having Fairly Uniform Temperature And Humidity Etc. Is Called

A. A Cyclone

B. An Anticyclone

C. An Air Mass

D. An Air Parcel

SSBCrack EXAMS

Roaring Forties Are The

A. High Velocity Trade Winds

B. High Velocity Westerly Winds

C. High Velocity Polar Winds

D. High Mangitude Tidal Waves Due To High Wind Velocity

SSBCrack EXAMS

Roaring Forties Are The

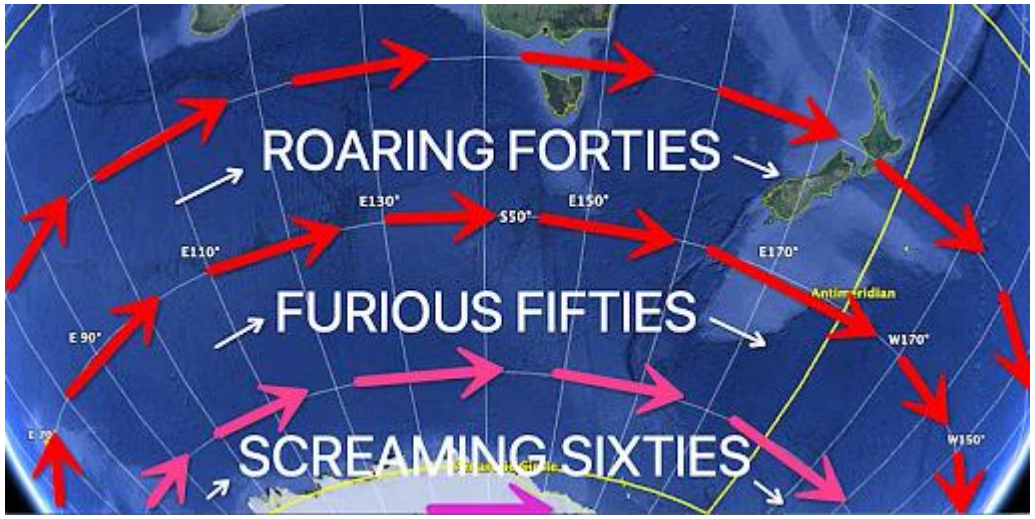

A. High Velocity Trade Winds

B. High Velocity Westerly Winds

C. High Velocity Polar Winds

D. High Magnitude Tidal Waves Due To High Wind Velocity

SSBCrack EXAMS

A Cyclone Is An Area Of

A. Low Pressure Surrounded By High Pressure

B. High Pressure Surrounded By Low Pressure

C. Air Divergence

D. Air Subsidence

SSBCrack EXAMS

A Cyclone Is An Area Of

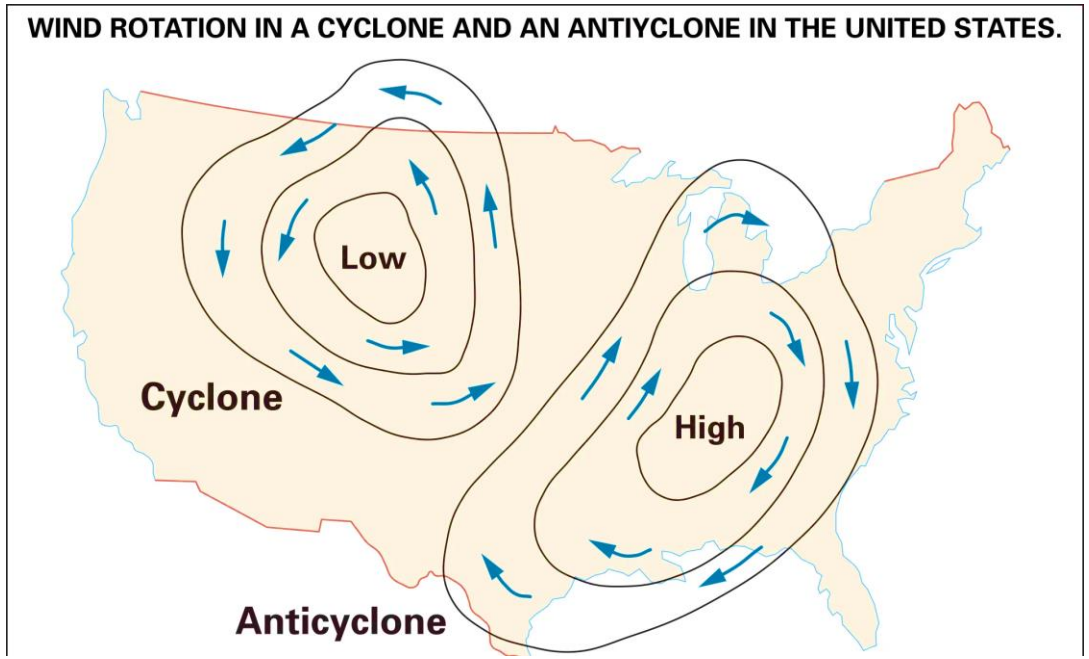

A. Low Pressure Surrounded By High Pressure

B. High Pressure Surrounded By Low Pressure

C. Air Divergence

D. Air Subsidence

SSBCrack EXAMS

Which One Of The Following Is Correctly Matched

A. Rossby Waves — Jet Stream

B. El Nino — Strong Monsoon

C. Index Cycle — Walker Circulation

D. Hadley Cell — Mid-latitude Cell

SSBCrack EXAMS

Which One Of The Following Is Correctly Matched

A. **Rossby Waves — Jet Stream**

B. El Nino — Strong Monsoon

C. Index Cycle — Walker Circulation

D. Hadley Cell — Mid-latitude Cell

Jet Streams Are Fast Flowing, Narrow, Meandering Air Currents Found In The Atmosphere Of Some Planets, Including Earth. On Earth, The Main Jet Streams Are Located Near The **Altitude Of The Tropopause** And Are Westerly Winds (Flowing West To East). Their Paths Typically Have A **Meandering Shape**. Jet Streams May Start, Stop, Split Into Two Or More Parts, Combine Into One Stream, Or Flow In Various Directions Including Opposite To The Direction Of The Remainder Of The Jet. The Strongest Jet Streams Are The **Polar Jets, At 9–12 Km (30,000–39,000 Ft)** Above Sea Level, And The Higher Altitude And Somewhat Weaker Subtropical Jets At 10–16 Km (33,000–52,000 Ft).

SSBCrack EXAMS

In An Anticyclone

A. Barometric Pressure Is High Towards Centre Of The System.

B. Winds Blow In Clockwise Direction In Southern Hemisphere.

C. Weather Remains Moist And Sky Is Cloudy.

D. Situation Of Calm Prevails And Weather Changes Rapidly.

SSBCrack EXAMS

In An Anticyclone

A. **Barometric Pressure Is High Towards Centre Of The System**.

B. Winds Blow In Clockwise Direction In Southern Hemisphere.

C. Weather Remains Moist And Sky Is Cloudy.

D. Situation Of Calm Prevails And Weather Changes Rapidly.

SSBCrack EXAMS

Select The Correct Answer Using The Codes Given Below:

1. The Atmospheric Air Is Never Completely Dry.
2. Water Vapour Can Occupy As Much As 4 Per Cent Of The Atmospheric Volume.
3. Water Vapour In The Atmosphere Is Always Invisible.

A. 1 and 2 are correct

B. 2 and 3 are correct

C. 1 and 3 are correct

D. 1, 2 and 3 are correct

SSBCrack EXAMS

Select The Correct Answer Using The Codes Given Below:

1. The Atmospheric Air Is Never Completely Dry.
2. Water Vapour Can Occupy As Much As 4 Per Cent Of The Atmospheric Volume.
3. Water Vapour In The Atmosphere Is Always Invisible.

A. **1 and 2 are correct**

B. 2 and 3 are correct

C. 1 and 3 are correct

D. 1, 2 and 3 are correct

SSBCrack EXAMS

List I (Winds)	List II (Place Of Occurrence)
A. Santa Ana	1. Argentina
B. Chinook	2. Alps
C. Foehn	3. Rockies
D. Zonda	4. California

	A	B	C	D
A.	**4**	**3**	**2**	**1**
B.	**2**	**1**	**4**	**3**
C.	**4**	**2**	**3**	**1**
D.	**3**	**4**	**2**	**1**

SSBCrack EXAMS

List I (Winds)	List II (Place Of Occurrence)
A. Santa Ana	1. Argentina
B. Chinook	2. Alps
C. Foehn	3. Rockies
D. Zonda	4. California

	A	B	C	D
A.	**4**	**3**	**2**	**1**
B.	**2**	**1**	**4**	**3**
C.	**4**	**2**	**3**	**1**
D.	**3**	**4**	**2**	**1**

SSBCrack EXAMS

List I (Winds)	List II (Place Of Occurrence)
A. Santa Ana	1. Argentina
B. Chinook	2. Alps
C. Foehn	3. Rockies
D. Zonda	4. California

	A	B	C	D
A.	4	3	2	1
B.	2	1	4	3
C.	4	2	3	1
D.	3	4	2	1

SSBCrack EXAMS

Which Of The Following Are Wrongly Matched?

1. Typhoons	**China Sea**
2. Cyclones	**West Indies**
3. Hurricanes	**Indian Ocean**
4. Tornadoes	**Australia**

A. 1, 2 and 4

B. 2, 3 and 4

C. 2 and 4

D. 3 and 4

SSBCrack EXAMS

Which Of The Following Are Wrongly Matched?

1. Typhoons	**China Sea**
2. Cyclones	**West Indies**
3. Hurricanes	**Indian Ocean**
4. Tornadoes	**Australia**

A. 1, 2 and 4

B. 2, 3 and 4

C. 2 and 4

D. 3 and 4

SSBCrack EXAMS

(Wind types)	(Regions where they occur)
A. Brick fielders	1. N. California
B. Sirocco	2. Australia
C. Bergs	3. Mediterranean
D. Northers	4. Africa

	A	B	C	D
A.	2	3	1	4
B.	2	3	4	1
C.	3	1	2	4
D.	2	1	3	4

SSBCrack EXAMS

(Wind types)	**(Regions where they occur)**
A. Brick fielders	1. N. California
B. Sirocco	2. Australia
C. Bergs	3. Mediterranean
D. Northers	4. Africa

	A	B	C	D
A.	2	3	1	4
B.	**2**	**3**	**4**	**1**
C.	3	1	2	4
D.	2	1	3	4

SSBCrack EXAMS

Q. The Clouds Of The Highest Altitude Are

(A) Altocumulus

(B) Altostratus

(C) Cumulus

(D) Cirrostratus

SSBCrack EXAMS

Q. The Clouds Of The Highest Altitude Are

(A) Altocumulus

(B) Altostratus

(C) Cumulus

(D) Cirrostratus

SSBCrack EXAMS

The Temperature Increase Is More Marked In Northern Pacific Ocean As An Influence Of Kuroshio Current In

A. Summer

B. Winter

C. Autumn

D. Spring

SSBCrack EXAMS

The Temperature Increase Is More Marked In Northern Pacific Ocean As An Influence Of Kuroshio Current In

A. Summer

B. Winter

C. Autumn

D. Spring

SSBCrack EXAMS

Doldrum Is Characterized By

A. Uniform high pressure

B. Uniform low pressure

C. High wind velocity

D. High humidity

SSBCrack EXAMS

Doldrum Is Characterized By

A. Uniform high pressure

B. Uniform low pressure

C. High wind velocity

D. High humidity

SSBCrack EXAMS

The Burans Are The

A. Cold Local Winds In Mediterranean Region

B. Local Hot Winds In California

C. Local Cold Winds Of Siberia

D. Local Hot Winds Of Western Australia

SSBCrack EXAMS

The Burans Are The

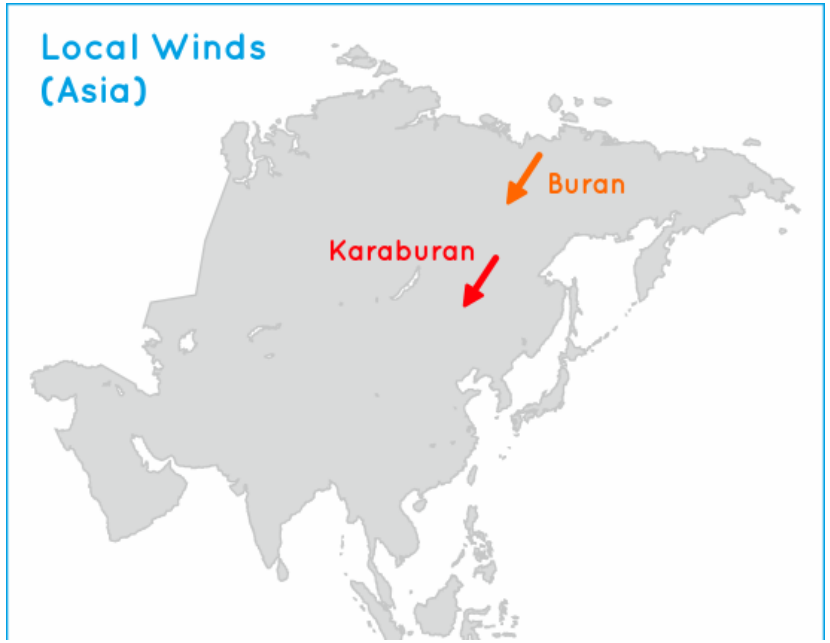

A. Cold Local Winds In Mediterranean Region

B. Local Hot Winds In California

C. Local Cold Winds Of Siberia

D. Local Hot Winds Of Western Australia

SSBCrack EXAMS

Which One Among Following Is Idealised Global Pattern Of Surface Wind From The Equator To Pole

A. Doldrum-Westerlies-Trade Wind-Easterlies

B. Easterlies-Westerlies-Trade Wind-Easterlies

C. Doldrum-Trade wind-Westerlies-Easterlies

D. Westerlies-Trade Wind-Doldrum-Easterlies

SSBCrack EXAMS

Which One Among Following Is Idealised Global Pattern Of Surface Wind From The Equator To Pole

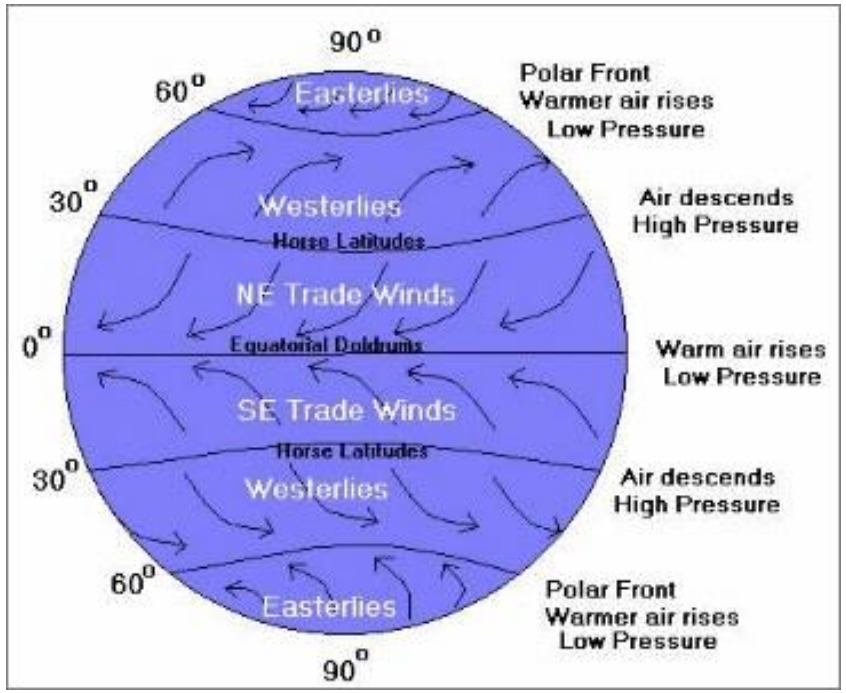

A. Doldrum-Westerlies-Trade Wind-Easterlies

B. Easterlies-Westerlies-Trade Wind-Easterlies

C. **Doldrum-Trade wind-Westerlies-Easterlies**

D. Westerlies-Trade Wind-Doldrum-Easterlies

SSBCrack EXAMS

Consider The Following Statements

1. A Hurricane Acquires Its Spin From The Coriolis Effect.
2. The Diameter Of The Hurricane Decreases As It Moves Away Form Low Latitudes.
3. The Diameter Of A Hurricane Is Never Below 150 Km.

Which of the statements given above is/are correct?

A. Only 1

B. 2 and 3

C. 1 and 3

D. All of these

SSBCrack EXAMS

Consider The Following Statements

1. A Hurricane Acquires Its Spin From The Coriolis Effect.
2. The Diameter Of The Hurricane Decreases As It Moves Away Form Low Latitudes.
3. The Diameter Of A Hurricane Is Never Below 150 Km.

Which of the statements given above is/are correct?

A. Only 1

B. 2 and 3

C. 1 and 3

D. All of these

SSBCrack EXAMS

Q. Because Of Which One Of The Following Factors, Clouds Do Not Precipitate In Deserts?

(A) Low Pressure

(B) Low Humidity

(C) High Wind Velocity

(D) High Temperature

SSBCrack EXAMS

Q. Because Of Which One Of The Following Factors, Clouds Do Not Precipitate In Deserts?

(A) Low Pressure

(B) Low Humidity

(C) High Wind Velocity

(D) High Temperature

SSBCrack EXAMS

Which One Of Following Statements About Atmosphere Is Correct

A. The Atmosphere Has Definite Upper Limits But Gradually Thins Until It Becomes Imperceptible.

B. The Atmosphere Has No Definite Upper Limits But Gradually Thins Until It Becomes Imperceptible.

C. The Atmosphere Has Definite Upper Limits But Gradually Thickens Until It Becomes Imperceptible.

D. The Atmosphere Has No Definite Upper Limits But Gradually Thickens Until It Becomes Imperceptible.

SSBCrack EXAMS

Which One Of Following Statements About Atmosphere Is Correct

A. The Atmosphere Has Definite Upper Limits But Gradually Thins Until It Becomes Imperceptible.

B. The Atmosphere Has No Definite Upper Limits But Gradually Thins Until It Becomes Imperceptible.

C. The Atmosphere Has Definite Upper Limits But Gradually Thickens Until It Becomes Imperceptible.

D. The Atmosphere Has No Definite Upper Limits But Gradually Thickens Until It Becomes Imperceptible.

SSBCrack EXAMS

Which One Of The Following Statements Is Correct

A. Cold Fronts Move At Slower Rate Than Warm Fronts And Therefore Cannot Overtake The Warm Fronts.

B. Cold Fronts Normally Move Faster Than Warm Fronts And Therefore Frequently Overtake The Warm Fronts.

C. Cold Fronts Move At Slower Rate, And Eventually They Are Overtaken By The Warm Fronts.

D. Cold Fronts Move Faster Than Warm Fronts But They Cannot Overtake The Warm Fronts.

SSBCrack EXAMS

Which One Of The Following Statements Is Correct

A. Cold Fronts Move At Slower Rate Than Warm Fronts And Therefore Cannot Overtake The Warm Fronts.

B. Cold Fronts Normally Move Faster Than Warm Fronts And Therefore Frequently Overtake The Warm Fronts.

C. Cold Fronts Move At Slower Rate, And Eventually They Are Overtaken By The Warm Fronts.

D. Cold Fronts Move Faster Than Warm Fronts But They Cannot Overtake The Warm Fronts.

SSBCrack EXAMS

Which One Of The Following Diagrams Shows The Direction And Duration Of Wind

A. Cartogram

B. Climogram

C. Ergograph

D. Star diagram

SSBCrack EXAMS

Which One Of The Following Diagrams Shows The Direction And Duration Of Wind

A. Cartogram

B. Climogram

C. Ergograph

D. Star diagram

SSBCrack EXAMS

Which One Of The Following Is The Correct Sequence Of Increasing Velocity Of Wind

A. Light breeze-Fresh breeze-Gale-Hurricane

B. Fresh breeze-Light breeze-Hurricane-Gale

C. Light breeze-Gale-Fresh breeze-Hurricane

D. Hurricane-Light breeze-Gale-Fresh breeze

SSBCrack EXAMS

Which One Of The Following Is The Correct Sequence Of Increasing Velocity Of Wind

A. **Light breeze-Fresh breeze-Gale-Hurricane**

B. Fresh breeze-Light breeze-Hurricane-Gale

C. Light breeze-Gale-Fresh breeze-Hurricane

D. Hurricane-Light breeze-Gale-Fresh breeze

SSBCrack EXAMS

Wind Is Often Found To Blow In A Hot Summer Day Due To

A. Conduction Of Heat Between Air And Soil On The Earth

B. Radiation From The Soil

C. Convection Current Of Air

D. None Of The Above

SSBCrack EXAMS

Wind Is Often Found To Blow In A Hot Summer Day Due To

A. **Conduction Of Heat Between Air And Soil On The Earth**

B. Radiation From The Soil

C. Convection Current Of Air

D. None Of The Above

Choose from our Courses

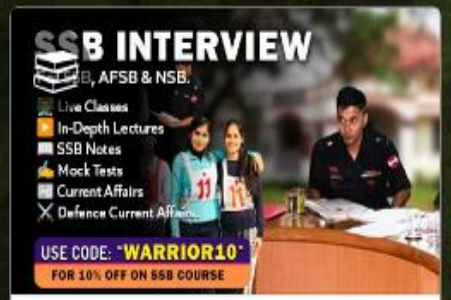

SSB Interview Online Coaching 2023 - 2024

19 courses ~~₹9999~~ ₹6999

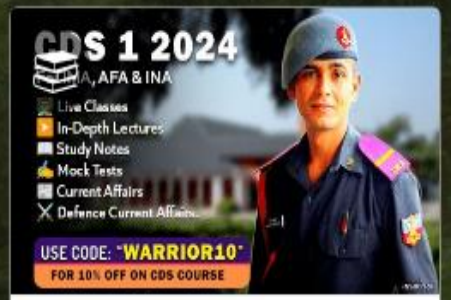

CDS Exam Online Coaching 2024

19 courses ~~₹7999~~ ₹5999

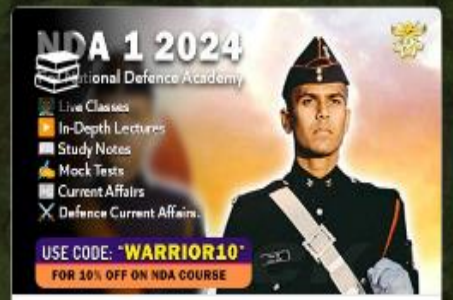

NDA Exam Online Coaching 2024

19 courses ~~₹7999~~ ₹5999

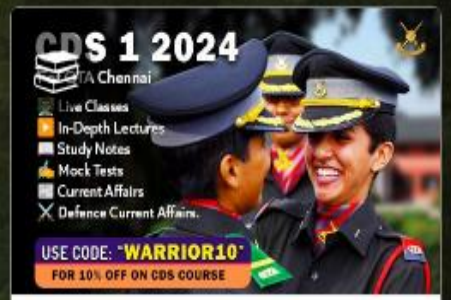

CDS Exam OTA Online Coaching 2024

18 courses ~~₹7499~~ ₹5499

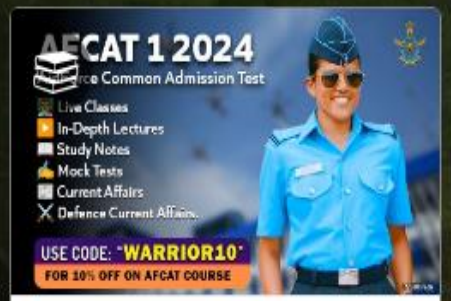

AFCAT Exam Online Coaching 2024

18 courses ~~₹7999~~ ₹5999

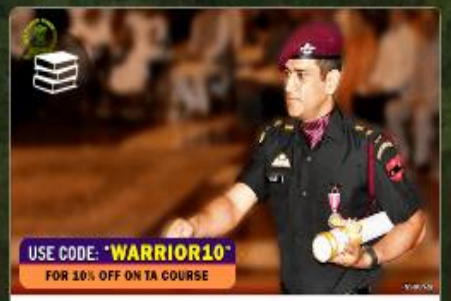

Territorial Army Exam Online Coaching 2023

17 courses ~~₹7999~~ ₹5999

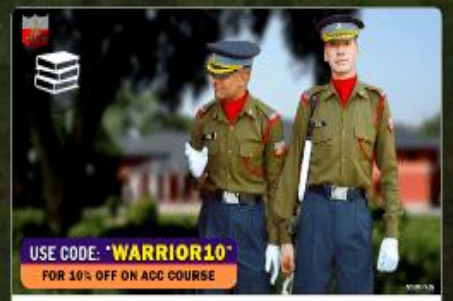

ACC Exam Coaching 2024

15 courses ~~₹5999~~ ₹4999

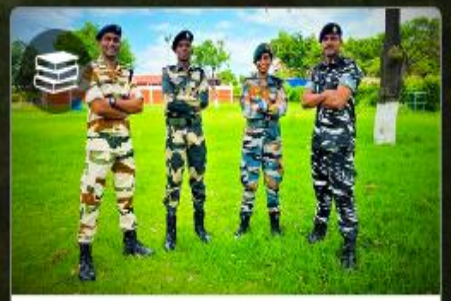

UPSC CAPF Assistant Commandant Online Cours...

27 courses ~~₹4999~~ ₹3999

SSBCrack EXAMS

India's Most Popular Portal for Defence Exam Preparation

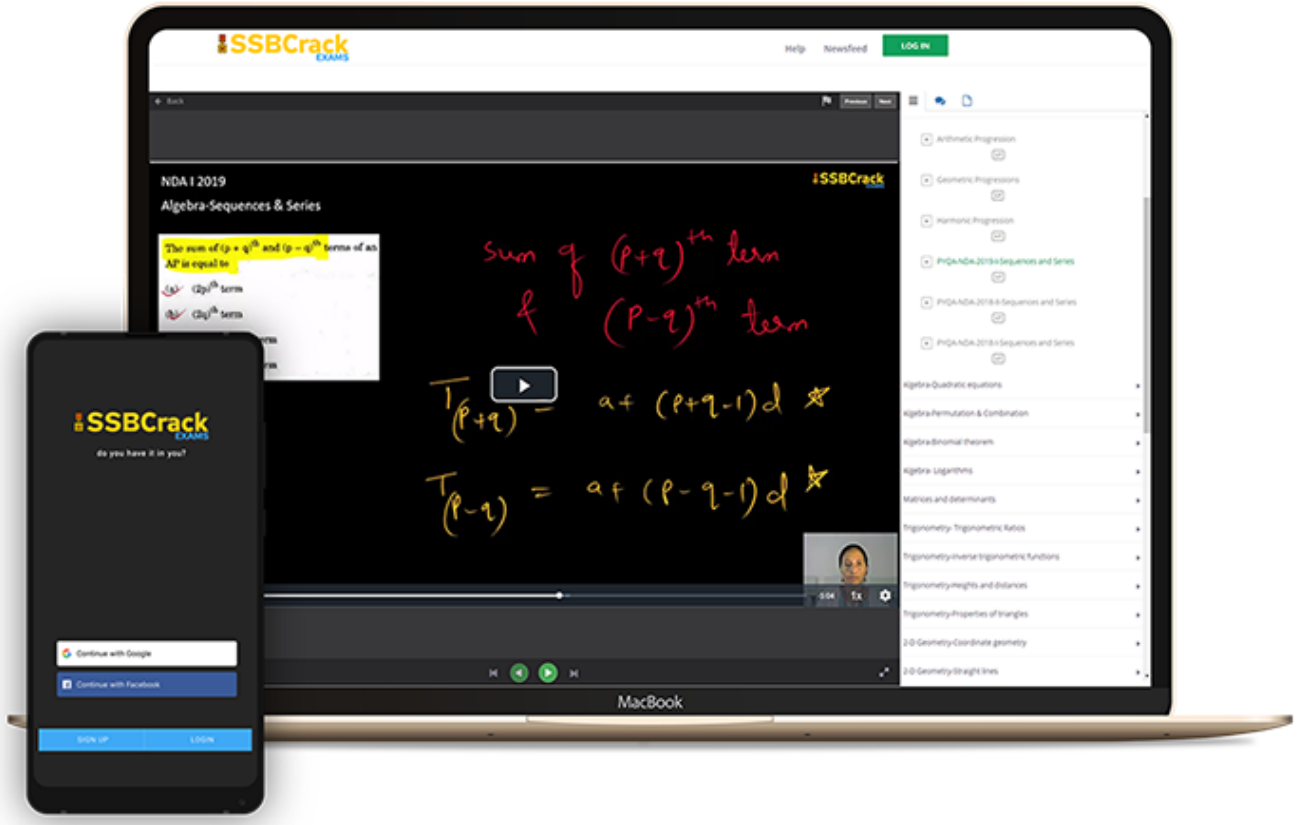

www.ssbcrackexams.com

CODE: WARRIOR10

get an extra 10% off on all courses

GET IT ON Google Play

Get it on Windows 10