AFCAT 2 2024
MAHA MARATHON #1

COMPLETE REVISION

5TH AUG 2024

1 PM TO 5 PM

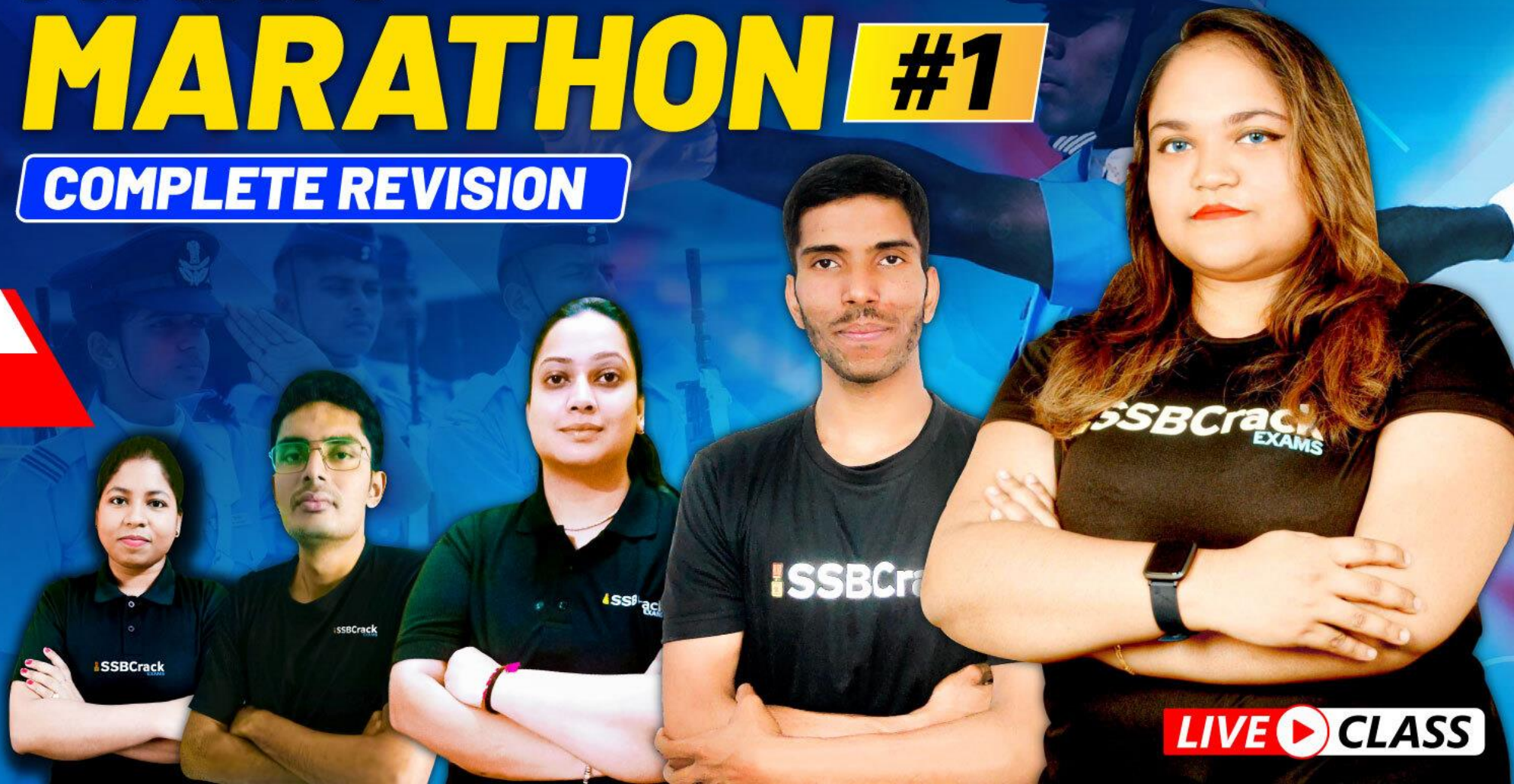

LIVE CLASS

SSBCrack EXAMS

SSBCrack EXAMS

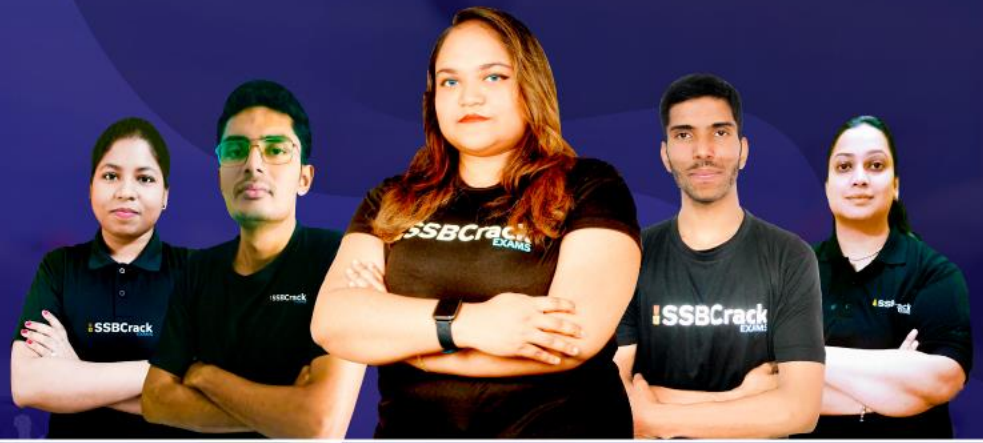

AFCAT 2 2024

MAHA MARATHON

05 TO 08 AUG 2024

01 PM TO 02 PM
REASONING - RUBY MA'AM

02 PM TO 03 PM
ENGLISH - ANURADHA MA'AM

03 PM TO 04 PM
STATIC GK - DIVYANSHU SIR

04 PM TO 05 PM
MATHS - NAVJYOTI SIR

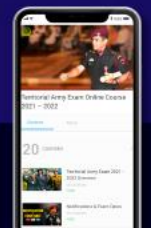

CALL US: 080-69185400

GET IT ON Google Play | DOWNLOAD THE APP NOW

SSBCrack EXAMS

Clock : Time :: Thermometer

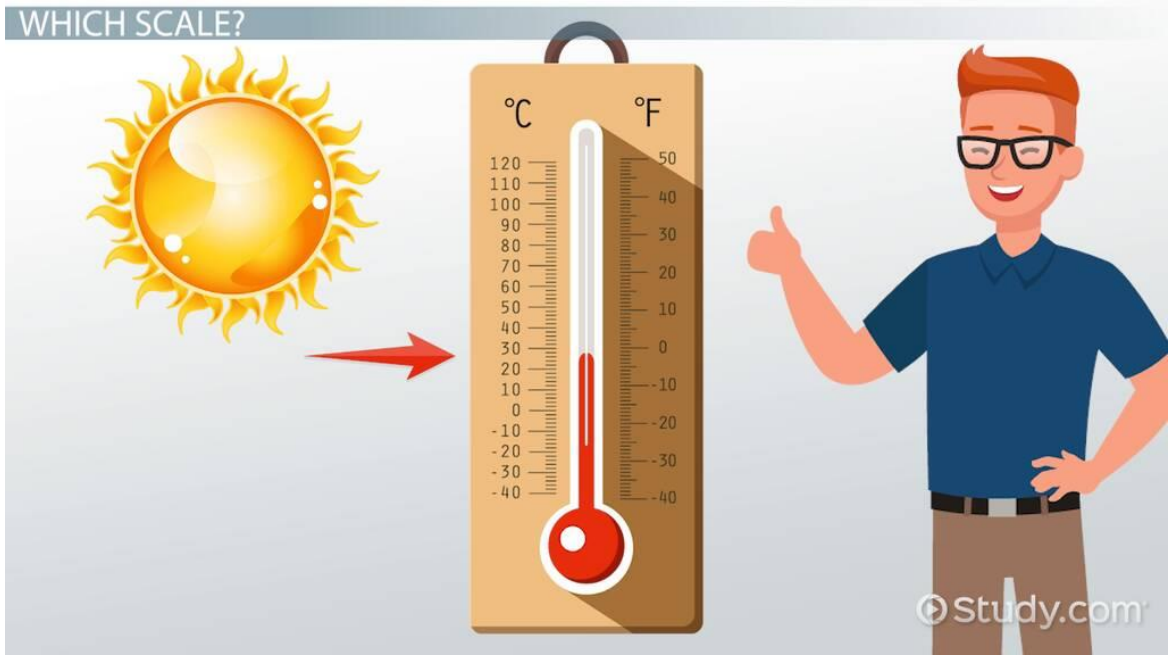

A. Heat

B. Radiation

C. Energy

D. Temperature

SSBCrack EXAMS

Clock : Time :: Thermometer

A. Heat

B. Radiation

C. Energy

D. Temperature

SSBCrack EXAMS

ACTION : REACTION

A. Introvert : Extrovert

B. Assail : Defend

C. Diseased : Treatment

D. Death : Rebirth

SSBCrack EXAMS

ACTION : REACTION

A. Introvert : Extrovert

B. Assail : Defend

C. Diseased : Treatment

D. Death : Rebirth

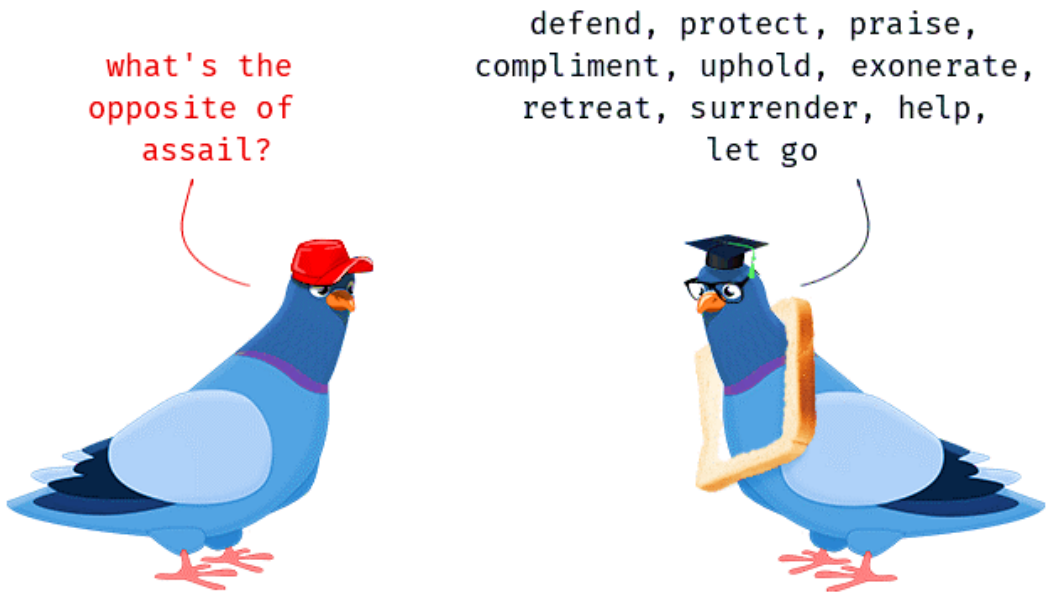

Reaction Is In Response To An Action Just As A Defence Is In Response To An Assail. All Other Pairs Have A Different Relationship.

SSBCrack EXAMS

EDITOR : NEWSPAPER

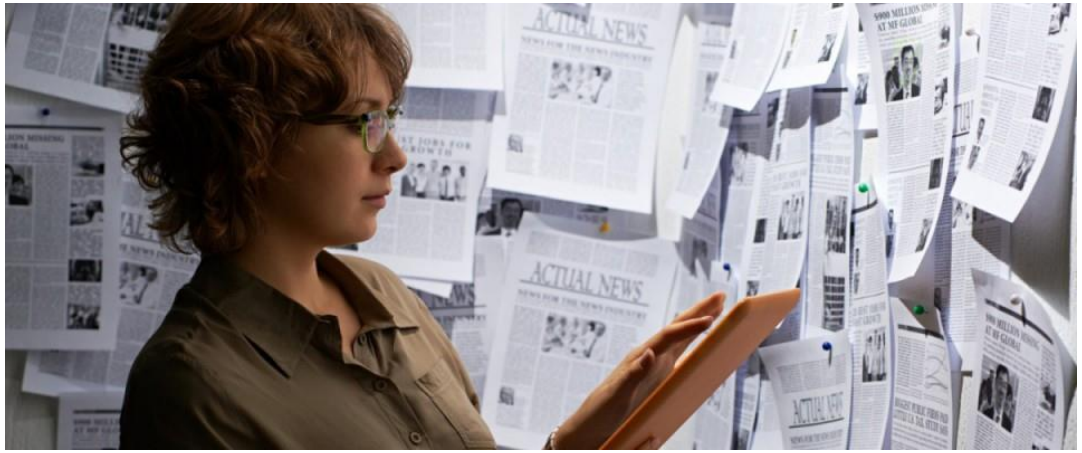

A. Lecturer : University

B. Teacher : School

C. Nurse : Hospital

D. Architect : Design

SSBCrack EXAMS

EDITOR : NEWSPAPER

A. Lecturer : University

B. Teacher : School

C. Nurse : Hospital

D. Architect : Design

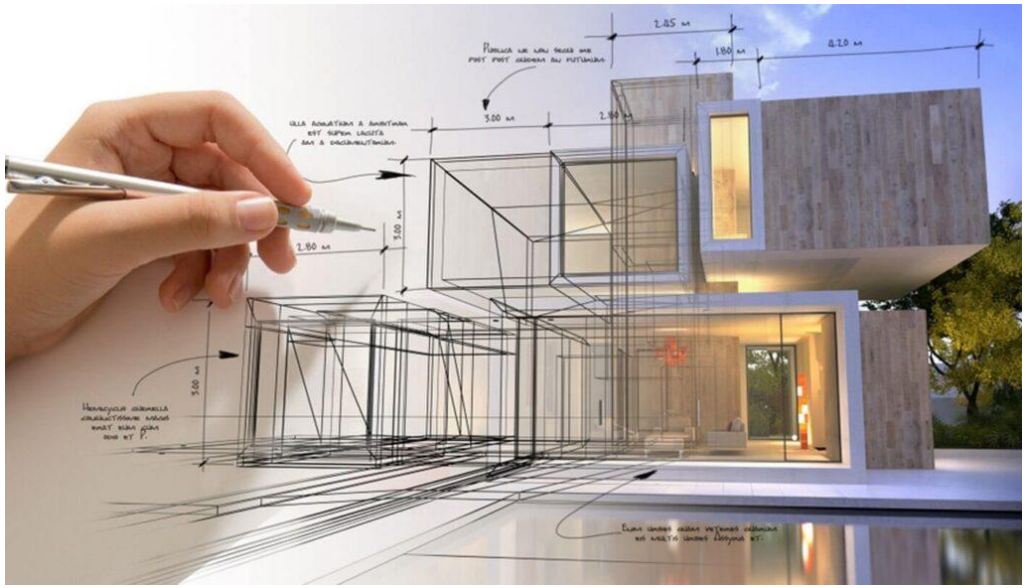

SSBCrack EXAMS

MANAGER : OFFICE

A. Doctor : Patient

B. Curator : Museum

C. Bank : Account

D. Fruit : Seed

SSBCrack EXAMS

MANAGER : OFFICE

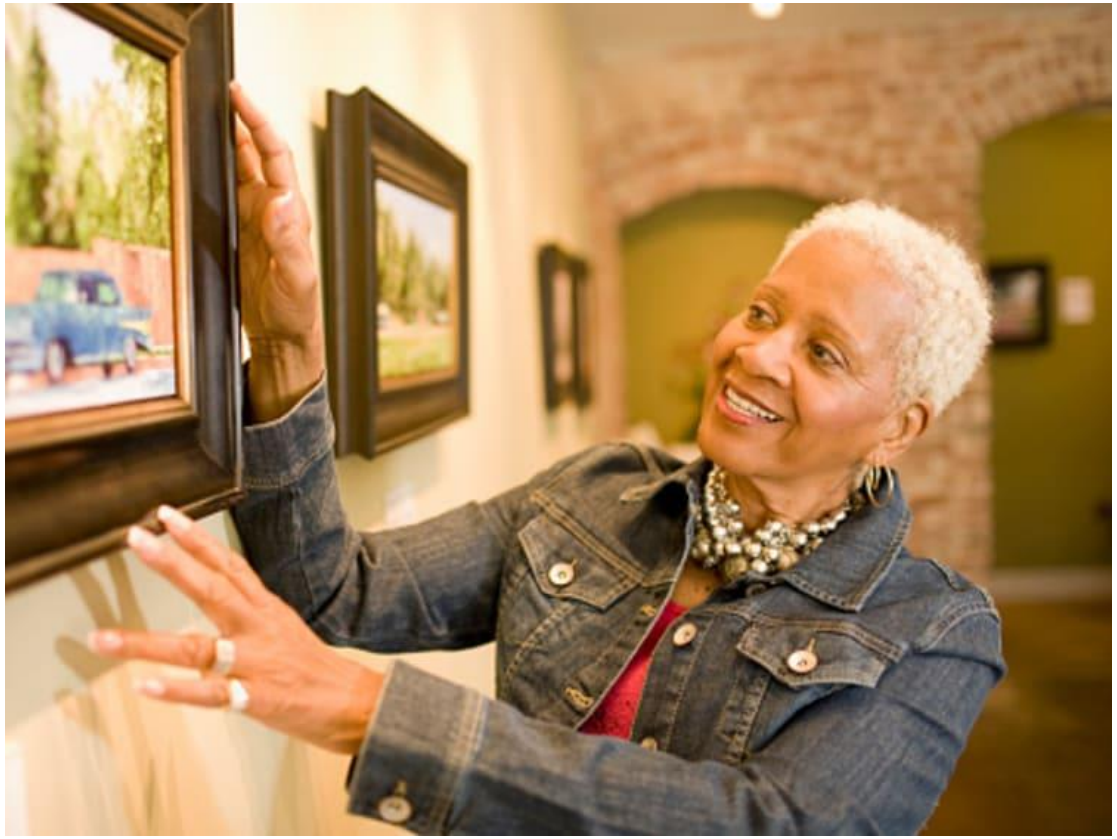

A. Doctor : Patient

B. Curator : Museum

C. Bank : Account

D. Fruit : Seed

SSBCrack EXAMS

Morning : Evening : Dusk

A. Triangle : Quadrilateral : Pentagon

B. Happy : Gay : Excited

C. Summer : Winter : Autumn

D. Botany : Zoology : Physiology

SSBCrack EXAMS

Morning : Evening : Dusk

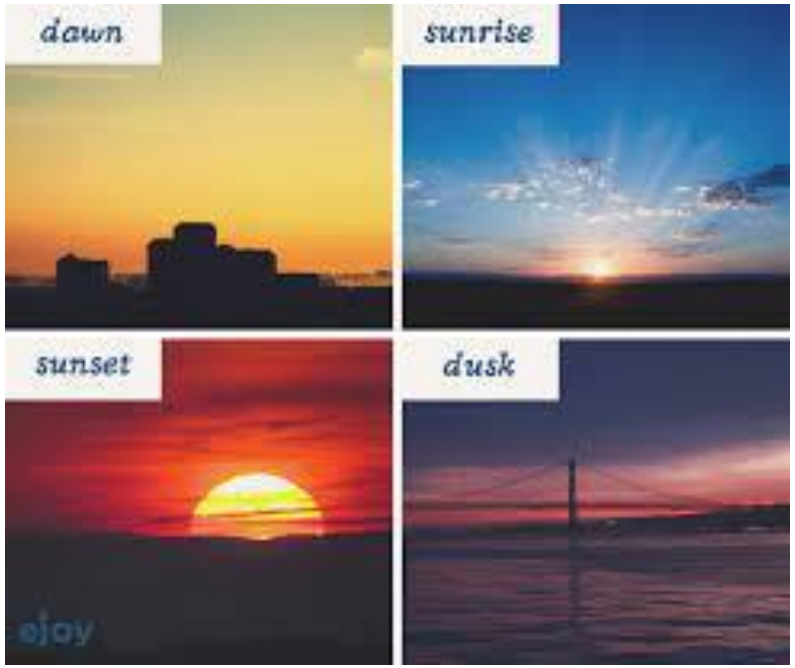

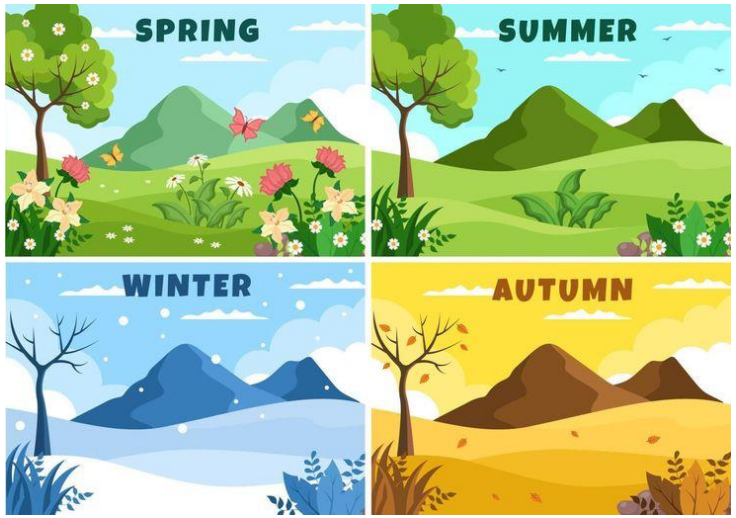

A. Triangle : Quadrilateral : Pentagon

B. Happy : Gay : Excited

C. Summer : Winter : Autumn

D. Botany : Zoology : Physiology

SSBCrack EXAMS

In A Certain Way ‘Diploma’ Is Related To ‘Education’. Which Of The Following Is Related To ‘Trophy’ In A Similar Way

A. Sports

B. Athlete

C. Winning

D. Prize

SSBCrack EXAMS

In A Certain Way 'Diploma' Is Related To 'Education'. Which Of The Following Is Related To 'Trophy' In A Similar Way

A. Sports

B. Athlete

C. Winning

D. Prize

A Diploma Is Awarded To A Student After They Successfully Complete A Program Of Study Or Course, Similar To A Trophy Awarded To The Winner Of A Sports Competition.

SSBCrack EXAMS

Necklace’ Is Related To ‘Jewellery’ In The Same Way As ‘Shirt’ Is Related To

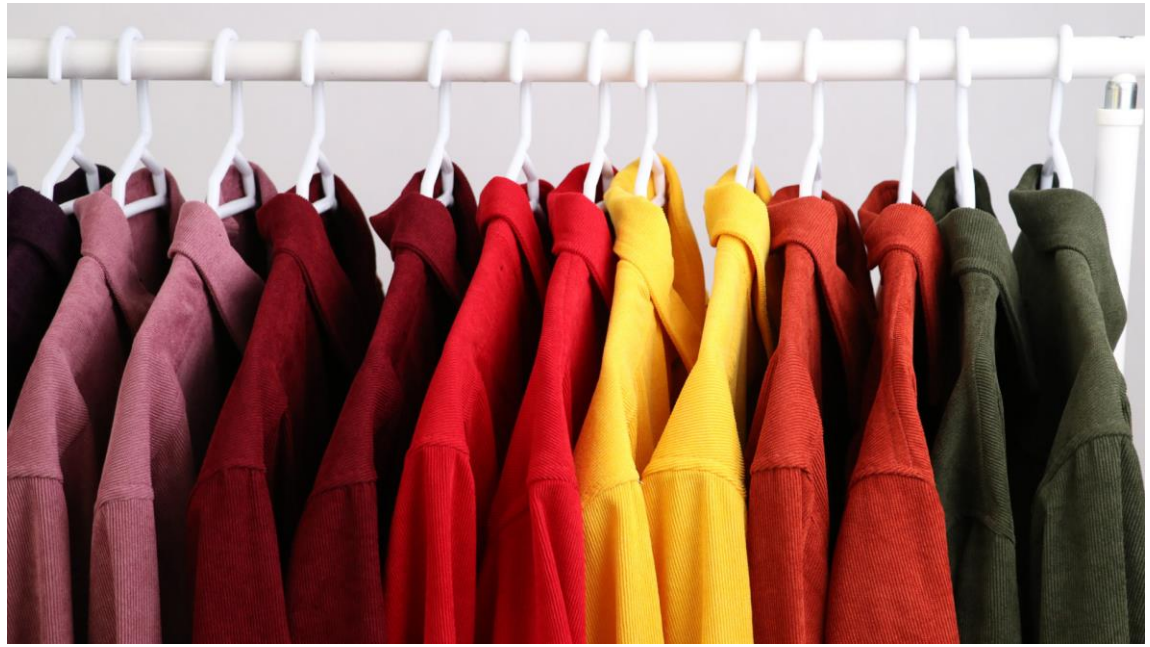

A. Cloth

B. Cotton

C. Apparel

D. Thread

SSBCrack EXAMS

Necklace' Is Related To 'Jewellery' In The Same Way As 'Shirt' Is Related To

A. Cloth

B. Cotton

C. **Apparel**

D. Thread

SSBCrack EXAMS

Choose Word Which Is Least Like The Other Words In The Group

A. Ladder

B. Staircase

C. Bridge

D. Escalator

SSBCrack EXAMS

Choose Word Which Is Least Like The Other Words In The Group

A. Ladder

B. Staircase

C. Bridge

D. Escalator

SSBCrack EXAMS

Q) Choose the word which is different from the rest.

(A) Physics

(B) Chemistry

(C) Geography

(D) Botany

SSBCrack EXAMS

Q) Choose the word which is different from the rest.

(A) Physics

(B) Chemistry

(C) Geography

(D) Botany

SSBCrack EXAMS

Q)

(A) February
(B) March
(C) July
(D) December

SSBCrack EXAMS

Q)

(A) February

(B) March

(C) July

(D) December

SSBCrack EXAMS

Q)

(A) Diagonal
(B) Tangent
(C) Diameter
(D) Radius

SSBCrack EXAMS

Q)

(A) Diagonal

(B) Tangent

(C) Diameter

(D) Radius

SSBCrack EXAMS

Which One Of Following Words Is Not A Part Of Group Formed By Remaining Words.

A. Name

B. Game

C. Fame

D. Shame

SSBCrack EXAMS

Which One Of Following Words Is Not A Part Of Group Formed By Remaining Words.

A. Name

B. Game

C. Fame

D. Shame

This Is The Only Word Which Has **5 Letters** While The Remaining Words Have 4 Letters And Hence Options (A), (B), & (C) Form A Group Separating Out Option (D).

SSBCrack EXAMS

Find Out The Number Which Does Not Suit In The Group.

A. 7842

B. 8952

C. 7122

D. 7722

SSBCrack EXAMS

Find Out The Number Which Does Not Suit In The Group.

A. 7842

B. 8952

C. 7122

D. 7722

Option (B) Is The Correct Answer As Except Option (B)
All Other Options Start With 7 & End With 2.

SSBCrack EXAMS

Which Of The Following Animals Does Not Fit Into Group Formed By Remaining Four Animals

A. Cat

B. Dog

C. Tiger

D. Octopus

SSBCrack EXAMS

Which Of The Following Animals Does Not Fit Into Group Formed By Remaining Four Animals

A. Cat

B. Dog

C. Tiger

D. Octopus

Option (D) Is The Correct Option As This Is The Only Animal Out Of Given Options Which Is A Water Animal. Rest Of The Options Are Land Animals.

SSBCrack EXAMS

Choose The Odd One Out

A. Food : Hunger

B. Water : Thirst

C. Air : Suffocation

D. Talent : Education

SSBCrack EXAMS

Choose The Odd One Out

A. Food : Hunger

B. Water : Thirst

C. Air : Suffocation

D. Talent : Education

Lack Of First One Causes Second One

TALENT EDUCATION

SSBCrack EXAMS

Choose The Odd One Out

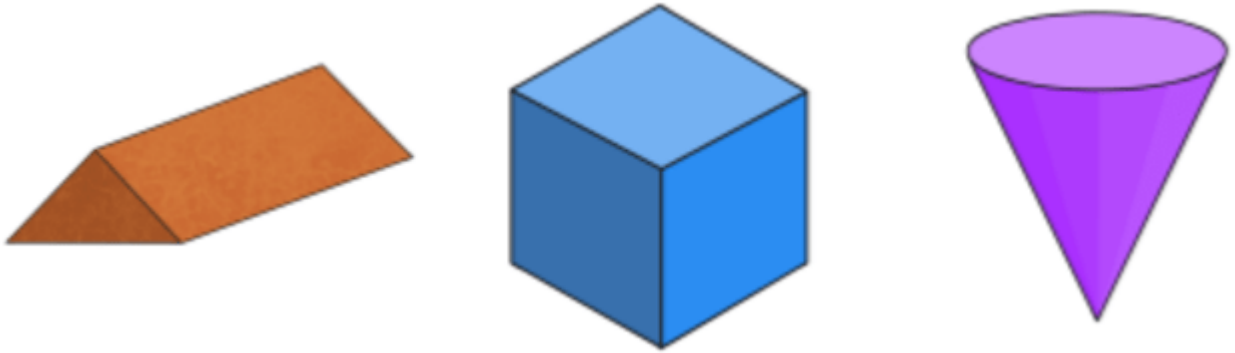

A. Volume

B. Size

C. Large

D. Shape

SSBCrack EXAMS

Choose The Odd One Out

A. Volume

B. Size

C. **Large**

D. Shape

'Large' Is An Adjective Whereas Others Are Noun.

SSBCrack EXAMS

Choose The Odd One Out

A. Nephrology

B. Entomology

C. Astrology

D. Mycology

SSBCrack EXAMS

Choose The Odd One Out

A. Nephrology

B. Entomology

C. Astrology

D. Mycology

All Except Astrology Are Concerned With Biology.

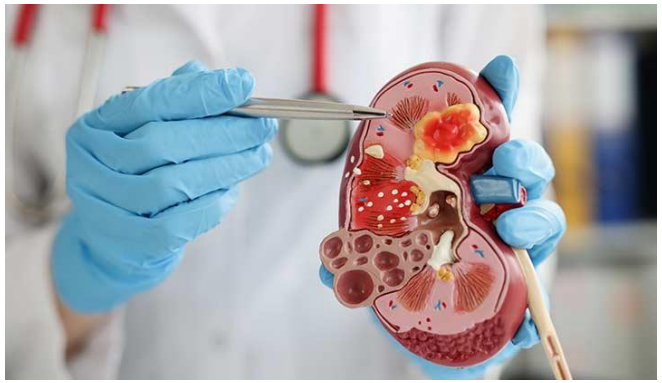

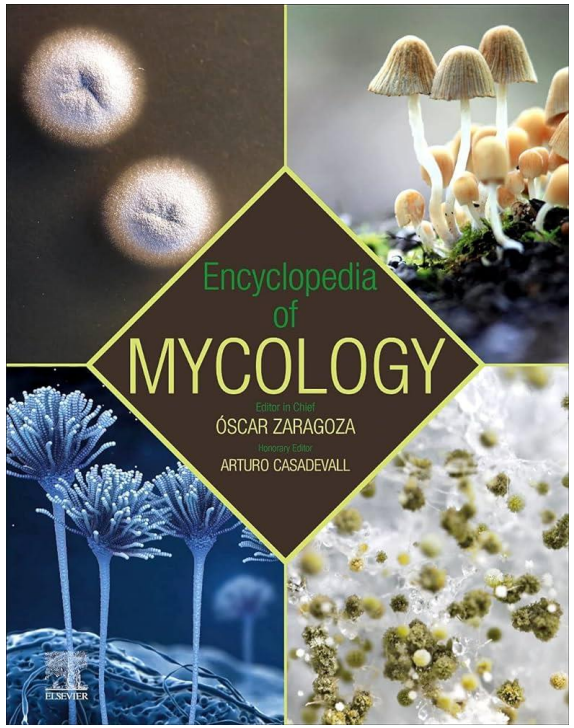

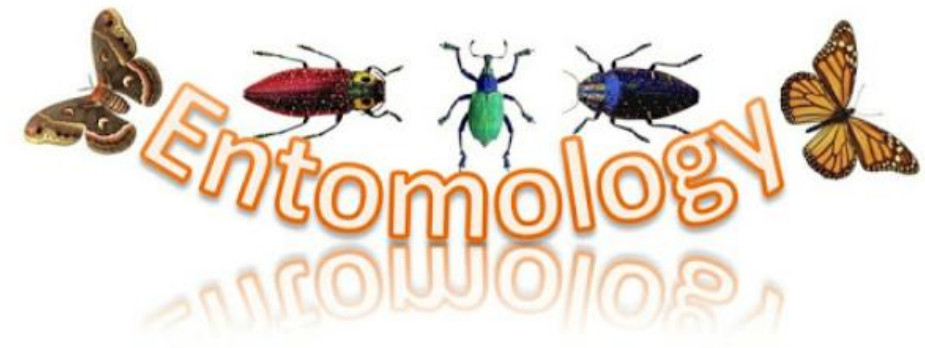

SSBCrack EXAMS

Pick Out Word In Each Of Following Questions That Is Different. Rice, Wheat, Barley, Millets, Gram

A. Wheat

B. Barley

C. Millets

D. Gram

Pick Out Word In Each Of Following Questions That Is Different.
Rice, Wheat, Barley, Millets, Gram

A. Wheat

B. Barley

C. **Millets**

D. Gram

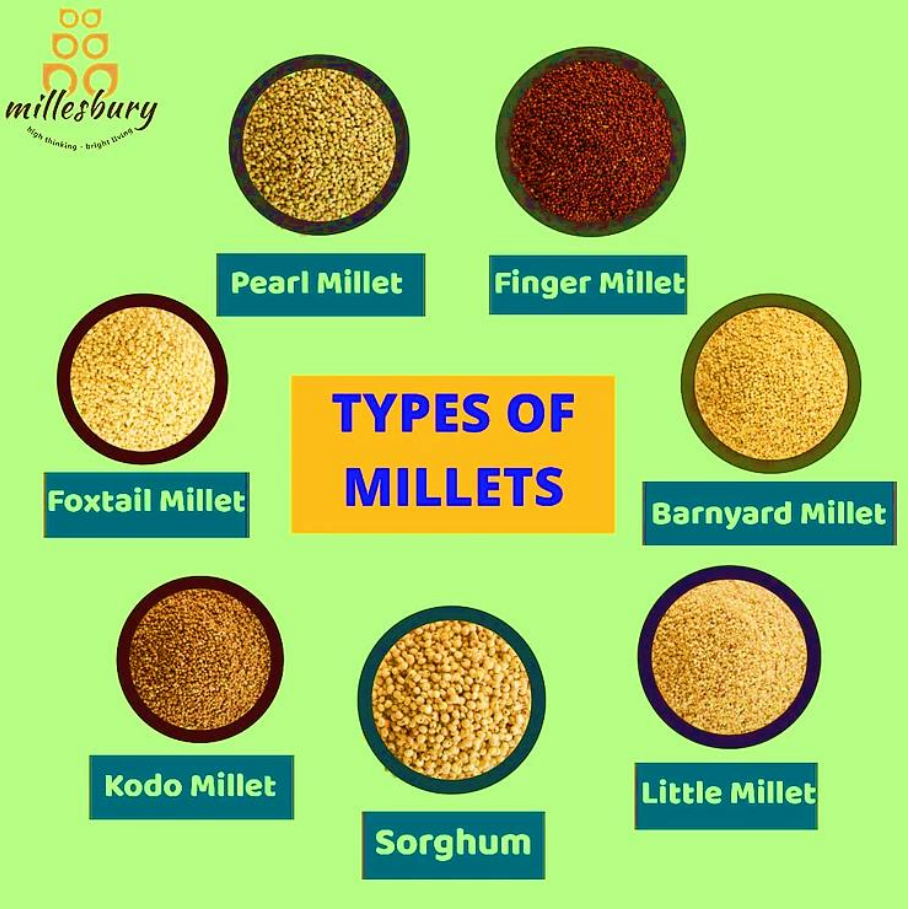

SSBCrack EXAMS

Choose The Odd One Out

A. Tutor

B. Principal

C. Pupil

D. Professor

SSBCrack EXAMS

Choose The Odd One Out

A. Tutor

B. Principal

C. Pupil

D. Professor

SSBCrack EXAMS

Choose The Odd One Out

A. 3215

B. 9309

C. 4721

D. 2850

SSBCrack EXAMS

Choose The Odd One Out

A. 3215

B. 9309

C. 4721

D. 2850

SSBCrack EXAMS

Choose The Odd One Out

A. R5A1T6

B. B2A1D4

C. C3E5A1

D. H8B2D4

SSBCrack EXAMS

Choose The Odd One Out

A. R5A1T6

B. B2A1D4

C. C3E5A1

D. H8B2D4

		Latter		Position
B2A1D4	→	A	–	1
		B	–	2
		D	–	4
C3E5A1	→	C	–	3
		E	–	5
		A	–	1
H8B2D4	→	H	–	8
		B	–	2
		D	–	4

Hence, wrong term is R5A1T6.

SSBCrack EXAMS

Choose The Odd One Out

A. Open & Close

B. Hate & Dislike

C. Rise & Fall

D. Go & Come

SSBCrack EXAMS

Choose The Odd One Out

A. Open & Close

B. Hate & Dislike

C. Rise & Fall

D. Go & Come

SSBCrack EXAMS

School, Waspish, Pout, Frown, Sulk

A. School

B. Waspish

C. Pout

D. Sulk

SSBCrack EXAMS

School, Waspish, Pout, Frown, Sulk

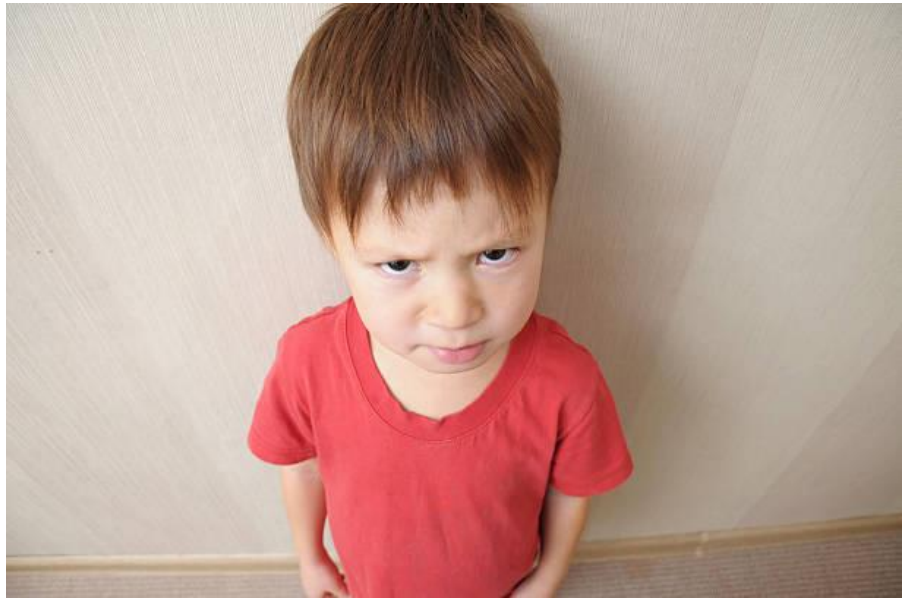

A. School

B. Waspish

C. Pout

D. Sulk

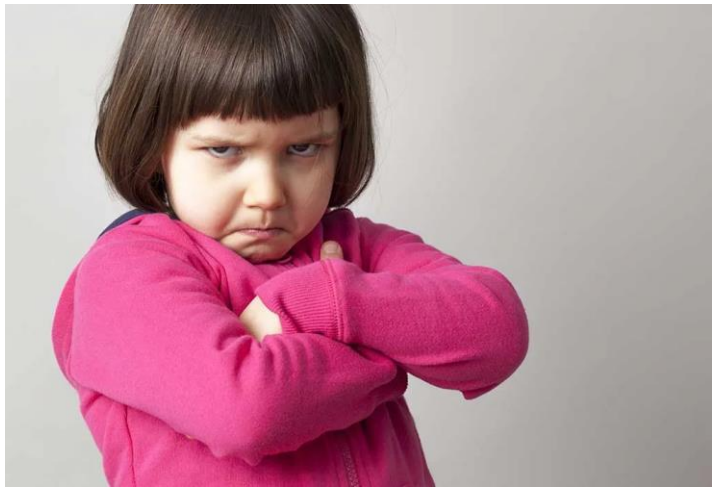

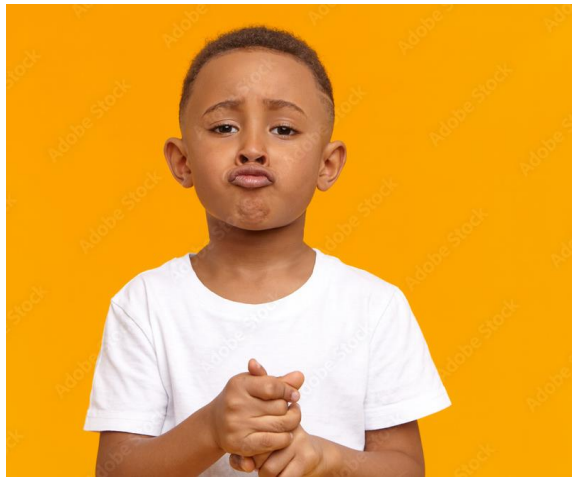

SSBCrack EXAMS

Which Of The Following Is The Next Term Of Series Given Below

4, 6, 9, 13, ...

(A) 17

(B) 18

(C) 19

(D) 20

SSBCrack EXAMS

Which Of The Following Is The Next Term Of Series Given Below

4, 6, 9, 13, ...

(A) 17

(B) 18

(C) 19

(D) 20

(b) 4 6 9 13 $\boxed{18}$ Correct answer

+2 +3 +4 +5

SSBCrack EXAMS

What Will Come In Place Of Question Mark In The Following Series?

79, 87, ? , 89, 83

A. 80

B. 81

C. 82

D. 88

SSBCrack EXAMS

What Will Come In Place Of Question Mark In The Following Series?

79, 87, ? , 89, 83

A. 80

B. 81

C. 82

D. 88

(b) 79 87 $\boxed{81}$ 89 83

+8 −6 +8 −6

SSBCrack EXAMS

Find The Wrong Term In The Series

3, 8, 15, 24, 34, 48, 63.

A. 15

B. 24

C. 34

D. 63

SSBCrack EXAMS

Find The Wrong Term In The Series

3, 8, 15, 24, 34, 48, 63.

A. 15

B. 24

C. 34

D. 63

$$2^2 - 1,\ 3^2 - 1,\ 4^2 - 1,\ 5^2 - 1,\ 6^2 - 1$$

SSBCrack EXAMS

Complete The Series

Z, L, X, J, V, H, T, F, ___, _

A. D, R

B. R, D

C. D, D

D. R, R

SSBCrack EXAMS

Complete The Series

Z, L, X, J, V, H, T, F, __, _

A. D, R

B. R, D

C. D, D

D. R, R

(b) The given sequence consists of two series
(i) Z, X, V, T, __
(ii) L, J, H, F, __. Both consisting of alternate letters in the reverse order.
∴ Next term of (i) series = R, and
Next term of (ii) series = D

SSBCrack EXAMS

Which Sequence Of Letters When Placed At The Blanks One After Another Will Complete The Given Letter Series

b a a b – a b a – b b a – –

A. bbaa

B. aaaa

C. Abab

D. baba

SSBCrack EXAMS

Which Sequence Of Letters When Placed At The Blanks One After Another Will Complete The Given Letter Series

b a a b – a b a – b b a – –

A. bbaa

B. aaaa

C. Abab

D. **baba**

b a a b b a / b a a b b a / b a.

SSBCrack EXAMS

AZ, CX, FU, ...

A. IR

B. IV

C. JQ

D. KP

SSBCrack EXAMS

AZ, CX, FU, ...

A. IR

B. IV

C. JQ

D. KP

Alphabet	Opposite	Learn It
A	Z	AZHAR
B	Y	BOY
C	X	COX
D	W	DOWN
E	V	EVENING
F	U	FUN
G	T	G.T. ROAD
H	S	HIGH SCHOOL
I	R	IRAN
J	Q	JAQ
K	P	K.P. SIR
L	O	LOVE
M	N	MAN

SSBCrack EXAMS

EJO, TYD, INS, XCH, ?

A. NRW

B. MRW

C. MSX

D. NSX

SSBCrack EXAMS

EJO, TYD, INS, XCH, ?

A. NRW

B. MRW

C. MSX

D. NSX

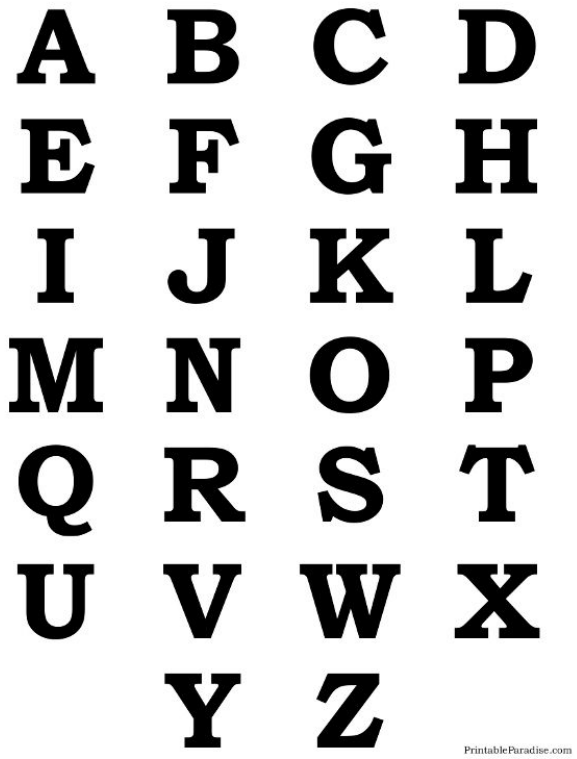

There Is A Gap Of Four Letters Between First And Second, Second And Third Letter Of Each Term. Also There Is A Gap Of 4 Letters Between The Last Letter Of A Term And The First Letter Of The Next Term.

SSBCrack EXAMS

DCXW, FEVU, HGTS, ...

A. LKPO

B. ABYZ

C. JIRQ

D. LMRS

SSBCrack EXAMS

DCXW, FEVU, HGTS, ...

A. LKPO

B. ABYZ

C. JIRQ

D. LMRS

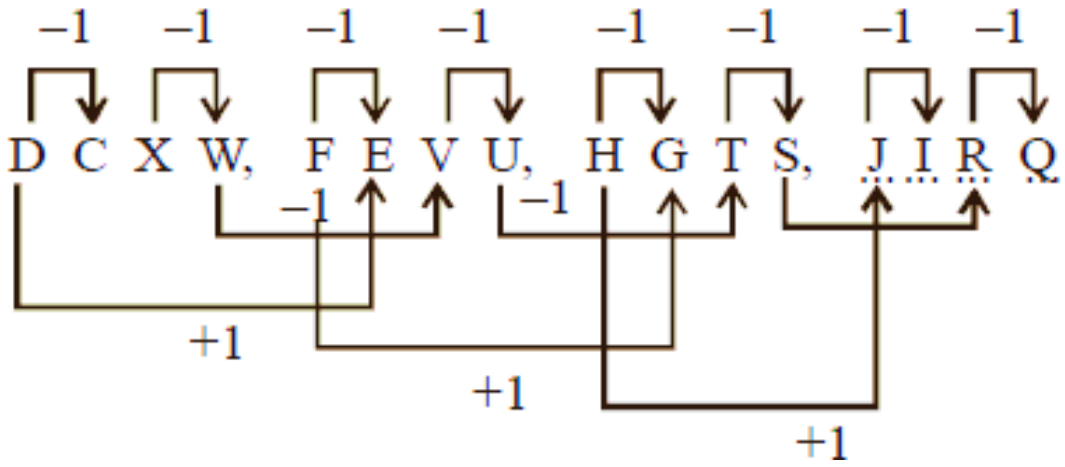

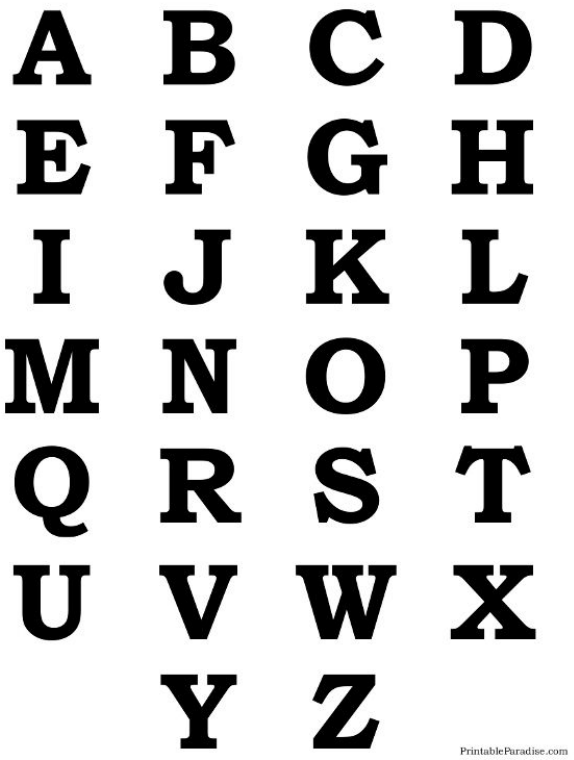

SSBCrack EXAMS

C, e, G, i, K....

A. O, K

B. m, O

C. k, M

D. M, k

SSBCrack EXAMS

C, e, G, i, K....

A. O, K

B. m, O

C. k, M

D. M, k

SSBCrack EXAMS

A L W B M X C N

A. V

B. W

C. Y

D. X

SSBCrack EXAMS

A L W B M X C N

A. V

B. W

C. Y

D. X

There are three alternate series.

A L W B M X C N Y

SSBCrack EXAMS

LAZ, NEX, PIV, ?

A. SLS

B. QNS

C. RMT

D. RMS

SSBCrack EXAMS

LAZ, NEX, PIV, ?

A. SLS

B. QNS

C. RMT

D. RMS

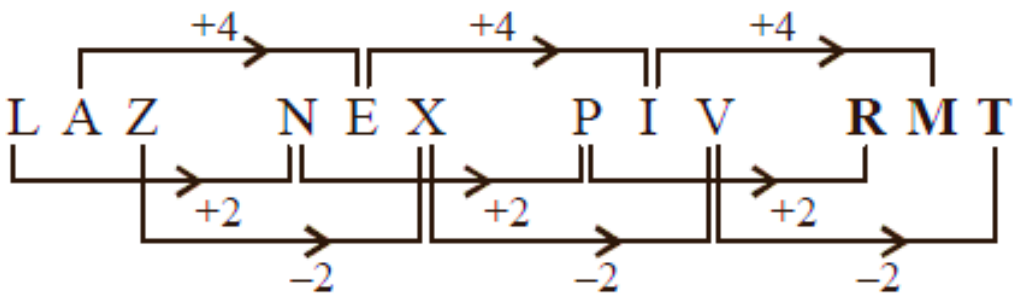

In the number **53261489**, if first and fifth digits interchange their positions, second and sixth digits interchange their positions and further changes keep going on in the same manner, then which digit will be 6th from the right in the rearrangement?

a) 8

b) 6

c) 4

d) 2

In the number **53261489**, if first and fifth digits interchange their positions, second and sixth digits interchange their positions and further changes keep going on in the same manner, then which digit will be 6th from the right in the rearrangement?

a) 8

b) 6

c) 4

d) 2

Ans(a)

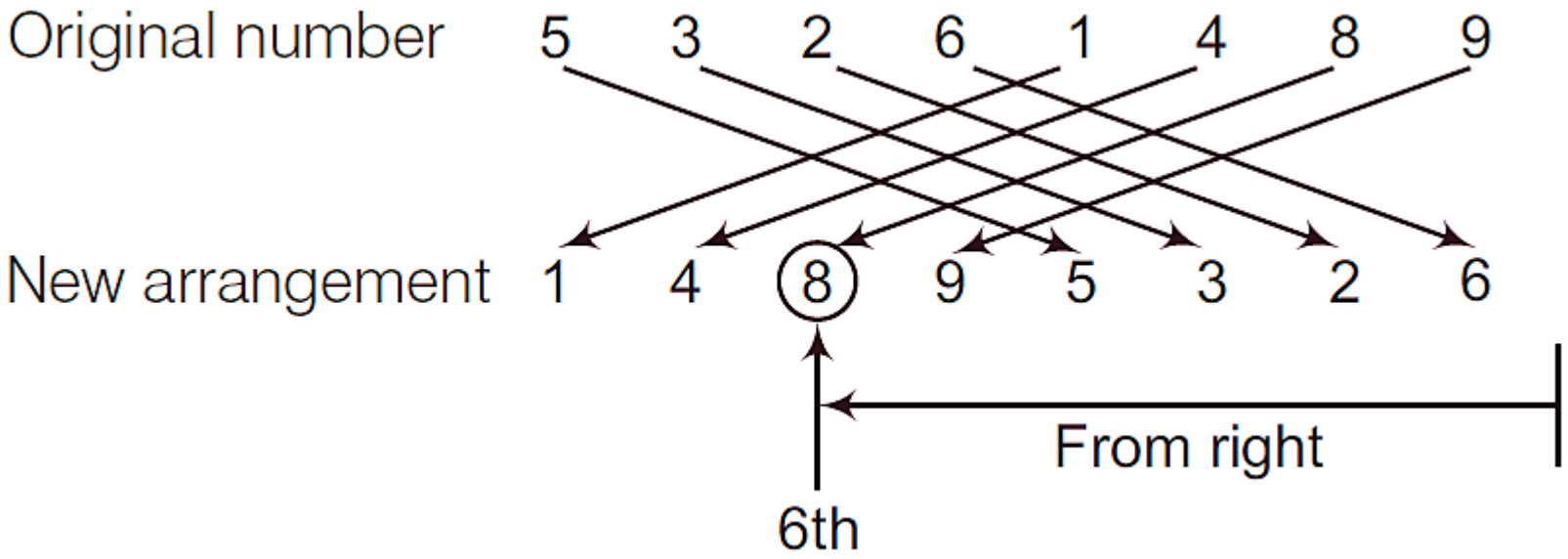

Which number has come maximum time in the following number series?

5 4 3 3 5 4 8 8 3 2 5 3 6 5 5

a) 5

b) 4

c) 3

d) 2

Which number has come maximum time in the following number series?

5 4 3 3 5 4 8 8 3 2 5 3 6 5 5

a) 5

b) 4

c) 3

d) 2

Ans(a)

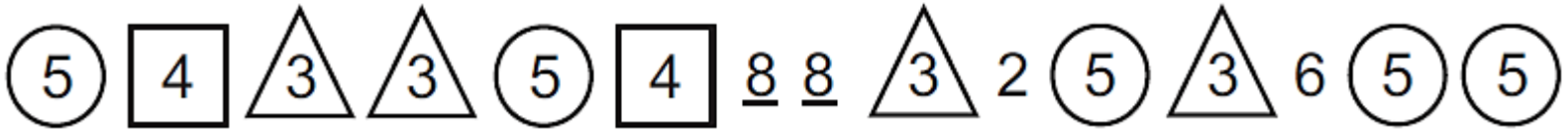

Vinay is taller than Hansika, Hansika is taller than Abhay, Aalok is taller than Ashok and Ashok is taller than Vinay. Who is the shortest in the group?

a) Aalok

b) Ashok

c) Hansika

d) Abhay

Vinay is taller than Hansika, Hansika is taller than Abhay, Aalok is taller than Ashok and Ashok is taller than Vinay. Who is the shortest in the group?

a) Aalok

b) Ashok

c) Hansika

d) Abhay

Ans(d)

In class of 45 students rank of Ayush is 15 from top, then rank of Ayush from bottom is

a) 30

b) 32

c) 31

d) 35

In class of 45 students rank of Ayush is 15 from top, then rank of Ayush from bottom is

a) 30

b) 32

c) 31

d) 35

Ans(c)

Sita is elder than Swapna. Lavanya is elder than Swapna but younger than Sita. Suvarna is younger than both Hari and Swapna, Swapna is elder than Hari. Who is the youngest?

(a) Sita

(b) Lavanya

(c) Suvarna

(d) Hari

Sita is elder than Swapna. Lavanya is elder than Swapna but younger than Sita. Suvarna is younger than both Hari and Swapna, Swapna is elder than Hari. Who is the youngest?

(a) Sita

(b) Lavanya

(c) Suvarna

(d) Hari

Ans: (c)

In a row of girls, Kamala is 9th from the left and Veena is 16th from the right. If they interchange their positions, Kamala becomes 25th from the left. How many girls are there in the row?

(a) 34

(b) 36

(c) 40

(d) 41

In a row of girls, Kamala is 9th from the left and Veena is 16th from the right. If they interchange their positions, Kamala becomes 25th from the left. How many girls are there in the row?

(a) 34

(b) 36

(c) 40

(d) 41

Ans: (c)

The product of the second and the third digit in which of the following numbers is the second highest?

821 547 452 935 368

(a) 547

(b) 935

(c) 368

(d) 452

The product of the second and the third digit in which of the following numbers is the second highest?

821 547 452 935 368

(a) 547

(b) 935

(c) 368

(d) 452

Ans: (a)

In a group of five districts, Akbarpur is smaller than Fatehpur, Dhanbad is bigger than Palamu and Bara Banki is bigger than Fatehpur but not as big as Palamu. Which district is the biggest?

(a) Akbarpur
(b) Fatehpur
(c) Dhanbad
(d) Palamu

In a group of five districts, Akbarpur is smaller than Fatehpur, Dhanbad is bigger than Palamu and Bara Banki is bigger than Fatehpur but not as big as Palamu. Which district is the biggest?

(a) Akbarpur

(b) Fatehpur

(c) Dhanbad

(d) Palamu

Ans: (c)

Satish read a book on Sunday. Sudha read that book one day prior to Anil but 4 days after Satish. On which day did Anil read the book?

(a) Friday

(b) Thursday

(c) Tuesday

(d) Saturday

Satish read a book on Sunday. Sudha read that book one day prior to Anil but 4 days after Satish. On which day did Anil read the book?

(a) Friday

(b) Thursday

(c) Tuesday

(d) Saturday

Ans: (a)

SSBCrack EXAMS

Which Of Following Letter Is 7th To Right Of 13th Letter From Left In A Forward Alphabet Series

A. R

B. T

C. V

D. W

SSBCrack EXAMS

Which Of Following Letter Is 7th To Right Of 13th Letter From Left In A Forward Alphabet Series

A. R

B. T

C. V

D. W

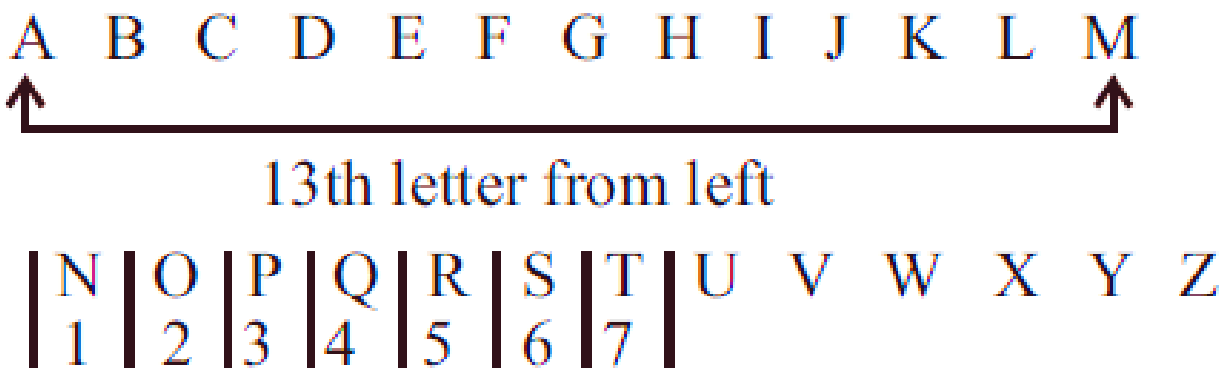

SSBCrack EXAMS

Which Of Following Words Will Come 2nd In The Dictionary

A. Name

B. Shame

C. Fame

D. Came

SSBCrack EXAMS

Which Of Following Words Will Come 2nd In The Dictionary

A. Name

B. Shame

C. Fame

D. Came

SSBCrack EXAMS

How Many Such Pairs Of Letters Are There In Word ‘IDEAL’ Each Of Which Has As Many Letters Between Them In Word As In English Alphabet

A. Nil

B. One

C. Two

D. Four

SSBCrack EXAMS

How Many Such Pairs Of Letters Are There In Word 'IDEAL' Each Of Which Has As Many Letters Between Them In Word As In English Alphabet

A. Nil

B. One

C. Two

D. Four

(b)

9	4	5	1	12
I	D	E	A	L

$\Rightarrow$ DE

Here, we observe that in the above word, only 'DE' is a letter pair each of which has as many letters between them in the word as in the English alphabet. Hence, number of required letter pair is One

SSBCrack EXAMS

How Many Three - Letter Meaningful Words Can Be Formed From The Word TEAR Beginning With ‘A’ Without Repeating Any Letter Within That Word?

A. One

B. Three

C. Five

D. Two

E. None of these

SSBCrack EXAMS

How Many Three - Letter Meaningful Words Can Be Formed From The Word TEAR Beginning With 'A' Without Repeating Any Letter Within That Word?

A. One

B. Three

C. Five

D. Two

E. None of these

Meaningful words are : ARE, ART, ATE

SSBCrack EXAMS

How Many Pairs Of Letters Are There In Word ‘TABLE’ Each Of Which Has As Many Letters Between Them In Word, As They Have Between Them In English Alphabet

A. Three

B. Two

C. One

D. Four

SSBCrack EXAMS

How Many Pairs Of Letters Are There In Word ‘TABLE’ Each Of Which Has As Many Letters Between Them In Word, As They Have Between Them In English Alphabet

A. Three

B. Two

C. One

D. Four

SSBCrack EXAMS

From Given Alternatives, Select Word Which Can Be Formed Using Letters Of Given Word. REMEMBERING

A. NEGRO

B. AGREE

C. RAIN

D. GREEN

SSBCrack EXAMS

From Given Alternatives, Select Word Which Can Be Formed Using Letters Of Given Word. REMEMBERING

A. NEGRO

B. AGREE

C. RAIN

D. GREEN

SSBCrack EXAMS

In This Question, A Word Has Been Given Following By Four Other Words, One Of Which Can Not Be Formed By Using The Letters Of The Given Word. Find This Word.

NOMENCLATURE

A. CLEAN

B. MENTAL

C. NATURE

D. RETIRE

SSBCrack EXAMS

In This Question, A Word Has Been Given Following By Four Other Words, One Of Which Can Not Be Formed By Using The Letters Of The Given Word. Find This Word.

NOMENCLATURE

A. CLEAN

B. MENTAL

C. NATURE

D. RETIRE

SSBCrack EXAMS

From Given Alternatives Select Word Which Can Be Formed Using The Letters Of The Given Word

STRANGULATION

A. TRIANGLE

B. GARLAND

C. ROASTING

D. TRAUMA

SSBCrack EXAMS

From Given Alternatives Select Word Which Cannot Be Formed Using The Letters Of The Given Word

STRANGULATION

A. TRIANGLE

B. GARLAND

C. ROASTING

D. TRAUMA

SSBCrack EXAMS

CONTROVERSY

A. RIVER

B. STORY

C. OTHER

D. YOURS

SSBCrack EXAMS

CONTROVERSY

A. RIVER

B. STORY

C. OTHER

D. YOURS

SSBCrack EXAMS

RATIONALISATION

A. SENSATION

B. ALTERATION

C. TRANSITION

D. INTERNAL

SSBCrack EXAMS

RATIONALISATION

A. SENSATION

B. ALTERATION

C. **TRANSITION**

D. INTERNAL

SSBCrack EXAMS

Choose The Odd Pair Of Letters From The Given List.

A. PQT

B. DEH

C. UVY

D. IJN

SSBCrack EXAMS

Choose The Odd Pair Of Letters From The Given List.

A. PQT

B. DEH

C. UVY

D. IJN

Option D Has A Three-letter Gap Between The Second And Third Letters, Separating Them From The Rest Of The Letters. The Other Three Options Have A Two-letter Gap Between The Second And Third Letters.

SSBCrack EXAMS

Choose The Odd Word From The Given List.

A. C.V. Raman

B. B. Acharya Kripalani

C. C. Radhakrishnan

D. D. Rajagopalachari

SSBCrack EXAMS

Choose The Odd Word From The Given List.

A. C.V. Raman

B. B. Acharya Kripalani

C. C. Radhakrishnan

D. D. Rajagopalachari

SSBCrack EXAMS

Choose The Unusual Word From The Below List.

A. Granite

B. Basalt

C. Pumice

D. Sandstone

SSBCrack EXAMS

Choose The Unusual Word From The Below List.

A. Granite

B. Basalt

C. Pumice

D. Sandstone

Sandstone Is A Sedimentary Rock, While The Others Are Igneous Rocks Created By The Cooling Of Magma.

SSBCrack EXAMS

Choose The Word Which Is Different From The Rest

A. Cap

B. Turban

C. Helmet

D. Veil

SSBCrack EXAMS

Choose The Word Which Is Different From The Rest

A. Cap

B. Turban

C. Helmet

D. Veil

SSBCrack EXAMS

Pick The Odd Word From The Given List.

A. Lamprey

B. Rhea

C. Bass

D. Trout

SSBCrack EXAMS

Pick The Odd Word From The Given List.

A. Lamprey

B. Rhea

C. Bass

D. Trout

All The Others Except Rhea, Are Names Of Fishes.

SSBCrack EXAMS

AFCAT Exam Online Coaching 2024

AFCAT 2024: 👩‍🏫 Live Classes ▶️ In-Depth Lectures 📖 Study Notes ✍️ Mock Tests 📰 Current Affairs ⚔️ Defence Current Affairs.

★★★★★ 5.0 (147)

Content 20

Search in bundle

FILTER BY TYPE

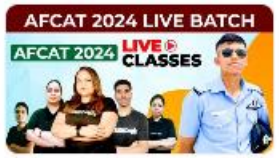

AFCAT 2 2024 Live Batch - 1

Course • 221 Lessons 1 Trial

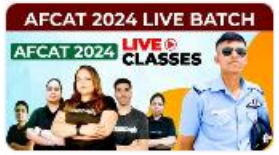

AFCAT 1 2024 Live Batch - 2

Course • 148 Lessons 2 Trials

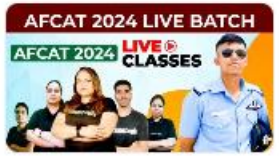

AFCAT 1 2024 Live Batch - 1

Course • 376 Lessons 1 Trial

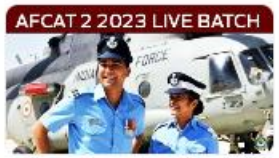

AFCAT 2 2023 Live Batch

Course • 924 Lessons 3 Trials

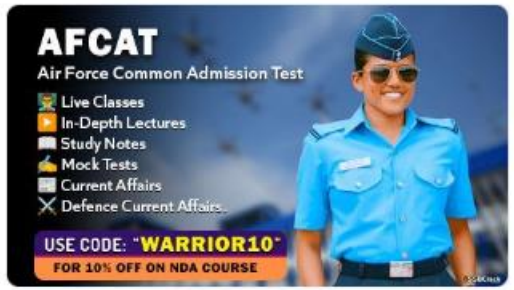

365 Days validity

₹ 5,999 ~~₹ 7,999~~ 25% OFF

BUY BUNDLE | START A FREE TRIAL

What's included

20 Courses

Other Pricing Plans

Only for AFCAT 2 2024

180 Days Validity

Details

₹4,999 ~~₹5,999~~ 17% off

BUY NOW

SSBCrack EXAMS

Choose from our Courses

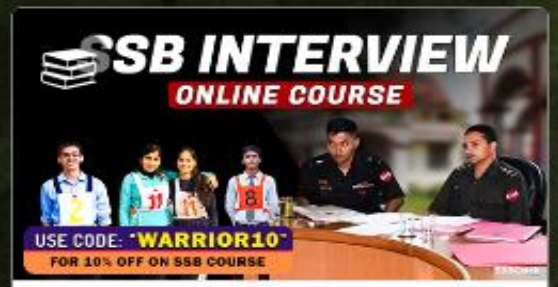

SSB Interview Online Course 2022 - 2023

19 courses ~~₹9999~~ ₹6999

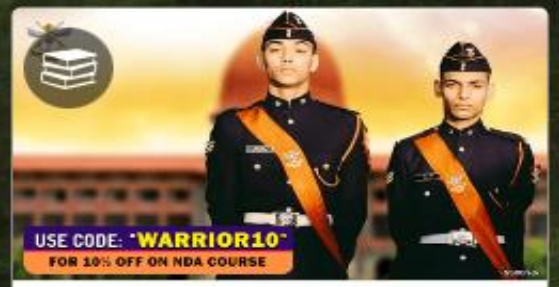

NDA Exam Online Course 2023 - 2024

24 courses ~~₹7999~~ ₹5999

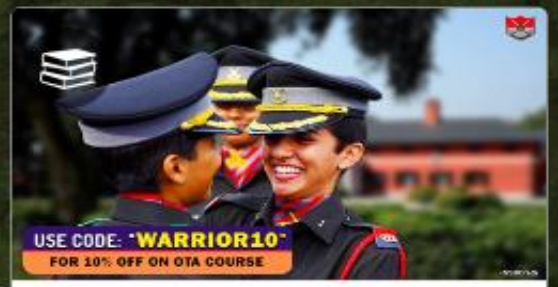

CDS OTA Exam Online Course 2023 - 2024

23 courses ~~₹7499~~ ₹5499

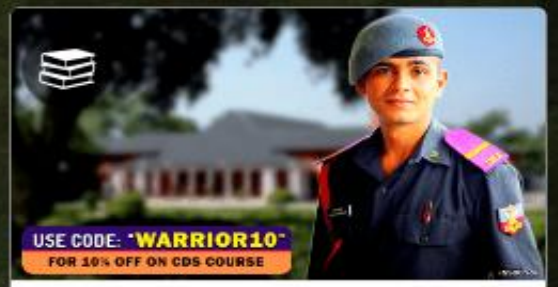

CDS Exam Online Course 2023 - 2024

24 courses ~~₹7999~~ ₹5999

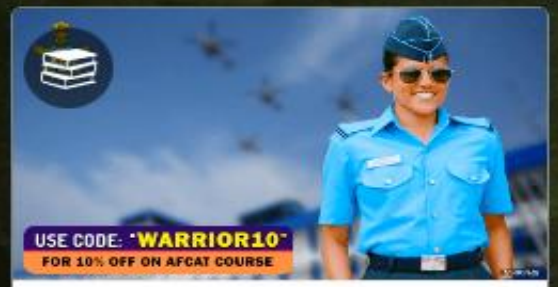

AFCAT Exam Online Course 2023 - 2024

24 courses ~~₹7999~~ ₹5999

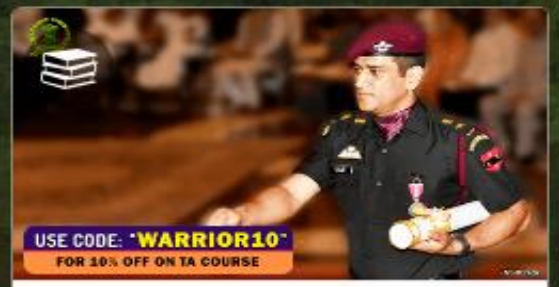

Territorial Army Exam Online Course 2022 -2023

26 courses ~~₹4999~~ ₹3999

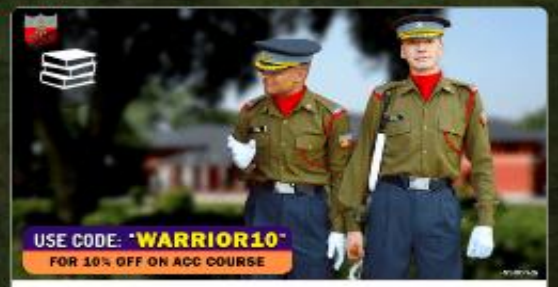

ACC Exam Online Course 2023 - 2024

27 courses ~~₹5999~~ ₹4999

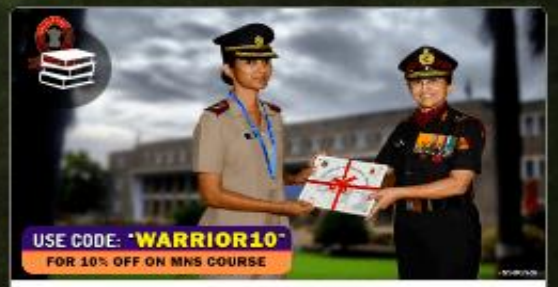

MNS Exam Online Course 2023 - 2024

24 courses ~~₹4999~~ ₹3999

View All

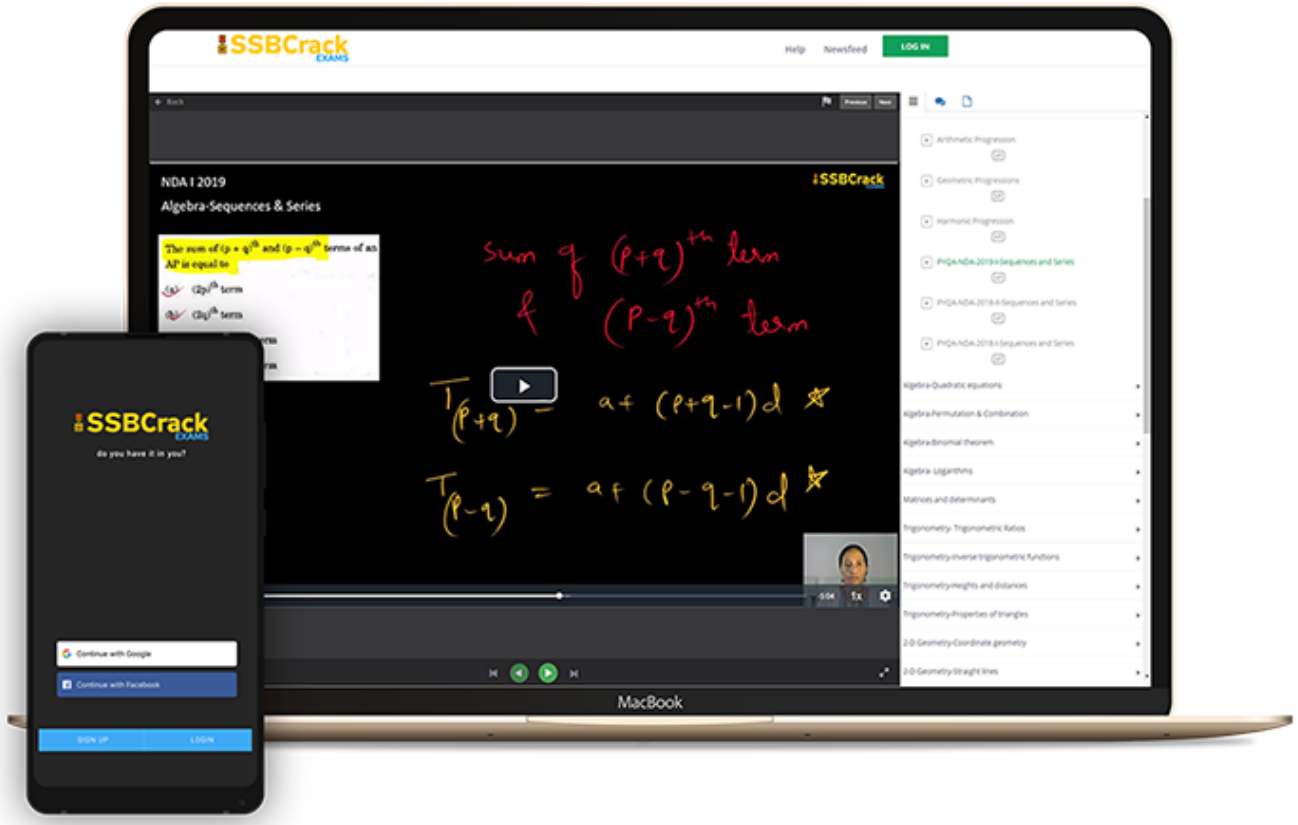

SSBCrack EXAMS

India's Most Popular Portal for Defence Exam Preparation

www.ssbcrackexams.com

CODE: WARRIOR10

get an extra 10% off on all courses

GET IT ON Google Play

Get it on Windows 10

AFCAT 2 2024

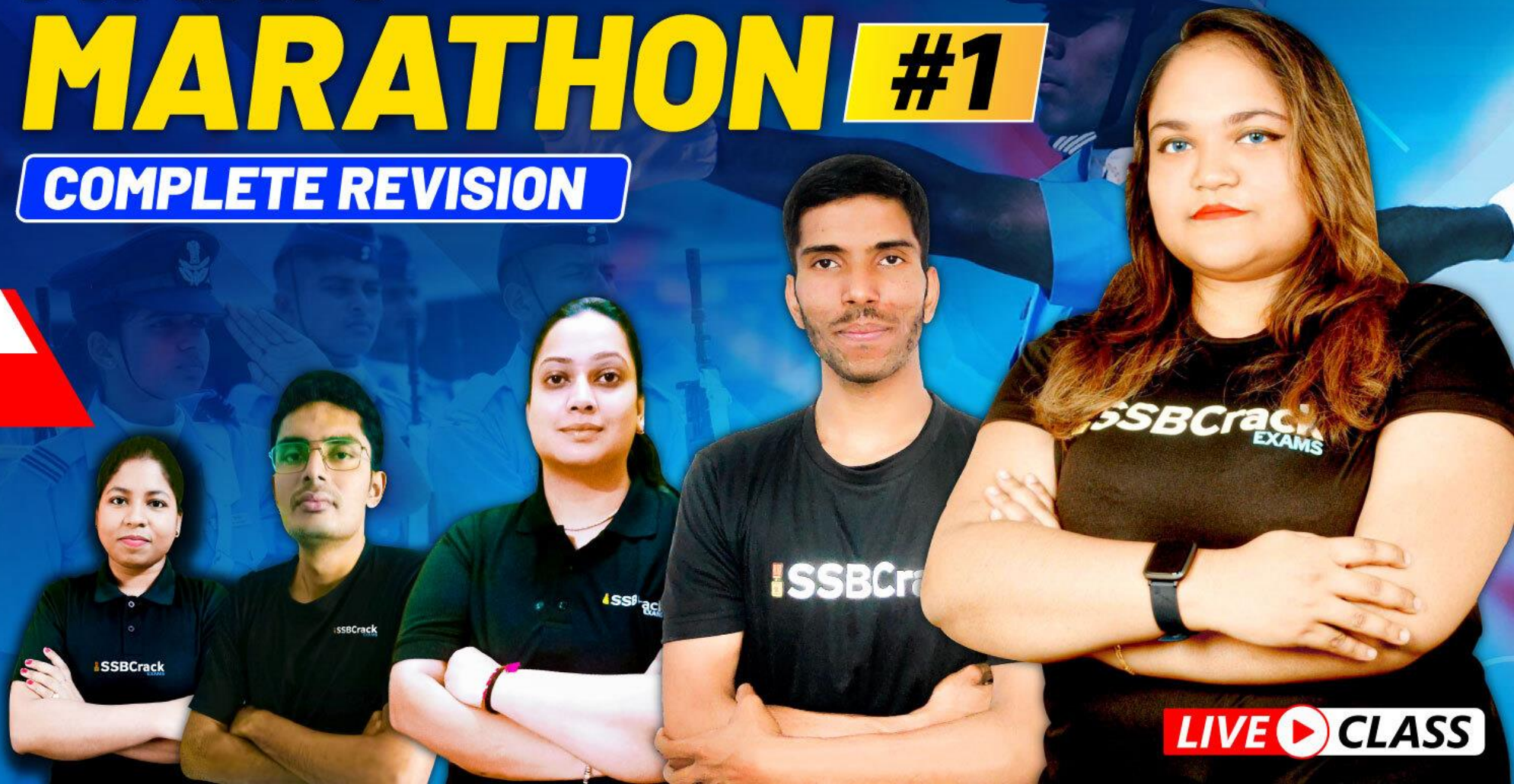

MAHA MARATHON #1

COMPLETE REVISION

5TH AUG 2024

1 PM TO 5 PM

LIVE CLASS

SSBCrack EXAMS

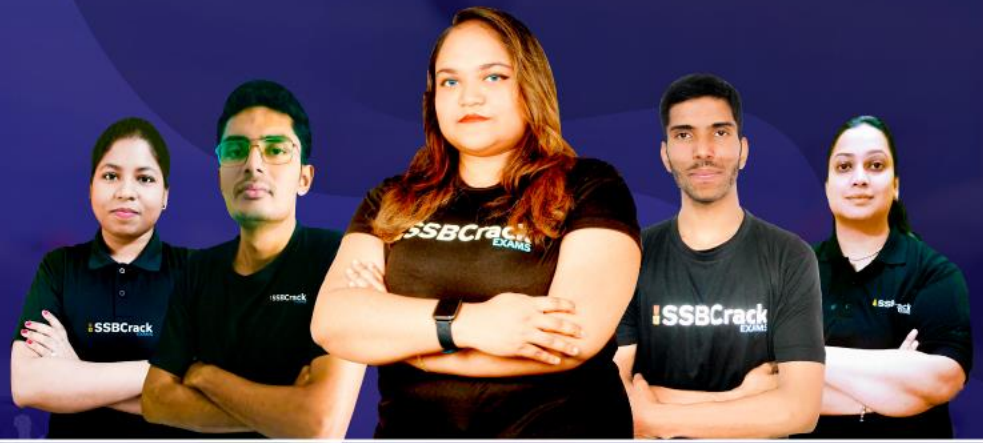

AFCAT 2 2024

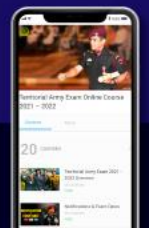

MAHA MARATHON

05 TO 08 AUG 2024

01 PM TO 02 PM
REASONING - RUBY MA'AM

02 PM TO 03 PM
ENGLISH - ANURADHA MA'AM

03 PM TO 04 PM
STATIC GK - DIVYANSHU SIR

04 PM TO 05 PM
MATHS - NAVJYOTI SIR

CALL US: 080-69185400

GET IT ON Google Play | DOWNLOAD THE APP NOW

SSBCrack EXAMS

AFCAT Exam Online Coaching 2024

AFCAT 2024: 👩‍🏫 Live Classes ▶️ In-Depth Lectures 📖 Study Notes ✍️ Mock Tests 📰 Current Affairs ⚔️ Defence Current Affairs.

★★★★★ 5.0 (147)

Content 20

Search in bundle

FILTER BY TYPE

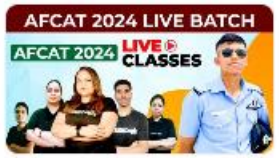

AFCAT 2 2024 Live Batch - 1

Course • 221 Lessons 1 Trial

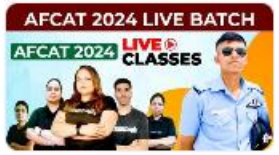

AFCAT 1 2024 Live Batch - 2

Course • 148 Lessons 2 Trials

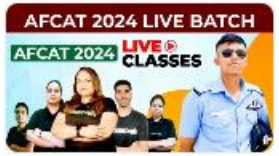

AFCAT 1 2024 Live Batch - 1

Course • 376 Lessons 1 Trial

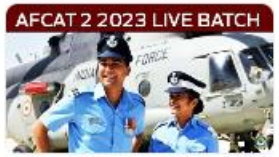

AFCAT 2 2023 Live Batch

Course • 924 Lessons 3 Trials

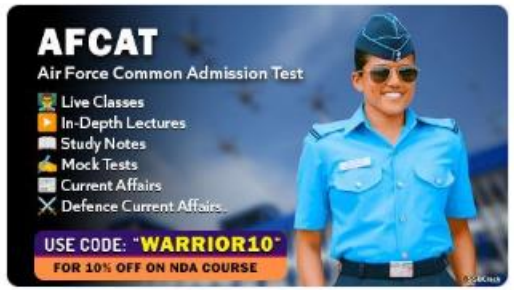

365 Days validity

₹ 5,999 ~~₹ 7,999~~ 25% OFF

BUY BUNDLE | START A FREE TRIAL

What's included

20 Courses

Other Pricing Plans

Only for AFCAT 2 2024

180 Days Validity

Details

₹4,999 ~~₹5,999~~ 17% off

BUY NOW

SSBCrack EXAMS

Choose from our Courses

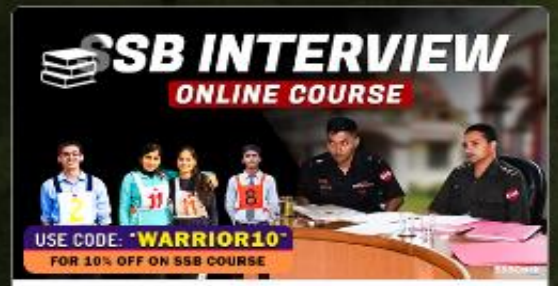

SSB Interview Online Course 2022 - 2023

19 courses ~~₹9999~~ ₹6999

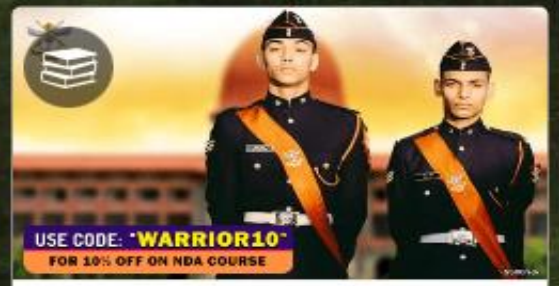

NDA Exam Online Course 2023 - 2024

24 courses ~~₹7999~~ ₹5999

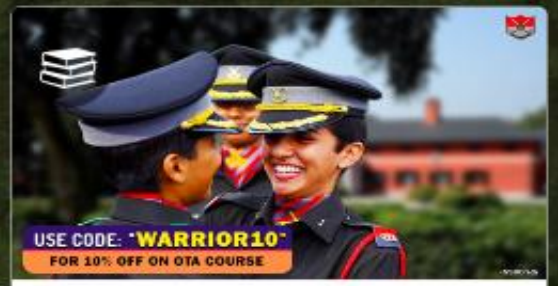

CDS OTA Exam Online Course 2023 - 2024

23 courses ~~₹7499~~ ₹5499

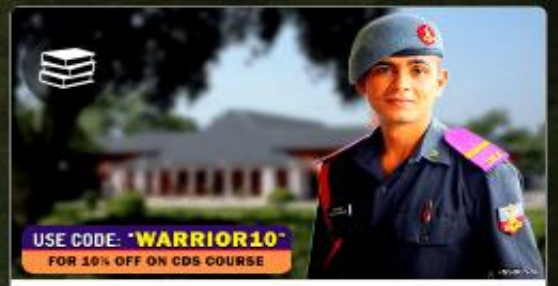

CDS Exam Online Course 2023 - 2024

24 courses ~~₹7999~~ ₹5999

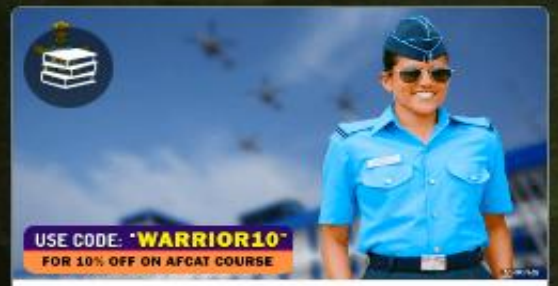

AFCAT Exam Online Course 2023 - 2024

24 courses ~~₹7999~~ ₹5999

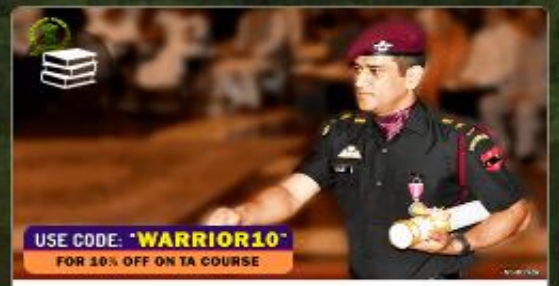

Territorial Army Exam Online Course 2022 -2023

26 courses ~~₹4999~~ ₹3999

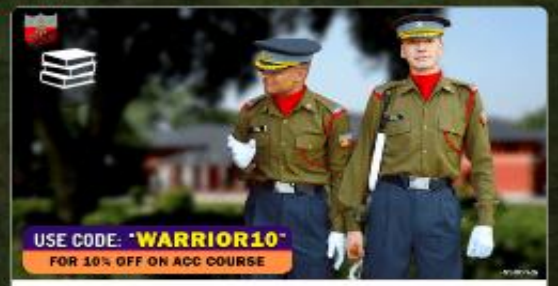

ACC Exam Online Course 2023 - 2024

27 courses ~~₹5999~~ ₹4999

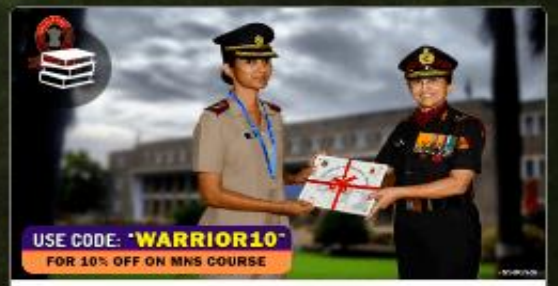

MNS Exam Online Course 2023 - 2024

24 courses ~~₹4999~~ ₹3999

View All

SSBCrack EXAMS

India's Most Popular Portal for Defence Exam Preparation

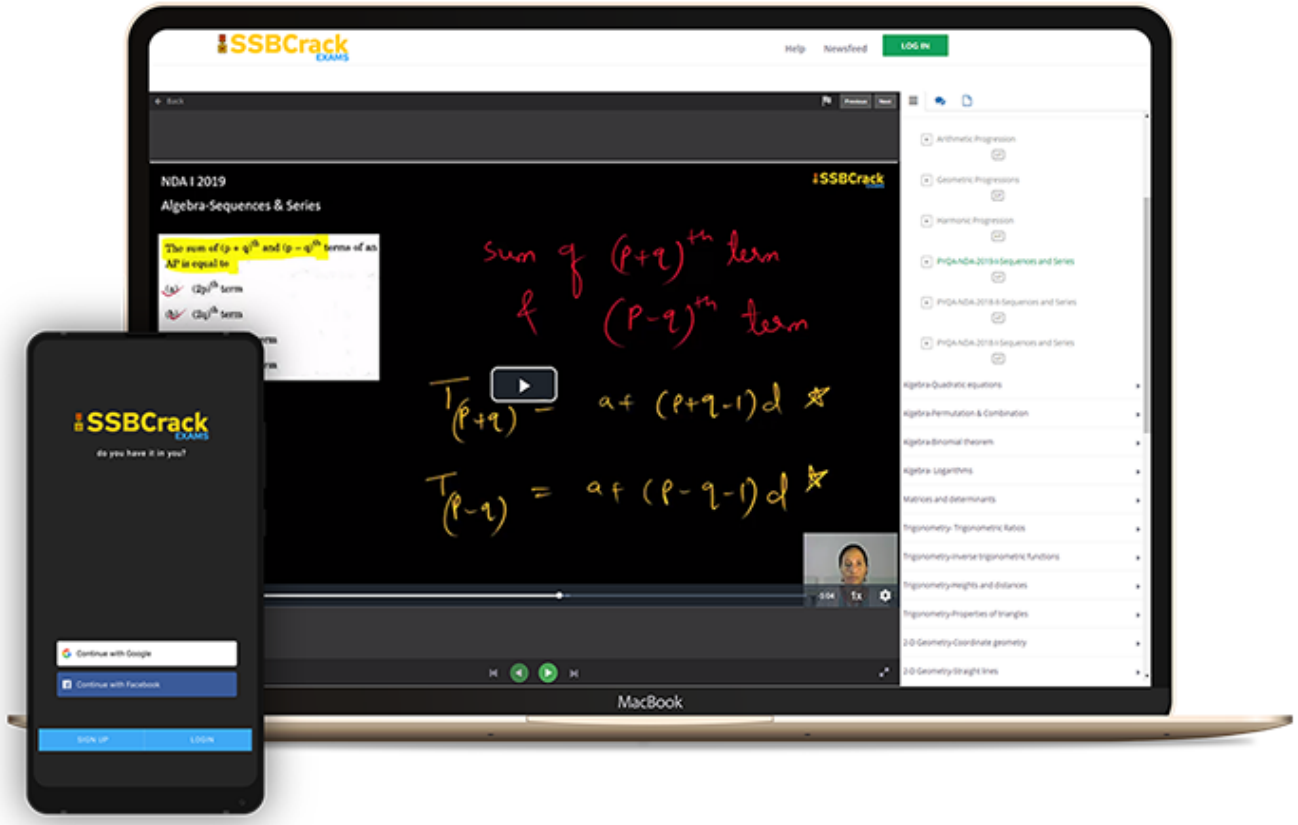

www.ssbcrackexams.com

CODE: WARRIOR10

get an extra 10% off on all courses

GET IT ON Google Play

Get it on Windows 10

SSBCrack EXAMS

DIRECTIONS

In each of the question part, find out which part has an error. If there is no mistake, the answer is 'No error'.

SSBCrack EXAMS

Q. He is representing (a)/ my constituency (b)/ for the last five years. (c)/ No error (d)

0:20

SSBCrack EXAMS

Q. He is representing (a)/ my constituency (b)/ for the last five years. (c)/ No error (d)

Ans. (a)

SSBCrack EXAMS

Q. I am waiting (a)/ for my friend (b)/ since this morning. (c)/ No error (d)

0:20

SSBCrack EXAMS

Q. I am waiting (a)/ for my friend (b)/ since this morning. (c)/ No error (d)

Ans. (a)

SSBCrack EXAMS

Q. My detailed statement (a)/ is respectively (b)/ submitted. (c)/ No error (d)

0:20

SSBCrack EXAMS

Q. My detailed statement (a)/ is respectively (b)/ submitted. (c)/ No error (d)

Ans. (b)

SSBCrack EXAMS

Q. Speech was given (a)/ to man to (b)/ conseal his thoughts. (c)/ No Error (d)

0:20

SSBCrack EXAMS

Q. Speech was given (a)/ to man to (b)/ conseal his thoughts. (c)/ No Error (d)

Ans. (c)

SSBCrack EXAMS

Q. The Management Committee (a)/ was divided (b)/ in their opinion. (c)/ No Error (d)

0:20

SSBCrack EXAMS

Q. The Management Committee (a)/ was divided (b)/ in their opinion. (c)/ No Error (d)

Ans. (b)

SSBCrack EXAMS

Q. It is not (a)/ such a pretty place (b)/ that I had expected. (c)/ No Error (d)

0:20

SSBCrack EXAMS

Q. It is not (a)/ such a pretty place (b)/ that I had expected. (c)/ No Error (d)

Ans. (c)

SSBCrack EXAMS

DIRECTIONS

In the following questions, choose the correct synonym.

SSBCrack EXAMS

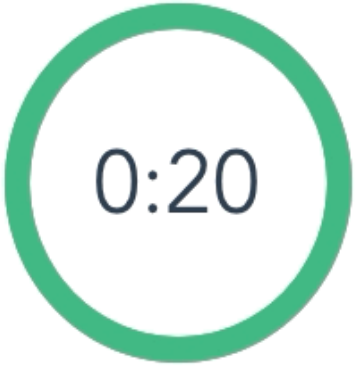

Q. Vociferous

(a) Violent

(b) Loud

(c) Secret

(d) True

SSBCrack EXAMS

Q. Vociferous

(a) Violent

(b) Loud

(c) Secret

(d) True

Ans. (b)

SSBCrack EXAMS

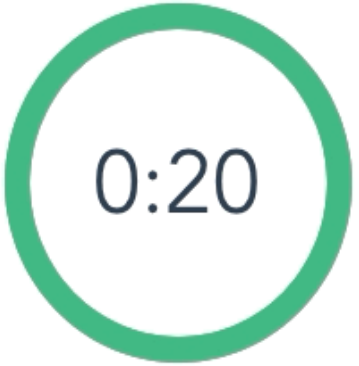

Q. Perspicuous

(a) Relevant

(b) Precise

(c) Brief

(d) Clear

SSBCrack EXAMS

Q. Perspicuous

(a) Relevant

(b) Precise

(c) Brief

(d) Clear

Ans. (d)

SSBCrack EXAMS

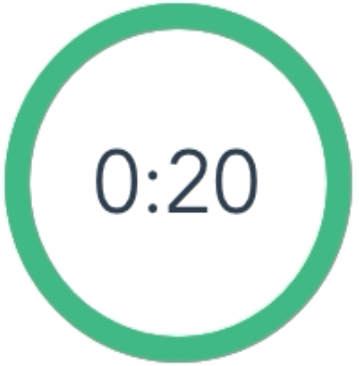

Q. Prodigal

(a) Exclusive

(b) Productive

(c) Lavish

(d) Carefree

SSBCrack EXAMS

Q. Prodigal

(a) Exclusive

(b) Productive

(c) Lavish

(d) Carefree

Ans. (c)

SSBCrack EXAMS

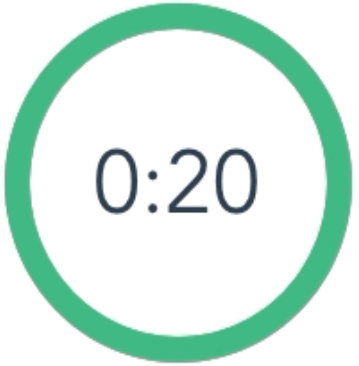

Q. Intrepid

(a) Hesitant

(b) Fearless

(c) Extrovert

(d) Rash

SSBCrack EXAMS

Q. Intrepid

(a) Hesitant

(b) Fearless

(c) Extrovert

(d) Rash

Ans. (b)

SSBCrack EXAMS

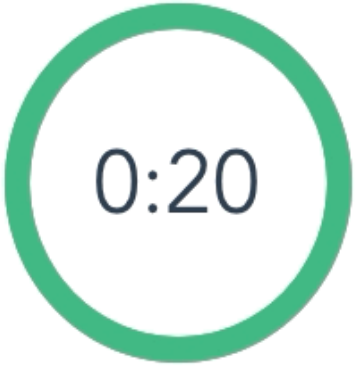

Q. Infamy

(a) Notoriety

(b) Glory

(c) Integrity

(d) Familiarity

SSBCrack EXAMS

Q. Infamy

(a) Notoriety

(b) Glory

(c) Integrity

(d) Familiarity

Ans. (a)

SSBCrack EXAMS

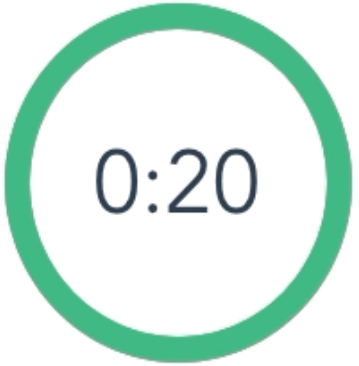

Q. Barren

(a) Good

(b) Wholesome

(c) Unproductive

(d) Profitable

SSBCrack EXAMS

Q. Barren

(a) Good

(b) Wholesome

(c) Unproductive

(d) Profitable

Ans. (c)

SSBCrack EXAMS

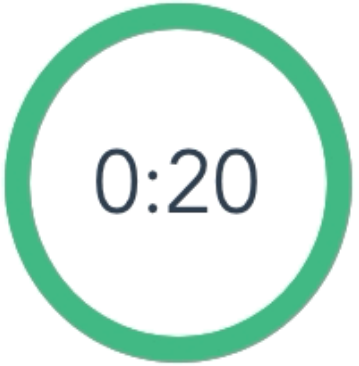

Q. Accrue

(a) Accumulate

(b) Accommodate

(c) Loss

(d) Suffice

SSBCrack EXAMS

Q. Accrue

(a) Accumulate

(b) Accommodate

(c) Loss

(d) Suffice

Ans. (a)

SSBCrack EXAMS

DIRECTIONS

In the following questions, choose the correct antonym.

SSBCrack EXAMS

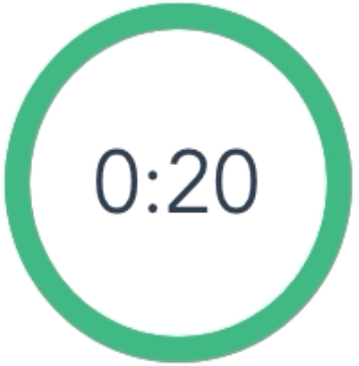

Q. Supplicate

(a) Short of supply

(b) To be arrogant

(c) To be tolerant

(d) To fall on lean days

SSBCrack EXAMS

Q. Supplicate

(a) Short of supply

(b) To be arrogant

(c) To be tolerant

(d) To fall on lean days

Ans. (b)

SSBCrack EXAMS

Q. Vacillate

(a) amplify

(b) stimulate

(c) consistent

(d) eradicate

0:20

SSBCrack EXAMS

Q. Vacillate

(a) amplify

(b) stimulate

(c) consistent

(d) eradicate

Ans. (c)

SSBCrack EXAMS

Q. Indict

(a) condemn

(b) reprimand

(c) acquit

(d) allege

0:20

SSBCrack EXAMS

Q. Indict

(a) condemn

(b) reprimand

(c) acquit

(d) allege

Ans. (c)

SSBCrack EXAMS

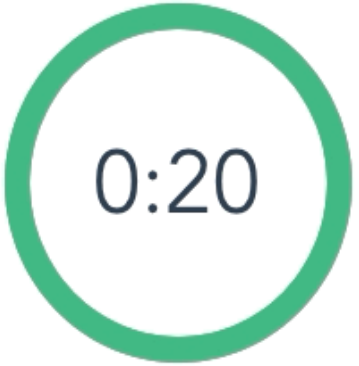

Q. Procrastinate

(a) To be prompt

(b) To adjudicate

(c) To teach

(d) To help others

SSBCrack EXAMS

Q. Procrastinate

(a) To be prompt

(b) To adjudicate

(c) To teach

(d) To help others

Ans. (a)

SSBCrack EXAMS

Q. Diminutive

(a) enlarged

(b) bright

(c) small

(d) admonitory

0:20

SSBCrack EXAMS

Q. Diminutive

(a) enlarged

(b) bright

(c) small

(d) admonitory

Ans. (a)

SSBCrack EXAMS

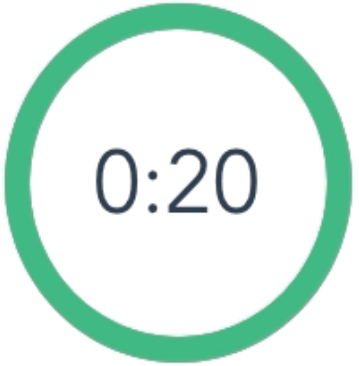

Q. Verbose

(a) laconic

(b) talkative

(c) vent

(d) suspense

SSBCrack EXAMS

Q. Verbose

(a) laconic

(b) talkative

(c) vent

(d) suspense

Ans. (a)

SSBCrack EXAMS

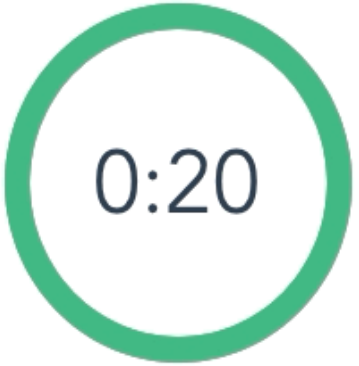

Q. Chimerical

(a) numerical

(b) real

(c) obvious

(d) heavenly

SSBCrack EXAMS

Q. Chimerical

(a) numerical

(b) real

(c) obvious

(d) heavenly

Ans. (b)

SSBCrack EXAMS

DIRECTIONS

Choose the alternative which best expresses the meaning of the Idiom/ Phrase that is your answer.

SSBCrack EXAMS

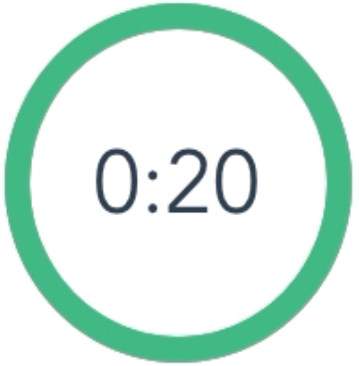

Q. To smell a rat

(a) to suspect a trick

(b) to misunderstand

(c) to see hidden meaning

(d) to smell a bad smell

SSBCrack EXAMS

Q. To smell a rat

(a) to suspect a trick

(b) to misunderstand

(c) to see hidden meaning

(d) to smell a bad smell

Ans. (a)

SSBCrack EXAMS

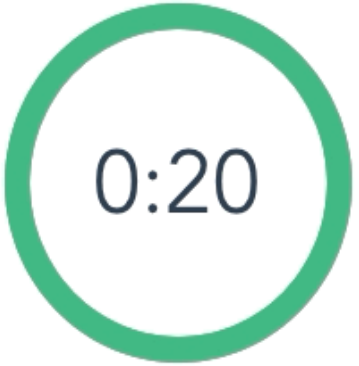

Q. Child's play

(a) Childish behaviour

(b) Meaningless game

(c) Something very easily done

(d) Pleasant act

SSBCrack EXAMS

Q. Child's play

(a) Childish behaviour

(b) Meaningless game

(c) Something very easily done

(d) Pleasant act

Ans. (c)

SSBCrack EXAMS

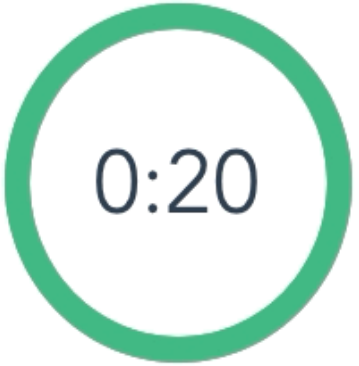

Q. Putting the cart before the horse

(a) doing a thing in the wrong way

(b) doing a thing in the right way

(c) committing a great crime

(d) doing things meticulously

SSBCrack EXAMS

Q. Putting the cart before the horse

(a) doing a thing in the wrong way

(b) doing a thing in the right way

(c) committing a great crime

(d) doing things meticulously

Ans. (a)

SSBCrack EXAMS

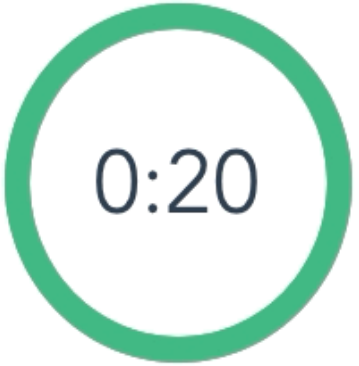

Q. Out of the woods

(a) To cross the woodland

(b) To come out of a jungle

(c) To be out of a danger

(d) To be made of wood

SSBCrack EXAMS

Q. Out of the woods

(a) To cross the woodland

(b) To come out of a jungle

(c) To be out of a danger

(d) To be made of wood

Ans. (c)

SSBCrack EXAMS

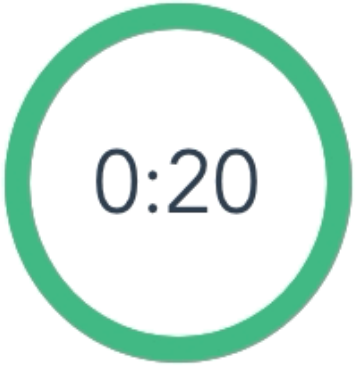

Q. Egg on

(a) urge

(b) dampen

(c) hinder

(d) discourage

SSBCrack EXAMS

Q. Egg on

(a) urge

(b) dampen

(c) hinder

(d) discourage

Ans. (a)

SSBCrack EXAMS

Q. Paying through the nose

(a) paying less than necessary

(b) paying too much

(c) paying the right amount

(d) paying reluctantly

0:20

SSBCrack EXAMS

Q. Paying through the nose

(a) paying less than necessary

(b) paying too much

(c) paying the right amount

(d) paying reluctantly

Ans. (b)

SSBCrack EXAMS

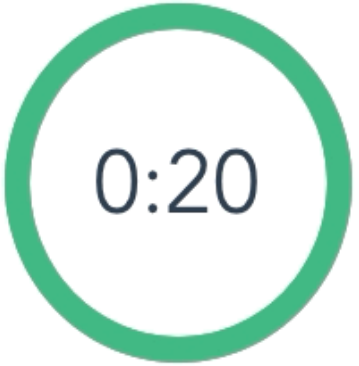

Q. To show a clean pair of heels

(a) To hide

(b) To escape

(c) To pursue

(d) To follow

SSBCrack EXAMS

Q. To show a clean pair of heels

(a) To hide

(b) To escape

(c) To pursue

(d) To follow

Ans. (b)

SSBCrack EXAMS

DIRECTIONS

In the following questions, the sentence given with blank to be filled in with an appropriate word. Select the correct alternative out of the four and indicate it by selecting the appropriate option.

SSBCrack EXAMS

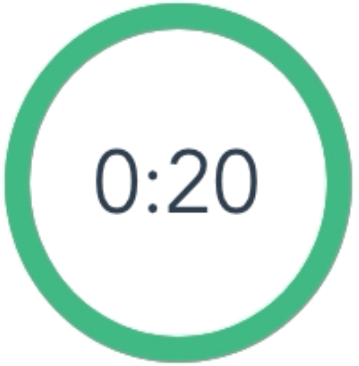

Q. The deserted garden was infested _____ weeds.

(a) for

(b) into

(c) on

(d) with

SSBCrack EXAMS

Q. The deserted garden was infested _____ weeds.

(a) for

(b) into

(c) on

(d) with

Ans. (d)

SSBCrack EXAMS

Q. Making pies and cakes _____ Mrs. Reddy's specialty.

(a) are

(b) were

(c) is

(d) has

0:20

SSBCrack EXAMS

Q. Making pies and cakes _____ Mrs. Reddy's specialty.

(a) are

(b) were

(c) is

(d) has

Ans. (c)

SSBCrack EXAMS

Q. You must _____ your career with all seriousness.

(a) follow

(b) complete

(c) direct

(d) pursue

0:20

SSBCrack EXAMS

Q. You must _____ your career with all seriousness.

(a) follow

(b) complete

(c) direct

(d) pursue

Ans. (d)

SSBCrack EXAMS

Q. It was customary _____ devotees going to that temple to take a bath in the nearby tank first.

(a) with

(b) on

(c) for

(d) about

0:20

SSBCrack EXAMS

Q. It was customary _____ devotees going to that temple to take a bath in the nearby tank first.

(a) with

(b) on

(c) for

(d) about

Ans. (c)

SSBCrack EXAMS

Q. The teacher warned the students to desist _____ making noise.

(a) from

(b) about

(c) with

(d) by

0:20

SSBCrack EXAMS

Q. The teacher warned the students to desist _____ making noise.

(a) from

(b) about

(c) with

(d) by

Ans. (a)

SSBCrack EXAMS

Q. I doubt whether the accommodation in that place is adequate _____ our needs.

(a) according to

(b) with

(c) for

(d) against

0:20

SSBCrack EXAMS

Q. I doubt whether the accommodation in that place is adequate _____ our needs.

(a) according to

(b) with

(c) for

(d) against

Ans. (c)

SSBCrack EXAMS

DIRECTIONS

In these questions, in the following passage some of the words have been left out. Read the passage carefully and choose the correct out of four alternatives.

SSBCrack EXAMS

We know that the average depth of the sea is about two and a half miles, but in a few places it is very deep indeed—over six miles. The air presses upon our bodies with a weight of about fifteen pounds to the square inch at __(1)__We are used to this air pressure and ___(2)___ not notice it. In the sea this ___(3)___ is doubled at a depth of thirty-five feet, and it ___(4)___ at this rate for greater depths. In the great deeps off the Philippine Islands, a man would be squeezed and utterly crushed by a pressure of __(5)__ tons per square inch.

1. (a) sea-water (b) sea-level (c) sea-bed (d) seashore

0:20

SSBCrack EXAMS

We know that the average depth of the sea is about two and a half miles, but in a few places it is very deep indeed—over six miles. The air presses upon our bodies with a weight of about fifteen pounds to the square inch at __(1)__We are used to this air pressure and ___(2)___ not notice it. In the sea this ___(3)___ is doubled at a depth of thirty-five feet, and it ___(4)___ at this rate for greater depths. In the great deeps off the Philippine Islands, a man would be squeezed and utterly crushed by a pressure of __(5)__ tons per square inch.

1. (a) sea-water (b) sea-level (c) sea-bed (d) seashore

Ans. (b)

SSBCrack EXAMS

We know that the average depth of the sea is about two and a half miles, but in a few places it is very deep indeed—over six miles. The air presses upon our bodies with a weight of about fifteen pounds to the square inch at __(1)__We are used to this air pressure and ___(2)___ not notice it. In the sea this ___(3)___ is doubled at a depth of thirty-five feet, and it ___(4)___ at this rate for greater depths. In the great deeps off the Philippine Islands, a man would be squeezed and utterly crushed by a pressure of __(5)__ tons per square inch.

2. (a) do (b) did (c) does (d) have

0:20

SSBCrack EXAMS

We know that the average depth of the sea is about two and a half miles, but in a few places it is very deep indeed—over six miles. The air presses upon our bodies with a weight of about fifteen pounds to the square inch at __(1)__We are used to this air pressure and ___(2)___ not notice it. In the sea this ___(3)___ is doubled at a depth of thirty-five feet, and it ___(4)___ at this rate for greater depths. In the great deeps off the Philippine Islands, a man would be squeezed and utterly crushed by a pressure of __(5)__ tons per square inch.

2. (a) do (b) did (c) does (d) have

Ans. (a)

SSBCrack EXAMS

We know that the average depth of the sea is about two and a half miles, but in a few places it is very deep indeed—over six miles. The air presses upon our bodies with a weight of about fifteen pounds to the square inch at __(1)__We are used to this air pressure and ___(2)___ not notice it. In the sea this ___(3)___ is doubled at a depth of thirty-five feet, and it ___(4)___ at this rate for greater depths. In the great deeps off the Philippine Islands, a man would be squeezed and utterly crushed by a pressure of __(5)__ tons per square inch.

3. (a) weight (b) volume (c) pressure (d) temperature

0:20

SSBCrack EXAMS

We know that the average depth of the sea is about two and a half miles, but in a few places it is very deep indeed—over six miles. The air presses upon our bodies with a weight of about fifteen pounds to the square inch at __(1)__We are used to this air pressure and ___(2)___ not notice it. In the sea this ___(3)___ is doubled at a depth of thirty-five feet, and it ___(4)___ at this rate for greater depths. In the great deeps off the Philippine Islands, a man would be squeezed and utterly crushed by a pressure of __(5)__ tons per square inch.

3. (a) weight (b) volume (c) pressure (d) temperature

Ans. (c)

SSBCrack EXAMS

We know that the average depth of the sea is about two and a half miles, but in a few places it is very deep indeed—over six miles. The air presses upon our bodies with a weight of about fifteen pounds to the square inch at __(1)__We are used to this air pressure and ___(2)___ not notice it. In the sea this ___(3)___ is doubled at a depth of thirty-five feet, and it ___(4)___ at this rate for greater depths. In the great deeps off the Philippine Islands, a man would be squeezed and utterly crushed by a pressure of __(5)__ tons per square inch.

4. (a) expands (b) decreases (c) increases (d) shrinks

0:20

SSBCrack EXAMS

We know that the average depth of the sea is about two and a half miles, but in a few places it is very deep indeed—over six miles. The air presses upon our bodies with a weight of about fifteen pounds to the square inch at __(1)__We are used to this air pressure and ___(2)___ not notice it. In the sea this ___(3)___ is doubled at a depth of thirty-five feet, and it ___(4)___ at this rate for greater depths. In the great deeps off the Philippine Islands, a man would be squeezed and utterly crushed by a pressure of __(5)__ tons per square inch.

4. (a) expands (b) decreases (c) increases (d) shrinks

Ans. (c)

SSBCrack EXAMS

We know that the average depth of the sea is about two and a half miles, but in a few places it is very deep indeed—over six miles. The air presses upon our bodies with a weight of about fifteen pounds to the square inch at __(1)__We are used to this air pressure and ___(2)___ not notice it. In the sea this ___(3)___ is doubled at a depth of thirty-five feet, and it ___(4)___ at this rate for greater depths. In the great deeps off the Philippine Islands, a man would be squeezed and utterly crushed by a pressure of __(5)__ tons per square inch.

5. (a) severe (b) several (c) sheer (d) many

0:20

SSBCrack EXAMS

We know that the average depth of the sea is about two and a half miles, but in a few places it is very deep indeed—over six miles. The air presses upon our bodies with a weight of about fifteen pounds to the square inch at __(1)__We are used to this air pressure and ___(2)___ not notice it. In the sea this ___(3)___ is doubled at a depth of thirty-five feet, and it ___(4)___ at this rate for greater depths. In the great deeps off the Philippine Islands, a man would be squeezed and utterly crushed by a pressure of __(5)__ tons per square inch.

5. (a) severe (b) several (c) sheer (d) many

Ans. (b)

SSBCrack EXAMS

DIRECTIONS

Read the passage carefully and answer the questions given below.

SSBCrack EXAMS

Some people say that man's desire for war is due to his fight for survival and that war is necessary to preserve his virility. Yet, war now-a-days leaves a legacy of the weakest men and stimulates not the noble but the bestial qualities of mankind.

Adventure of some kind is necessary for man; he will inevitably deteriorate physically and mentally if his life is one of ease and luxury lived in an atmosphere of 'Safety First'. This is the real reason behind our love of sports in the open air. It is no use being a millionaire if one suffers from chronic indigestion; a tramp with good innards is far happier, Nothing that money can buy is worthwhile without good health. There is no better way to perfect health and physical fitness than to walk over or climb hills and mountains.

But mountains give us much more than mere physical fitness ; they exercise the mental faculties as well. Climbing a high and difficult peak is as much a mental exercise as a physical exercise. It calls for sense and judgement for planning and thinking ahead, for anticipating difficulty and danger, for responsibility towards one's companions and best of all, it brings the mountaineer into touch with the beauties of the universe.

SSBCrack EXAMS

Q. According to the passage, nothing that money can buy is worthwhile

(a) without love of sports

(b) without adventure

(c) without good health

(d) without good mental faculties

0:20

SSBCrack EXAMS

Q. According to the passage, nothing that money can buy is worthwhile

(a) without love of sports

(b) without adventure

(c) without good health

(d) without good mental faculties

Ans. (c)

SSBCrack EXAMS

Q. War now-a-days stimulates

(a) noble qualities of mankind

(b) man's virility

(c) bestial qualities of mankind

(d) man's fight for survival

0:20

SSBCrack EXAMS

Q. War now-a-days stimulates

(a) noble qualities of mankind

(b) man's virility

(c) bestial qualities of mankind

(d) man's fight for survival

Ans. (c)

SSBCrack EXAMS

Q. What is the best advantage mountaineering bring to an adventurer?

(a) Art of planning

(b) Thinking ahead

(c) Responsibility towards companions

(d) Contact with the beauties of the universe

0:20

SSBCrack EXAMS

Q. What is the best advantage mountaineering bring to an adventurer?

(a) Art of planning

(b) Thinking ahead

(c) Responsibility towards companions

(d) Contact with the beauties of the universe

Ans. (d)

SSBCrack EXAMS

Q. According to some, what is the main purpose behind man's desire for war?

(a) love

(b) adventure

(c) ownership and control

(d) fight for survival

0:20

SSBCrack EXAMS

Q. According to some, what is the main purpose behind man's desire for war?

(a) love

(b) adventure

(c) ownership and control

(d) fight for survival

Ans. (d)

SSBCrack EXAMS

Q. Why will man inevitably deteriorate physically and mentally?

(a) Because of war

(b) Because of successive mountaineering

(c) Because of living a life of ease and luxury

(d) Because of physical and mental health issues

0:20

SSBCrack EXAMS

Q. Why will man inevitably deteriorate physically and mentally?

(a) Because of war

(b) Because of successive mountaineering

(c) Because of living a life of ease and luxury

(d) Because of physical and mental health issues

Ans. (c)

SSBCrack EXAMS

DIRECTIONS

In the following question, out of the four alternatives, select the alternative which is the best substitute of the given phrase.

SSBCrack EXAMS

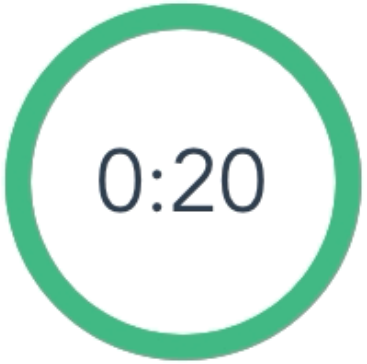

Q. A person who is greatly respected because of wisdom

(a) venerable

(b) verger

(c) voracious

(d) vulnerable

SSBCrack EXAMS

Q. A person who is greatly respected because of wisdom

(a) venerable

(b) verger

(c) voracious

(d) vulnerable

Ans. (a)

SSBCrack EXAMS

Q. To die without having made a will

(a) Intestate

(b) Insolvent

(c) Inn

(d) Inveterate

0:20

SSBCrack EXAMS

Q. To die without having made a will

(a) Intestate

(b) Insolvent

(c) Inn

(d) Inveterate

Ans. (a)

SSBCrack EXAMS

Q. Science regarding principles of classification

(a) toxicology

(b) classicology

(c) taxidermy

(d) taxonomy

0:20

SSBCrack EXAMS

Q. Science regarding principles of classification

(a) toxicology

(b) classicology

(c) taxidermy

(d) taxonomy

Ans. (d)

SSBCrack EXAMS

Q. One who can tolerate

(a) Passive

(b) Stoic

(c) Tolerant

(d) Resigned

0:20

SSBCrack EXAMS

Q. One who can tolerate

(a) Passive

(b) Stoic

(c) Tolerant

(d) Resigned

Ans. (c)

SSBCrack EXAMS

Q. Not easily pleased by anything

(a) Medieval

(b) Precarious

(c) Fastidious

(d) Maiden

0:20

SSBCrack EXAMS

Q. Not easily pleased by anything

(a) Medieval

(b) Precarious

(c) Fastidious

(d) Maiden

Ans. (c)

SSBCrack EXAMS

Q. Not allowing the passage of light

(a) optique

(b) opulent

(c) oblique

(d) opaque

0:20

SSBCrack EXAMS

Q. Not allowing the passage of light

(a) optique

(b) opulent

(c) oblique

(d) opaque

Ans. (d)

SSBCrack EXAMS

Q. Animal feeding on another animal

(a) Carnivore

(b) Cannibal

(c) Jade

(d) Capture

0:20

SSBCrack EXAMS

Q. Animal feeding on another animal

(a) Carnivore

(b) Cannibal

(c) Jade

(d) Capture

Ans. (a)

SSB Interview Online Course

4.9 (28)

Start your SSB Interview preparation today with SSBCrackExams.

Content 17 (ALL)

Search in bundle

FILTER BY TYPE

01 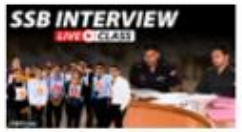

COURSE
SSB Interview Live Classes
129 LESSONS

02 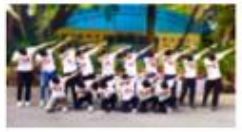
COURSE
Basics of SSB Interview
68 LESSONS

03 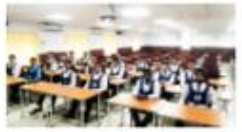
COURSE
OIR Test - Verbal Reasoning - Part 1
618 LESSONS

04 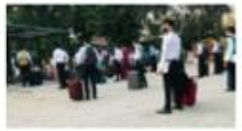
COURSE
OIR Test - Verbal Reasoning - Part 2
401 LESSONS

05 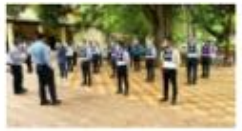
COURSE
OIR Test - Non Verbal Reasoning
455 LESSONS

06 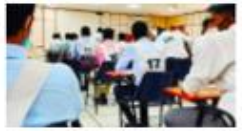
COURSE
OIR Test - Practice Sets
20 LESSONS

07 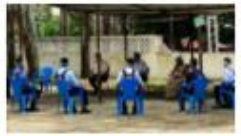
COURSE
PPDT (Picture Perception & Description Test)
166 LESSONS

08 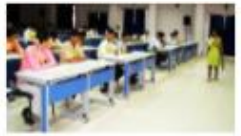
COURSE
Psychological Tests
195 LESSONS

09 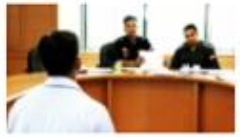
COURSE
SSB Personal Interview
74 LESSONS

10 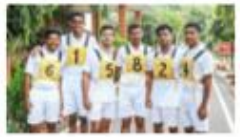
COURSE
GTO
104 LESSONS

11 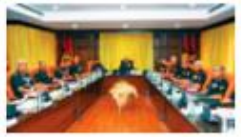
COURSE
Conference
6 LESSONS

12 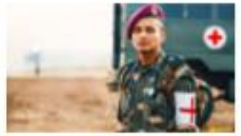
COURSE
Medical
12 LESSONS

13 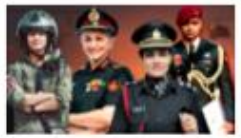
COURSE
Personality Development and Motivation
151 LESSONS

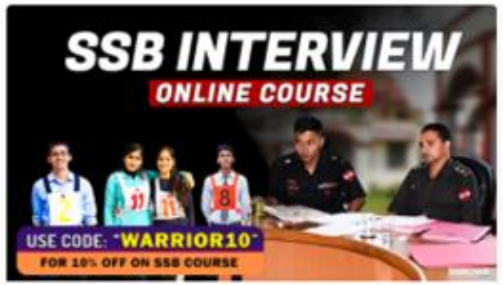

What's included

17 Courses

30 Days validity CHANGE

₹ 6,999.00 20% OFF

BUY BUNDLE

ENROLL FOR TRIAL

SSBCrack EXAMS

AFCAT Exam Online Coaching 2024

AFCAT 2024: 👩‍🏫 Live Classes ▶️ In-Depth Lectures 📖 Study Notes ✍️ Mock Tests 📰 Current Affairs ⚔️ Defence Current Affairs.

★★★★★ 5.0 (147)

Content 20

Search in bundle

FILTER BY TYPE

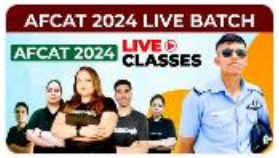

AFCAT 2 2024 Live Batch - 1

Course • 221 Lessons 1 Trial

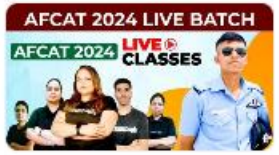

AFCAT 1 2024 Live Batch - 2

Course • 148 Lessons 2 Trials

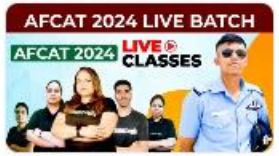

AFCAT 1 2024 Live Batch - 1

Course • 376 Lessons 1 Trial

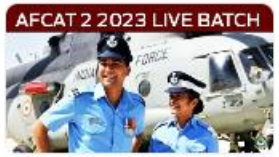

AFCAT 2 2023 Live Batch

Course • 924 Lessons 3 Trials

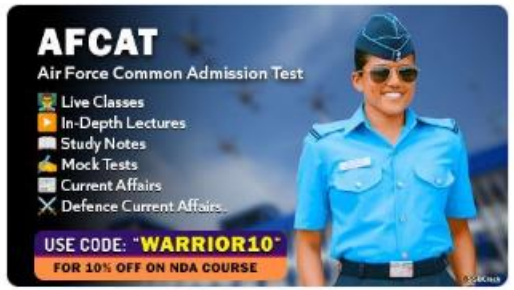

365 Days validity

₹ 5,999 ~~₹ 7,999~~ 25% OFF

BUY BUNDLE | START A FREE TRIAL

What's included

20 Courses

Other Pricing Plans

Only for AFCAT 2 2024

180 Days Validity

Details

₹4,999 ~~₹5,999~~ 17% off

BUY NOW

SSBCrack EXAMS

Choose from our Courses

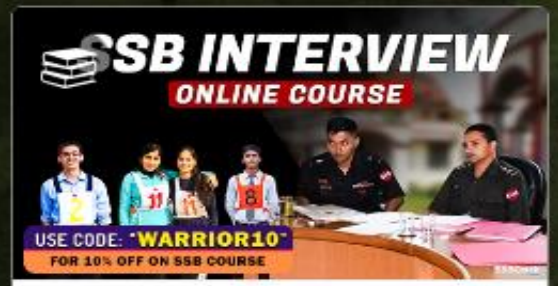

SSB Interview Online Course 2022 - 2023

19 courses ~~₹9999~~ ₹6999

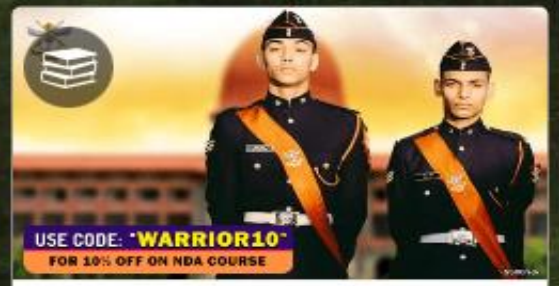

NDA Exam Online Course 2023 - 2024

24 courses ~~₹7999~~ ₹5999

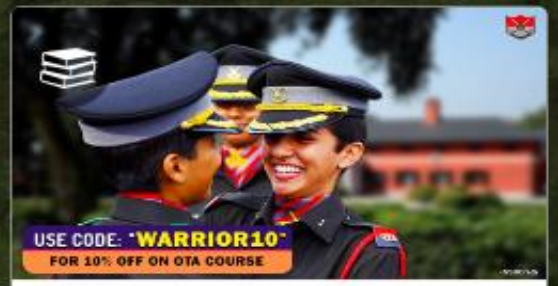

CDS OTA Exam Online Course 2023 - 2024

23 courses ~~₹7499~~ ₹5499

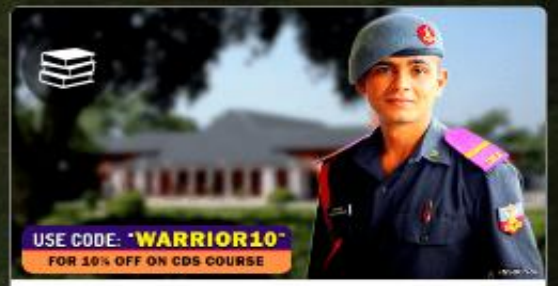

CDS Exam Online Course 2023 - 2024

24 courses ~~₹7999~~ ₹5999

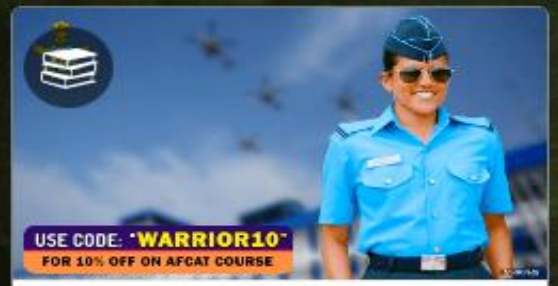

AFCAT Exam Online Course 2023 - 2024

24 courses ~~₹7999~~ ₹5999

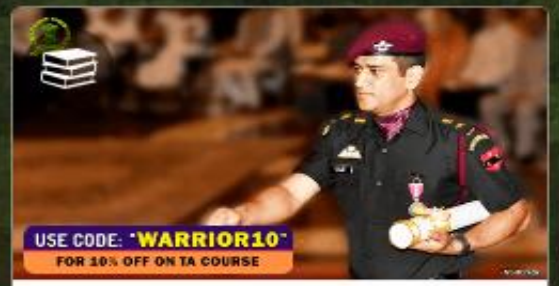

Territorial Army Exam Online Course 2022 -2023

26 courses ~~₹4999~~ ₹3999

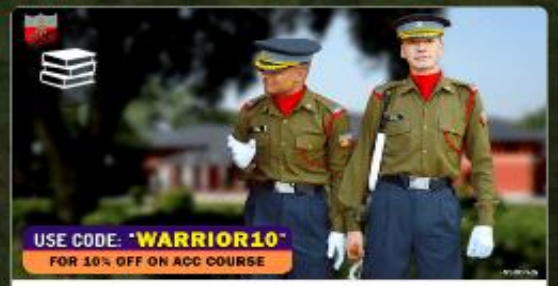

ACC Exam Online Course 2023 - 2024

27 courses ~~₹5999~~ ₹4999

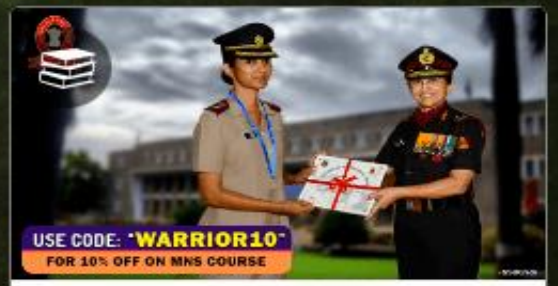

MNS Exam Online Course 2023 - 2024

24 courses ~~₹4999~~ ₹3999

View All

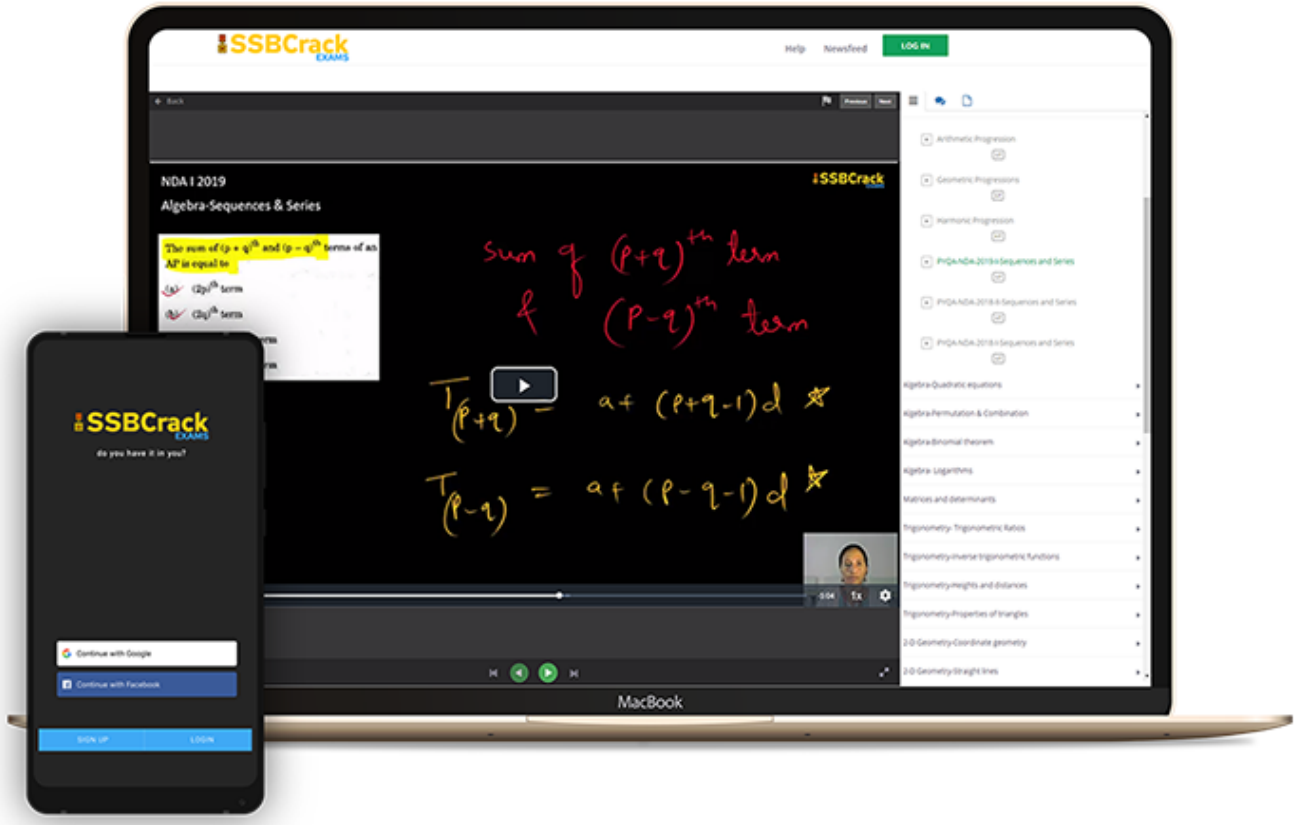

SSBCrack EXAMS

India's Most Popular Portal for Defence Exam Preparation

www.ssbcrackexams.com

CODE: WARRIOR10

get an extra 10% off on all courses

GET IT ON Google Play

Get it on Windows 10

AFCAT 2 2024

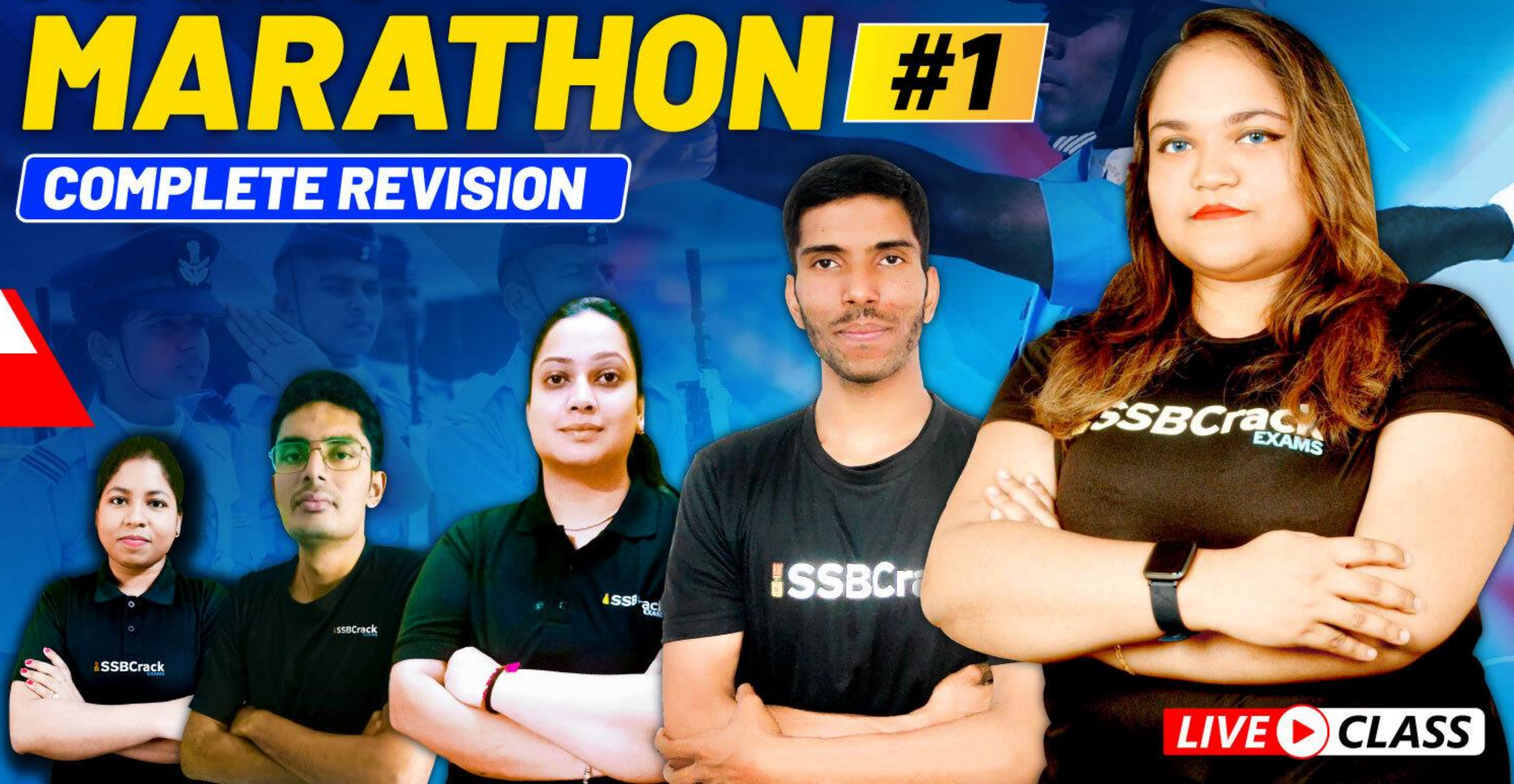

MAHA MARATHON #1

COMPLETE REVISION

5TH AUG 2024

1 PM TO 5 PM

LIVE CLASS

SSBCrack EXAMS

SSBCrack EXAMS

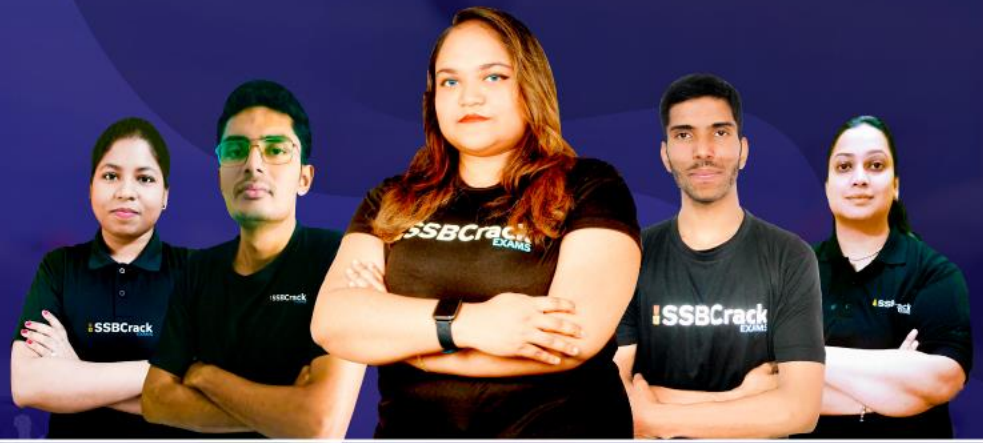

AFCAT 2 2024

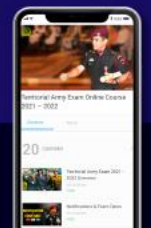

MAHA MARATHON

05 TO 08 AUG 2024

01 PM TO 02 PM
REASONING - RUBY MA'AM

02 PM TO 03 PM
ENGLISH - ANURADHA MA'AM

03 PM TO 04 PM
STATIC GK - DIVYANSHU SIR

04 PM TO 05 PM
MATHS - NAVJYOTI SIR

CALL US: 080-69185400

GET IT ON Google Play | DOWNLOAD THE APP NOW

SSBCrack EXAMS

AFCAT Exam Online Coaching 2024

AFCAT 2024: 👩‍🏫 Live Classes ▶️ In-Depth Lectures 📖 Study Notes ✍️ Mock Tests 📰 Current Affairs ⚔️ Defence Current Affairs.

★★★★★ 5.0 (147)

Content 20

Search in bundle

FILTER BY TYPE

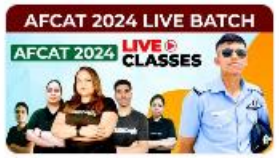

AFCAT 2 2024 Live Batch - 1

Course • 221 Lessons 1 Trial

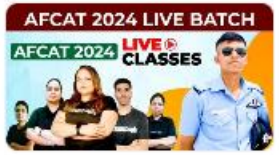

AFCAT 1 2024 Live Batch - 2

Course • 148 Lessons 2 Trials

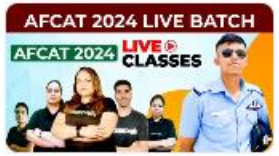

AFCAT 1 2024 Live Batch - 1

Course • 376 Lessons 1 Trial

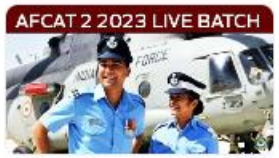

AFCAT 2 2023 Live Batch

Course • 924 Lessons 3 Trials

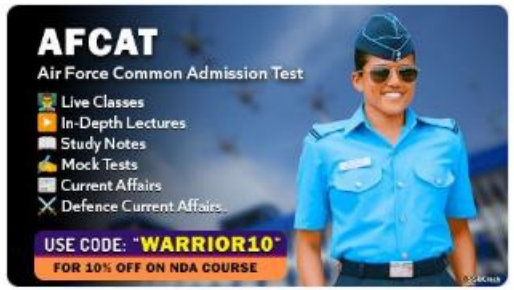

365 Days validity

₹ 5,999 ~~₹ 7,999~~ 25% OFF

BUY BUNDLE | START A FREE TRIAL

What's included

20 Courses

Other Pricing Plans

Only for AFCAT 2 2024

180 Days Validity

Details

₹4,999 ~~₹5,999~~ 17% off

BUY NOW

SSBCrack EXAMS

Choose from our Courses

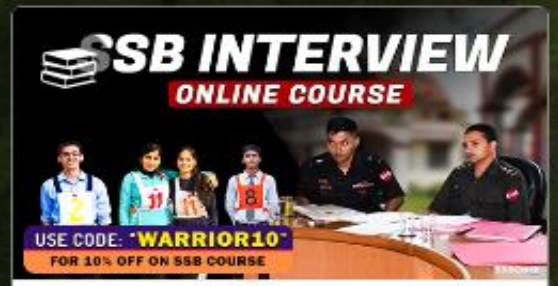

SSB Interview Online Course 2022 - 2023

19 courses ~~₹9999~~ ₹6999

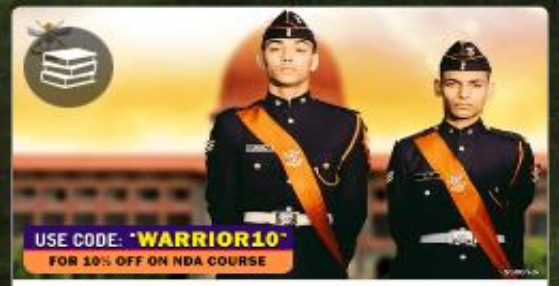

NDA Exam Online Course 2023 - 2024

24 courses ~~₹7999~~ ₹5999

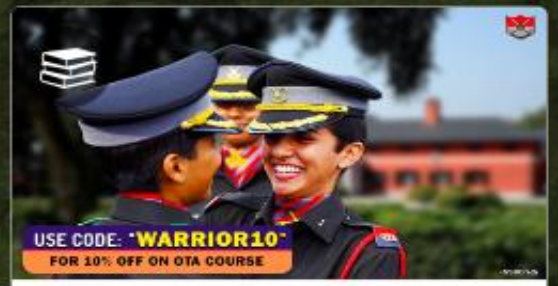

CDS OTA Exam Online Course 2023 - 2024

23 courses ~~₹7499~~ ₹5499

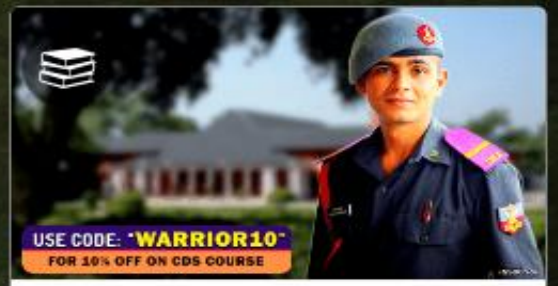

CDS Exam Online Course 2023 - 2024

24 courses ~~₹7999~~ ₹5999

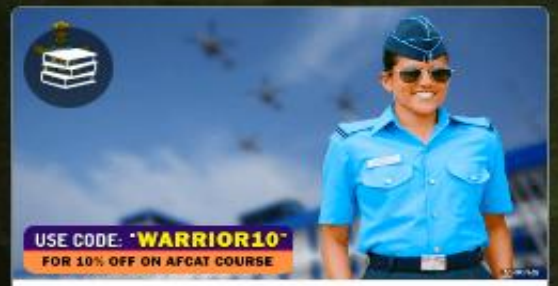

AFCAT Exam Online Course 2023 - 2024

24 courses ~~₹7999~~ ₹5999

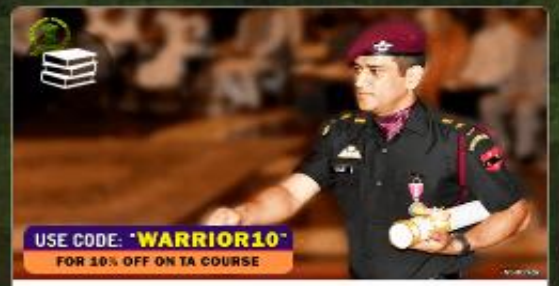

Territorial Army Exam Online Course 2022 -2023

26 courses ~~₹4999~~ ₹3999

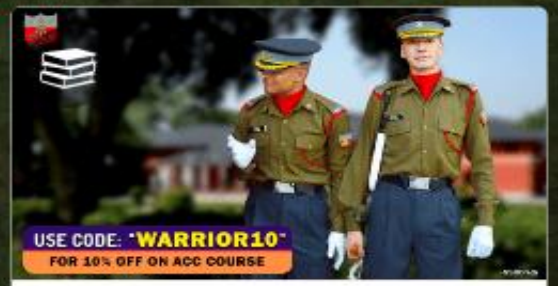

ACC Exam Online Course 2023 - 2024

27 courses ~~₹5999~~ ₹4999

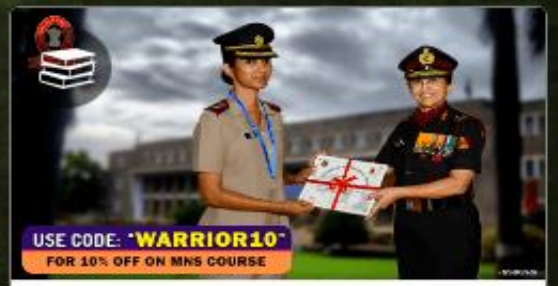

MNS Exam Online Course 2023 - 2024

24 courses ~~₹4999~~ ₹3999

View All

SSBCrack EXAMS

India's Most Popular Portal for Defence Exam Preparation

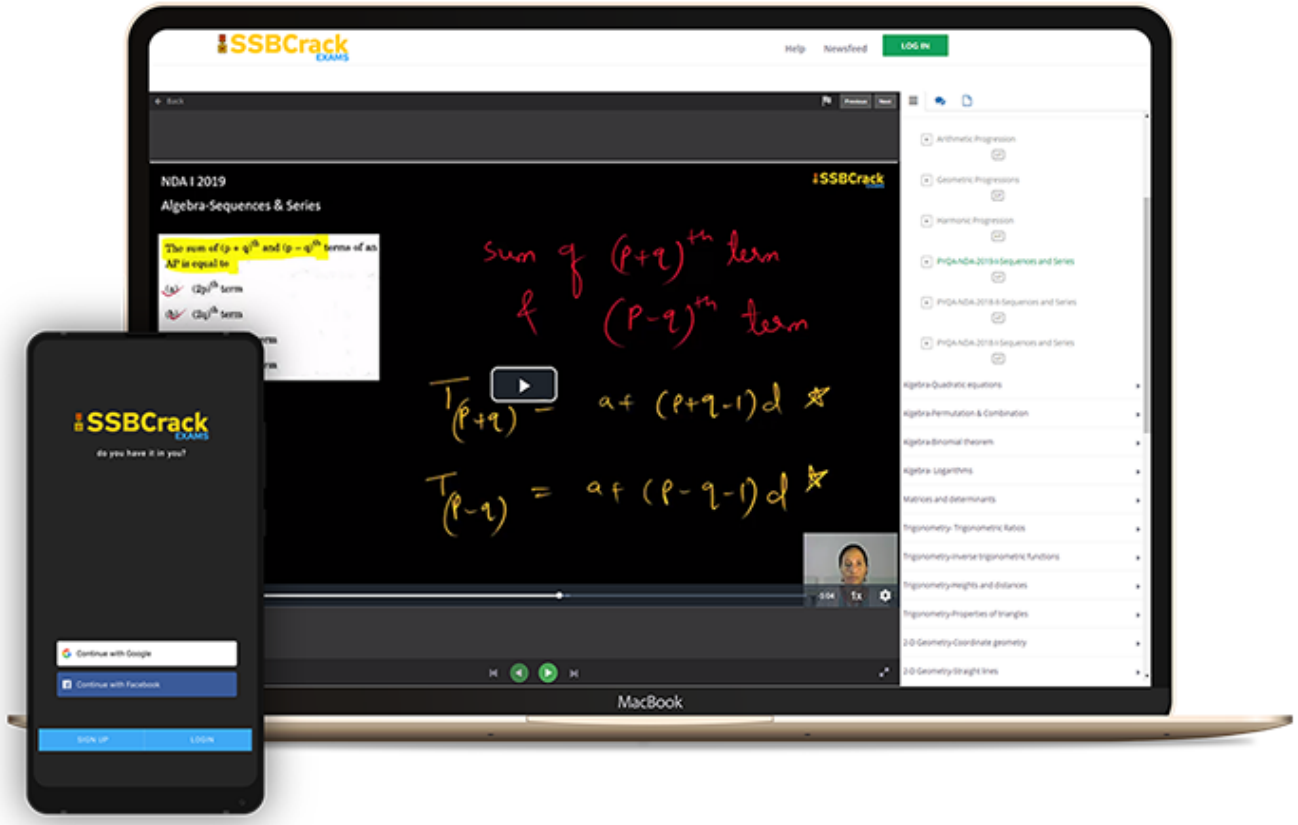

www.ssbcrackexams.com

CODE: WARRIOR10

get an extra 10% off on all courses

GET IT ON Google Play

Get it on Windows 10

SSBCrack EXAMS

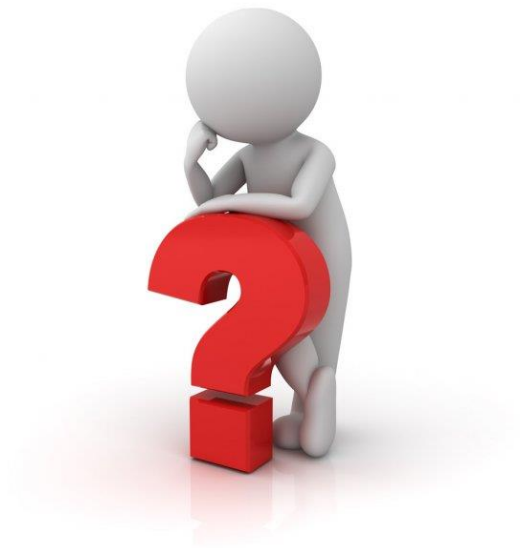

REVIEW QUESTIONS

SSBCrack EXAMS

Q. Which country is hosted Exercise Pitch Black 2024??

A. Australia

B. India

C. United States

D. United Kingdom

SSBCrack EXAMS

Q. Which country is hosted Exercise Pitch Black 2024??

A. Australia

B. India

C. United States

D. United Kingdom

SSBCrack EXAMS

Q. Which film won the award for Best Feature Film?

A. Rocketry

B. Sardar Udham

C. RRR

D. The Kashmir Files

SSBCrack EXAMS

Q. Which film won the award for Best Feature Film?

A. **Rocketry**

B. Sardar Udham

C. RRR

D. The Kashmir Files

SSBCrack EXAMS

Q. Which film won the award for Best Hindi Film?

A. Sardar Udham

B. Rocketry

C. RRR

D. The Kashmir Files

SSBCrack EXAMS

Q. Which film won the award for Best Hindi Film?

A. **Sardar Udham**

B. Rocketry

C. RRR

D. The Kashmir Files

SSBCrack EXAMS

Q. Which country will host the 2025 Men's Asia Cup cricket tournament?

A. Pakistan

B. Sri Lanka

C. India

D. Bangladesh

SSBCrack EXAMS

Q. Which country will host the 2025 Men's Asia Cup cricket tournament?

A. Pakistan

B. Sri Lanka

C. India

D. Bangladesh

SSBCrack EXAMS

Q. When is the World Day Against Trafficking in Persons observed annually?

A. June 15

B. July 30

C. August 1

D. September 5

SSBCrack EXAMS

Q. When is the World Day Against Trafficking in Persons observed annually?

A. June 15

B. July 30

C. August 1

D. September 5

The World Day Against Trafficking in Persons is observed annually on July 30th. This day is crucial for raising global awareness about human trafficking and reinforcing the commitment to combating this grave violation of human rights.

SSBCrack EXAMS

Q. Who among the following has been awarded the Eklavya Award for the year 2023?

A. Pankaj Chowdhary

B. Swasti Singh

C. Mahima Sharma

D. Debasis Sahoo

SSBCrack EXAMS

Q. Who among the following has been awarded the Eklavya Award for the year 2023?

A. Pankaj Chowdhary

B. Swasti Singh

C. Mahima Sharma

D. Debasis Sahoo

SSBCrack EXAMS

Q. Which country recently sent its first coal consignment to India via the International North-South Transport Corridor (INSTC)?

A. Iran

B. Russia

C. Armenia

D. Azerbaijan

SSBCrack EXAMS

Q. Which country recently sent its first coal consignment to India via the International North-South Transport Corridor (INSTC)?

A. Iran

B. Russia

C. Armenia

D. Azerbaijan

Russia has sent two trains carrying coal to India through the International North-South Transport Corridor (INSTC) for the first time. The consignment will travel over 7,200 km from St. Petersburg, Russia to Mumbai port via Bandar Abbas port in Iran. It integrates shipping, rail, and road networks to facilitate cargo movement between India, Iran, Azerbaijan, Russia, Central Asia, and Europe.

SSBCrack EXAMS

Q. Who has been appointed as the new director of the Indian Agricultural Research Institute (IARI)?

A. Ashok K Singh

B. S K Singh

C. T R Sharma

D. Ramesh Kumar

SSBCrack EXAMS

Q. Who has been appointed as the new director of the Indian Agricultural Research Institute (IARI)?

A. Ashok K Singh

B. S K Singh

C. T R Sharma

D. Ramesh Kumar

The Indian Agricultural Research Institute (IARI) appointed T R Sharma as its new director, replacing Ashok K Singh. Currently holding the position of Deputy Director General (Crop Science) at ICAR, Sharma brings substantial experience and expertise in agricultural sciences to his new role.

SSBCrack EXAMS

Q. Who has been given the PETA India 2023 'Person of the Year' award?

A. Nidhi Srivastava

B. Sonakshi Sinha

C. Pankaj Gill

D. Dia Mirza

SSBCrack EXAMS

Q. Who has been given the PETA India 2023 'Person of the Year' award?

A. Nidhi Srivastava

B. Sonakshi Sinha

C. Pankaj Gill

D. Dia Mirza

SSBCrack EXAMS

Q. On which date is GST Day observed annually in India?

A. June 30

B. July 1

C. August 15

D. September 1

SSBCrack EXAMS

Q. On which date is GST Day observed annually in India?

A. June 30

B. July 1

C. August 15

D. September 1

GST Day is observed on July 1 each year to commemorate the implementation of the Goods and Services Tax (GST) system in India, which was enacted through the Constitution (101st Amendment) Act in 2016.

SSBCrack EXAMS

Q. Where is Air India establishing South Asia's largest flight training school?

A. Ahmedabad

B. Amravati

C. Chennai

D. Tiruchirappalli

SSBCrack EXAMS

Q. Where is Air India establishing South Asia's largest flight training school?

A. Ahmedabad

B. Amravati

C. Chennai

D. Tiruchirappalli

Air India is setting up South Asia's largest flight training school in Amravati, Maharashtra, with an investment exceeding ₹200 crore. This initiative, in partnership with Maharashtra Airport Development Company (MADC), aims to train 180 commercial pilots annually

SSBCrack EXAMS

Q. Who won the 2024 Leon Masters Chess Championship?

A. Arjun Erigaisi

B. Veselin Topalov

C. Jaime Santos Latasa

D. Viswanathan Anand

SSBCrack EXAMS

Q. Who won the 2024 Leon Masters Chess Championship?

A. Arjun Erigaisi

B. Veselin Topalov

C. Jaime Santos Latasa

D. Viswanathan Anand

Viswanathan Anand, the former world chess champion from India, clinched the 2024 Leon Masters Chess Championship for an unprecedented 10th time by defeating Jaime Santos Latasa in the final with a score of 3-1.

SSBCrack EXAMS

Q. Which sport did Bhupinder Singh Rawat play professionally?

A. Cricket

B. Hockey

C. Football

D. Tennis

SSBCrack EXAMS

Q. Which sport did Bhupinder Singh Rawat play professionally?

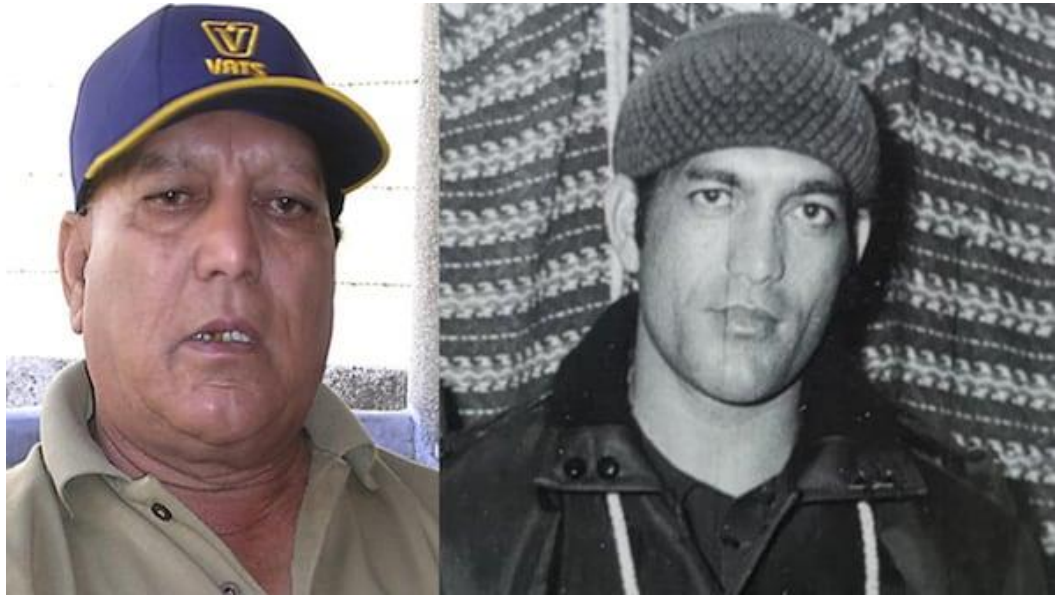

A. Cricket

B. Hockey

C. Football

D. Tennis

Bhupinder Singh Rawat, known for his speed and agility as a winger, played football professionally until his passing on June 29, 2024, after a brief illness.

SSBCrack EXAMS

Q. Which country secured both the men's and women's titles at the 2024 BWF Thomas & Uber Cup Finals?

A. Indonesia

B. India

C. Japan

D. China

SSBCrack EXAMS

Q. Which country secured both the men's and women's titles at the 2024 BWF Thomas & Uber Cup Finals?

A. Indonesia

B. India

C. Japan

D. China

China reclaimed its position as the top badminton nation by winning both the men's and women's titles at the 2024 BWF Thomas & Uber Cup Finals held in Chengdu.

SSBCrack EXAMS

Q. Who has been appointed as the National Ambassador for UNICEF India?

A. Gauranshi Sharma

B. Kartik Verma

C. Nahid Afrin

D. Kareena Kapoor Khan

SSBCrack EXAMS

Q. Who has been appointed as the National Ambassador for UNICEF India?

A. Gauranshi Sharma

B. Kartik Verma

C. Nahid Afrin

D. Kareena Kapoor Khan

Kareena Kapoor Khan has been appointed as the National Ambassador for UNICEF India, recognizing her longstanding association and dedication to children's rights and welfare.

SSBCrack EXAMS

Q. Which football club clinched the La Liga 2023-24 season title?

A. Barcelona

B. Girona

C. Real Madrid

D. Cadiz

SSBCrack EXAMS

Q. Which football club clinched the La Liga 2023-24 season title?

A. Barcelona

B. Girona

C. Real Madrid

D. Cadiz

Real Madrid, the Spanish football giants, secured their 36th La Liga title in the 2023-24 season. They achieved this milestone after defeating Cadiz 3-0, while their closest rivals Barcelona faced a 4-2 loss against Girona.

SSBCrack EXAMS

Q. When is World Asthma Day 2024 observed?

A. May 7

B. May 1

C. May 10

D. May 15

SSBCrack EXAMS

Q. When is World Asthma Day 2024 observed?

A. May 7

B. May 1

C. May 10

D. May 15

World Asthma Day 2024 is observed on May 7, 2024. This day, organized by the Global Initiative for Asthma (GINA) in collaboration with the World Health Organization, aims to raise awareness about asthma, a chronic lung disease affecting millions globally. The theme for this year is "**Asthma Education Empowers“.**

SSBCrack EXAMS

Q. Which film has won the Best Film Award at the 68th National Film Awards?

A. soararai potru

B. manadu

C. Annatte

D. irul

SSBCrack EXAMS

Q. Which film has won the Best Film Award at the 68th National Film Awards?

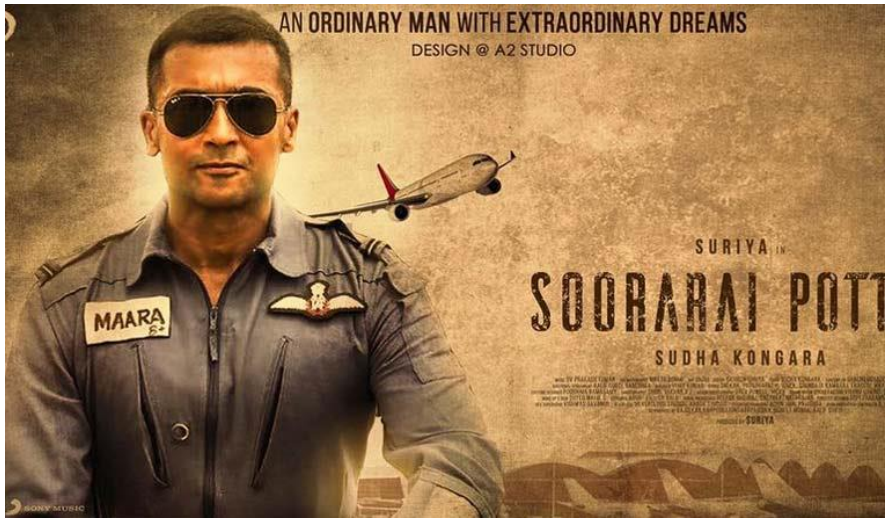

A. soararai potru

B. manadu

C. Annatte

D. irul

- The jury for the 68th National Film Awards has announced the winners for the year 2020 at the National Media Center in New Delhi.
- The National Award for Most Film Friendly State went to Madhya Pradesh, and Uttarakhand and Uttar Pradesh received special mentions.

SSBCrack EXAMS

Q. Which team secured its record-extending 15th UEFA Champions League title'?

A. Barcelona

B. Real Madrid

C. Bayern Munich

D. Liverpool

SSBCrack EXAMS

Q. Which team secured its record-extending 15th UEFA Champions League title'?

A. Barcelona

B. Real Madrid

C. Bayern Munich

D. Liverpool

Real Madrid secured their historic 15th UEFA Champions League title with a 2-0 victory over Borussia Dortmund at Wembley Stadium. This victory further solidified Real Madrid's unparalleled dominance in European football.

SSBCrack EXAMS

Q. Tansen Samman is conferred to the field

A. Journalism

B. Science

C. Literature

D. Music

SSBCrack EXAMS

Q. Tansen Samman is conferred to the field

A. Journalism

B. Science

C. Literature

D. Music

SSBCrack EXAMS

Q. In which category has Nisha Pahuja's film 'To Kill a Tiger' been nominated for the Oscars 2024?

A. Best Feature Film

B. Best International Film

C. Best Short Film

D. Best Documentary

SSBCrack EXAMS

Q. In which category has Nisha Pahuja's film 'To Kill a Tiger' been nominated for the Oscars 2024?

A. Best Feature Film

B. Best International Film

C. Best Short Film

D. Best Documentary

Nisha Pahuja's 'To Kill a Tiger' has earned an Oscars 2024 nomination in the Best Documentary category. The documentary centres around an Indian farmer's legal battle for justice after his daughter's brutal sexual assault, emphasizing the film's societal impact.

SSBCrack EXAMS

Q. Who is set to be posthumously awarded the 'Bharat Ratna'?

A. Kalyan Singh

B. Mulayam Singh Yadav

C. Hemananda Biswal

D. Karpoori Thakur

SSBCrack EXAMS

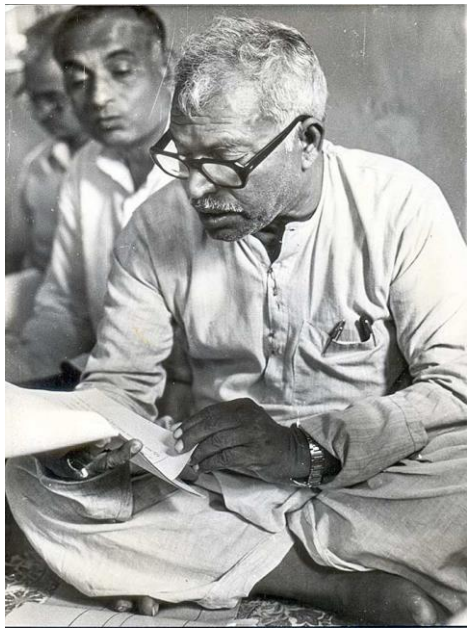

Q. Who is set to be posthumously awarded the 'Bharat Ratna'?

A. Kalyan Singh

B. Mulayam Singh Yadav

C. Hemananda Biswal

D. Karpoori Thakur

Karpoori Thakur, a prominent Gandhian socialist leader and former Bihar chief minister, is set to be posthumously awarded the 'Bharat Ratna' for his outstanding service. He served as the chief minister of Bihar during two terms, from December 1970 to June 1971 and from December 1977 to April 1979.

SSBCrack EXAMS

Q. Which company was recognized for its outstanding cargo services at the Wings India Awards?

A. Blue Dart Aviation

B. Spice Xpress

C. Skyways Air Services

D. Delivery

SSBCrack EXAMS

Q. Which company was recognized for its outstanding cargo services at the Wings India Awards?

A. Blue Dart Aviation

B. Spice Xpress

C. Skyways Air Services

D. Delivery

Skyways Air Services has been lauded for its exceptional cargo services, earning the prestigious Best Cargo Services Award at the Wings India Awards. This achievement highlights their dedication to providing high-quality air cargo services within the aviation industry.

SSBCrack EXAMS

Q. Which organization was honoured for Encouragement to Sports via Corporate Social Responsibility in the 'Rashtriya Khel Protsahan Puruskar'?

A. Tata Consultancy Services

B. Reliance Industries

C. Odisha Mining Corporate Limited

D. Infosys

SSBCrack EXAMS

Q. Which organization was honoured for Encouragement to Sports via Corporate Social Responsibility in the 'Rashtriya Khel Protsahan Puruskar'?

A. Tata Consultancy Services

B. Reliance Industries

C. Odisha Mining Corporate Limited

D. Infosys

SSBCrack EXAMS

Q. Who has been honoured with the 2023 Kuvempu Rashtriya Puraskar for his significant contributions to Indian languages?

A. Jhumpa Lahiri

B. Shirshendu Mukhopadhyay

C. Arundhati Roy

D. Chetan Bhagat

SSBCrack EXAMS

Q. Who has been honoured with the 2023 Kuvempu Rashtriya Puraskar for his significant contributions to Indian languages?

A. Jhumpa Lahiri

B. Shirshendu Mukhopadhyay

C. Arundhati Roy

D. Chetan Bhagat

Shirshendu Mukhopadhyay, a celebrated Bengali writer, has been honoured with the 2023 Kuvempu Rashtriya Puraskar for his remarkable contributions across various genres, including travelogues and children's fiction. The prestigious award includes a cash prize of Rs 5 lakh, a silver medal, and a citation, highlighting his significant impact on Indian literature.

SSBCrack EXAMS

Q. Which athlete received the Arjuna Award for Outstanding Performance in Sports and Games 2023 for their achievements in Wushu?

A. Deepika Kumari

B. Naorem Roshibina Devi

C. Dutee Chand

D. Savita Punia

SSBCrack EXAMS

Q. Which athlete received the Arjuna Award for Outstanding Performance in Sports and Games 2023 for their achievements in Wushu?

A. Deepika Kumari

B. Naorem Roshibina Devi

C. Dutee Chand

D. Savita Punia

The Arjuna Award for Outstanding Performance in Sports and Games 2023 was bestowed upon Naorem Roshibina Devi in recognition of her exceptional performance and contributions to the sport of Wushu over the previous four years. This award highlights her remarkable athletic abilities, sportsmanship, discipline, and leadership qualities within her discipline.

SSBCrack EXAMS

Q. Who were the recipients of the Indira Gandhi Prize for Peace 2023?

A. Daniel Barenboim and Ali Abu Award

B. Angela Merkel and Kofi Annan

C. Wolfgang Amadeus Mozart and Aung San Suu Kyi

D. Pratham NGO and Sir David Attenborough

SSBCrack EXAMS

Q. Who were the recipients of the Indira Gandhi Prize for Peace 2023?

A. **Daniel Barenboim and Ali Abu Award**

B. Angela Merkel and Kofi Annan

C. Wolfgang Amadeus Mozart and Aung San Suu Kyi

D. Pratham NGO and Sir David Attenborough

Daniel Barenboim, a classical pianist, and Ali Abu Award, a Palestinian peace activist, were jointly awarded the Indira Gandhi Prize for Peace 2023 for their exceptional contributions to fostering peace and non-violent resolution in the Israel-Palestine conflict.

SSBCrack EXAMS

Q. Consider the statement regarding HS Prannoy.

1. He won silver at the BWF World Championship 2023.

2. He lost to Viktor Axelsen in the finals.

Select the correct answer by using the code mentioned below.

A. Only 1

B. Both 1 and 2

C. Neither 1 nor 2

D. Only 2

SSBCrack EXAMS

Q. Consider the statement regarding HS Prannoy.

1. He won silver at the BWF World Championship 2023.

2. He lost to Viktor Axelsen in the finals.

Select the correct answer by using the code mentioned below.

A. Only 1

B. Both 1 and 2

C. **Neither 1 nor 2**

D. Only 2

- **H. S. Prannoy** is an **Indian badminton player.**
- He **won bronze** at the **BWF World Championship 2023**.
- He won the medal for India by **beating World Number 2 Viktor Axelsen** in the quarterfinals.
- He came to prominence after winning the **silver medal in Boys' singles at the 2010 Summer Youth Olympics.**

SSBCrack EXAMS

Q. The 2023 Nobel Prize in Chemistry has been awarded to Moungi G. Bawendi, Louis E. Brus and Alexei I. Ekimov for which of the following discoveries?

A. For the development of click chemistry and bio-orthogonal chemistry

B. For Discoveries made in Scattering effect

C. For the discovery and synthesis of quantum dots

D. More than one of the above

SSBCrack EXAMS

Q. The 2023 Nobel Prize in Chemistry has been awarded to Moungi G. Bawendi, Louis E. Brus and Alexei I. Ekimov for which of the following discoveries?

A. For the development of click chemistry and bio-orthogonal chemistry

B. For Discoveries made in Scattering effect

C. For the discovery and synthesis of quantum dots

D. More than one of the above

SSBCrack EXAMS

Q. Where did the 21st Shangri-La Dialogue take place?

A. Malaysia

B. Thailand

C. Singapore

D. China

SSBCrack EXAMS

Q. Where did the 21st Shangri-La Dialogue take place?

A. Malaysia

B. Thailand

C. Singapore

D. China

The 21st Shangri-La Dialogue, a significant defence summit in the Asia-Pacific region, concluded in Singapore. This annual event, organized by the International Institute for Strategic Studies (IISS), gathers delegates from around the world to discuss pressing security challenges and explore new approaches.

SSBCrack EXAMS

Q. According to the 2024 Global 500 IT Services Ranking by Brand Finance, which company is rated as the second most valuable IT services brand in the world?

A. Tata Consultancy Services

B. IBM

C. Accenture

D. Infosys

SSBCrack EXAMS

Q. According to the 2024 Global 500 IT Services Ranking by Brand Finance, which company is rated as the second most valuable IT services brand in the world?

A. Tata Consultancy Services

B. IBM

C. Accenture

D. Infosys

Tata Consultancy Services (TCS) achieved a significant milestone by being rated the second most valuable IT services brand globally in the 2024 Global 500 IT Services Ranking by Brand Finance. With a brand value surge to $19.2 billion, TCS demonstrates industry leadership, innovation commitment, and global recognition. Accenture holds the top position as the world's most valuable IT services brand, with a brand value of USD 40.5 billion.

SSBCrack EXAMS

Q. Who has been appointed as India's ambassador to the World Trade Organisation (WTO) in Geneva?

A. Rajesh Kumar Singh

B. Senthil Pandian C

C. Anjali Sharma

D. Prakash Verma

SSBCrack EXAMS

Q. Who has been appointed as India's ambassador to the World Trade Organisation (WTO) in Geneva?

A. Rajesh Kumar Singh

B. Senthil Pandian C

C. Anjali Sharma

D. Prakash Verma

Senthil Pandian C, a 2002 IAS officer from the Uttar Pradesh cadre, has been appointed as India's ambassador to the World Trade Organisation (WTO) in Geneva, succeeding Brajendra Navnit.

SSBCrack EXAMS

Q. Who has officially assumed the role of Secretary General of BIMSTEC, succeeding Tenzin Lekphell?

A. M Shahidul Islam

B. Indra Mani Pandey

C. Sumith Nakandala

D. Kavita Krishnamurthy

SSBCrack EXAMS

Q. Who has officially assumed the role of Secretary General of BIMSTEC, succeeding Tenzin Lekphell?

A. M Shahidul Islam

B. Indra Mani Pandey

C. Sumith Nakandala

D. Kavita Krishnamurthy

Ambassador Indra Mani Pandey, a seasoned Indian diplomat, has taken on the role of Secretary General of BIMSTEC, succeeding Tenzin Lekphell from Bhutan.

SSBCrack EXAMS

Q. Who has been appointed as the CEO of the Indian Olympic Association?

A. Suresh Kalmadi

B. Raghuram Iyer

C. Karthik Gupta

D. Bhalindra Singh

SSBCrack EXAMS

Q. Who has been appointed as the CEO of the Indian Olympic Association?

A. Suresh Kalmadi

B. Raghuram Iyer

C. Karthik Gupta

D. Bhalindra Singh

The Indian Olympic Association has appointed Raghuram Iyer as its new CEO, a seasoned professional chosen through a meticulous selection process.

SSBCrack EXAMS

Q. Which airport's Terminal 2 recently received recognition as one of the 'World's most beautiful airports' at UNESCO's 2023 Prix Versailles?

A. Kempegowda International Airport

B. Indira Gandhi International Airport

C. Chhatrapati Shivaji Maharaj International Airport

D. Rajiv Gandhi International Airport

SSBCrack EXAMS

Q. Which airport's Terminal 2 recently received recognition as one of the 'World's most beautiful airports' at UNESCO's 2023 Prix Versailles?

A. **Kempegowda International Airport**

B. Indira Gandhi International Airport

C. Chhatrapati Shivaji Maharaj International Airport

D. Rajiv Gandhi International Airport

Bengaluru's Kempegowda International Airport's Terminal 2 was honoured with two prestigious recognitions at UNESCO's 2023 Prix Versailles, being named one of the 'World's Most Beautiful Airports' and securing the coveted 'World Special Prize for an interior 2023.

SSBCrack EXAMS

Q. Who is known as the 'Queen of Millet' and was invited to the G20 Summit in commemoration of the 'International Year of Millets'?

A. Kundra Bati Mandia

B. Jasra

C. Raimati Ghiuria

D. Juana

SSBCrack EXAMS

Q. Who is known as the 'Queen of Millet' and was invited to the G20 Summit in commemoration of the 'International Year of Millets'?

A. Kundra Bati Mandia

B. Jasra

C. Raimati Ghiuria

D. Juana

Raimati Ghiuria, a tribal farmer from Odisha's Koraput district, earned the title 'Queen of Millet' and was invited to the G20 Summit in recognition of her efforts in preserving 30 varieties of millets and training women in their cultivation.

SSBCrack EXAMS

Q. Which space agency was honoured with the Leif Erikson Lunar Prize for its unwavering commitment to lunar exploration?

A. ISRO

B. NASA

C. ESA

D. CNSA

The Leif Erikson Lunar Prize, named after the legendary Norse explorer Leif Erikson, is an annual accolade presented by the Exploration Museum in Husavik, Iceland. ISRO, the Indian Space Research Organisation, received the Leif Erikson Lunar Prize as recognition for its significant contributions and commitment to lunar exploration, highlighting the achievements of the Chandrayaan-3 mission.

SSBCrack EXAMS

Q. Who has received the Nobel Peace Prize for 2023?

A. Ales Bilyatsky

B. Narges Mohammadi

C. Center for Civil Liberties

D. All of the above

SSBCrack EXAMS

Q. Which country's film won the Golden Royal Bengal Tiger Award for Best Film at the 29th Kolkata International Film Festival?

A. Israel

B. Finland

C. Italy

D. Japan

SSBCrack EXAMS

Q. Which country's film won the Golden Royal Bengal Tiger Award for Best Film at the 29th Kolkata International Film Festival?

A. Israel

B. Finland

C. Italy

D. Japan

'Children of Nobody,' an Israeli film, was honoured with the Golden Royal Bengal Tiger Award for Best Film at the 29th Kolkata International Film Festival. The film, inspired by a true story, focuses on the overlooked individuals at the fringes of society.

SSBCrack EXAMS

Q. How many books were declared joint winners of the Gaja Capital Business Book Prize 2023?

A. 5

B. 3

C. 2

D. 4

SSBCrack EXAMS

Q. How many books were declared joint winners of the Gaja Capital Business Book Prize 2023?

A. 5

B. 3

C. 2

D. 4

The Gaja Capital Business Book Prize 2023 honoured two outstanding narratives, "Against All Odds: The IT Story of India" and "Winning Middle India: The Story of India's New-Age Entrepreneurs," as joint winners, providing insights into India's dynamic business landscape.

SSBCrack EXAMS

Q. In which country did three Indian Armed Forces officers receive the 'Golden Owl' award for their outstanding performance?

A. Sri Lanka

B. Bangladesh

C. Nepal

D. Bhutan

SSBCrack EXAMS

Q. In which country did three Indian Armed Forces officers receive the 'Golden Owl' award for their outstanding performance?

A. Sri Lanka

B. Bangladesh

C. Nepal

D. Bhutan

Three Indian Armed Forces officers have been recognized for their exceptional performance at the Defence Services Command and Staff College (DSCSC) in Sri Lanka, where they received the prestigious 'Golden Owl' award.

SSBCrack EXAMS

Q. Who has been named the 2023 ITF World Champions by the International Tennis Federation?

A. Federer and Osaka

B. Nadal and Halep

C. Djokovic and Sabalenka

D. Murray and Pliskova

SSBCrack EXAMS

Q. Who has been named the 2023 ITF World Champions by the International Tennis Federation?

A. Federer and Osaka

B. Nadal and Halep

C. Djokovic and Sabalenka

D. Murray and Pliskova

Novak Djokovic and Aryna Sabalenka earned the title of 2023 ITF World Champions for their exceptional performances, with Djokovic achieving his eighth ITF World Champion award.

SSBCrack EXAMS

Q. The first black American to win the Nobel Prize for literature is

A. Aurthe Ashe

B. Martin Luther King

C. Toni Morrison

D. Nelson Mandela

SSBCrack EXAMS

Q. The first black American to win the Nobel Prize for literature is

A. Aurthe Ashe

B. Martin Luther King

C. Toni Morrison

D. Nelson Mandela

SSBCrack EXAMS

Q. Mother Teresa won the Nobel Prize for Peace in

A. 1992

B. 1979

C. 1988

D. 1954

SSBCrack EXAMS

Q. Mother Teresa won the Nobel Prize for Peace in

A. 1992

B. 1979

C. 1988

D. 1954

SSBCrack EXAMS

Q. Danish Siddiqui posthumously got which city's Press Club's RedInk Award?

A. Chennai

B. Mumbai

C. Delhi

D. Pune

SSBCrack EXAMS

Q. Danish Siddiqui posthumously got which city's Press Club's RedInk Award?

A. Chennai

B. Mumbai

C. Delhi

D. Pune

SSBCrack EXAMS

Q. Who has been honoured with the Hindi Sahitya Bharati Award?

A. Kabir Singh

B. Tapan Bandopadhyay

C. Bratya Basu

D. Krishna Prakash

SSBCrack EXAMS

Q. Who has been honoured with the Hindi Sahitya Bharati Award?

A. Kabir Singh

B. Tapan Bandopadhyay

C. Bratya Basu

D. Krishna Prakash

Krishna Prakash, renowned for leading Mumbai Police's special counterterrorism team, Force One, has been honoured with the prestigious Hindi Sahitya Bharati Award. This award recognizes his contributions and achievements, including his leadership role in counterterrorism efforts and his initiatives to promote cultural and literary endeavours.

SSBCrack EXAMS

Q. When is India aiming to land an astronaut on the moon, as revealed by ISRO Chief S Somanath?

A. 2030

B. 2035

C. 2040

D. 2045

SSBCrack EXAMS

Q. When is India aiming to land an astronaut on the moon, as revealed by ISRO Chief S Somanath?

A. 2030

B. 2035

C. 2040

D. 2045

ISRO Chief S Somanath announced that India aims to land an astronaut on the moon by 2040, as part of the upcoming Chandrayaan-4 mission, highlighting India's ambitious lunar exploration goals and the progress in ISRO's space projects.

SSBCrack EXAMS

Q. When is the International Day of Human Space Flight celebrated?

A. April 10

B. April 12

C. April 15

D. April 20

SSBCrack EXAMS

Q. When is the International Day of Human Space Flight celebrated?

A. April 10

B. April 12

C. April 15

D. April 20

The International Day of Human Space Flight is celebrated on April 12 each year, marking the historic achievement of Yuri Gagarin's orbit around Earth aboard the Vostok 1 spacecraft, which initiated the space era for humanity and contributed significantly to space exploration.

SSBCrack EXAMS

Q. With which country does India conduct the joint military exercise DUSTLIK?

A. Oman

B. Uzbekistan

C. Kazakhstan

D. Turkmenistan

SSBCrack EXAMS

Q. With which country does India conduct the joint military exercise DUSTLIK?

A. Oman

B. Uzbekistan

C. Kazakhstan

D. Turkmenistan

The fifth edition of Exercise DUSTLIK takes place in Uzbekistan, marking a significant step in strengthening bilateral relations and enhancing military cooperation between India and Uzbekistan through joint training sessions focusing on sub conventional operations.

SSBCrack EXAMS

Q. Who has been honored with the 'Indian Film Personality of the Year' award at the 53rd International Film Festival?

A. Rajinikanth

B. Amitabh Bachchan

C. Chiranjeevi

D. Salman Khan

SSBCrack EXAMS

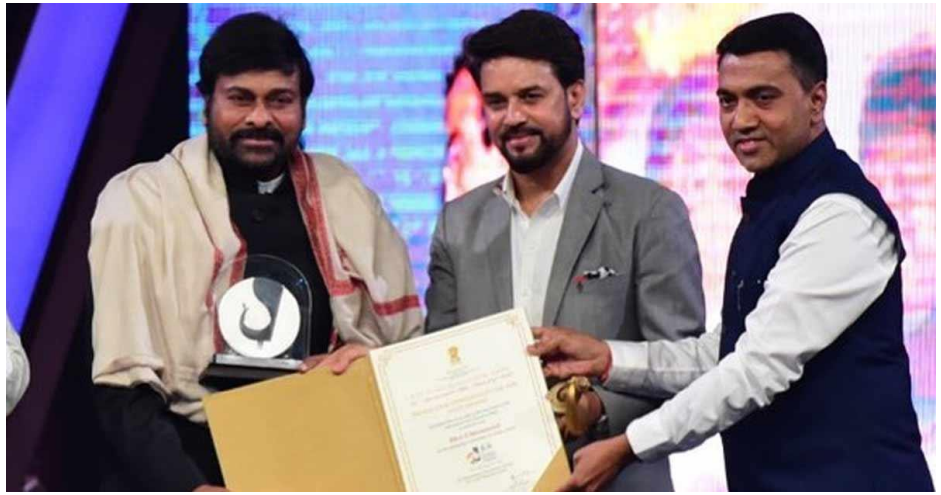

Q. Who has been honored with the 'Indian Film Personality of the Year' award at the 53rd International Film Festival?

A. Rajinikanth

B. Amitabh Bachchan

C. Chiranjeevi

D. Salman Khan

- Chiranjeevi has been awarded the Indian Film Personality of the Year 2022 at the 53rd International Film Festival.
- Chiranjeevi has worked in Hindi, Tamil and Kannada films.
- He has also received 10 Filmfare Awards and four Nandi Awards.

SSBCrack EXAMS

Q. Who has recently won the 'World Green City' award?

A. Paris

B. Hyderabad

C. London

D. Oslo

SSBCrack EXAMS

Q. Who has recently won the 'World Green City' award?

A. Paris

B. Hyderabad

C. London

D. Oslo

- Hyderabad has won the award at the International Association of Horticulture Producers (AIPH) 2022 World Green City Awards held on 14 October in Jeju, South Korea.
- Apart from this, Hyderabad has also won the award in the category of 'Living Green for Economic Recovery and Inclusive Growth' given to it for the state's 'Telangana Haritaharam' programme.

SSBCrack EXAMS

Q. Who among the following has received the Nobel Prize in Economics?

A. Ben Brennanki

B. Douglas Diamond

C. Philip H. Dewig

D. All of the above

SSBCrack EXAMS

Q. Who among the following has received the Nobel Prize in Economics?

A. Ben Brennanki

B. Douglas Diamond

C. Philip H. Dewig

D. All of the above

- The Nobel Prize in Economics for the year 2022 has been jointly given to Ben S. Bernanke, former chairman of the US Federal Reserve, and two US economists Douglas W. Diamond and Philip H. Diebwig.
- This award has been given to him for his research in the field of bank and financial crisis.

SSBCrack EXAMS

Q. Who has received the Nobel Peace Prize for 2022?

A. Ales Bilyatsky

B. Memorial

C. Center for Civil Liberties

D. All of the above

SSBCrack EXAMS

Q. Who has received the Nobel Peace Prize for 2022?

A. Ales Bilyatsky

B. Memorial

C. Center for Civil Liberties

D. All of the above

- The Nobel Peace Prize for 2022 has been announced to be awarded to Belarusian human rights advocate Ales Bilyatsky, Russian human rights organization 'Memorial' and Ukraine's human rights organization 'Center for Civil Liberties'.
- The names were announced in Oslo by Berit Reis Andersen, chairman of the Norwegian Nobel Committee.

SSBCrack EXAMS

Q. Who has received the 2022 Nobel Prize in Literature?

A. Allen's Aspect

B. Carl Barry Sharpless

C. Anton Zeilinger

D. Annie Arnox

- The Nobel Prize in Literature for the year 2022 has been awarded to 82-year-old French writer Anne Arnoux.
- Annie has written several articles on bold clinical acuity through her writing.
- The Academy of Sweden has awarded this French writer th Nobel Prize for boldly expressing her personal experiences with the systems.

SSBCrack EXAMS

Q. Who among the following has received the Nobel Prize in Chemistry?

A. Caroline Bertozzi

B. Morton Meldl

C. Barry Sharpless

D. All of the above

SSBCrack EXAMS

Q. Who among the following has received the Nobel Prize in Chemistry?

A. Caroline Bertozzi

B. Morton Meldl

C. Barry Sharpless

D. All of the above

- The Nobel Prize in Chemistry in the year 2022 has been jointly awarded to Carolyn Bertozzi, Morton Medel and Barry Sharpless for their effective research into the treatment of cancer.
- This award has been given for the work done on Snipping of Molecules Together.
- Caroline Bertozzi and Barry Sharpless of the United States, and Morten Meldl, a Danish scientist, were noted for their work on click chemistry and bioorthogonal reactions.

SSBCrack EXAMS

Q. The term “Stopper, Defender” are used in:

A. Volleyball

B. Tennis

C. Snooker

D. Football

SSBCrack EXAMS

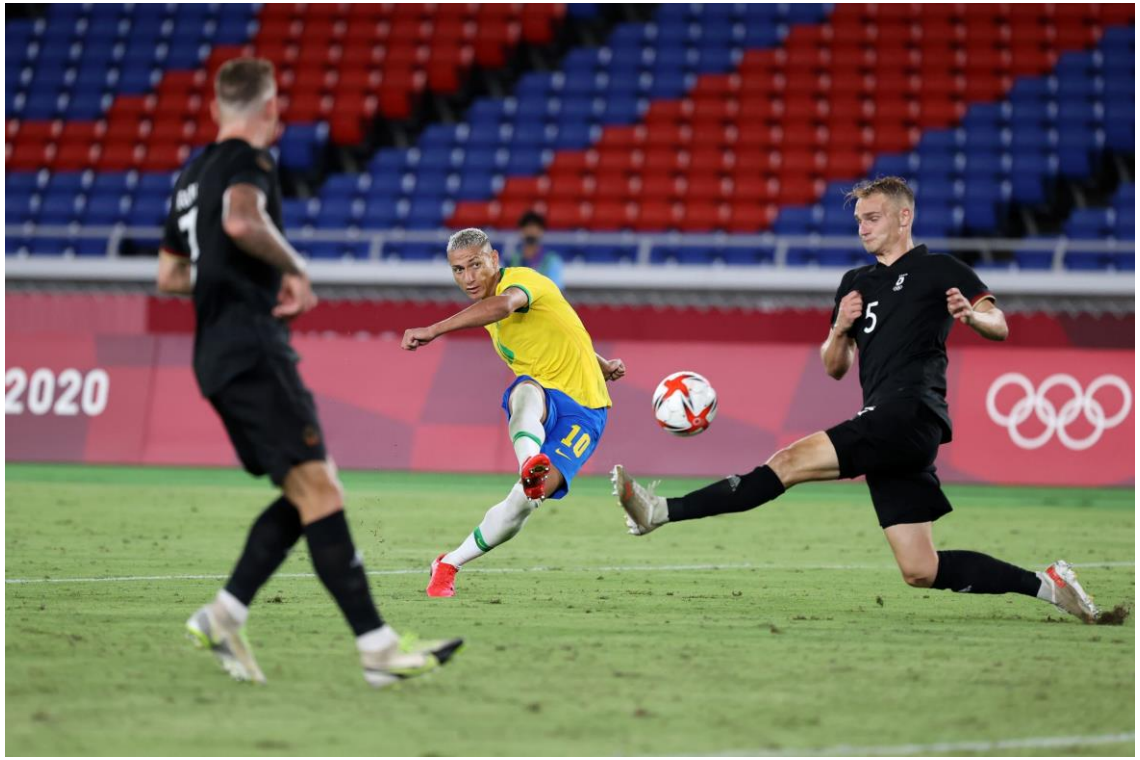

Q. The term "Stopper, Defender" are used in:

A. Volleyball

B. Tennis

C. Snooker

D. Football

SSBCrack EXAMS

Q. Freestyle is the term used in _____.

A. polo

B. golf

C. wrestling

D. baseball

SSBCrack EXAMS

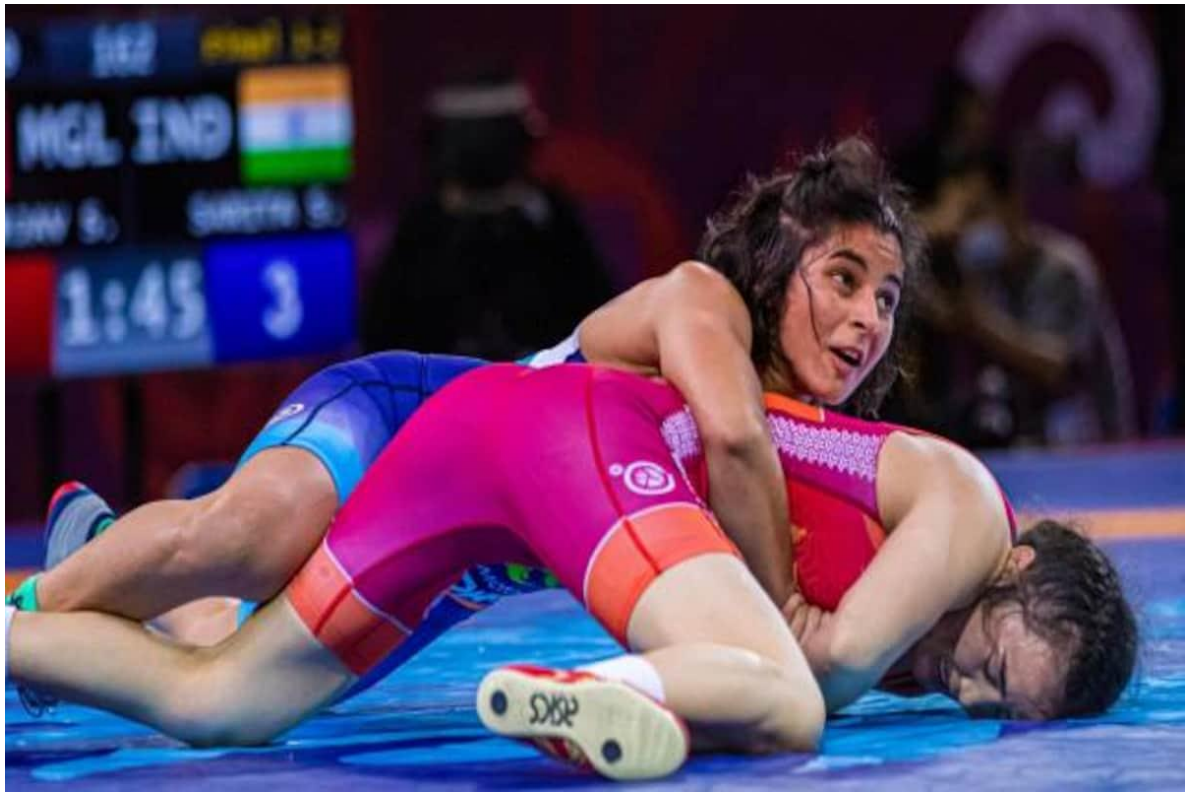

Q. Freestyle is the term used in _____.

A. polo

B. golf

C. **wrestling**

D. baseball

SSBCrack EXAMS

Q. The term 'Jerk' is associated with which sport?

A. Weightlifting

B. Swimming

C. Cricket

D. Tennis

SSBCrack EXAMS

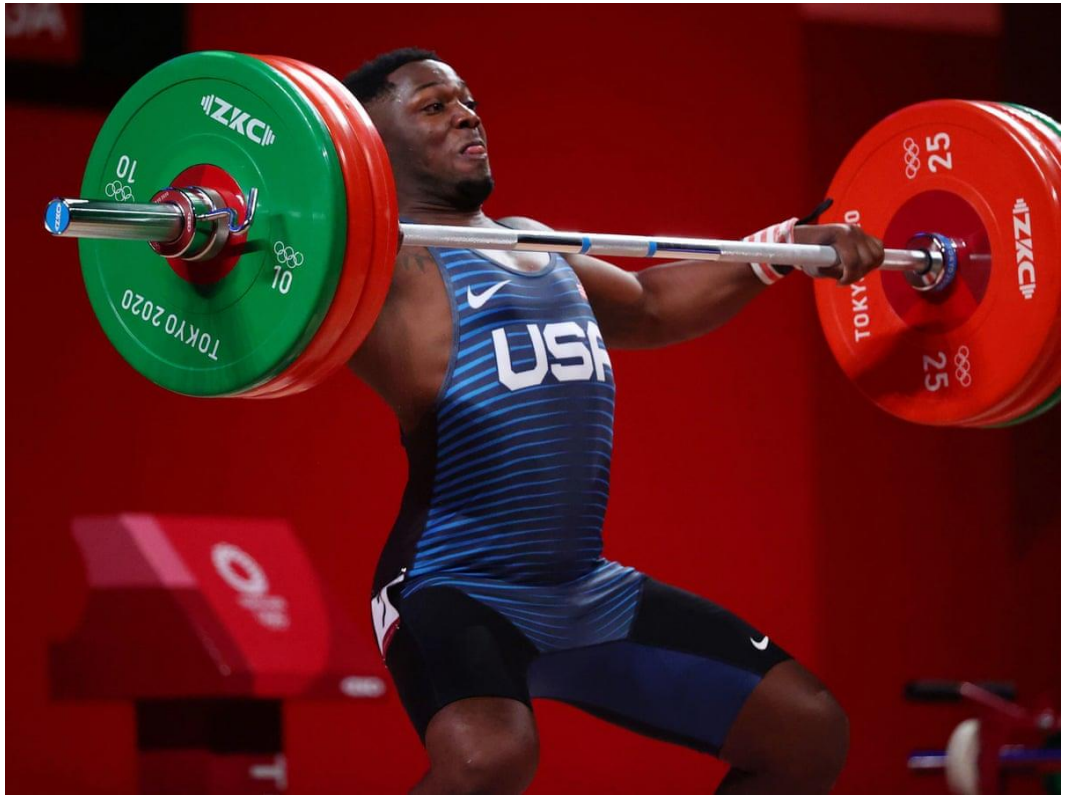

Q. The term 'Jerk' is associated with which sport?

A. **Weightlifting**

B. Swimming

C. Cricket

D. Tennis

SSBCrack EXAMS

Q. The term 'double fault' is associated with which sport?

A. Basketball

B. Football

C. Tennis

D. Golf

SSBCrack EXAMS

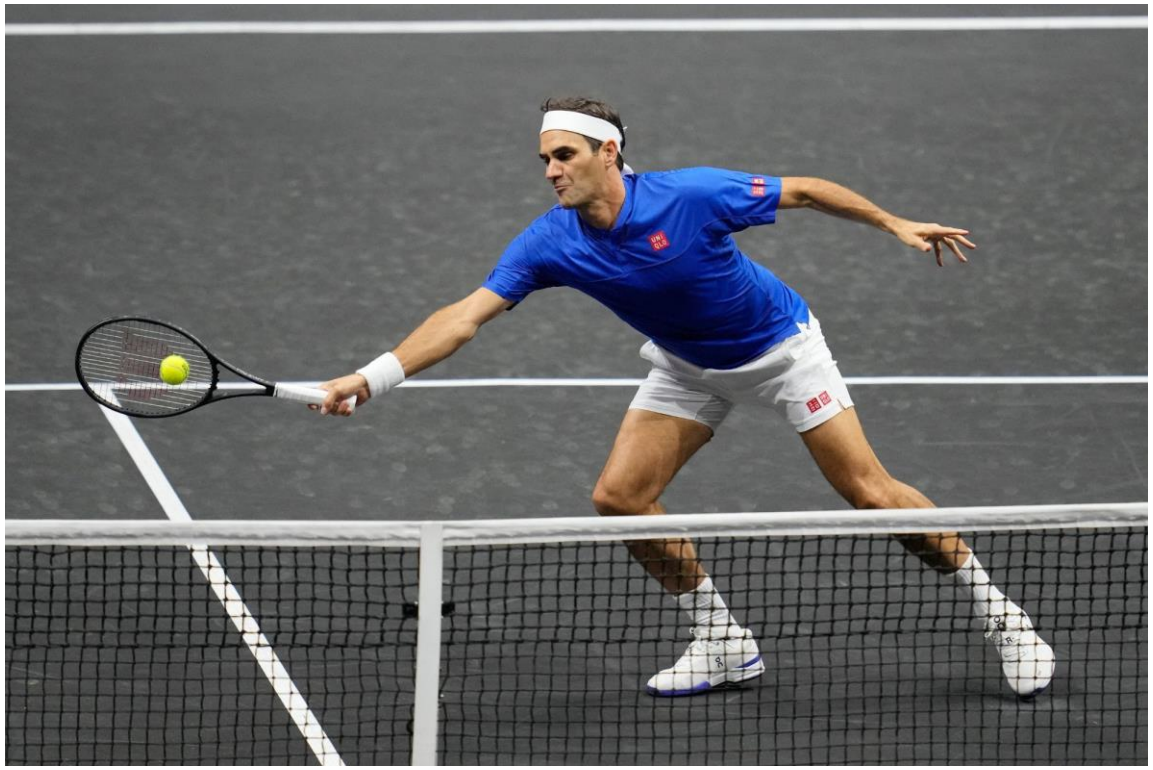

Q. The term 'double fault' is associated with which sport?

A. Basketball

B. Football

C. Tennis

D. Golf

SSBCrack EXAMS

Q. In Golf game what is term used for a short shot intended to play the ball onto the green and as near to the hole as possible?

A. Drive

B. Chip

C. Eagle

D. Birdie

SSBCrack EXAMS

Q. In Golf game what is term used for a short shot intended to play the ball onto the green and as near to the hole as possible?

A. Drive

B. Chip

C. Eagle

D. Birdie

SSBCrack EXAMS

Q. Which of the following sports and term is not correctly matched?

A. Golf - Stymie

B. Archery - Bull’s Eye

C. Swimming - Blue line

D. Billiards - Hazard

SSBCrack EXAMS

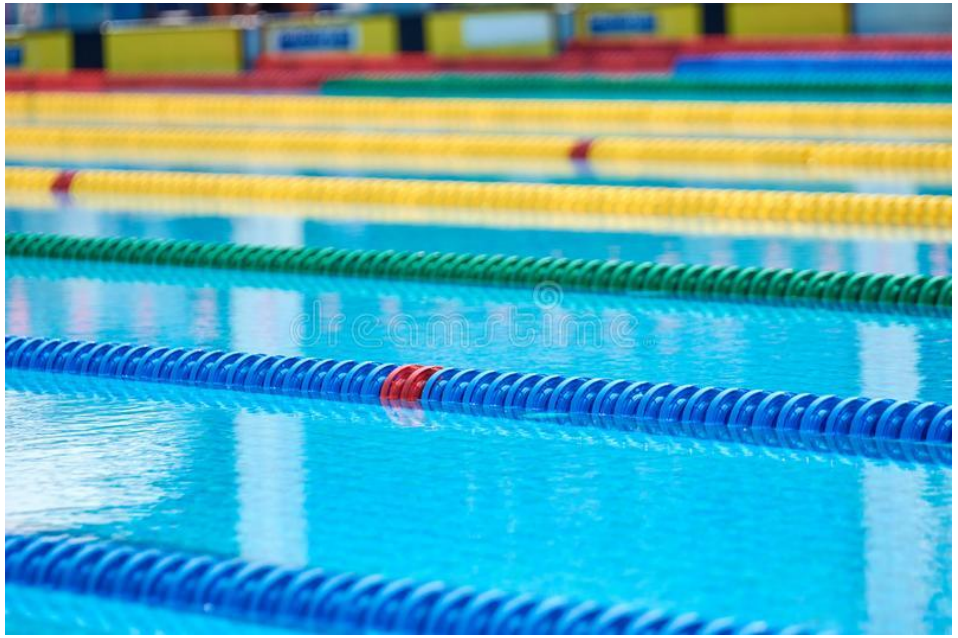

Q. Which of the following sports and term is not correctly matched?

A. Golf - Stymie

B. Archery - Bull's Eye

C. Swimming - Blue line

D. Billiards - Hazard

SSBCrack EXAMS

Q. The term Advantage, Halfway Line, and 16 Yard Hit are associated with which of the following sports?

A. Cricket

B. Badminton

C. Golf

D. Hockey

SSBCrack EXAMS

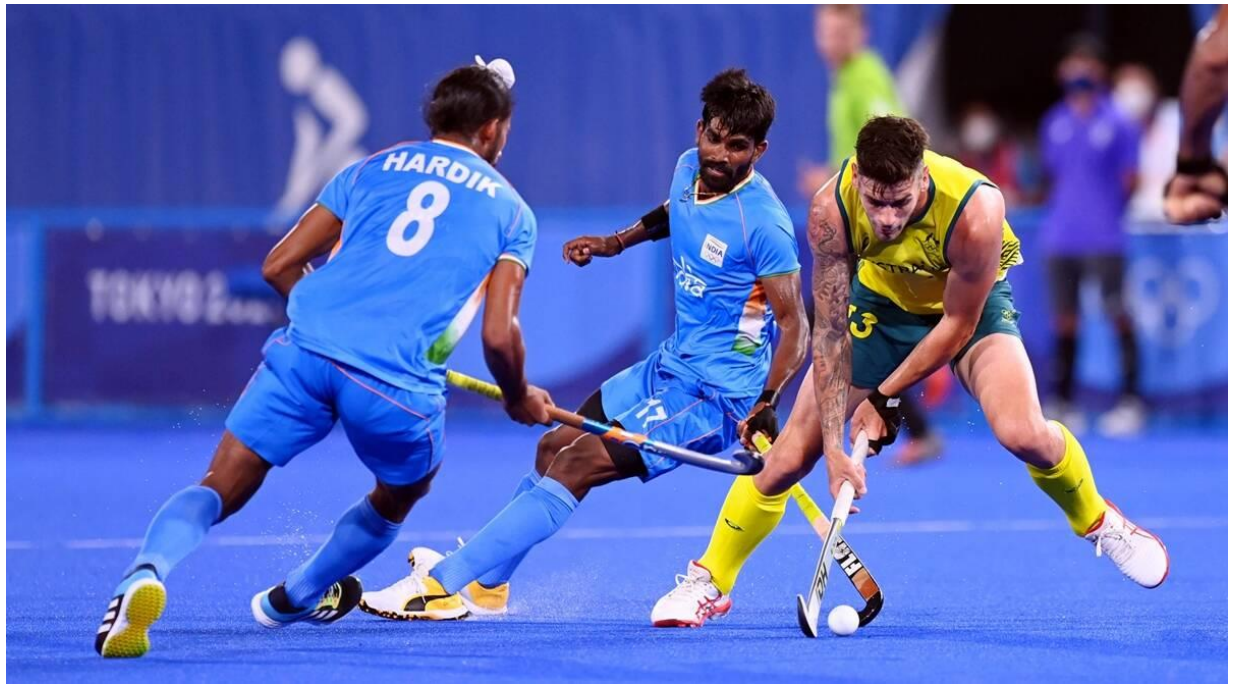

Q. The term Advantage, Halfway Line, and 16 Yard Hit are associated with which of the following sports?

A. Cricket

B. Badminton

C. Golf

D. Hockey

SSBCrack EXAMS

Q. Penalty Corner is related to which of the following sports?

A. Football

B. Cricket

C. Hockey

D. Tennis

SSBCrack EXAMS

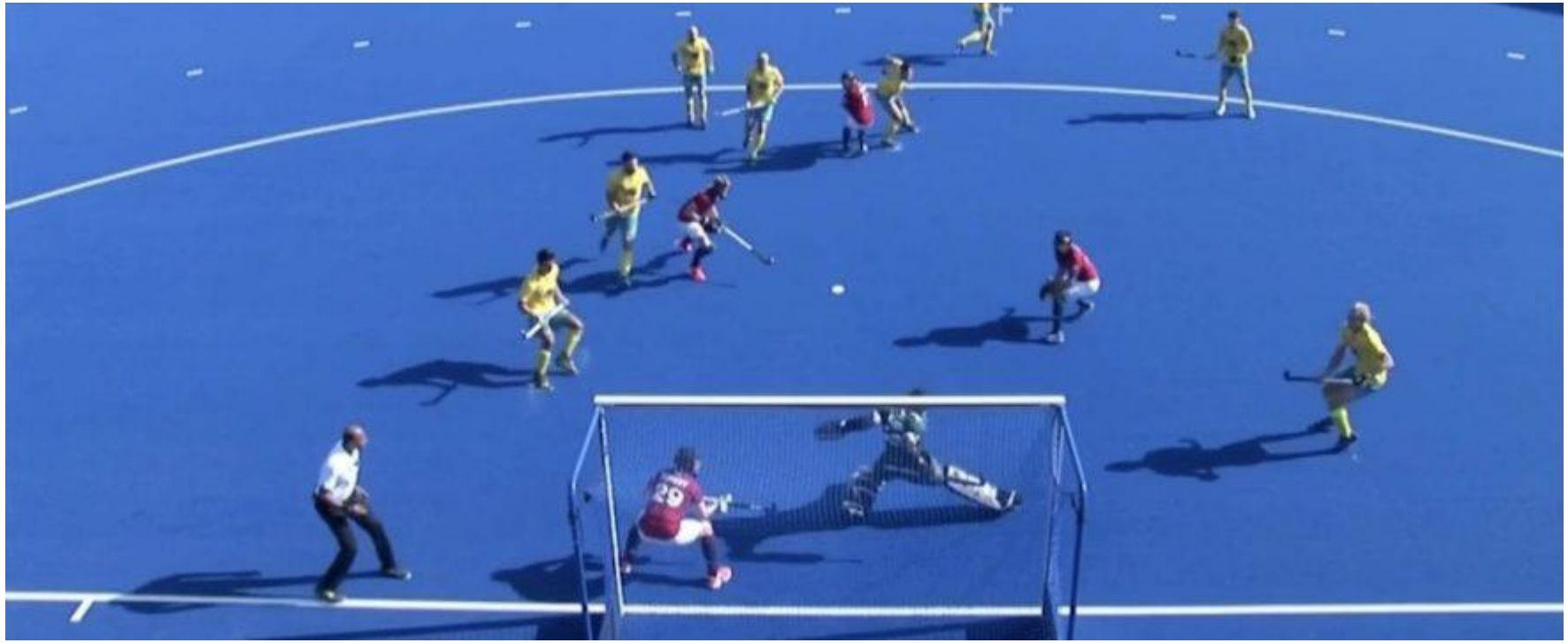

Q. Penalty Corner is related to which of the following sports?

A. Football

B. Cricket

C. **Hockey**

D. Tennis

SSBCrack EXAMS

Q. Chinaman, Crease, and Duck are related to which of the following sports?

A. Football

B. Cricket

C. Hockey

D. Tennis

SSBCrack EXAMS

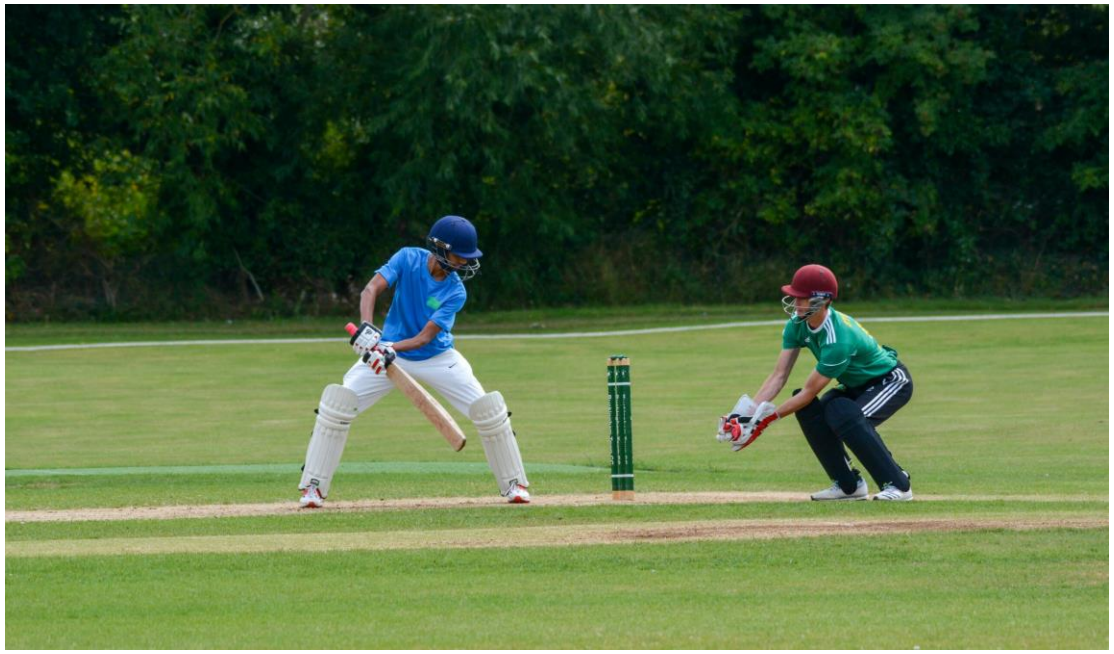

Q. Chinaman, Crease, and Duck are related to which of the following sports?

A. Football

B. Cricket

C. Hockey

D. Tennis

SSBCrack EXAMS

Q. "Showjumping" terminology is associated with which of the following sports?

A. Football

B. Hockey

C. Rugby Football

D. Horse – Riding

SSBCrack EXAMS

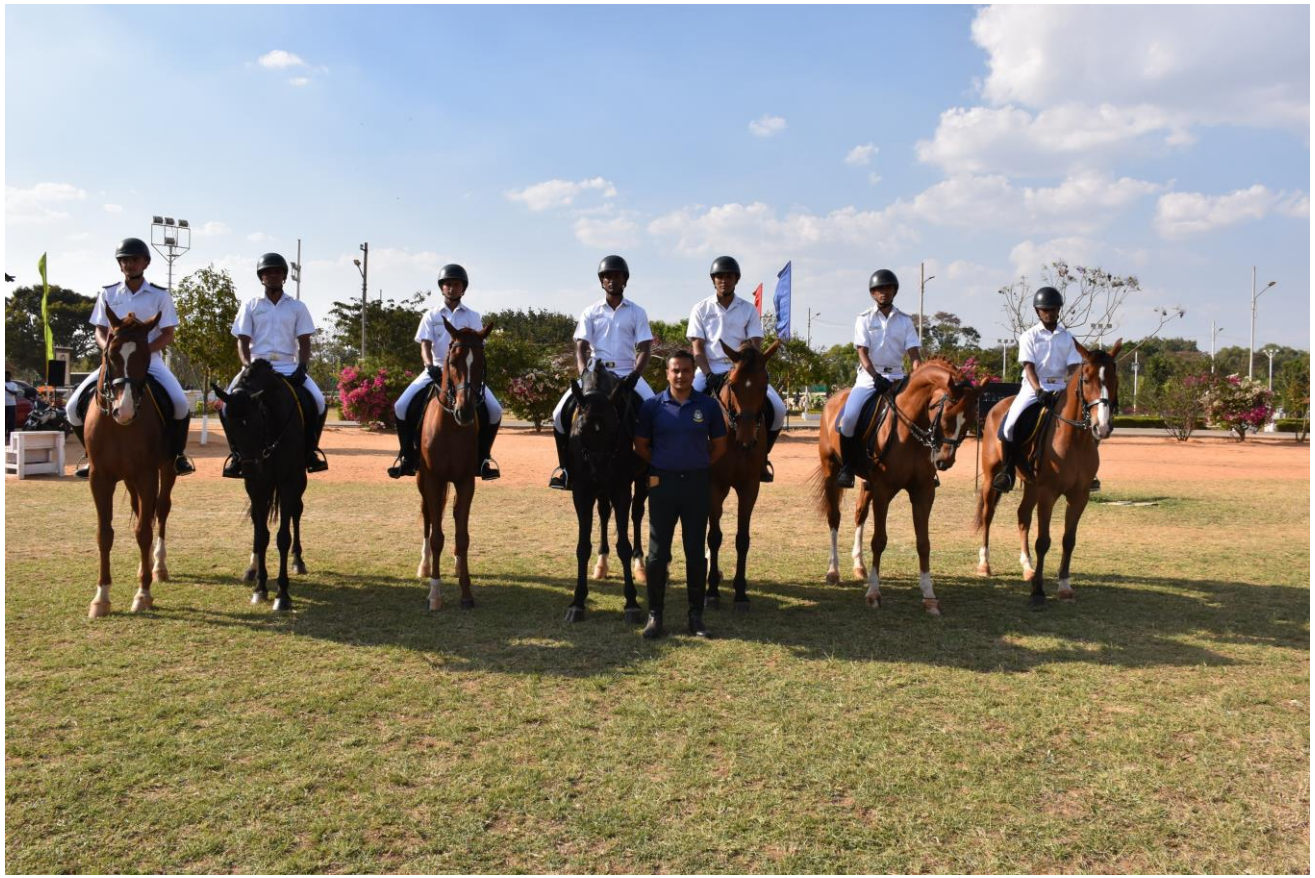

Q. "Showjumping" terminology is associated with which of the following sports?

A. Football

B. Hockey

C. Rugby Football

D. Horse – Riding

SSBCrack EXAMS

Q. Chop, Half Volley are related to which of the following sports?

A. Football

B. Cricket

C. Hockey

D. Table Tennis

SSBCrack EXAMS

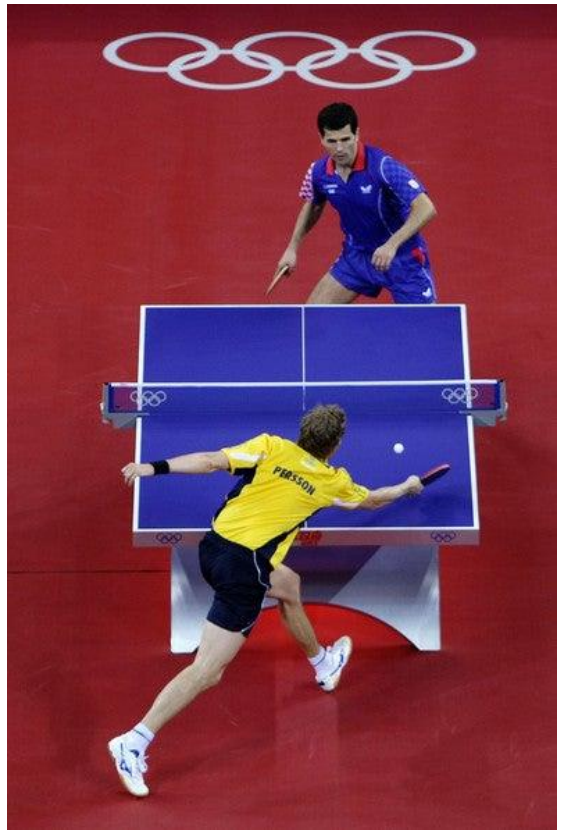

Q. Chop, Half Volley are related to which of the following sports?

A. Football

B. Cricket

C. Hockey

D. Table Tennis

SSBCrack EXAMS

Q. The term Sidearm, Penetration' is associated with which sport?

A. Basketball

B. Volleyball

C. Tennis

D. Golf

SSBCrack EXAMS

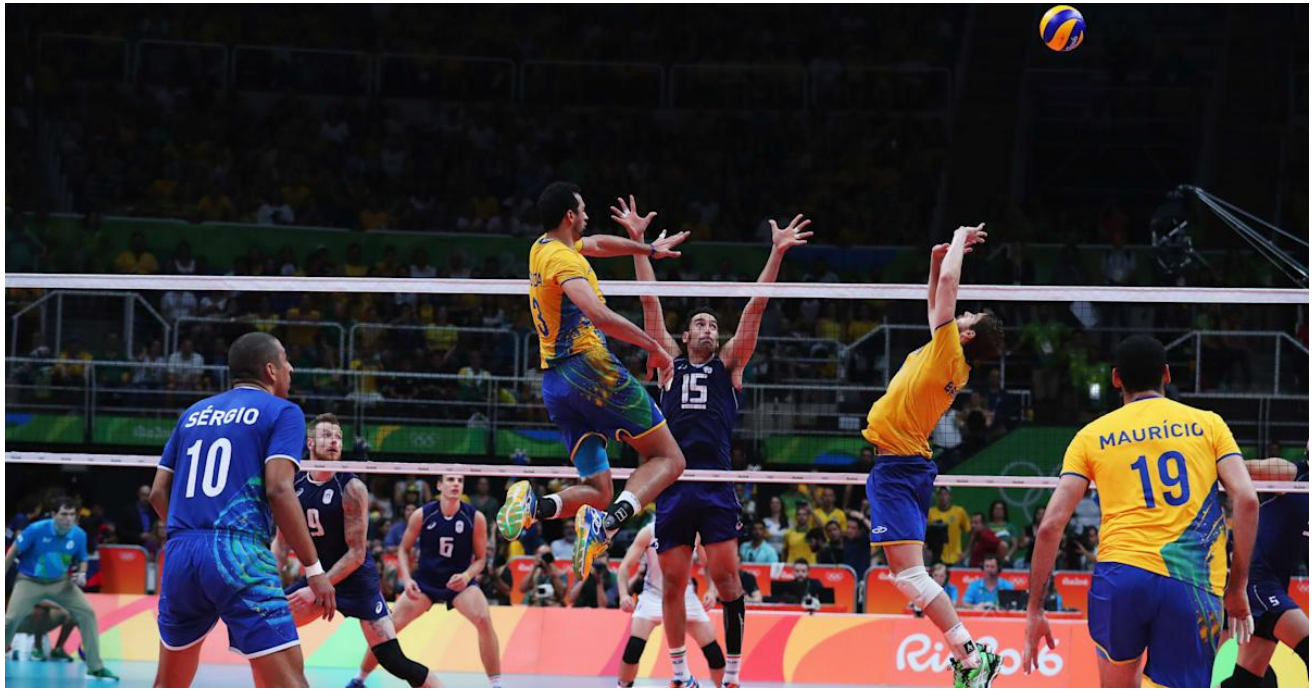

Q. The term Sidearm, Penetration' is associated with which sport?

A. Basketball

B. Volleyball

C. Tennis

D. Golf

SSBCrack EXAMS

Q. The term ‘Haymaker, Liver Shot' is associated with which sport?

A. Boxing

B. Football

C. Tennis

D. Golf

SSBCrack EXAMS

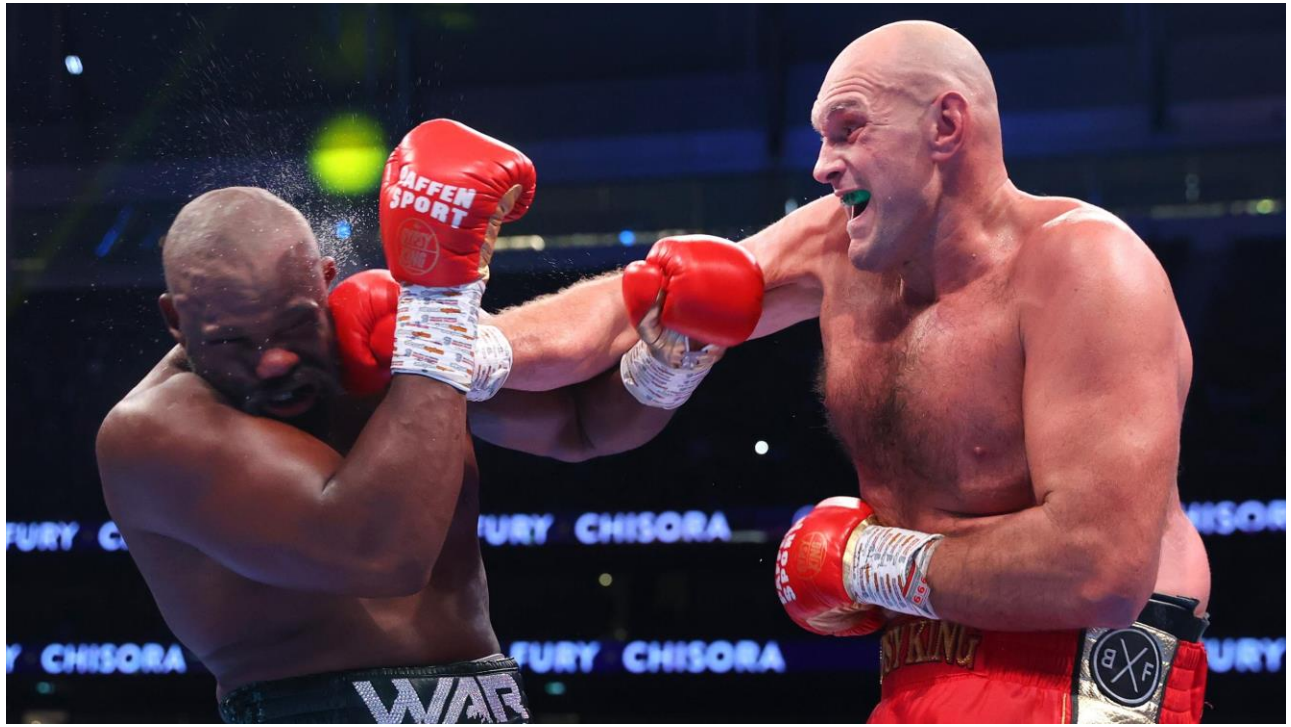

Q. The term ‘Haymaker, Liver Shot' is associated with which sport?

A. Boxing

B. Football

C. Tennis

D. Golf

SSBCrack EXAMS

Q. In Golf game what is term used for a short shot intended to play the ball onto the green and as near to the hole as possible?

A. Drive

B. Chip

C. Eagle

D. Birdie

SSBCrack EXAMS

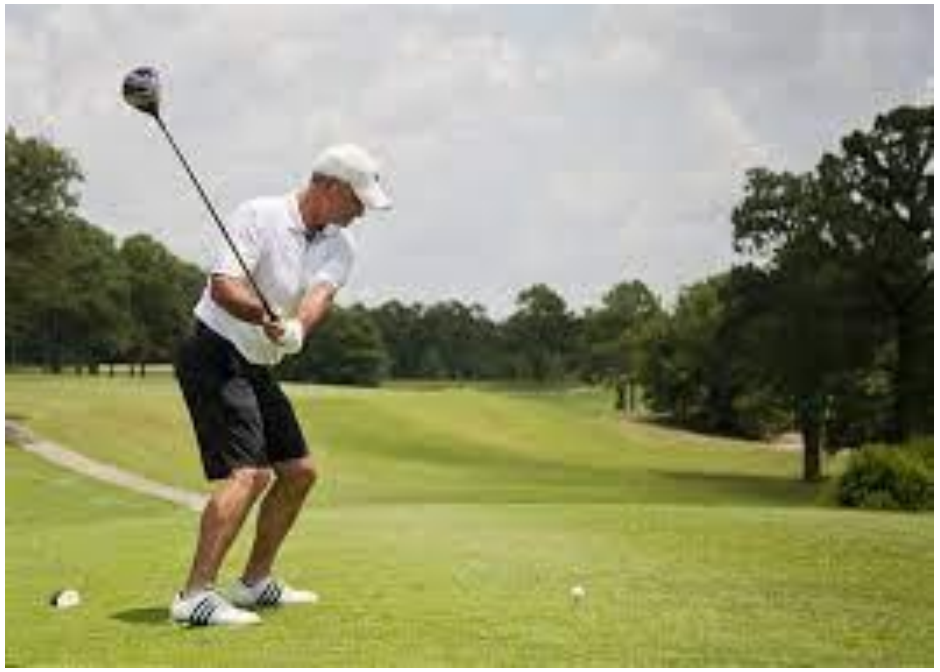

Q. In Golf game what is term used for a short shot intended to play the ball onto the green and as near to the hole as possible?

A. Drive

B. Chip

C. Eagle

D. Birdie

SSBCrack EXAMS

Q. The term Crease, Pavilion is associated with which of the following sports?

A. Cricket

B. Badminton

C. Golf

D. Hockey

SSBCrack EXAMS

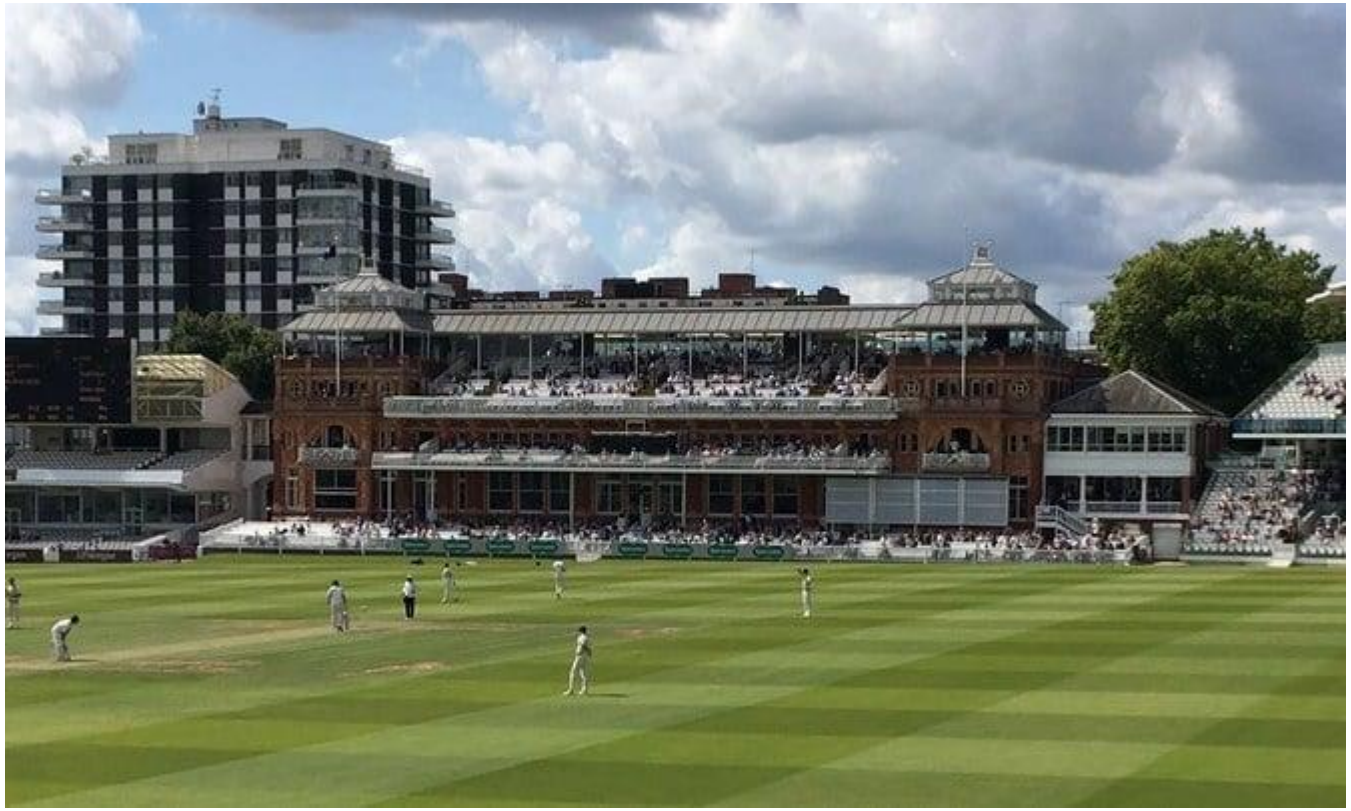

Q. The term Crease, Pavilion is associated with which of the following sports?

A. Cricket

B. Badminton

C. Golf

D. Hockey

SSBCrack EXAMS

Q. The term Advantage, Halfway Line, and 16 Yard Hit are associated with which of the following sports?

A. Cricket

B. Badminton

C. Golf

D. Hockey

SSBCrack EXAMS

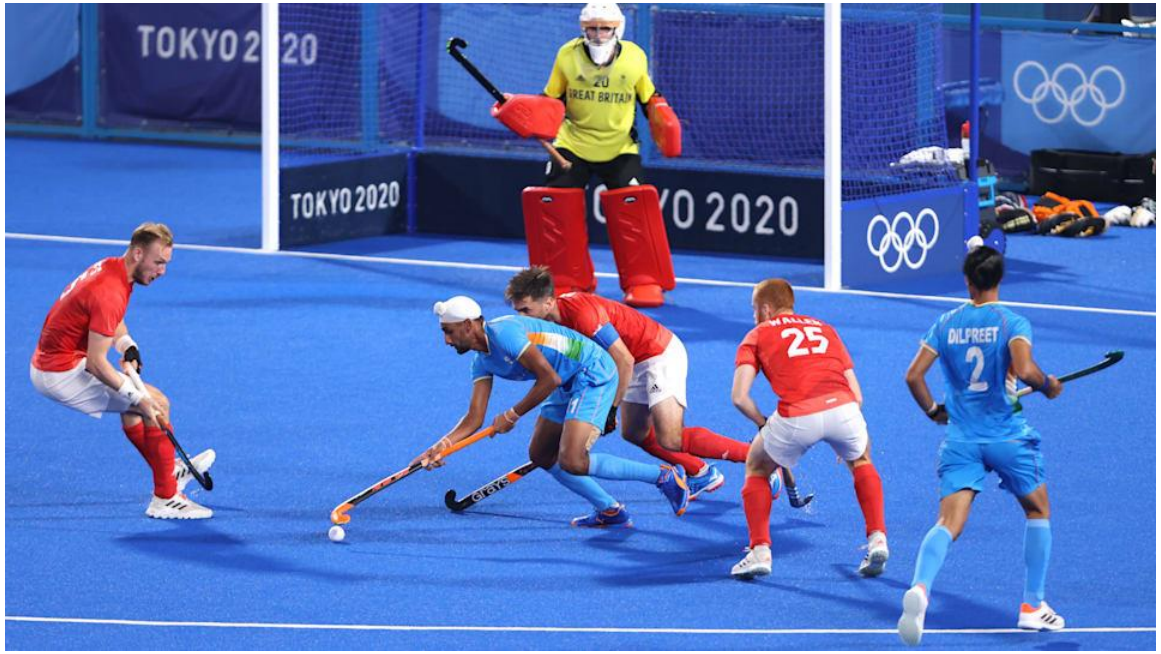

Q. The term Advantage, Halfway Line, and 16 Yard Hit are associated with which of the following sports?

A. Cricket

B. Badminton

C. Golf

D. Hockey

SSBCrack EXAMS

Q. The term “double fault” is used in:

A. Volleyball

B. Tennis

C. Snooker

D. Kabbadi

SSBCrack EXAMS

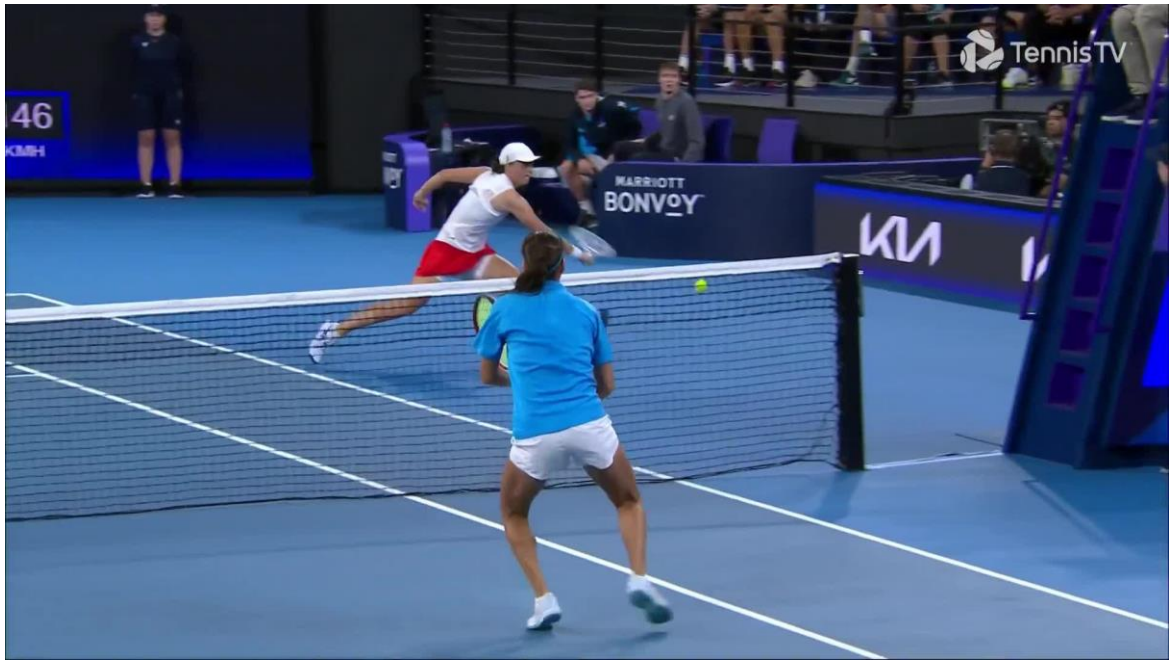

Q. The term "double fault" is used in:

A. Volleyball

B. Tennis

C. Snooker

D. Kabbadi

SSBCrack EXAMS

Q. The national game of Bhutan is:

A. Basketball

B. Badminton

C. Football

D. Archery

SSBCrack EXAMS

Q. The national game of Bhutan is:

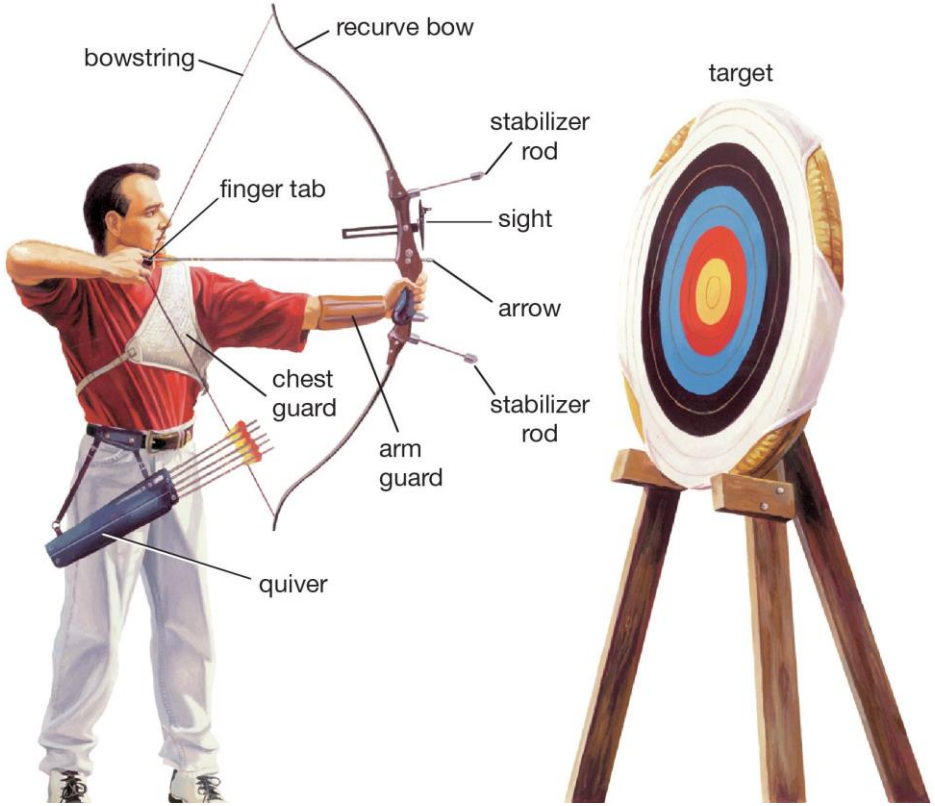

A. Basketball

B. Badminton

C. Football

D. Archery

SSBCrack EXAMS

Q. ‘Deuce’ is a term associated with _____.

A. baseball

B. cricket

C. hockey

D. lawn tennis

SSBCrack EXAMS

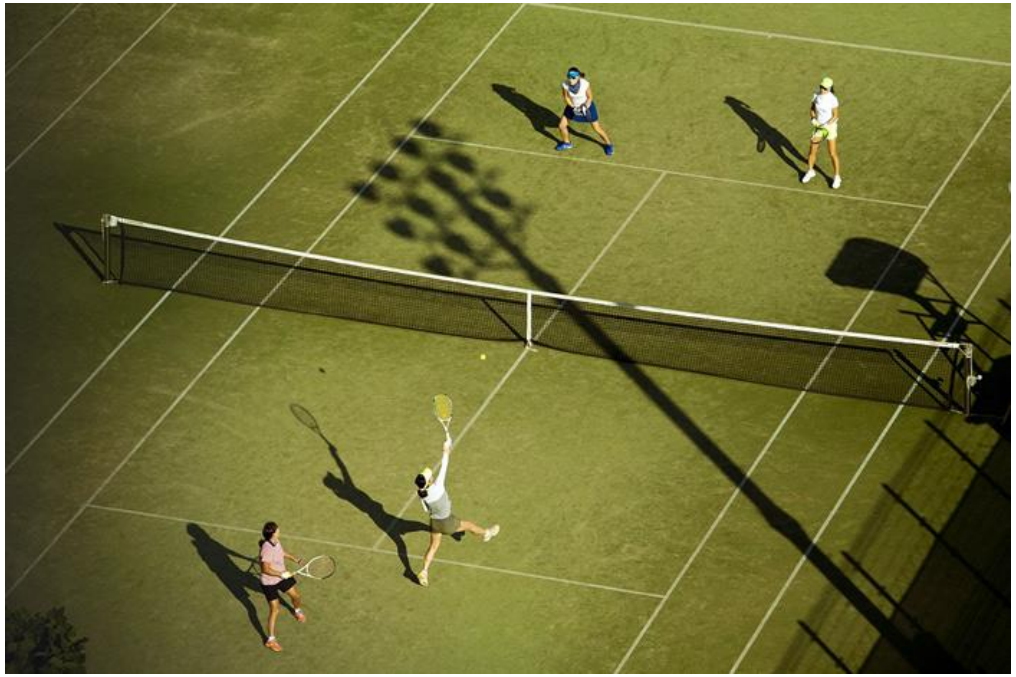

Q. ‘Deuce’ is a term associated with _____.

A. baseball

B. cricket

C. hockey

D. lawn tennis

SSBCrack EXAMS

Q. Birdie, eagle and albatross are all terms used in _____.

A. polo

B. golf

C. football

D. baseball

SSBCrack EXAMS

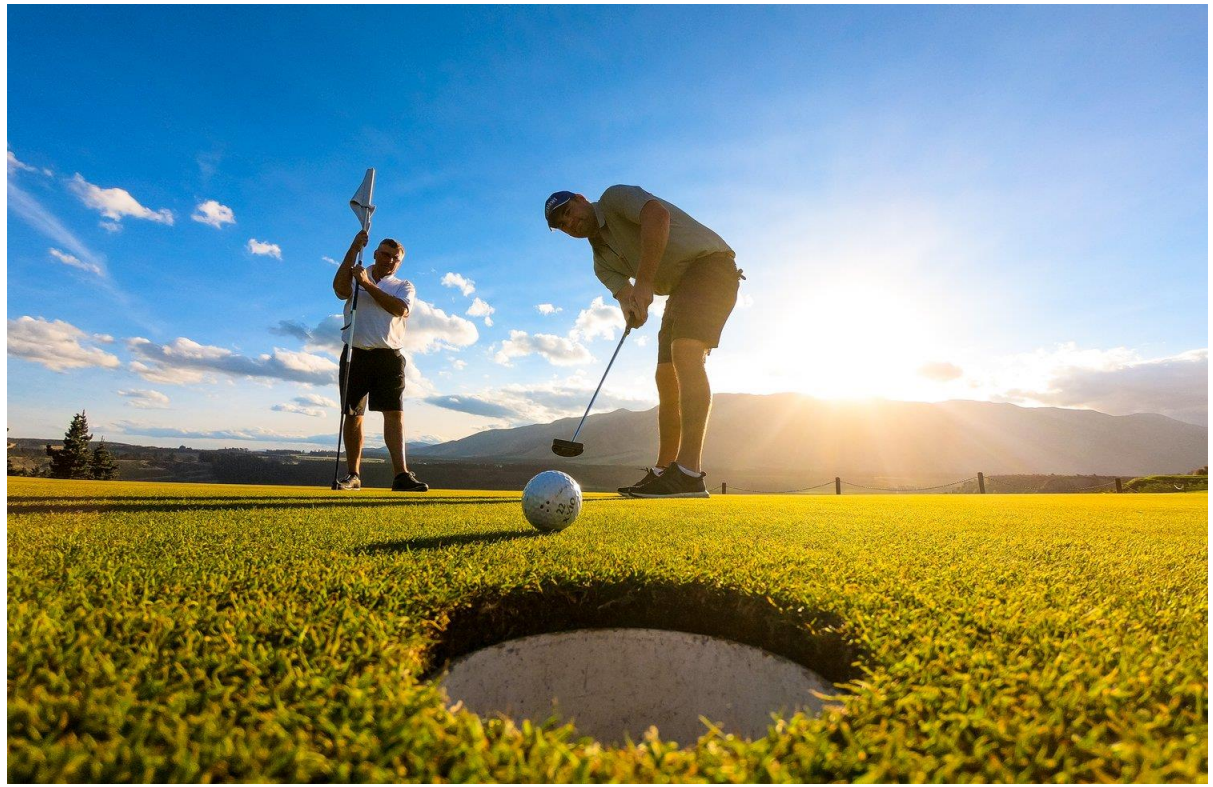

Q. Birdie, eagle and albatross are all terms used in _____.

A. polo

B. golf

C. football

D. baseball

SSBCrack EXAMS

Q. The term ‘Dresses, Showjumping’ is associated with which sport?

A. Football

B. Swimming

C. Cricket

D. Horse Riding

SSBCrack EXAMS

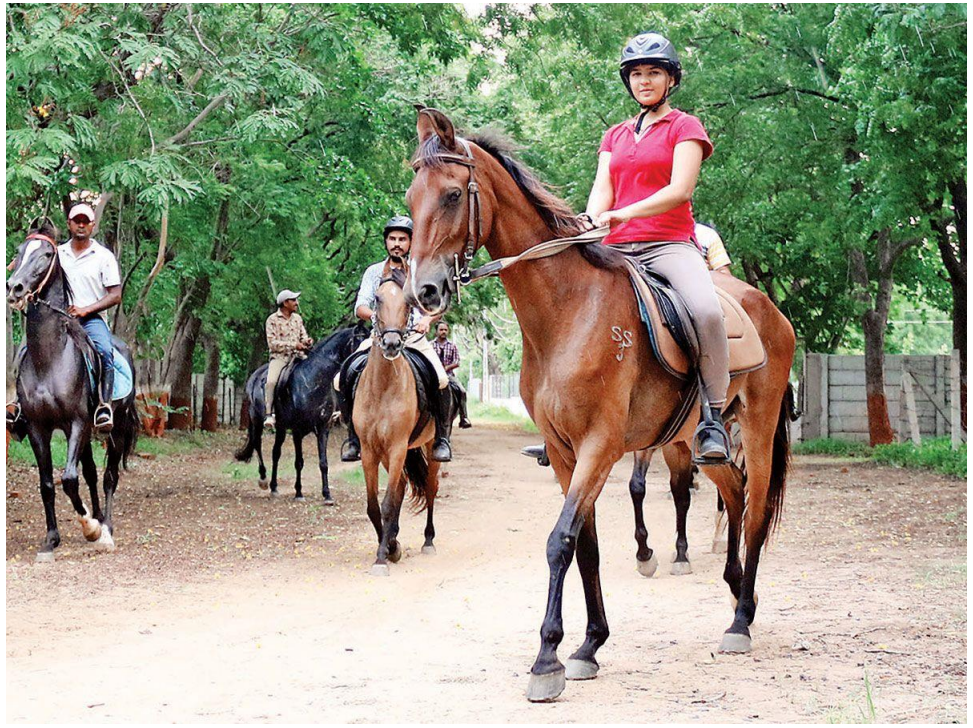

Q. The term 'Dresses, Showjumping' is associated with which sport?

A. Football

B. Swimming

C. Cricket

D. Horse Riding

SSBCrack EXAMS

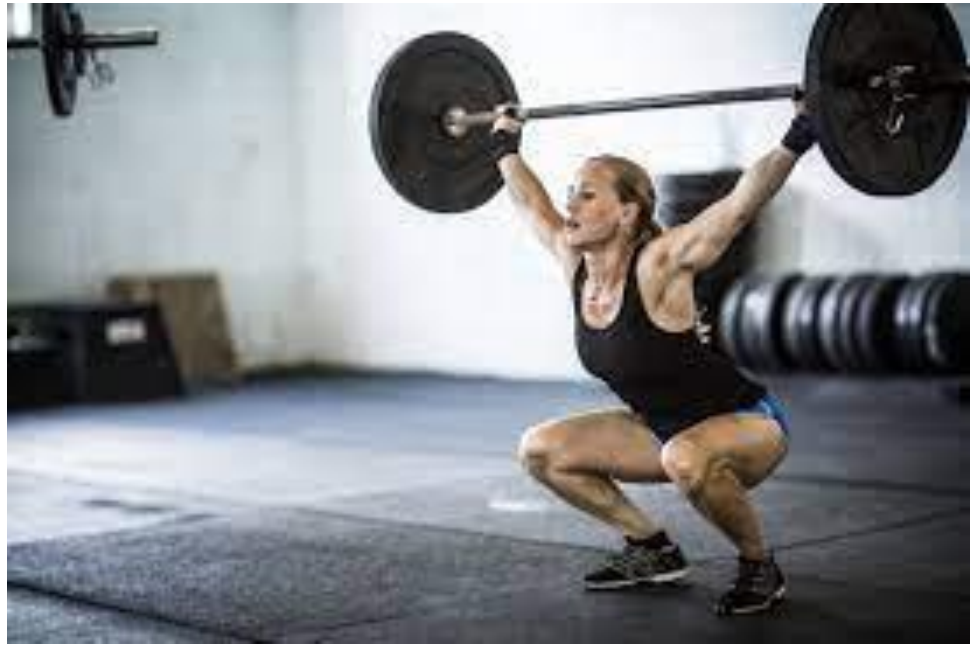

Q. With which game is the word 'Jerk, Snatch' associated?

A. Weight Lifting

B. Basketball and Badminton

C. Cricket and Tennis

D. Tennis and Badminton

SSBCrack EXAMS

Q. With which game is the word 'Jerk, Snatch' associated?

A. **Weight Lifting**

B. Basketball and Badminton

C. Cricket and Tennis

D. Tennis and Badminton

SSBCrack EXAMS

Q. The term ‘Point Race' is associated with which sport?

A. Golf

B. Football

C. Tennis

D. Cycling

SSBCrack EXAMS

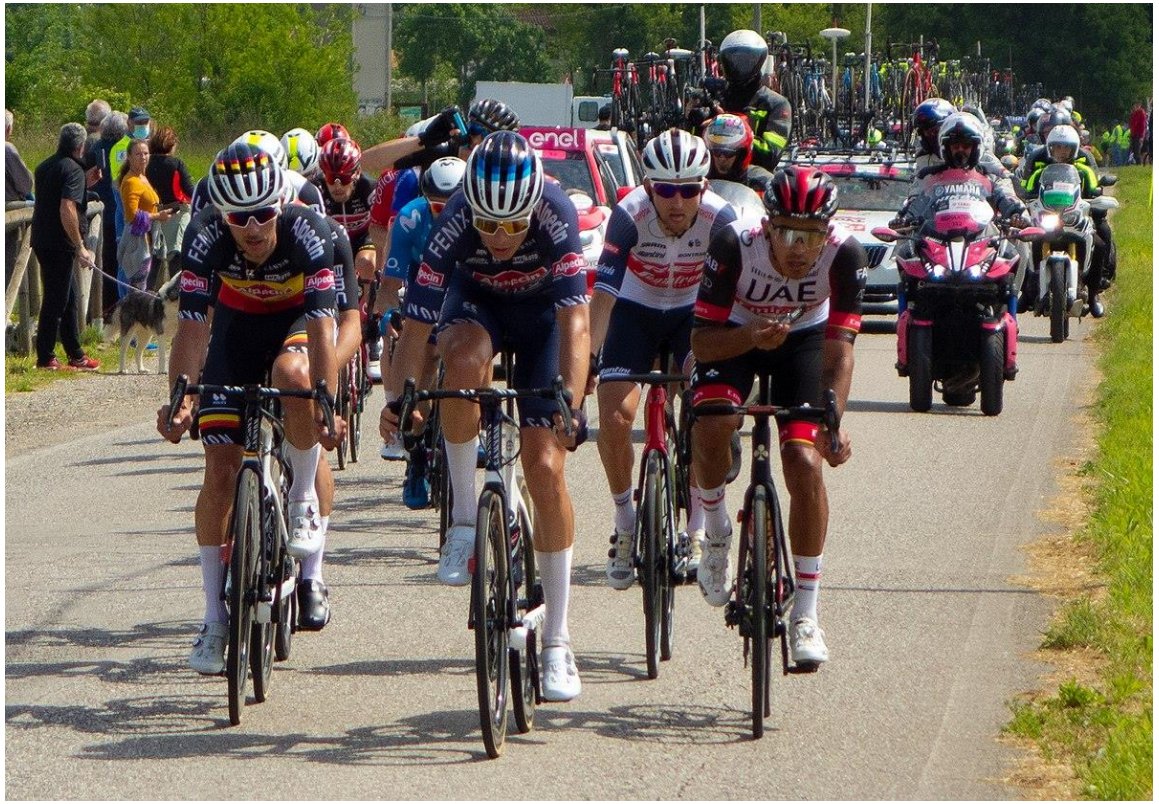

Q. The term ‘Point Race' is associated with which sport?

A. Golf

B. Football

C. Tennis

D. Cycling

SSBCrack EXAMS

Q. Double Eagle, All Square are related to which of the following sports?

A. Football

B. Cricket

C. Golf

D. Tennis

SSBCrack EXAMS

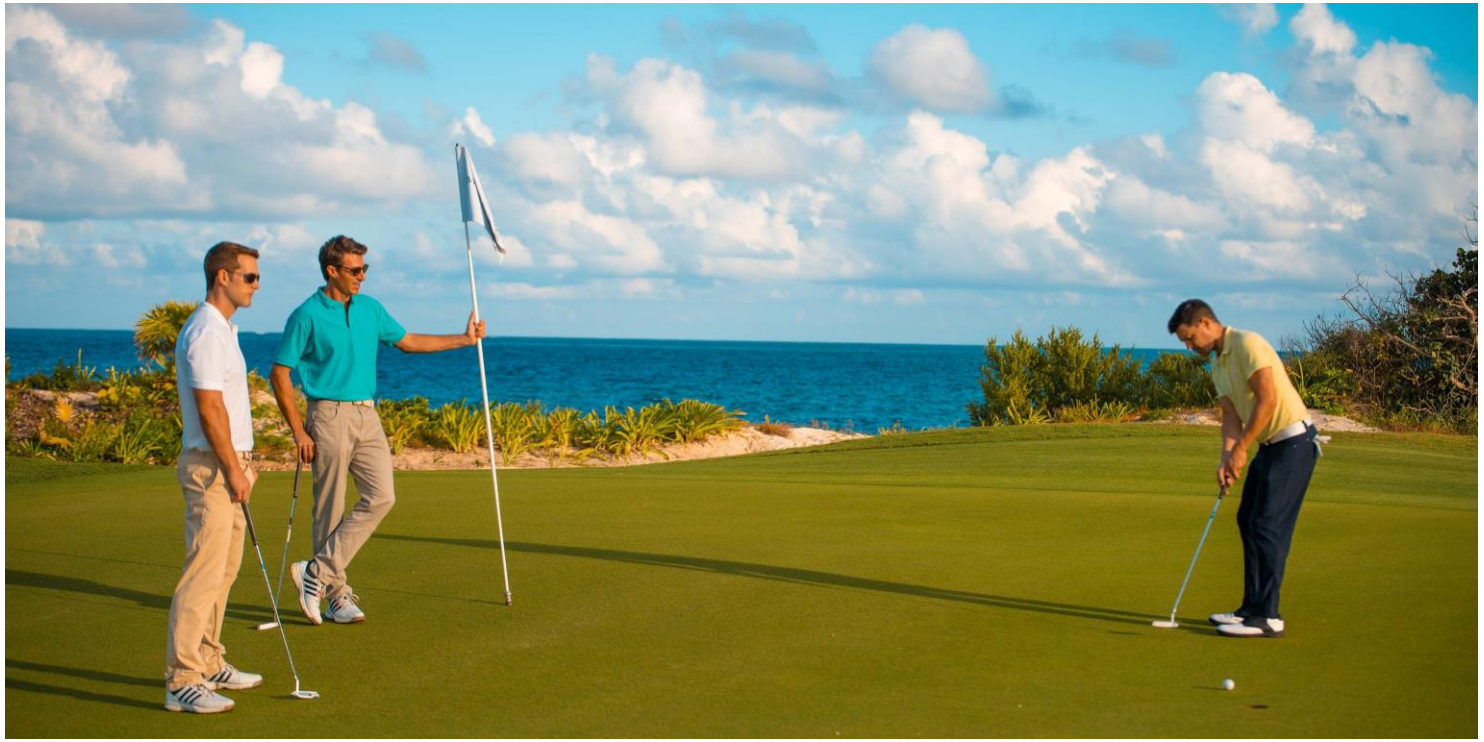

Q. Double Eagle, All Square are related to which of the following sports?

A. Football

B. Cricket

C. **Golf**

D. Tennis

SSBCrack EXAMS

Q. "Showjumping" terminology is associated with which of the following sports?

A. Football

B. Hockey

C. Rugby Football

D. Horse – Riding

SSBCrack EXAMS

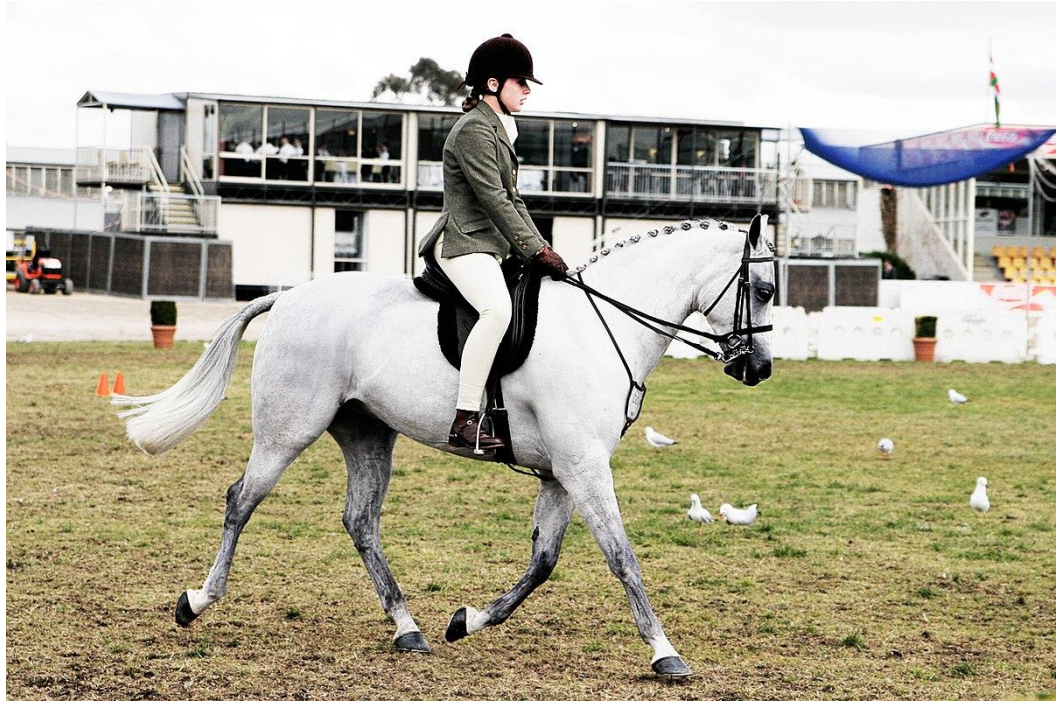

Q. "Showjumping" terminology is associated with which of the following sports?

A. Football

B. Hockey

C. Rugby Football

D. Horse – Riding

SSBCrack EXAMS

Q. The term Sit Up, Floor Exercise are associated with which of the following sports?

A. Cricket

B. Badminton

C. Golf

D. Gymnastics

SSBCrack EXAMS

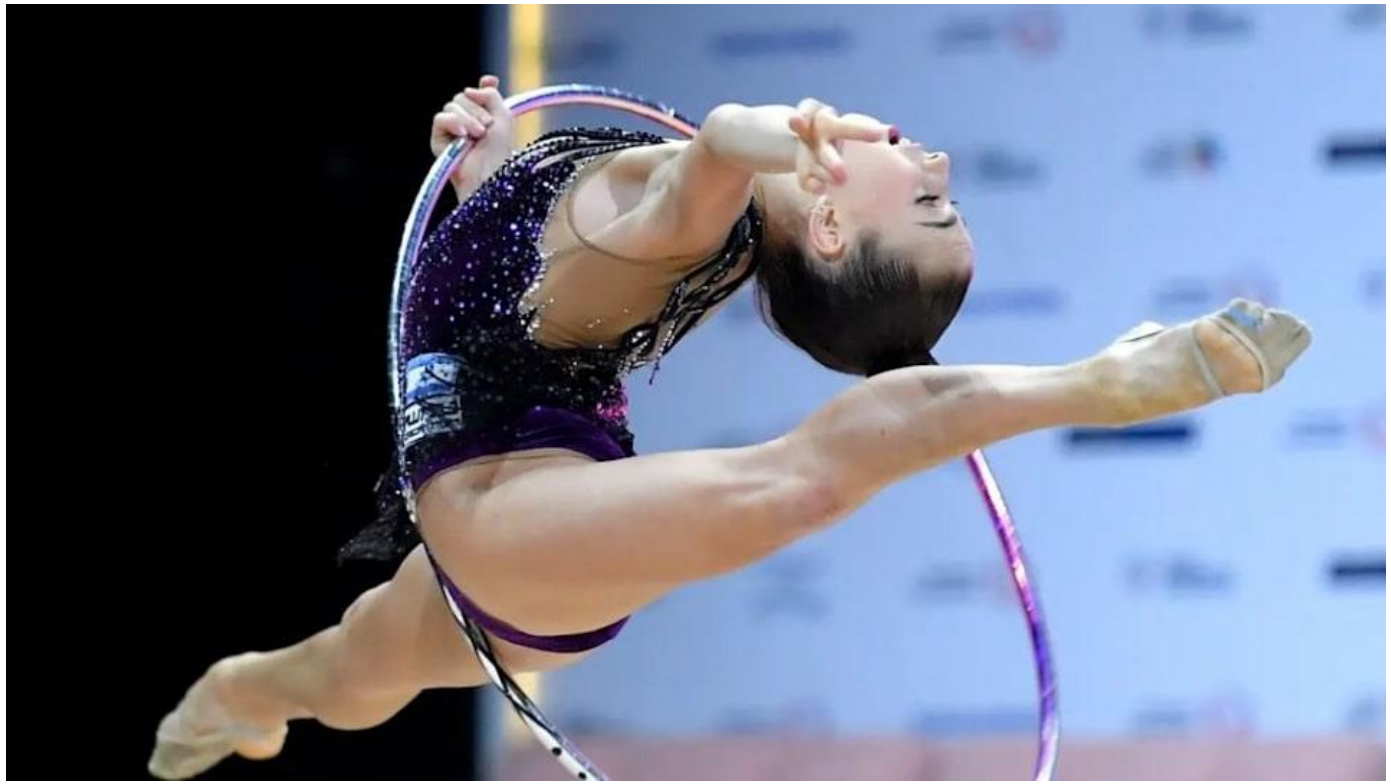

Q. The term Sit Up, Floor Exercise are associated with which of the following sports?

A. Cricket

B. Badminton

C. Golf

D. Gymnastics

SSBCrack EXAMS

Q. Discuss Throw, Shot Put are related to which of the following sports?

A. Football

B. Cricket

C. Hockey

D. Athletics

SSBCrack EXAMS

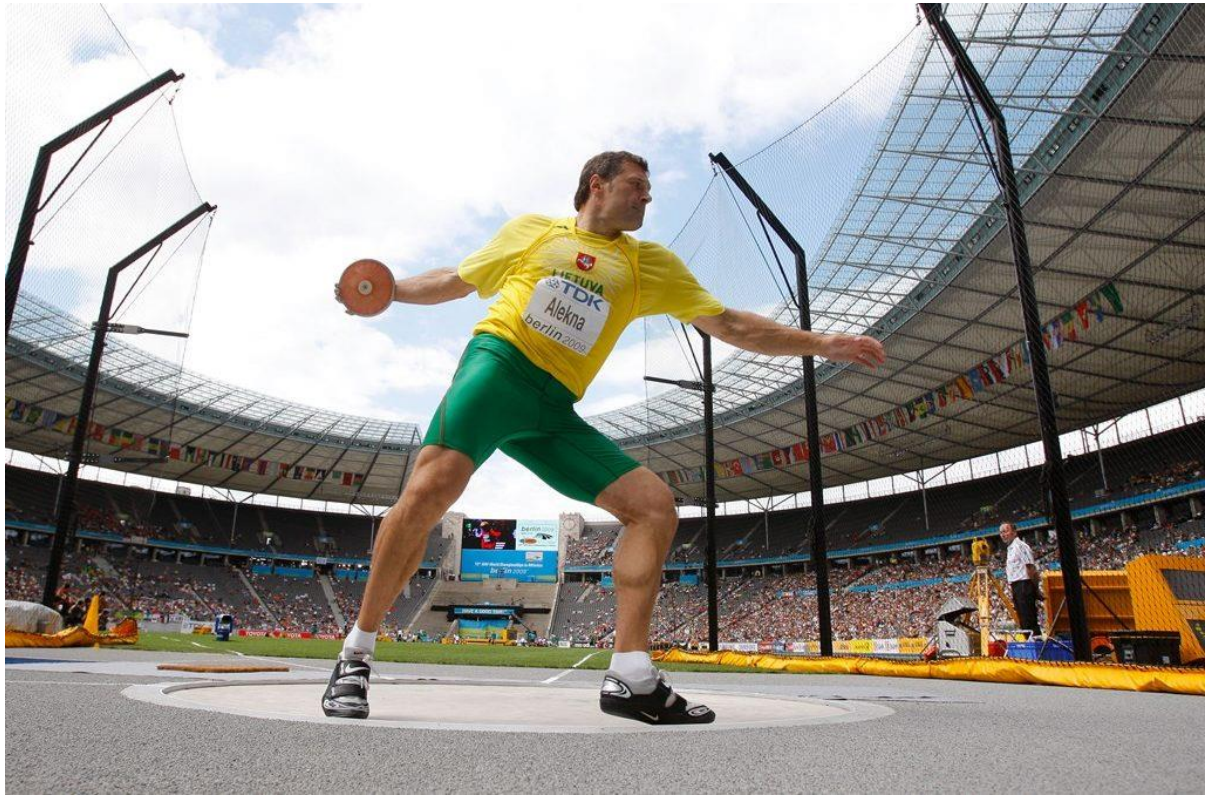

Q. Discuss Throw, Shot Put are related to which of the following sports?

A. Football

B. Cricket

C. Hockey

D. Athletics

SSBCrack EXAMS

Q. With which game is the word 'Air rifle, Range' associated?

A. Chess and Cricket

B. Shooting

C. Cricket and Tennis

D. Tennis and Badminton

SSBCrack EXAMS

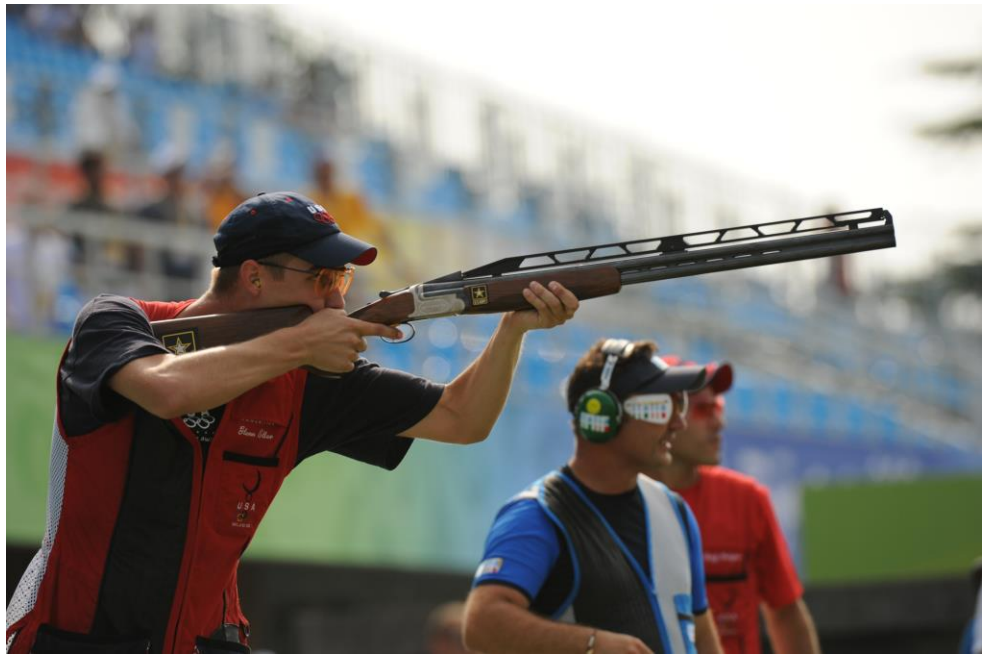

Q. With which game is the word 'Air rifle, Range' associated?

A. Chess and Cricket

B. Shooting

C. Cricket and Tennis

D. Tennis and Badminton

SSBCrack EXAMS

Q. "Throw, & Strike" terminology is associated with which of the following sports?

A. Football

B. Hockey

C. Rugby Football

D. Baseball

SSBCrack EXAMS

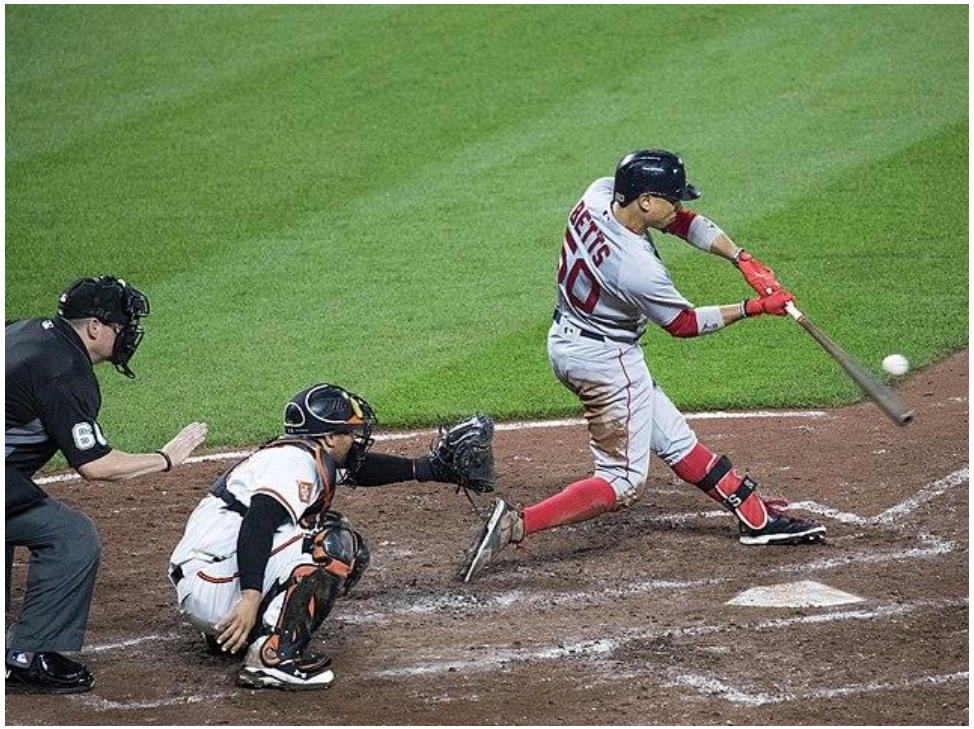

Q. "Throw, & Strike" terminology is associated with which of the following sports?

A. Football

B. Hockey

C. Rugby Football

D. Baseball

SSBCrack EXAMS

Q. The term Service Court, Back Hand is related to which of the following games?

A. Golf

B. Badminton

C. Polo

D. Tennis

SSBCrack EXAMS

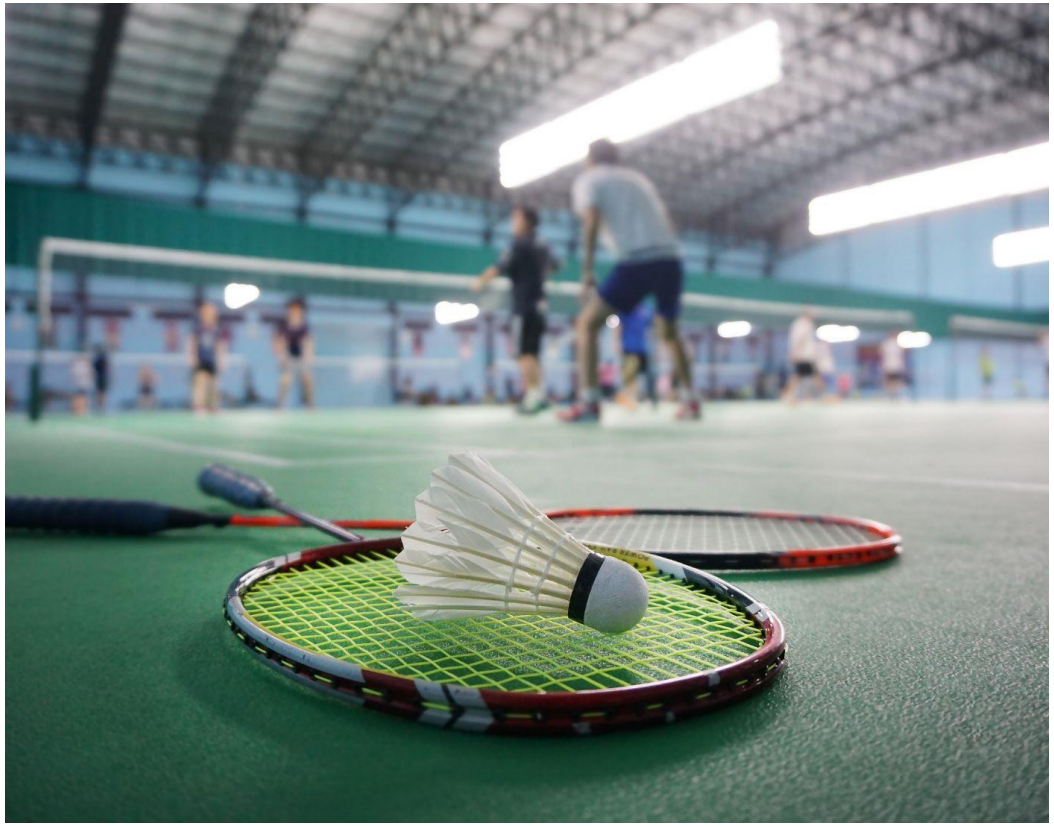

Q. The term Service Court, Back Hand is related to which of the following games?

A. Golf

B. Badminton

C. Polo

D. Tennis

SSBCrack EXAMS

Q. The term “Stopper, Defender” are used in:

A. Volleyball

B. Tennis

C. Snooker

D. Football

SSBCrack EXAMS

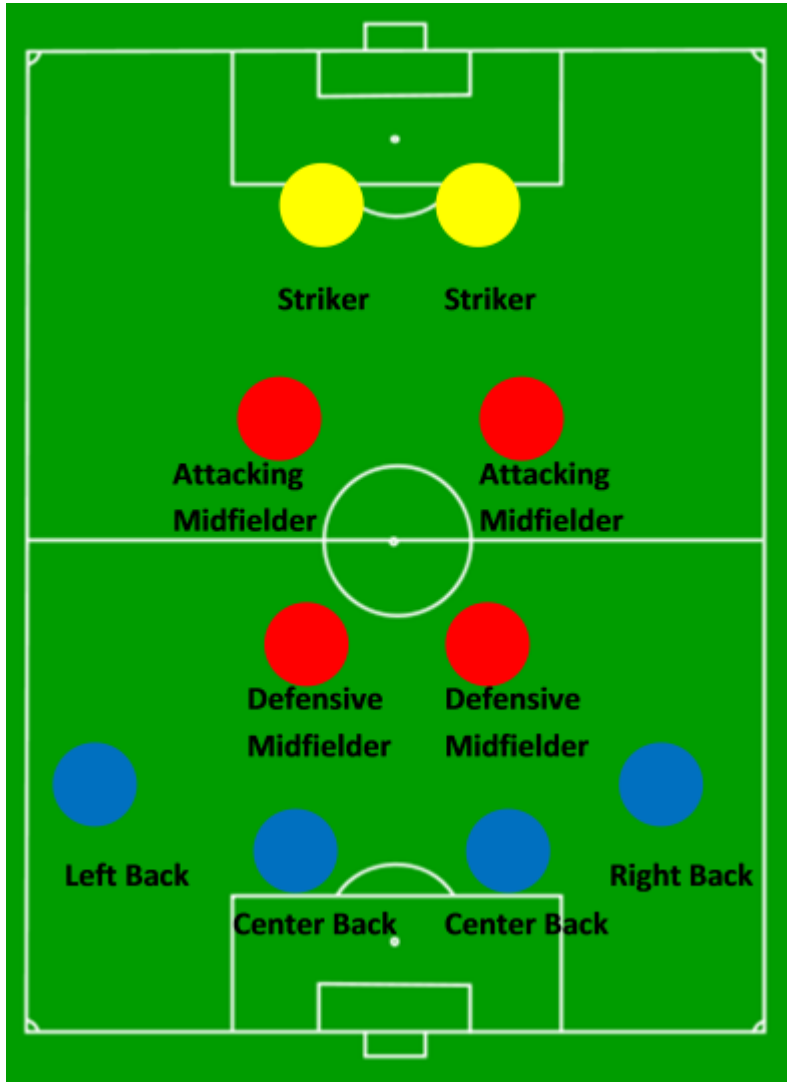

Q. The term "Stopper, Defender" are used in:

A. Volleyball

B. Tennis

C. Snooker

D. Football

SSBCrack EXAMS

Q. The term ‘Personal Fouls' is related to

A. Volleyball

B. Cricket

C. Basketball

D. Football

SSBCrack EXAMS

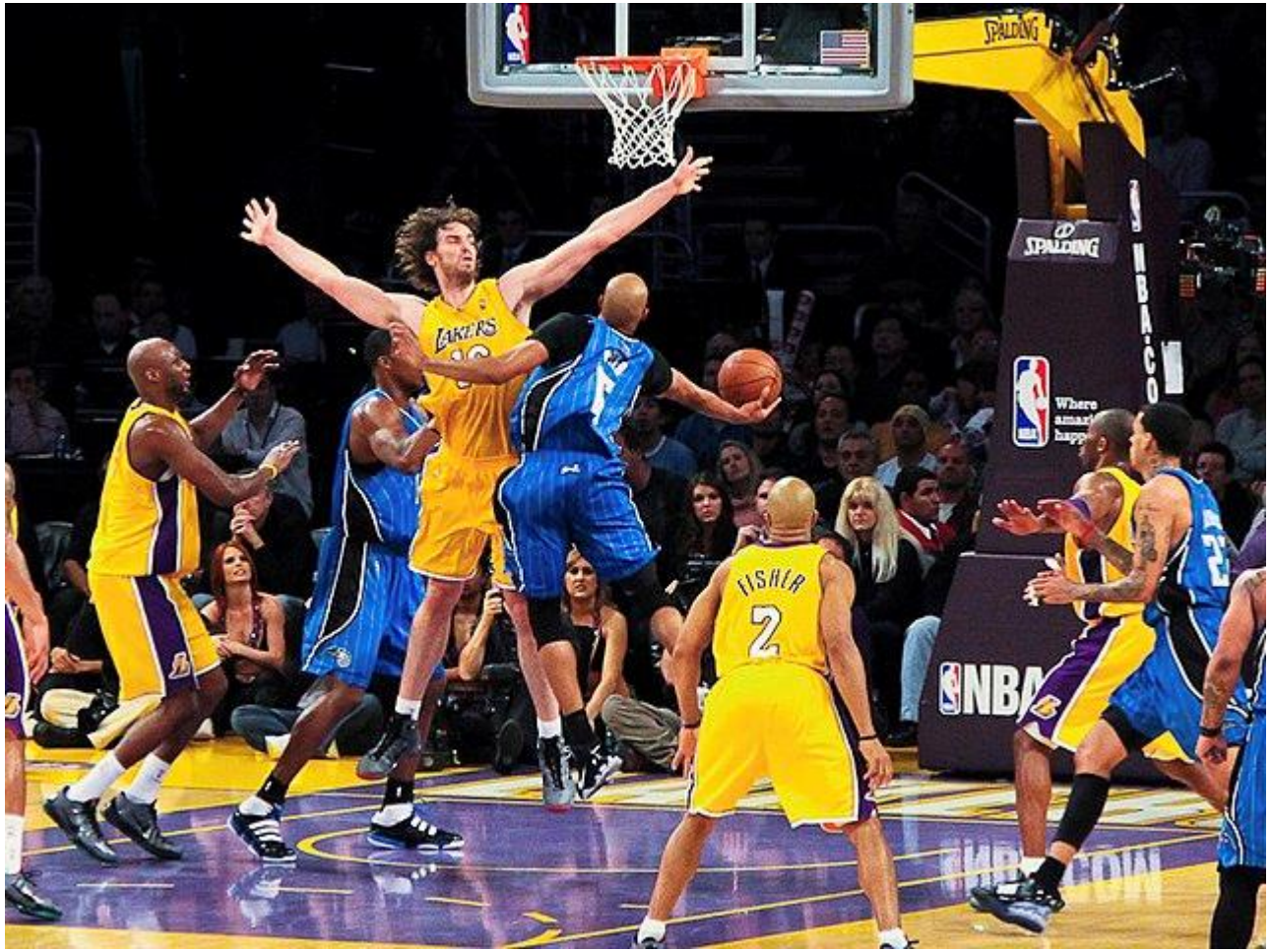

Q. The term ‘Personal Fouls' is related to

A. Volleyball

B. Cricket

C. **Basketball**

D. Football

SSBCrack EXAMS

Q. ‘International Master’ is a term associated with _____.

A. baseball

B. cricket

C. hockey

D. chess

SSBCrack EXAMS

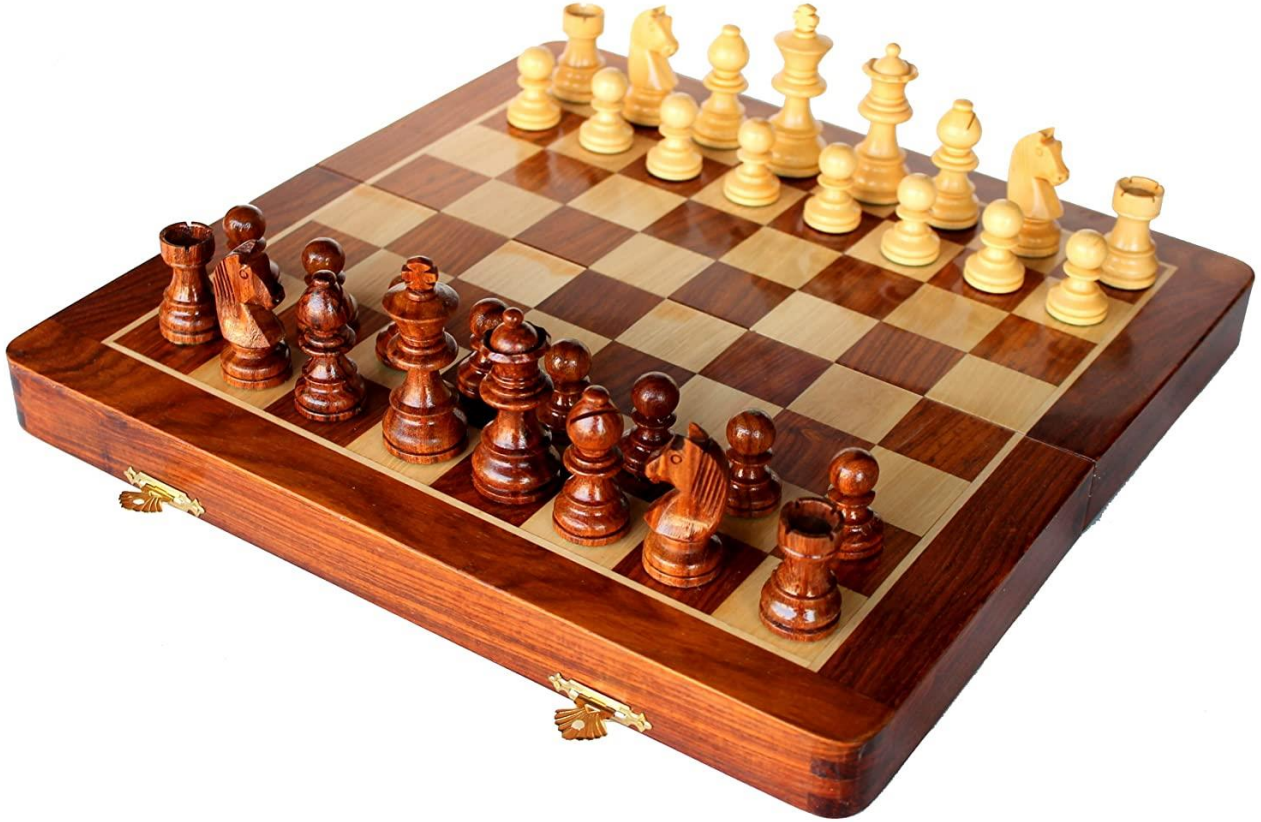

Q. ‘International Master’ is a term associated with _____.

A. baseball

B. cricket

C. hockey

D. chess

SSBCrack EXAMS

Q. ‘Paint, Airball’ are terms associated with _____.

A. baseball

B. cricket

C. hockey

D. basketball

SSBCrack EXAMS

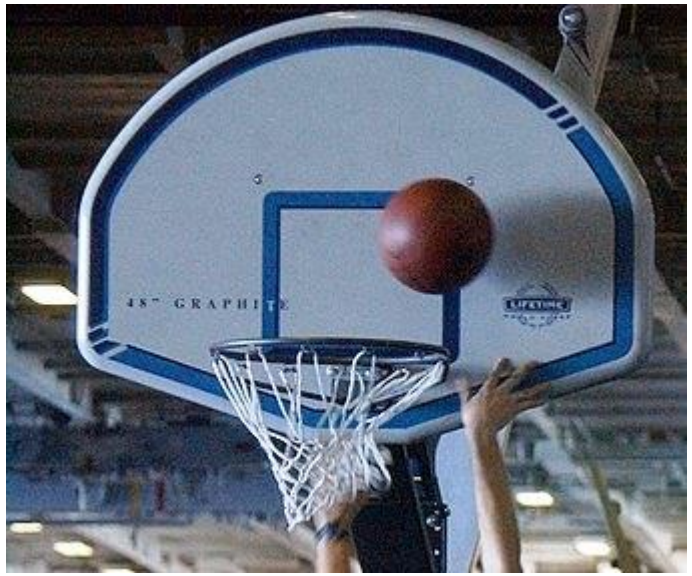

Q. ‘Paint, Airball’ are terms associated with _____.

A. baseball

B. cricket

C. hockey

D. basketball

SSBCrack EXAMS

Q. FreeStyle is the term used in _____.

A. polo

B. golf

C. wrestling

D. baseball

SSBCrack EXAMS

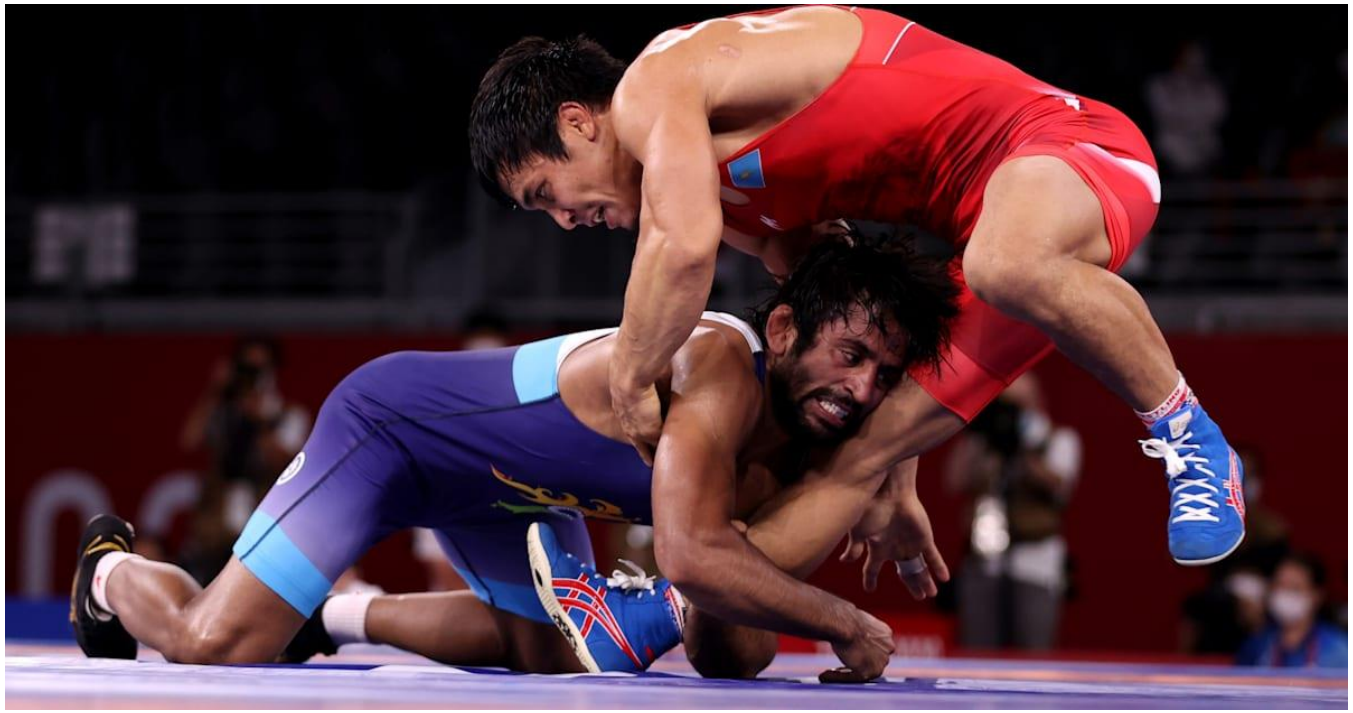

Q. Free Style is the term used in _____.

A. polo

B. golf

C. **wrestling**

D. baseball

SSBCrack EXAMS

Q. The term 'Jerk' is associated with which sport?

A. Weight Lifting

B. Swimming

C. Cricket

D. Tennis

SSBCrack EXAMS

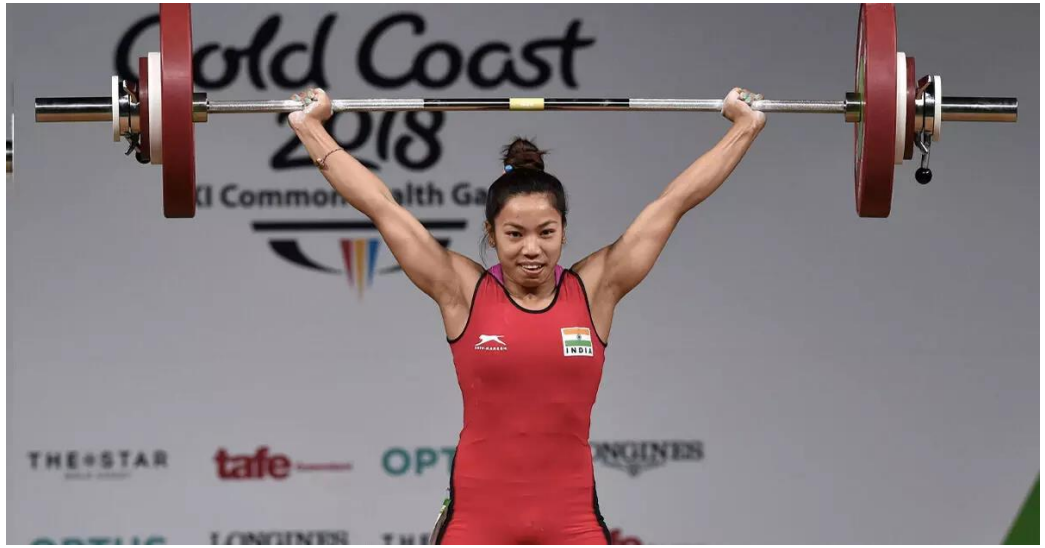

Q. The term 'Jerk' is associated with which sport?

A. **Weight Lifting**

B. Swimming

C. Cricket

D. Tennis

SSBCrack EXAMS

Q. What is the name of the first indigenous medium-altitude long-endurance (MALE) drone recently acquired by the Indian Navy?

A. SkyGuardian

B. Drishti 10 Starliner

C. Falcon Eye

D. Aero Hawk

SSBCrack EXAMS

Q. What is the name of the first indigenous medium-altitude long-endurance (MALE) drone recently acquired by the Indian Navy?

A. SkyGuardian

B. Drishti 10 Starliner

C. Falcon Eye

D. Aero Hawk

The Indian Navy has recently acquired the Drishti 10 Starliner unmanned aerial vehicle (UAV), the first indigenous medium-altitude long-endurance (MALE) drone, marking a significant enhancement in intelligence, surveillance, and reconnaissance capabilities.

SSBCrack EXAMS

Q. What has the Indian Army declared 2024 as, emphasizing its commitment to utilizing technology?

A. Year of Technology Absorption

B. Year of Modernization

C. Year of Cybersecurity

D. Year of Infrastructure Enhancement

SSBCrack EXAMS

Q. What has the Indian Army declared 2024 as, emphasizing its commitment to utilizing technology?

A. Year of Technology Absorption

B. Year of Modernization

C. Year of Cybersecurity

D. Year of Infrastructure Enhancement

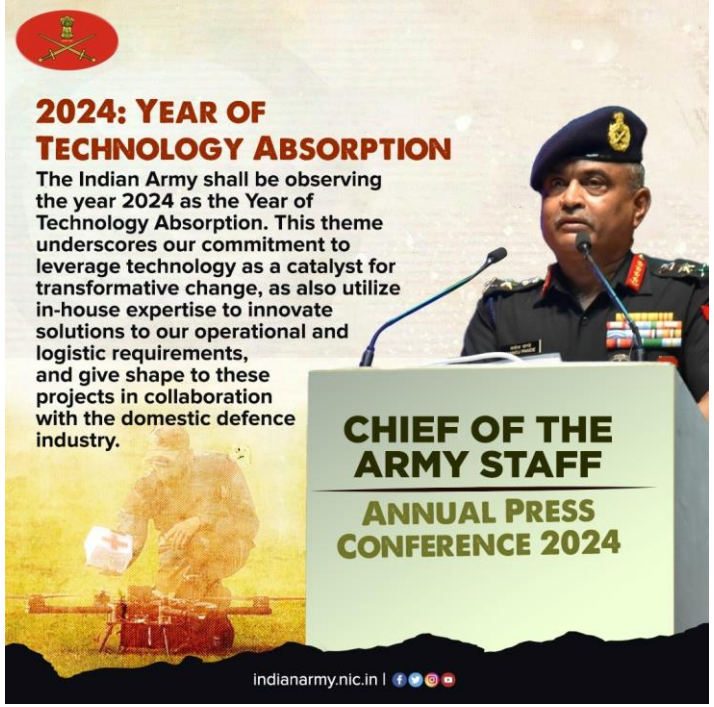

The Indian Army has declared 2024 as the **'Year of Technology Absorption**,' reflecting its dedication to leveraging technology.

SSBCrack EXAMS

Q. What is the name of the indigenous assault rifle launched by DRDO for the armed forces?

A. Ugram

B. Rakshak

C. Nirbhay

D. Shakti

SSBCrack EXAMS

Q. What is the name of the indigenous assault rifle launched by DRDO for the armed forces?

A. Ugram

B. Rakshak

C. Nirbhay

D. Shakti

DRDO introduced 'Ugram,' an indigenous assault rifle with a 7.62 x 51 mm calibre, meeting robust standards for military-grade rifles. Ugram showcases an effective range of 500 meters, addressing diverse combat scenarios. The first operational prototype was unveiled at the Armament and Combat Engineering Systems of the DRDO in Pune.

SSBCrack EXAMS

Q. In which city did the Defence Ministry sign contracts worth 802 crores for military equipment acquisition?

A. Mumbai

B. Kolkata

C. Bengaluru

D. New Delhi

SSBCrack EXAMS

Q. In which city did the Defence Ministry sign contracts worth 802 crores for military equipment acquisition?

A. Mumbai

B. Kolkata

C. Bengaluru

D. New Delhi

The Defence Ministry signed contracts worth 802 crores for military equipment acquisition in New Delhi, including the procurement of 697 Bogie Open Military Wagons (cost: 473 crores) and 56 Mechanical Minefield Marking Equipment (cost: 329 crores). This emphasizes the Buy Indian category, promoting indigenous manufacturing and private sector participation in defence production.

SSBCrack EXAMS

Q. Where was HAL's Aero Engine Research and Development Centre (AERDC) facility inaugurated?

A. Bengaluru

B. Gujarat

C. Mumbai

D. Uttar Pradesh

SSBCrack EXAMS

Q. Where was HAL's Aero Engine Research and Development Centre (AERDC) facility inaugurated?

A. **Bengaluru**

B. Gujarat

C. Mumbai

D. Uttar Pradesh

Defence Secretary Giridhar Aramane inaugurated HAL's Aero Engine R&D Centre in Bengaluru, signifying a commitment to 'Aatmanirbharta' in aero-engine design and development.

SSBCrack EXAMS

Q. Which messaging platform has Para-military forces adopted for secure official communication, document sharing, and prioritizing data security?

A. Line App

B. Signal App

C. WeChat App

D. Sandes App

SSBCrack EXAMS

Q. Which messaging platform has Para-military forces adopted for secure official communication, document sharing, and prioritizing data security?

A. Line App

B. Signal App

C. WeChat App

D. Sandes App

Para-military forces have transitioned to the 'Sandes App,' an open-source messaging platform developed by NIC. The app ensures end-to-end encryption and privacy, serving as a secure communication platform within paramilitary organizations.

SSBCrack EXAMS

Q. Which project category does INS Imphal belong to among the guided missile destroyers?

A. Project 14

B. Project 15

C. Project 16

D. Project 17

SSBCrack EXAMS

Q. Which project category does INS Imphal belong to among the guided missile destroyers?

A. Project 14

B. Project 15

C. Project 16

D. Project 17

INS Imphal is the third vessel in the 'Project 15 Bravo Vishakhapatnam class' guided missile destroyers, making it part of Project 15.

SSBCrack EXAMS

Q. Which organization has signed a Rs 5,336.25 crore contract with the Ministry of Defence for the 10-year supply of Electronic Fuzes?

A. Bharat Electronics Limited

B. Hindustan Aeronautics Limited

C. Tata Advanced Systems

D. Defence Research and Development Organisation

SSBCrack EXAMS

Q. Which organization has signed a Rs 5,336.25 crore contract with the Ministry of Defence for the 10-year supply of Electronic Fuzes?

A. **Bharat Electronics Limited**

B. Hindustan Aeronautics Limited

C. Tata Advanced Systems

D. Defence Research and Development Organisation

Bharat Electronics Limited (BEL) from Pune has entered into a significant contract with the Ministry of Defence for the 10-year procurement of Electronic Fuzes, promoting self-reliance in ammunition.

SSBCrack EXAMS

Q. Which ship did the Indian Navy recently re-induct after extensive repairs and upgrades?

A. INS Arihant

B. INS Virat

C. INS Tarmugli

D. INS Sahyadri

SSBCrack EXAMS

Q. Which ship did the Indian Navy recently re-induct after extensive repairs and upgrades?

A. INS Arihant

B. INS Virat

C. INS Tarmugli

D. INS Sahyadri

INS Tarmugli, originally named INS Tillanchang, was recently re-inducted by the Indian Navy after undergoing repairs and upgrades at the Naval Dockyard in Visakhapatnam. The ship had been gifted to the Maldives, renamed MCGS Huravee, and was returned to India after decommissioning in May 2023 due to changing diplomatic relations.

SSBCrack EXAMS

Q. What weapon system does the Indian Defence Ministry's recent approval of Rs 2800 Crore aim to enhance the Indian Army's artillery capabilities?

A. BrahMos Missile System

B. Agni Ballistic Missile System

C. Akash Surface-to-Air Missile System

D. Pinaka Weapon System

SSBCrack EXAMS

Q. What weapon system does the Indian Defence Ministry's recent approval of Rs 2800 Crore aim to enhance the Indian Army's artillery capabilities?

A. BrahMos Missile System

B. Agni Ballistic Missile System

C. Akash Surface-to-Air Missile System

D. Pinaka Weapon System

The Defence Ministry's approval of Rs 2800 Crore is directed towards enhancing the Indian Army's artillery capabilities through the acquisition of rockets for the Pinaka multi-barrel rocket launcher systems.

SSBCrack EXAMS

Q. How many C-295 transport aircraft are set to be acquired collectively by the Indian Coast Guard and Navy for maritime surveillance?

A. 15

B. 9

C. 12

D. 18

SSBCrack EXAMS

Q. How many C-295 transport aircraft are set to be acquired collectively by the Indian Coast Guard and Navy for maritime surveillance?

A. 15

B. 9

C. 12

D. 18

The Indian Coast Guard and Navy are poised to acquire a total of 15 C-295 transport aircraft for maritime surveillance, with the Navy considering nine planes, and the Indian Coast Guard planning to procure six. This strategic move aims to enhance self-reliance in the defence sector and bolster the country's maritime operations. The C-295 transport aircraft are being manufactured in India through a collaborative effort between Tata Advanced Systems and Airbus.

www.ssbcrackexams.com

SSBCrack EXAMS

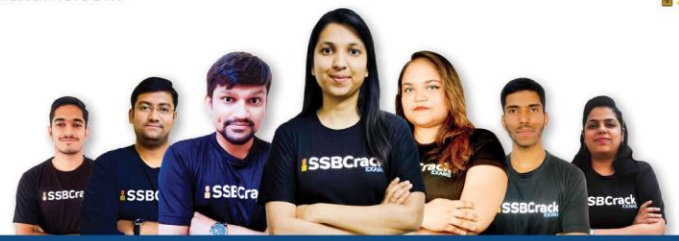

SSB INTERVIEW MASTERCLASS

JOIN TODAY

- 1 Year Full Access Anytime Anywhere
- 200+ Hours of Live SSB Classes
- Batch Language : Hindi & English
- 3000+ Hours Video Lectures
- Personalised Guidance

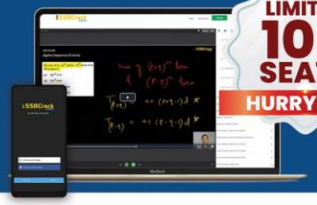

LIMITED 100 SEATS

HURRY UP!!

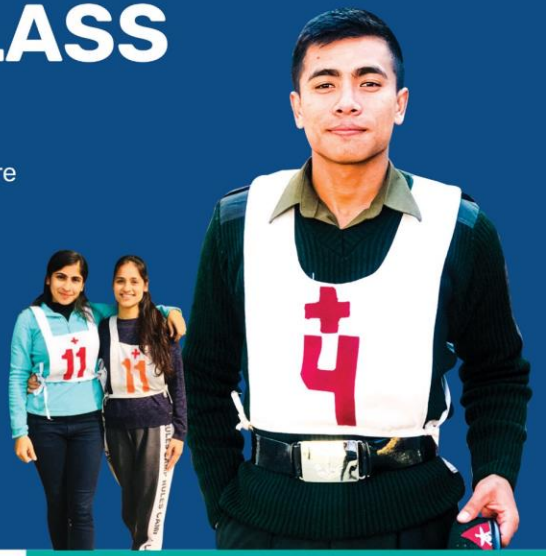

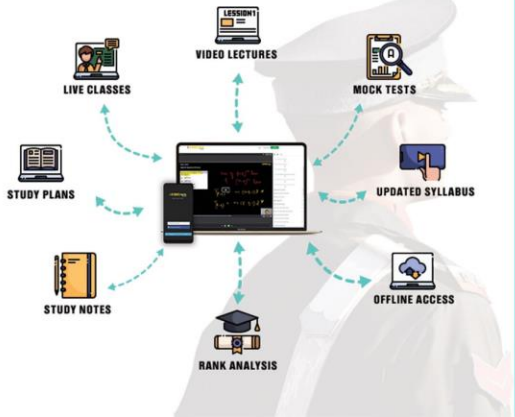

ACCESS NOW

GET IT ON Google Play

Get it on Windows

TALK TO OUR DEFENCE MENTORS
CALL US : 08069185400

SSBCrack EXAMS

AFCAT Exam Online Coaching 2024

AFCAT 1 2024: Live Classes In-Depth Lectures Study Notes Mock Tests Current Affairs Defence Current Affairs.

5.0 (147)

Content 19

Search in bundle

FILTER BY TYPE

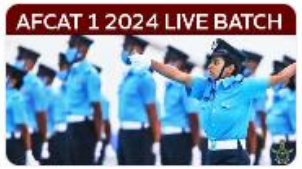

AFCAT 1 2024 Live Batch - 2 (Enroll Now)

Course • 140 Lessons 2 Trials

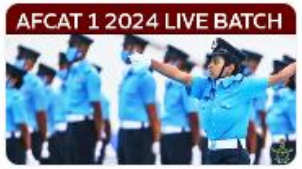

AFCAT 1 2024 Live Batch - 1

Course • 376 Lessons 1 Trial

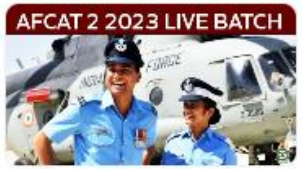

AFCAT 2 2023 Live Batch

Course • 924 Lessons 3 Trials

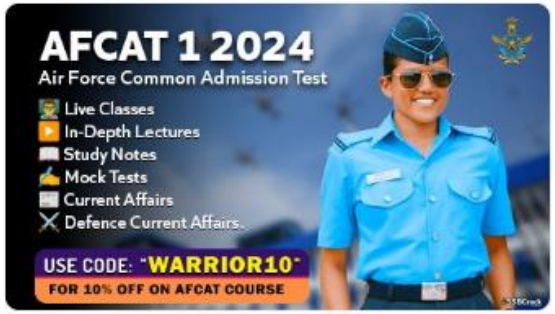

365 Days validity

₹ 5,999 ~~₹ 7,999~~ 25% OFF

BUY BUNDLE

START A FREE TRIAL

What's included

19 Courses

Other Pricing Plans

Only for AFCAT 1 2024

180 Days Validity

Details

₹4,999 ~~₹5,999~~ 17% off

BUY NOW

Choose from our Courses

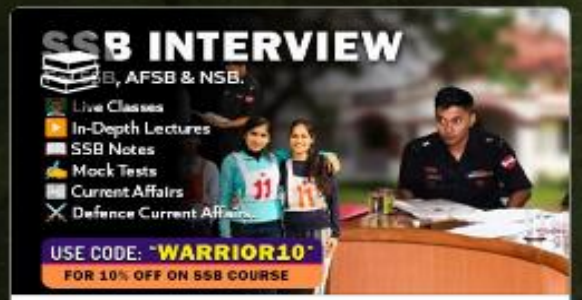

SSB Interview Online Coaching 2023 - 2024

19 courses ~~₹9999~~ **₹6999**

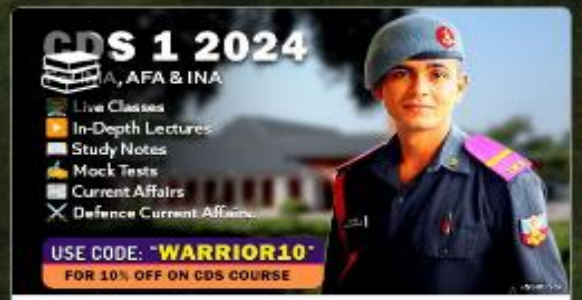

CDS Exam Online Coaching 2024

19 courses ~~₹7999~~ **₹5999**

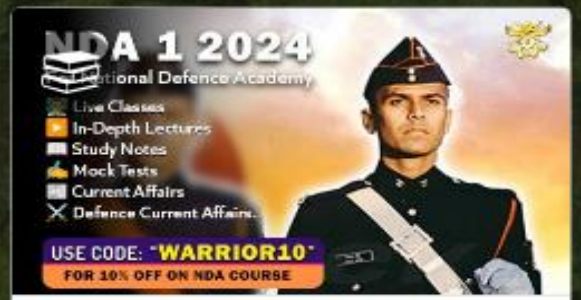

NDA Exam Online Coaching 2024

19 courses ~~₹7999~~ **₹5999**

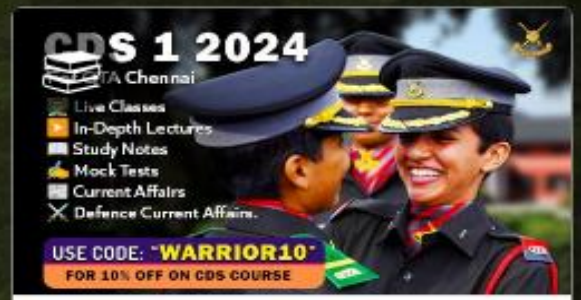

CDS Exam OTA Online Coaching 2024

18 courses ~~₹7499~~ **₹5499**

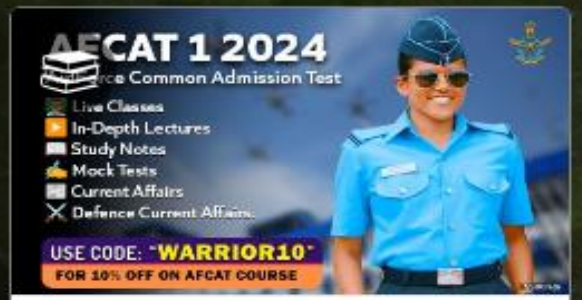

AFCAT Exam Online Coaching 2024

18 courses ~~₹7999~~ **₹5999**

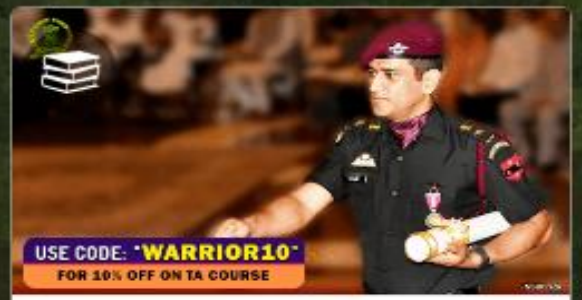

Territorial Army Exam Online Coaching 2023

17 courses ~~₹7999~~ **₹5999**

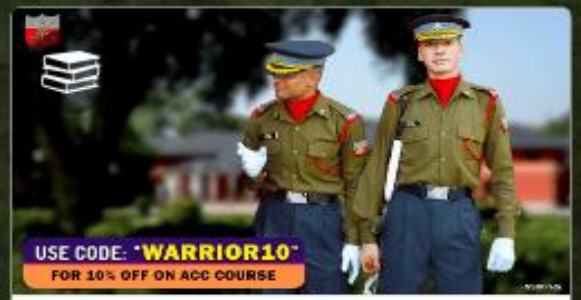

ACC Exam Coaching 2024

15 courses ~~₹5999~~ **₹4999**

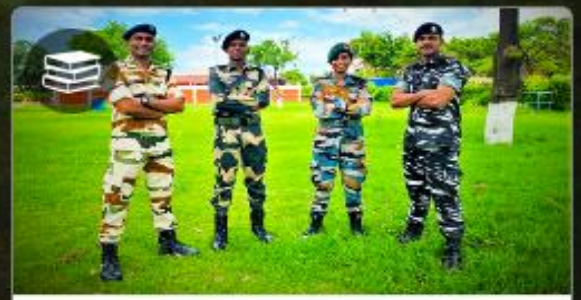

UPSC CAPF Assistant Commandant Online Cours...

27 courses ~~₹4999~~ **₹3999**

SBCrack EXAMS

Daily Current Affairs And Defence Updates 2024

Latest Daily Current Affairs And Defence Updates for preparation of Defence and other competitive Exams like NDA, CDS, AFCAT, TA, GROUP X & Y, INET, ACC, CAPF(AC), MNS, WMP, SCO, PCSL and SSB Interview.

Syllabus

01 **Daily Current Affairs And Defence Updates 2024 - January 2024**
10 Lessons

02 **Daily Current Affairs And Defence Updates 2024 - February 2024**
92 Lessons • 45 Attachments

03 **Daily Current Affairs And Defence Updates 2024 - March 2024**
82 Lessons • 41 Attachments

04 **Daily Current Affairs And Defence Updates 2024 - April 2024**
84 Lessons • 42 Attachments

05 **Daily Current Affairs And Defence Updates 2024 - May 2024**
54 Lessons • 27 Attachments

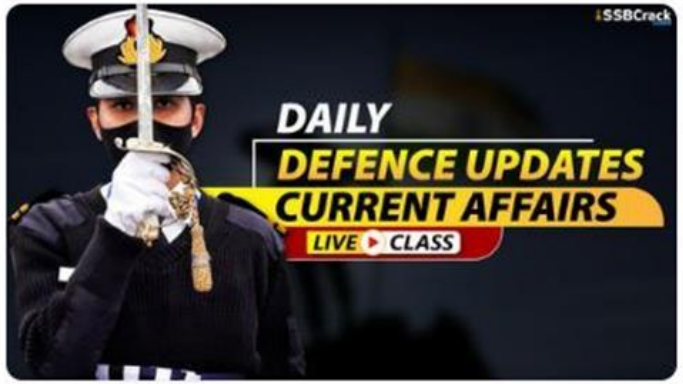

90 Days validity Change Validity

₹3,999 ~~₹4,999~~ 20% OFF

BUY BUNDLE START A FREE TRIAL

What's included

+ **676** Lessons

✓ **Online** Accessibility

SSBCrack EXAMS

India's Most Popular Portal for Defence Exam Preparation

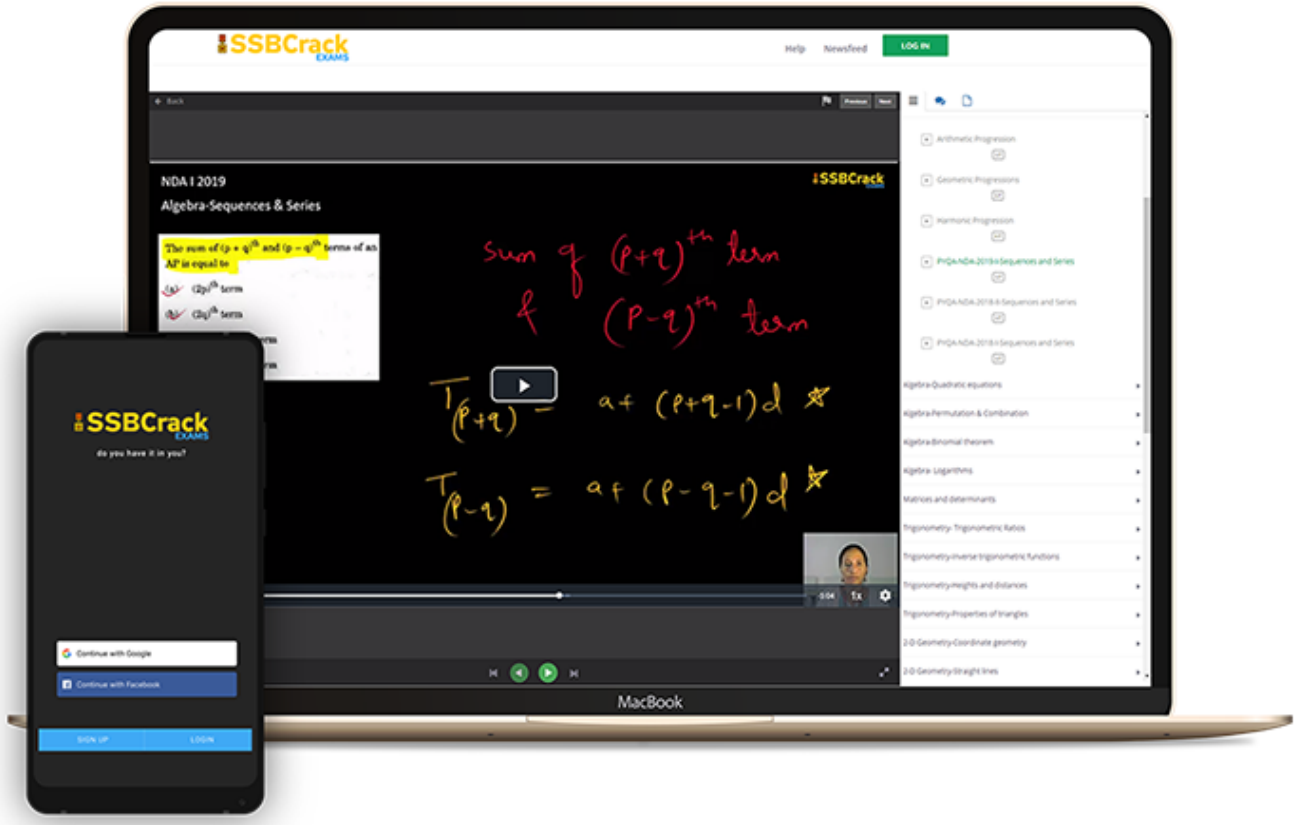

www.ssbcrackexams.com

CODE: WARRIOR10

get an extra 10% off on all courses

GET IT ON Google Play

Get it on Windows 10

AFCAT 2 2024

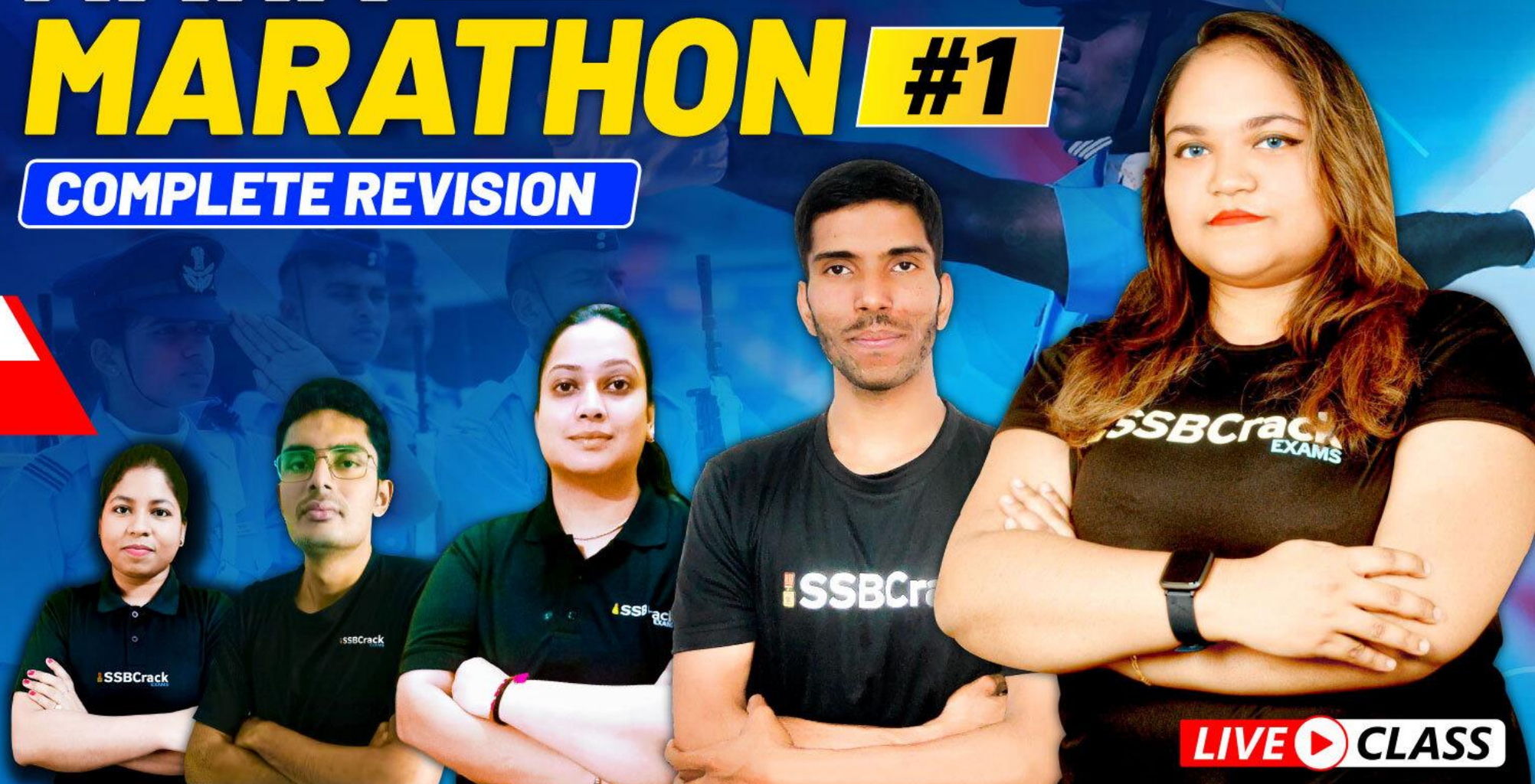

MAHA MARATHON #1

COMPLETE REVISION

5TH AUG 2024

1 PM TO 5 PM

LIVE CLASS

SSBCrack EXAMS

SSBCrack EXAMS

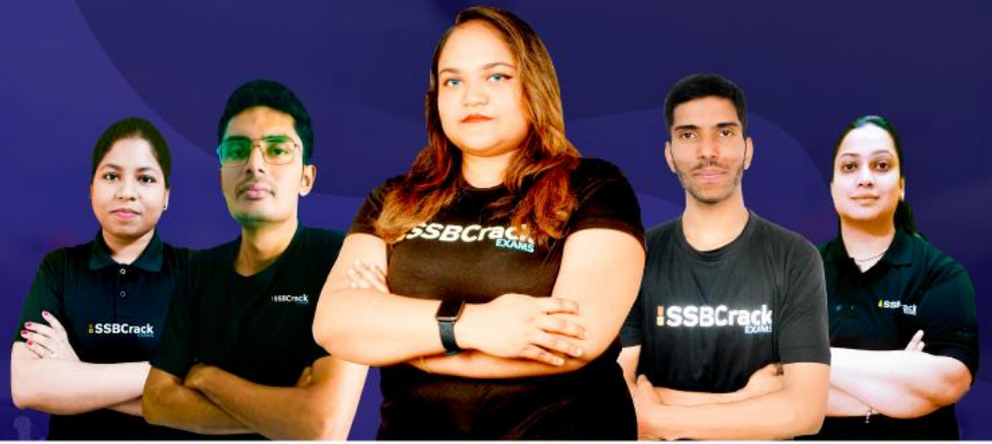

AFCAT 2 2024

MAHA MARATHON

05 TO 08 AUG 2024

01 PM TO 02 PM
REASONING - RUBY MA'AM

02 PM TO 03 PM
ENGLISH - ANURADHA MA'AM

03 PM TO 04 PM
STATIC GK - DIVYANSHU SIR

04 PM TO 05 PM
MATHS - NAVJYOTI SIR

CALL US: 080-69185400

GET IT ON Google Play | DOWNLOAD THE APP NOW

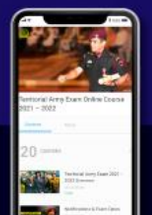

SSBCrack EXAMS

AFCAT Exam Online Coaching 2024

AFCAT 2024: 👩‍🏫 Live Classes ▶️ In-Depth Lectures 📖 Study Notes ✍️ Mock Tests 📰 Current Affairs ⚔️ Defence Current Affairs.

★★★★★ 5.0 (147)

Content 20

Search in bundle

FILTER BY TYPE

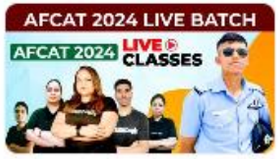

AFCAT 2 2024 Live Batch - 1

Course • 221 Lessons 1 Trial

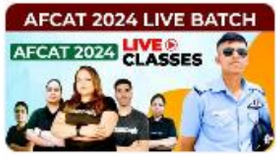

AFCAT 1 2024 Live Batch - 2

Course • 148 Lessons 2 Trials

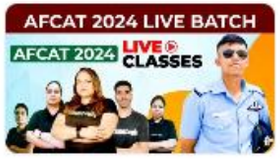

AFCAT 1 2024 Live Batch - 1

Course • 376 Lessons 1 Trial

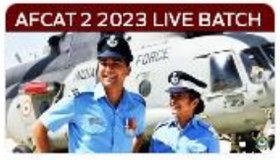

AFCAT 2 2023 Live Batch

Course • 924 Lessons 3 Trials

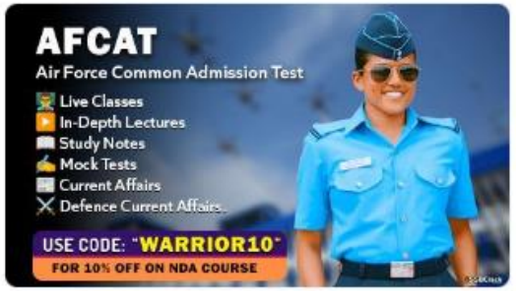

365 Days validity

₹ 5,999 ~~₹ 7,999~~ 25% OFF

BUY BUNDLE | START A FREE TRIAL

What's included

20 Courses

Other Pricing Plans

Only for AFCAT 2 2024

180 Days Validity

Details

₹4,999 ~~₹5,999~~ 17% off

BUY NOW

SSBCrack EXAMS

Choose from our Courses

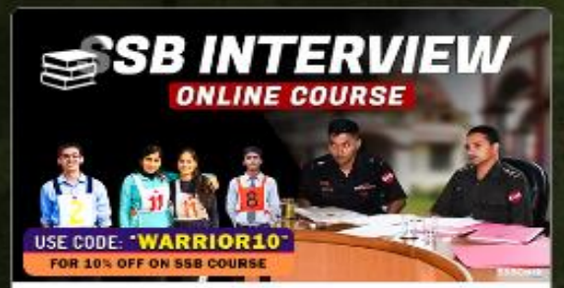

SSB Interview Online Course 2022 - 2023

19 courses ~~₹9999~~ ₹6999

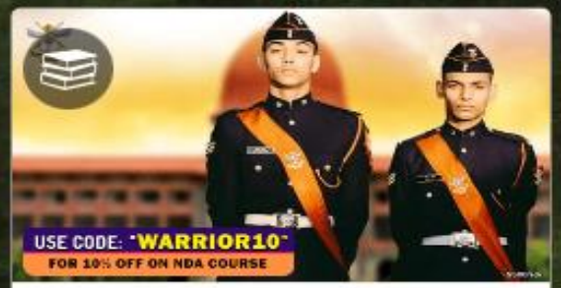

NDA Exam Online Course 2023 - 2024

24 courses ~~₹7999~~ ₹5999

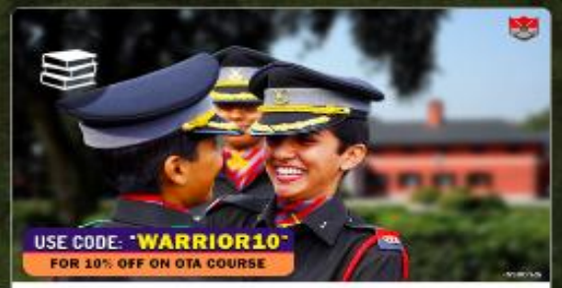

CDS OTA Exam Online Course 2023 - 2024

23 courses ~~₹7499~~ ₹5499

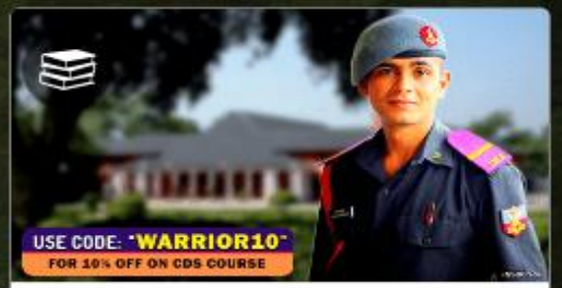

CDS Exam Online Course 2023 - 2024

24 courses ~~₹7999~~ ₹5999

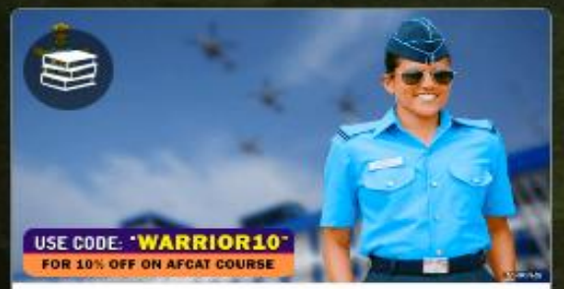

AFCAT Exam Online Course 2023 - 2024

24 courses ~~₹7999~~ ₹5999

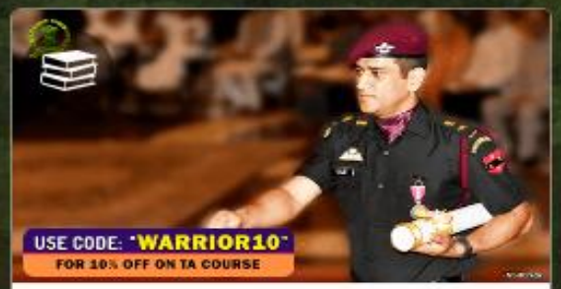

Territorial Army Exam Online Course 2022 -2023

26 courses ~~₹4999~~ ₹3999

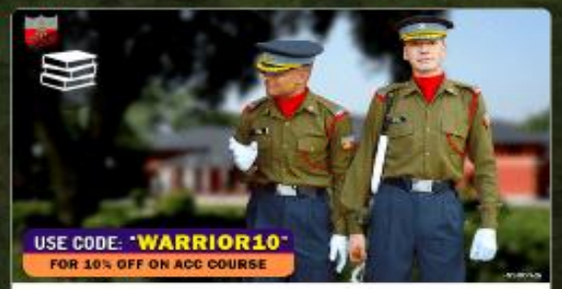

ACC Exam Online Course 2023 - 2024

27 courses ~~₹5999~~ ₹4999

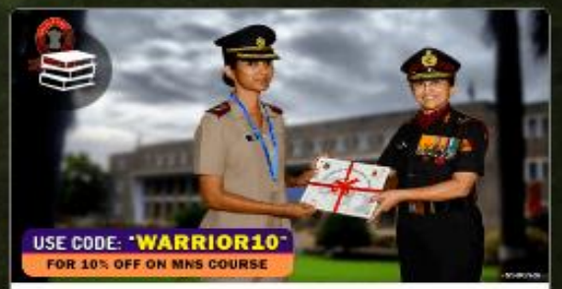

MNS Exam Online Course 2023 - 2024

24 courses ~~₹4999~~ ₹3999

View All

SSBCrack EXAMS

SSBCrack EXAMS

India's Most Popular Portal for Defence Exam Preparation

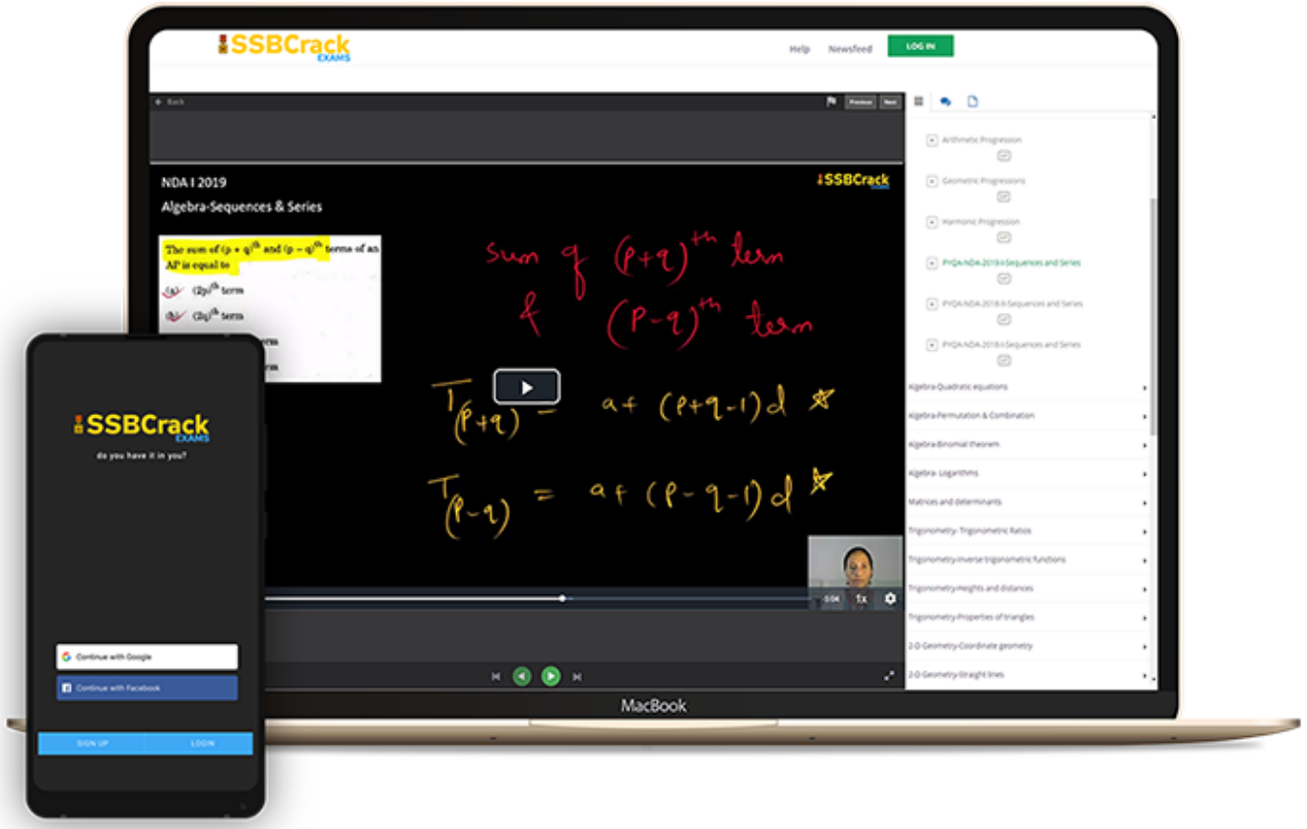

www.ssbcrackexams.com

CODE: WARRIOR10

get an extra 10% off on all courses

GET IT ON Google Play

Get it on Windows 10

SSBCrack EXAMS

Q) The radius of the base of a right circular cone is increased by 15% keeping the height fixed. The volume of the cone will be increased by

(a) 30%

(b) 31%

(c) 32.25%

(d) 34.75%

SSBCrack EXAMS

Q) The radius of the base of a right circular cone is increased by 15% keeping the height fixed. The volume of the cone will be increased by

(a) 30%
(b) 31%
(c) 32.25%
(d) 34.75%

Ans: (c)

SSBCrack EXAMS

Q) A cloth store is offering buy 3, get 1 free. What is the net percentage discount being offered by the store?

(a) 20%

(b) 25%

(c) 30%

(d) $33\frac{1}{3}\%$

SSBCrack EXAMS

Q) A cloth store is offering buy 3, get 1 free. What is the net percentage discount being offered by the store?

(a) 20%

(b) 25%

(c) 30%

(d) $33\frac{1}{3}\%$

Ans: (b)

SSBCrack EXAMS

Q) In respect of a bill of ₹ 10000, what is the difference between a discount of 40% and two successive discounts of 36% and 4%?

(a) ₹ 0
(b) ₹ 144
(c) ₹ 256
(d) ₹ 400

SSBCrack EXAMS

Q) In respect of a bill of ₹ 10000, what is the difference between a discount of 40% and two successive discounts of 36% and 4%?

(a) ₹ 0
(b) ₹ 144
(c) ₹ 256
(d) ₹ 400

Ans: (b)

SSBCrack EXAMS

Q) Two articles are sold for ₹9,720 each. On one, the seller gains 8% and on the other, he loses 10%. What is his overall gain or loss?

(a) ₹ 380 gain
(b) ₹ 380 loss
(c) ₹ 360 loss
(d) ₹ 360 gain

SSBCrack EXAMS

Q) Two articles are sold for ₹9,720 each. On one, the seller gains 8% and on the other, he loses 10%. What is his overall gain or loss?

(a) ₹ 380 gain
(b) ₹ 380 loss
(c) ₹ 360 loss
(d) ₹ 360 gain

Ans: (c)

SSBCrack EXAMS

Q) Two vessels are full with milk and water mixed in the ratio 1 : 3 and 3 : 5 respectively. If both are mixed in the ratio 3 : 2, what is the ratio of milk and water in the new mixture ?

(a) 4 : 15
(b) 3 : 7
(c) 6 : 7
(d) None of these

SSBCrack EXAMS

Q) Two vessels are full with milk and water mixed in the ratio 1 : 3 and 3 : 5 respectively. If both are mixed in the ratio 3 : 2, what is the ratio of milk and water in the new mixture ?

(a) 4 : 15
(b) 3 : 7
(c) 6 : 7
(d) None of these

Ans: (b)

SSBCrack EXAMS

Q) A shopkeeper bought 120 quintals of wheat. 20% of it was sold at 25% loss. At what percent gain should he sell the rest to gain 25% on the whole transaction?

(a) $36\frac{1}{2}$ (b) 40 (c) $37\frac{1}{2}$ (d) 35

SSBCrack EXAMS

Q) A shopkeeper bought 120 quintals of wheat. 20% of it was sold at 25% loss. At what percent gain should he sell the rest to gain 25% on the whole transaction?

(a) $36\frac{1}{2}$ (b) 40 (c) $37\frac{1}{2}$ (d) 35

Ans: (c)

SSBCrack EXAMS

Q) A is 40% more efficient than B and C is 20% less efficient than B. Working together, they can finish a work is 5 days. In how many days will A alone complete 70% of that work?

(a) 9 (b) 7 (c) 10 (d) 8

SSBCrack EXAMS

Q) A is 40% more efficient than B and C is 20% less efficient than B. Working together, they can finish a work is 5 days. In how many days will A alone complete 70% of that work?

(a) 9 (b) 7 (c) 10 (d) 8

Ans: (d)

SSBCrack EXAMS

Q) Pipes A, B and C can fill a tank in 30 h, 40 h and 60 h respectively. Pipes A, B and C are opened at 7 a.m., 8 a.m., and 10 a.m.. respectively on the same day. When will the tank be full?

(a) 10.00 p.m.
(b) 10.20 p.m.
(c) 9.20 p.m.
(d) 9.40 p.m.

SSBCrack EXAMS

Q) Pipes A, B and C can fill a tank in 30 h, 40 h and 60 h respectively. Pipes A, B and C are opened at 7 a.m., 8 a.m., and 10 a.m.. respectively on the same day. When will the tank be full?

(a) 10.00 p.m.
(b) 10.20 p.m.
(c) 9.20 p.m.
(d) 9.40 p.m.

Ans: (c)

SSBCrack EXAMS

Q) It takes 11 hours for a 600 km journey if 120 km is done by train and the rest by car. It takes 40 minutes more if 200 km are covered by train and the rest by car. What is the ratio of speed of the car to that of the train?

(*a*) 3 : 2 (*b*) 2 : 3 (*c*) 3 : 4 (*d*) 4 : 3

SSBCrack EXAMS

Q) It takes 11 hours for a 600 km journey if 120 km is done by train and the rest by car. It takes 40 minutes more if 200 km are covered by train and the rest by car. What is the ratio of speed of the car to that of the train?

(*a*) 3 : 2 (*b*) 2 : 3 (*c*) 3 : 4 (*d*) 4 : 3

Ans: (a)

SSBCrack EXAMS

Q) 35 persons are engaged to complete a work in 60 days. After 32 days it is observed that only (2/5)th part of the work has been done. The number of persons to be engaged to complete the remaining work in the said period is

(a) 20 (b) 35 (c) 30 (d) 25

SSBCrack EXAMS

Q) 35 persons are engaged to complete a work in 60 days. After 32 days it is observed that only (2/5)th part of the work has been done. The number of persons to be engaged to complete the remaining work in the said period is

(a) 20 (b) 35 (c) 30 (d) 25

Ans: (d)

SSBCrack EXAMS

Q) The ratio of investment by A to that by B in a business is 14: 15 and the ratio of their respective profits at the end of a year is 2 : 5. If A invested the money for 3 months, then for how much time (in months) B invested his money?

(a) 7 (b) 6 (c) 5 (d) 9

SSBCrack EXAMS

Q) The ratio of investment by A to that by B in a business is 14: 15 and the ratio of their respective profits at the end of a year is 2 : 5. If A invested the money for 3 months, then for how much time (in months) B invested his money?

(a) 7 (b) 6 (c) 5 (d) 9

Ans: (a)

SSBCrack EXAMS

Q) The ratio of the income of A to that of B is 5 : 7. A and B save ₹4,000 and ₹5,000 respectively. If the expenditure of A is equal to $66\frac{2}{3}\%$ of the expenditure of B, then the total income of A and B is:

(a) ₹25,200
(b) ₹24,000
(c) ₹26,400
(d) ₹28,800

SSBCrack EXAMS

Q) The ratio of the income of A to that of B is 5 : 7. A and B save ₹4,000 and ₹5,000 respectively. If the expenditure of A is equal to $66\frac{2}{3}\%$ of the expenditure of B, then the total income of A and B is:

(a) ₹25,200
(b) ₹24,000
(c) ₹26,400
(d) ₹28,800

Ans: (b)

SSBCrack EXAMS

Q) Three taps A, B and C together can fill a tank in 6 hours. Tap C alone can fill the tank in 12 hours. To fill the tank, when it is empty, all the three taps are started together. After working t hours, tap C is closed and the tank is filled in 8 more hours. What is t equal to ?

(a) 1

(b) 2

(c) 4

(d) 6

SSBCrack EXAMS

Q) Three taps A, B and C together can fill a tank in 6 hours. Tap C alone can fill the tank in 12 hours. To fill the tank, when it is empty, all the three taps are started together. After working t hours, tap C is closed and the tank is filled in 8 more hours. What is t equal to ?

(a) 1

(b) 2

(c) 4

(d) 6

Ans: (b)

SSBCrack EXAMS

Q) When the Speed of a train is increased by 20%, it takes 20 minutes less to cover the same distance. What is the time taken to cover the same distance with the original speed ?

(a) 140 minutes
(b) 120 minutes
(c) 100 minutes
(d) 80 minutes

SSBCrack EXAMS

Q) When the Speed of a train is increased by 20%, it takes 20 minutes less to cover the same distance. What is the time taken to cover the same distance with the original speed ?

(a) 140 minutes
(b) 120 minutes
(c) 100 minutes
(d) 80 minutes

Ans: (b)

SSBCrack EXAMS

Q) A runs $1\frac{2}{3}$ times as fast as B. If A gives B a start of 80 m, how far must the winning post from the starting point be so that A and B might reach it at the same time ?

(a) 200 m

(b) 300 m

(c) 270 m

(d) 160 m

SSBCrack EXAMS

Q) A runs $1\frac{2}{3}$ times as fast as B. If A gives B a start of 80 m, how far must the winning post from the starting point be so that A and B might reach it at the same time ?

(a) 200 m
(b) 300 m
(c) 270 m
(d) 160 m

Ans: (a)

SSBCrack EXAMS

Q) Ram had ₹ 2 lakh, part of which he lent at 15% per annum and rest at 12% per annum. Yearly interest accured was ₹ 27600. How much did he lent at 15%?

(a) ₹ 120000 (b) ₹ 100000

(c) ₹ 80000 (d) ₹ 60000

SSBCrack EXAMS

Q) Ram had ₹ 2 lakh, part of which he lent at 15% per annum and rest at 12% per annum. Yearly interest accured was ₹ 27600. How much did he lent at 15%?

(a) ₹ 120000 (b) ₹ 100000

(c) ₹ 80000 (d) ₹ 60000

Ans: (a)

SSBCrack EXAMS

Q) If the difference between S.I and C.I for 2 years on a sum of money lent at 5% is ₹ 6, then the sum B.

(a) ₹ 2200 (b) ₹ 2400 (c) ₹ 2600 (d) ₹ 2000

SSBCrack EXAMS

Q) If the difference between S.I and C.I for 2 years on a sum of money lent at 5% is ₹ 6, then the sum B.

(a) ₹ 2200 (b) ₹ 2400 (c) ₹ 2600 (d) ₹ 2000

Ans: (b)

SSBCrack EXAMS

Q) Three coins are tossed together, then the probability of getting atleast one head is

(a) $\frac{1}{2}$

(b) $\frac{3}{4}$

(c) $\frac{1}{8}$

(d) $\frac{7}{8}$

SSBCrack EXAMS

Q) Three coins are tossed together, then the probability of getting atleast one head is

(a) $\frac{1}{2}$

(b) $\frac{3}{4}$

(c) $\frac{1}{8}$

(d) $\frac{7}{8}$

Ans: (d)

SSBCrack EXAMS

Q) A person borrowed ₹ 7500 at 16% compound interest. How much does he have to pay at the end of 2 years to clear the loan ?

(a) ₹ 9900
(b) ₹ 10092
(c) ₹ 11000
(d) ₹ 11052

SSBCrack EXAMS

Q) A person borrowed ₹ 7500 at 16% compound interest. How much does he have to pay at the end of 2 years to clear the loan ?

(a) ₹ 9900
(b) ₹ 10092
(c) ₹ 11000
(d) ₹ 11052

Ans: (b)

SSBCrack EXAMS

Q) The area enclosed between the circumferences of two concentric circles is 16 π sq cm and their radii are in the ratio 5 : 3. What is the area of the outer circle?

(a) 9π sq cm
(b) 16π sq cm
(c) 25π sq cm
(d) 36π sq cm

SSBCrack EXAMS

Q) The area enclosed between the circumferences of two concentric circles is 16 π sq cm and their radii are in the ratio 5 : 3. What is the area of the outer circle?

(a) 9π sq cm
(b) 16π sq cm
(c) 25π sq cm
(d) 36π sq cm

Ans: (c)

SSBCrack EXAMS

Q) A rectangular lawn 70 m × 30 m has two roads each 5 metres wide, running in the middle of it, one parallel to the length and the other parallel to the breadth. Find the cost of gravelling the road at the rate of ₹ 4 per square metre.

(a) ₹ 2,000
(b) ₹ 1,800
(c) ₹ 1,900
(d) ₹ 1,700

SSBCrack EXAMS

Q) A rectangular lawn 70 m × 30 m has two roads each 5 metres wide, running in the middle of it, one parallel to the length and the other parallel to the breadth. Find the cost of gravelling the road at the rate of ₹ 4 per square metre.

(a) ₹ 2,000
(b) ₹ 1,800
(c) ₹ 1,900
(d) ₹ 1,700

Ans: (c)

SSBCrack EXAMS

Q) The area of a square inscribed in a circle of radius 8 cm is

(a) 32 sq cm
(b) 64 sq cm
(c) 128 sq cm
(d) 256 sq cm

SSBCrack EXAMS

Q) The area of a square inscribed in a circle of radius 8 cm is

(a) 32 sq cm
(b) 64 sq cm
(c) 128 sq cm
(d) 256 sq cm

Ans: (c)

SSBCrack EXAMS

Q) From a pack of 52 cards two cards are drawn in succession one by one without replacement. The probability that both are aces is

(a) 2/13
(b) 1/51
(c) 1/221
(d) 2/21

SSBCrack EXAMS

Q) From a pack of 52 cards two cards are drawn in succession one by one without replacement. The probability that both are aces is

(a) 2/13 (b) 1/51

(c) 1/221 (d) 2/21

Ans: (c)

SSBCrack EXAMS

Q) A, B and C can complete a work in x, 1·5x and 2x days respectively. If they complete the work together, in what ratio should they be paid ?

(a) 2 : 3 : 4

(b) 6 : 4 : 3

(c) 3 : 2 : 1

(d) 4 : 3 : 2

SSBCrack EXAMS

Q) A, B and C can complete a work in x, 1·5x and 2x days respectively. If they complete the work together, in what ratio should they be paid ?

(a) 2 : 3 : 4

(b) 6 : 4 : 3

(c) 3 : 2 : 1

(d) 4 : 3 : 2

Ans: (b)

SSBCrack EXAMS

Q) An aeroplane flies along the four sides of a square at a speed of 100, 200, 300 and 400 km/h, respectively. What is the average speed of the plane in its flight around the square?

(a) 196 km/h
(b) 200 km/h
(c) 250 km/h
(d) None of these

SSBCrack EXAMS

Q) An aeroplane flies along the four sides of a square at a speed of 100, 200, 300 and 400 km/h, respectively. What is the average speed of the plane in its flight around the square?

(a) 196 km/h
(b) 200 km/h
(c) 250 km/h
(d) None of these

Ans: (d)

SSBCrack EXAMS

Q) If the average of 9 consecutive positive integers is 55, then what is the largest integer?

(*a*) 57 (*b*) 58 (*c*) 59 (*d*) 60

SSBCrack EXAMS

Q) If the average of 9 consecutive positive integers is 55, then what is the largest integer?

(*a*) 57 (*b*) 58 (*c*) 59 (*d*) 60

Ans: (c)

SSBCrack EXAMS

Q) If the number 413283P759387 is divisible by 13, then what is the value of P?

(*a*) 3 (*b*) 6 (*c*) 7 (*d*) 8

SSBCrack EXAMS

Q) If the number 413283P759387 is divisible by 13, then what is the value of P?

(*a*) 3 (*b*) 6 (*c*) 7 (*d*) 8

Ans: (d)

SSBCrack EXAMS

Q) Three runners are running in a circular track, and they complete one round in 20, 30 and 35 minutes respectively. when will they next meet at the starting point?

(a) After 3 hour 30 minutes

(b) After 4 hour 30 minutes

(c) After 3 hour

(d) After 7 hour

SSBCrack EXAMS

Q) Three runners are running in a circular track, and they complete one round in 20, 30 and 35 minutes respectively. when will they next meet at the starting point?

(a) After 3 hour 30 minutes

(b) After 4 hour 30 minutes

(c) After 3 hour

(d) After 7 hour

Ans: (d)

SSBCrack EXAMS

Q) What is the remainder after dividing the number 37^{1000} by 9?

(a) 1 (b) 3

(c) 7 (d) 9

SSBCrack EXAMS

Q) What is the remainder after dividing the number 37^{1000} by 9?

(a) 1 (b) 3

(c) 7 (d) 9

Ans: (a)

SSB Interview Online Course

4.9 (28)

Start your SSB Interview preparation today with SSBCrackExams.

Content 17 (ALL)

Search in bundle

FILTER BY TYPE

01 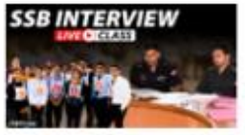

COURSE
SSB Interview Live Classes
129 LESSONS

02 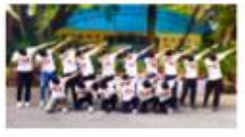
COURSE
Basics of SSB Interview
68 LESSONS

03 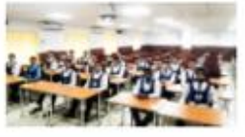
COURSE
OIR Test - Verbal Reasoning - Part 1
618 LESSONS

04 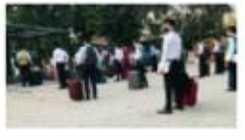
COURSE
OIR Test - Verbal Reasoning - Part 2
401 LESSONS

05 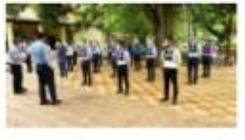
COURSE
OIR Test - Non Verbal Reasoning
455 LESSONS

06 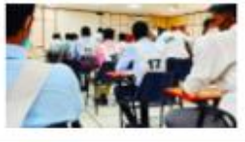
COURSE
OIR Test - Practice Sets
20 LESSONS

07 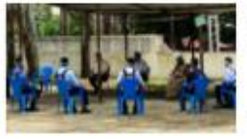
COURSE
PPDT (Picture Perception & Description Test)
166 LESSONS

08 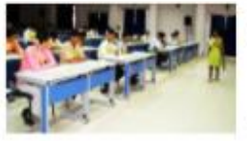
COURSE
Psychological Tests
195 LESSONS

09 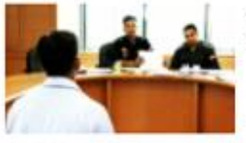
COURSE
SSB Personal Interview
74 LESSONS

10 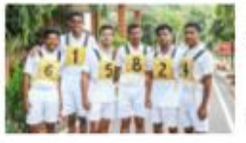
COURSE
GTO
104 LESSONS

11 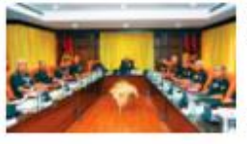
COURSE
Conference
6 LESSONS

12 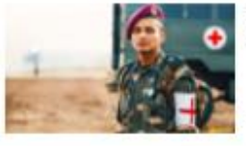
COURSE
Medical
12 LESSONS

13 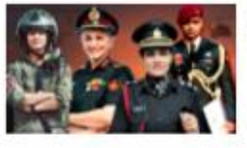
COURSE

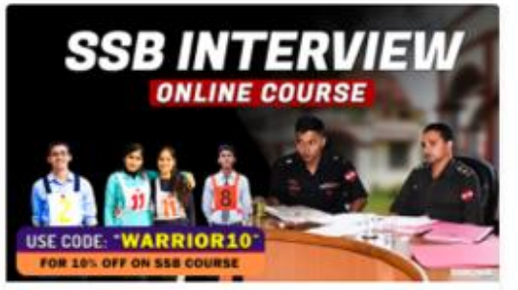

Personality Development and Motivation
151 LESSONS

What's included

17 Courses

30 Days validity CHANGE

₹ 6,999.00 20% OFF

BUY BUNDLE

ENROLL FOR TRIAL

AFCAT 2 2024 – M

SSBCrack EXAMS

STORE / BUNDLE / AFCAT EXAM ONLIN...

AFCAT Exam Online Coaching 2024

AFCAT 2024: 👩‍🏫 Live Classes ▶️ In-Depth Lectures 📖 Study Notes ✍️ Mock Tests 📰 Current Affairs ⚔️ Defence Current Affairs.

⭐⭐⭐⭐⭐ 5.0 (147)

Content 20

Search in bundle

FILTER BY TYPE

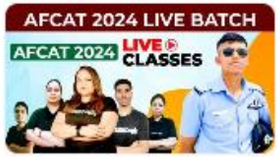

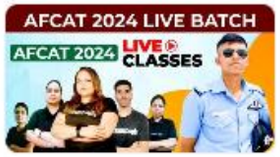

AFCAT 2 2024 Live Batch - 1

Course • 221 Lessons 1 Trial

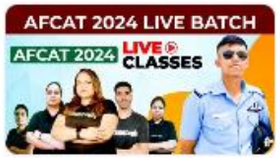

AFCAT 1 2024 Live Batch - 2

Course • 148 Lessons 2 Trials

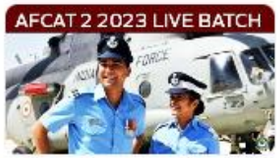

AFCAT 1 2024 Live Batch - 1

Course • 376 Lessons 1 Trial

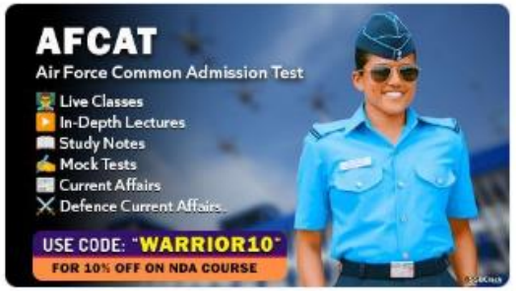

AFCAT 2 2023 Live Batch

Course • 924 Lessons 3 Trials

365 Days validity

₹ 5,999 ~~₹ 7,999~~ 25% OFF

BUY BUNDLE | START A FREE TRIAL

What's included

20 Courses

Other Pricing Plans

Only for AFCAT 2 2024

180 Days Validity

Details

₹4,999 ~~₹5,999~~ 17% off

BUY NOW

SSBCrack EXAMS

Choose from our Courses

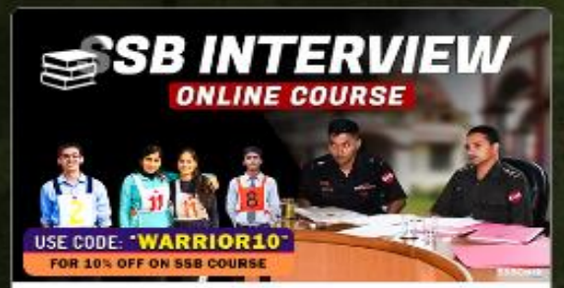

SSB Interview Online Course 2022 - 2023

19 courses ~~₹9999~~ ₹6999

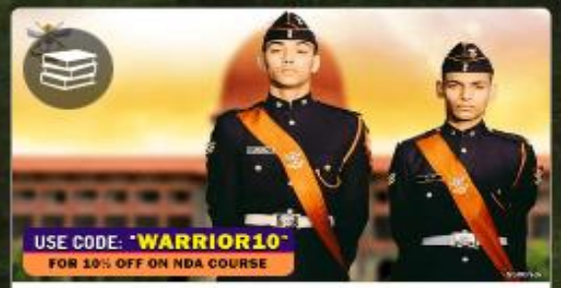

NDA Exam Online Course 2023 - 2024

24 courses ~~₹7999~~ ₹5999

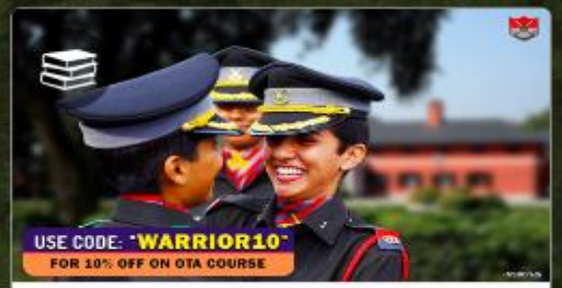

CDS OTA Exam Online Course 2023 - 2024

23 courses ~~₹7499~~ ₹5499

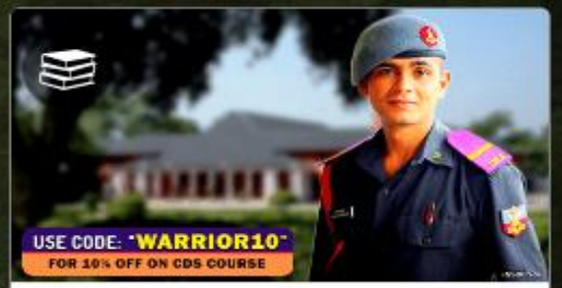

CDS Exam Online Course 2023 - 2024

24 courses ~~₹7999~~ ₹5999

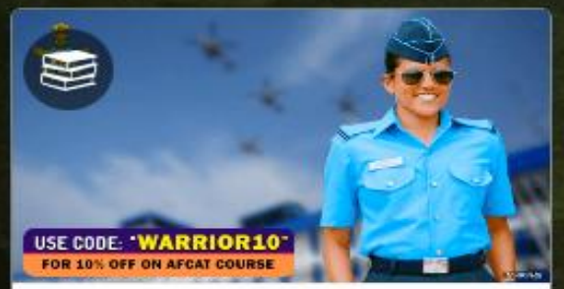

AFCAT Exam Online Course 2023 - 2024

24 courses ~~₹7999~~ ₹5999

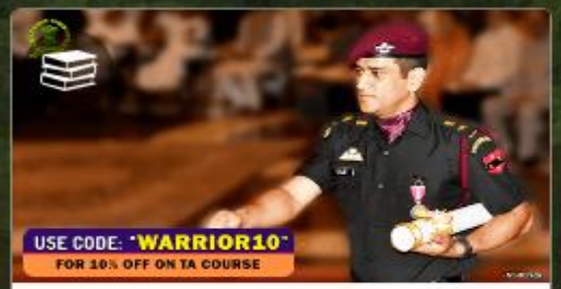

Territorial Army Exam Online Course 2022 -2023

26 courses ~~₹4999~~ ₹3999

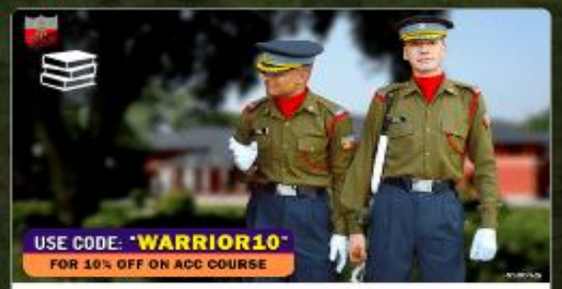

ACC Exam Online Course 2023 - 2024

27 courses ~~₹5999~~ ₹4999

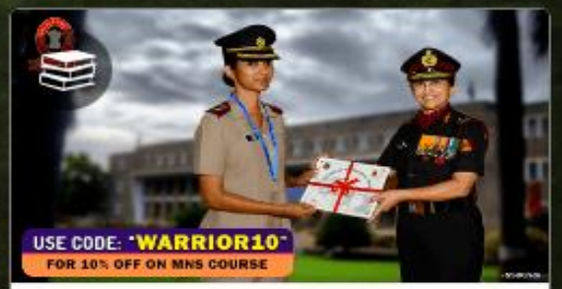

MNS Exam Online Course 2023 - 2024

24 courses ~~₹4999~~ ₹3999

View All

SSBCrack EXAMS

SSBCrack EXAMS

India's Most Popular Portal for Defence Exam Preparation

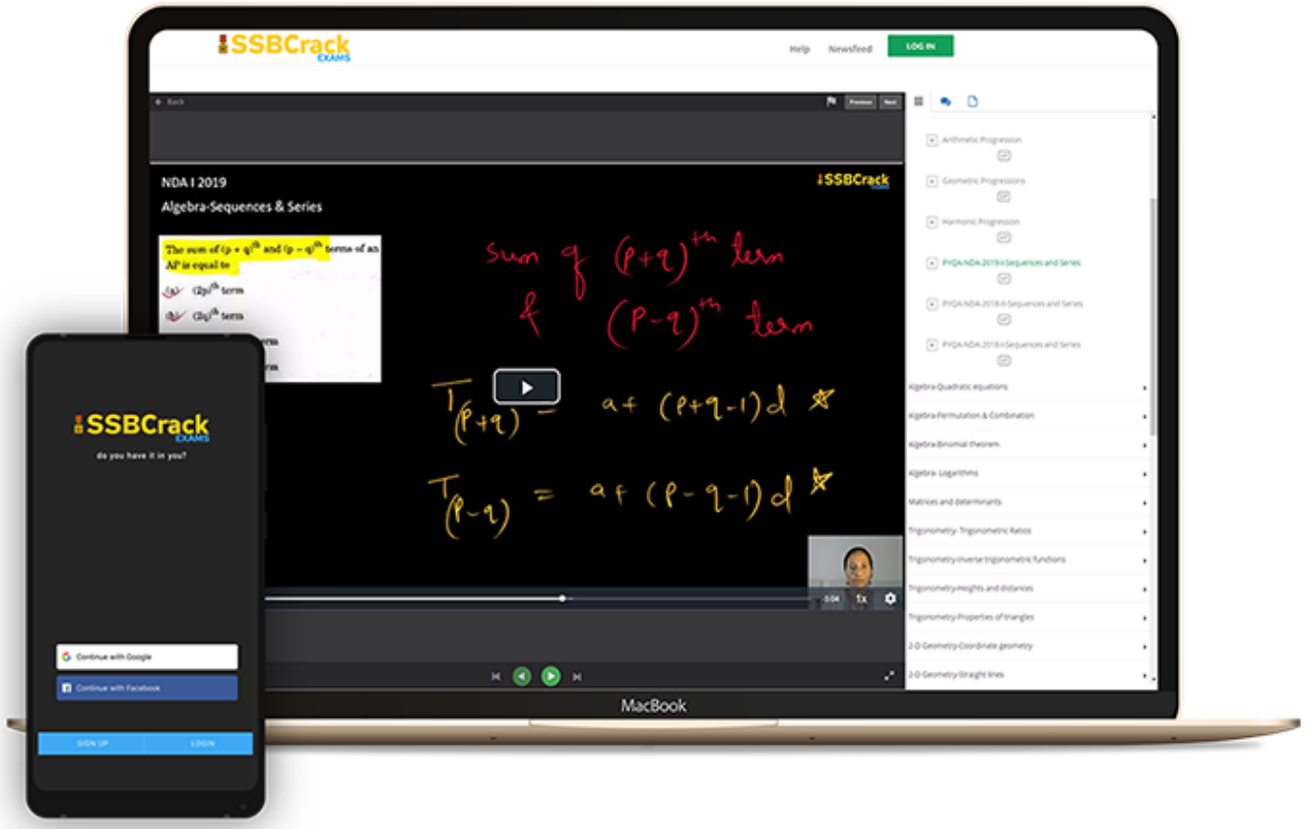

www.ssbcrackexams.com

CODE: WARRIOR10

get an extra 10% off on all courses

GET IT ON Google Play

Get it on Windows 10