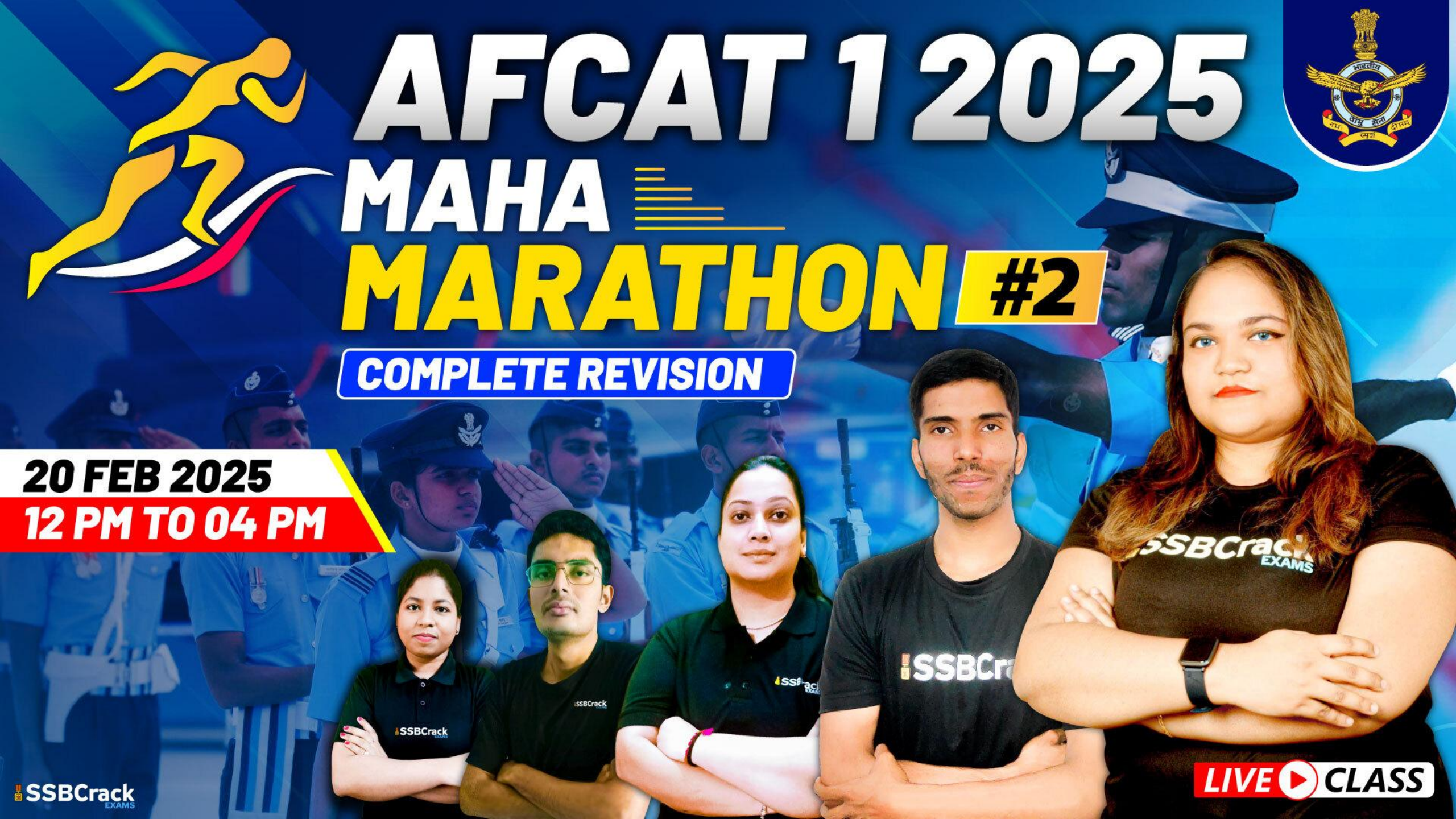
AFCAT 1 2025
MAHA
MARATHON #2
COMPLETE REVISION
20 FEB 2025
12 PM TO 04 PM
LIVE CLASS
SSBCrack EXAMS

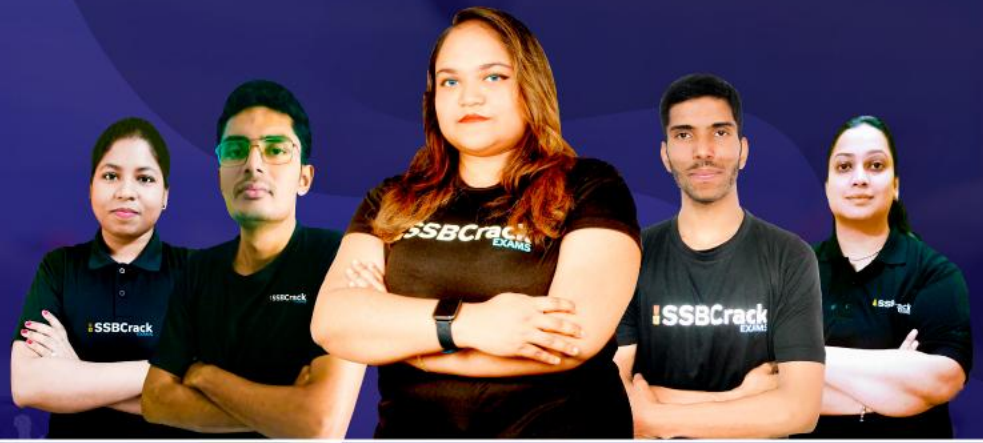

# AFCAT 1 2025

## MAHA MARATHON

19 TO 21 FEB 2025

**12 PM TO 01 PM**
MATHS - NAVJYOTI SIR

**01 PM TO 02 PM**
ENGLISH - ANURADHA MA'AM

**02 PM TO 03 PM**
REASONING - RUBY MA'AM

**03 PM TO 04 PM**
STATIC GK - DIVYANSHU SIR

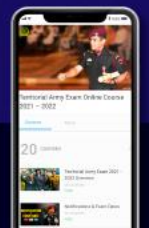

CALL US: 080-69185400

GET IT ON Google Play | DOWNLOAD THE APP NOW

SSBCrack EXAMS

# AFCAT Exam Online Coaching 2025

AFCAT 2025: 🏫 Live Classes ▶️ In-Depth Lectures 📖 Study Notes ✍️ Mock Tests 📰 Current Affairs ⚔️ Defence Current Affairs.

★★★★★ 5.0 (147)

## Content 22

Search in bundle

FILTER BY TYPE

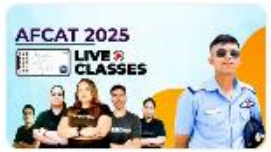


AFCAT 1 2025 Live Batch - 2

Course • 331 Lessons

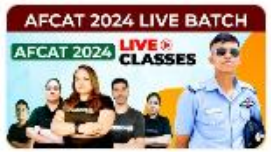


AFCAT 2 2024 Exam Answerkey | 09 - 11 Aug 2024 | Shift 1 & 2

Course • 228 Lessons 1 Trial

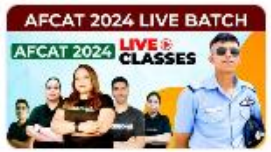


AFCAT 1 2024 Live Batch - 2

Course • 148 Lessons 2 Trials

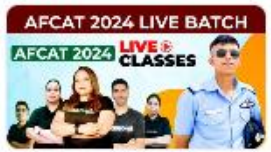


AFCAT 1 2024 Live Batch - 1

Course • 315 Lessons 1 Trial

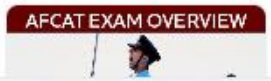


AFCAT Exam Overview

Course • 26 Lessons

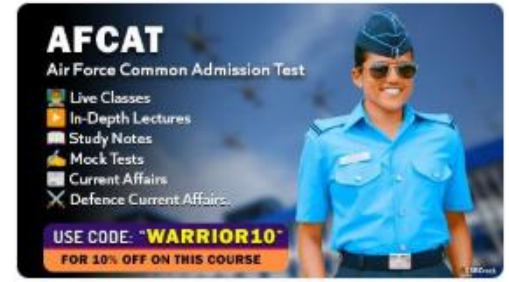


180 Days validity

₹ 4,999 ~~₹ 5,999~~ 17% OFF

BUY BUNDLE

START A FREE TRIAL

What's included

22 Courses

Other Pricing Plans

Validity 12 Months

365 Days Validity

Details

₹5,999 ~~₹7,999~~ 25% off

BUY NOW

## Bundles 13

View All

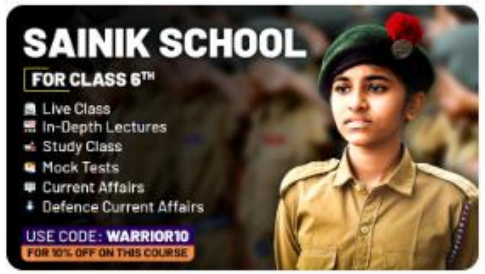


Sainik School Exam Course for Class 6

5 Courses

₹ 2,999 ~~₹ 5,999~~ 50% OFF

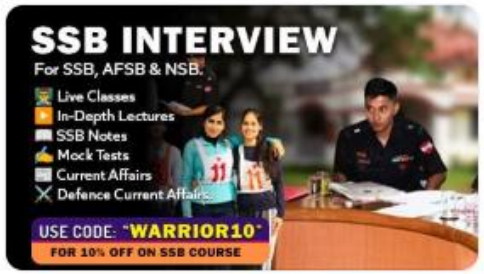


SSB Interview Online Coaching 2025

18 Courses

₹ 6,999 ~~₹ 9,999~~ 30% OFF

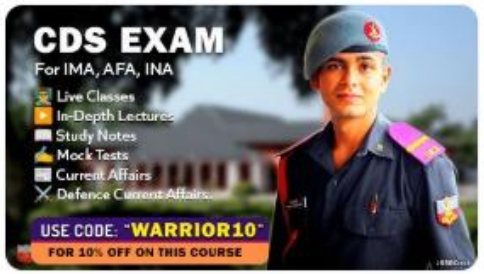


CDS Exam Online Coaching 2025

23 Courses

₹ 4,999 ~~₹ 5,999~~ 17% OFF

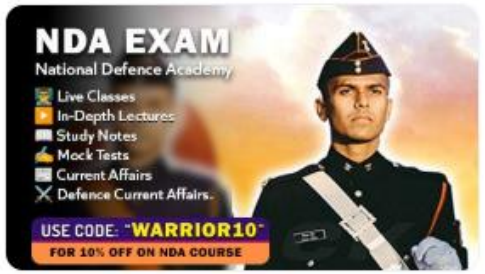


NDA Exam Online Coaching 2025

23 Courses

₹ 4,999 ~~₹ 5,999~~ 17% OFF

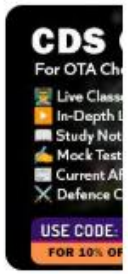

CDS Ex
Coachi

22 Cours

₹ 4,499

## Test series 07

View All

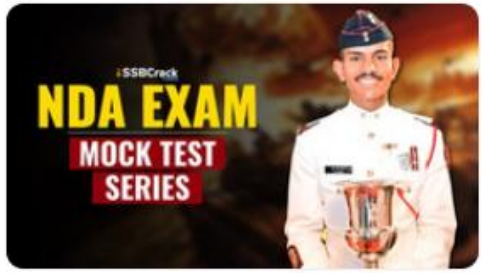


NDA Mock Test Series 2025

40 Tests

₹ 499 ~~₹ 999~~ 50% OFF

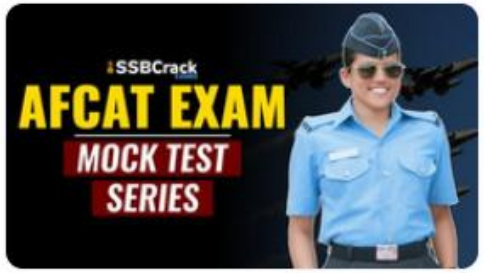


AFCAT Mock Test Series 2025

20 Tests

₹ 499 ~~₹ 999~~ 50% OFF

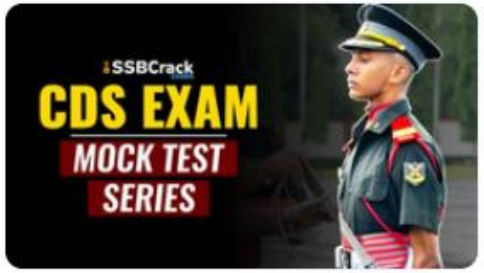


CDS Exam Mock Test Series 2025

30 Tests

₹ 499 ~~₹ 999~~ 50% OFF

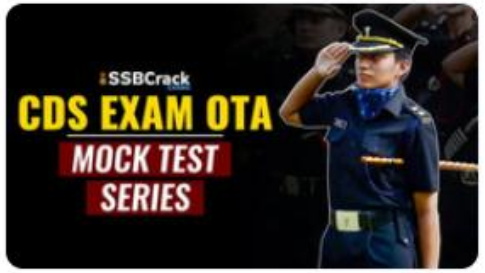


CDS OTA Exam Mock Test Series 2025

20 Tests

₹ 499 ~~₹ 999~~ 50% OFF

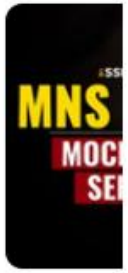

MNS M

20 Tests

₹ 499

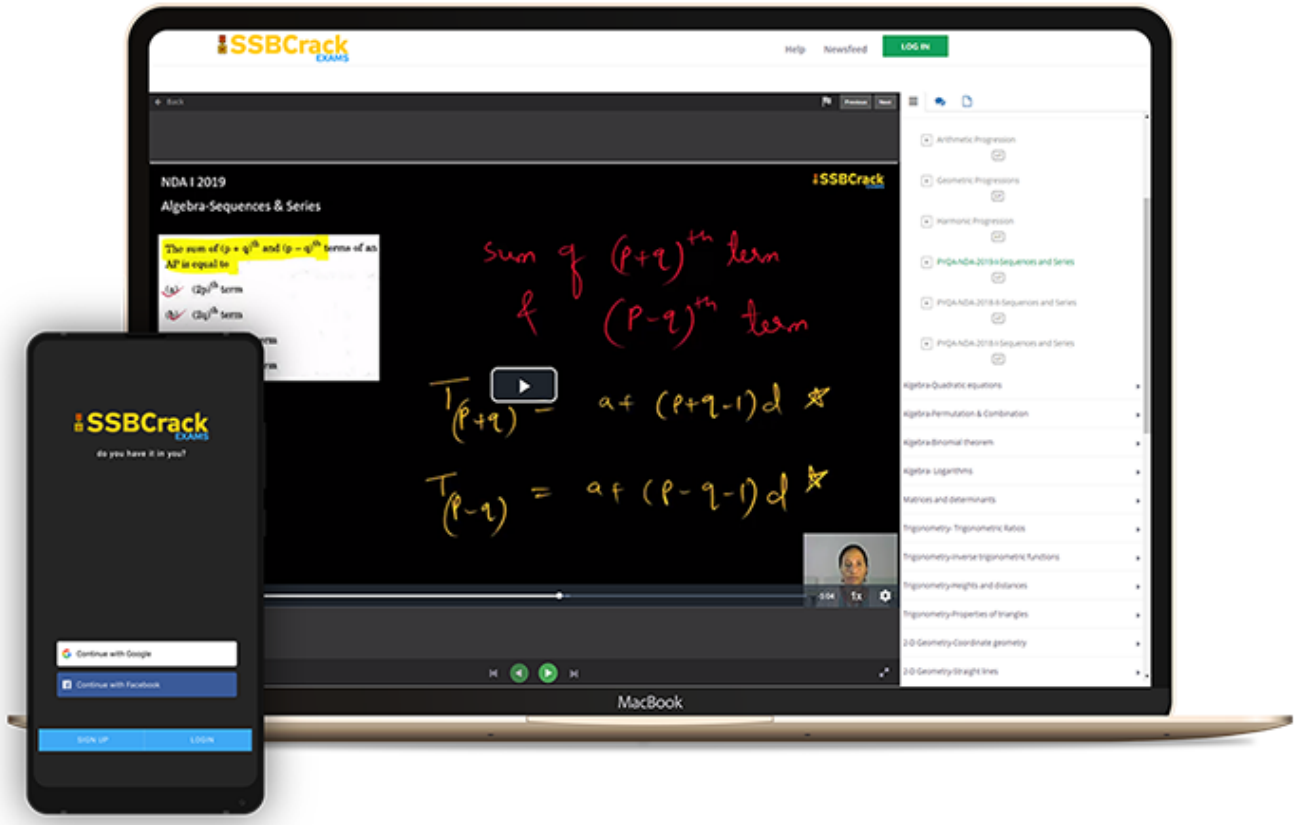

SSBCrack EXAMS

# India's Most Popular Portal for Defence Exam Preparation

www.ssbcrackexams.com

**CODE: WARRIOR10**

get an extra 10% off on all courses

GET IT ON Google Play

Get it on Windows 10

SSBCrack EXAMS

**Sum of a number of two digits and the number obtained by reversing the digits of the first number is 110. If the difference of the digits is 4, then the number is**

A. 62

B. 73

C. 84

D. 51

SSBCrack EXAMS

**Sum of a number of two digits and the number obtained by reversing the digits of the first number is 110. If the difference of the digits is 4, then the number is**

A. 62

**B. 73**

C. 84

D. 51

SSBCrack EXAMS

**One-fourth of a herd of sheep was seen in the forest. Twice the square root of the herd had gone to mountains and the remaining 15 sheeps were seen on the bank of the river. Find the total number of sheeps.**

A. 32

B. 34

C. 35

D. 36

SSBCrack EXAMS

**One-fourth of a herd of sheep was seen in the forest. Twice the square root of the herd had gone to mountains and the remaining 15 sheeps were seen on the bank of the river. Find the total number of sheeps.**

A. 32

B. 34

C. 35

**D. 36**

SSBCrack EXAMS

**A number of friends decided to go on a picnic and planned to spend ₹ 96 on eatables. Four of them, did not turn up. As a consequence, the remaining ones had to contribute ₹ 4 each, extra. The number of those who attended the picnic are ?**

A. 8

B. 16

C. 12

D. 24

SSBCrack EXAMS

**A number of friends decided to go on a picnic and planned to spend ₹ 96 on eatables. Four of them, did not turn up. As a consequence, the remaining ones had to contribute ₹ 4 each, extra. The number of those who attended the picnic are ?**

A. 8

B. 16

C. 12

D. 24

SSBCrack EXAMS

**If all the fractions 3/5, 1/8, 8/11, 4/9, 2/7, 5/12 are arranged in the descending order of their values, which one will be the third ?**

A. 1/8

B. 4/9

C. 5/12

D. 8/11

SSBCrack EXAMS

**If all the fractions 3/5, 1/8, 8/11, 4/9, 2/7, 5/12 are arranged in the descending order of their values, which one will be the third ?**

A. 1/8

**B. 4/9**

C. 5/12

D. 8/11

SSBCrack EXAMS

$$\frac{1}{30}+\frac{1}{42}+\frac{1}{56}+\frac{1}{72}+\frac{1}{90}+\frac{1}{110}=?$$

A. $\sqrt{2}\frac{2}{27}$

B. $\frac{1}{9}$

C. $\frac{5}{27}$

D. $\frac{6}{55}$

SSBCrack EXAMS

$$\frac{1}{30}+\frac{1}{42}+\frac{1}{56}+\frac{1}{72}+\frac{1}{90}+\frac{1}{110}=?$$

A. $\sqrt{2}\frac{2}{27}$

B. $\frac{1}{9}$

C. $\frac{5}{27}$

D. $\frac{6}{55}$

SSBCrack EXAMS

**The value of which of the following fractions is less than twenty per cent ?**

A. 5/6

B. 2/3

C. 2/5

D. 2/11

SSBCrack EXAMS

**The value of which of the following fractions is less than twenty per cent ?**

A. 5/6

B. 2/3

C. 2/5

**D. 2/11**

SSBCrack EXAMS

$$If\ \frac{x}{y} = \frac{4}{5}\ then\ the\ value\ of\ \left(\frac{4}{7} + \frac{2y - x}{2y + x}\right)\ is:$$

A. $\frac{3}{7}$

B. 1

C. $1\frac{1}{7}$

D. 2

SSBCrack EXAMS

$$If\ \frac{x}{y} = \frac{4}{5}\ then\ the\ value\ of\ \left(\frac{4}{7} + \frac{2y - x}{2y + x}\right)\ is:$$

A. $\frac{3}{7}$

B. 1

C. $1\frac{1}{7}$

D. 2

SSBCrack EXAMS

$$If\ \frac{a}{b} = \frac{4}{5}\ and\ \frac{b}{c} = \frac{15}{16}, then\ \frac{c^2 - a^2}{c^2 + a^2}\ is:$$

A. 1/7

B. 7/25

C. 3/4

D. None of These

SSBCrack EXAMS

$$If\ \frac{a}{b} = \frac{4}{5}\ and\ \frac{b}{c} = \frac{15}{16}, then\ \frac{c^2 - a^2}{c^2 + a^2}\ is:$$

A. 1/7

**B. 7/25**

C. 3/4

D. None of These

SSBCrack EXAMS

$$If\ \frac{a}{3} = \frac{b}{4} = \frac{c}{7} = \frac{7a - 4b + 3c}{P}, then\ the\ value\ of\ P\ is$$

A. 25

B. 26

C. 27

D. 28

SSBCrack EXAMS

$$If\ \frac{a}{3} = \frac{b}{4} = \frac{c}{7} = \frac{7a - 4b + 3c}{P}, then\ the\ value\ of\ P\ is$$

A. 25

**B. 26**

C. 27

D. 28

SSBCrack EXAMS

# If A : B : C = 2 : 3 : 4, then A/B : B/C : C/A is equal to

A. 4 : 9 : 16

B. 8 : 9 : 12

C. 8 : 9 : 16

D. 8 : 9 : 24

SSBCrack EXAMS

# If A : B : C = 2 : 3 : 4, then A/B : B/C : C/A is equal to

A. 4 : 9 : 16

B. 8 : 9 : 12

C. 8 : 9 : 16

**D. 8 : 9 : 24**

SSBCrack EXAMS

**On dividing ₹ 581 among A, B and C such that 4 times A's share is equal to 5 times B's share which is equal to seven times C's share. The share of B is :**

A. 245

B. 196

C. 140

D. 24

SSBCrack EXAMS

**On dividing ₹ 581 among A, B and C such that 4 times A's share is equal to 5 times B's share which is equal to seven times C's share. The share of B is :**

A. 245

**B. 196**

C. 140

D. 24

SSBCrack EXAMS

**The average of five numbers is 281. The average of the first two numbers is 280 and the average of the last two numbers is 178.5. What is the third number ?**

A. 488

B. 336

C. 228

D. 464

SSBCrack EXAMS

**The average of five numbers is 281. The average of the first two numbers is 280 and the average of the last two numbers is 178.5. What is the third number ?**

A. 488

B. 336

C. 228

D. 464

SSBCrack EXAMS

**A sequence of seven consecutive integers is given. The average of the first five given integers is n. Find the average of all the seven integers.**

A. n

B. n – 1

C. n + 1

D. n + 1 / n

SSBCrack EXAMS

**A sequence of seven consecutive integers is given. The average of the first five given integers is n. Find the average of all the seven integers.**

A. n

B. n – 1

**C. n + 1**

D. n + 1 / n

SSBCrack EXAMS

**The average of 11 results is 50. If the average of first six result is 49 and that of last six results is 52, find the sixth result.**

A. 2

B. 64

C. 56

D. 65

SSBCrack EXAMS

**The average of 11 results is 50. If the average of first six result is 49 and that of last six results is 52, find the sixth result.**

A. 2

B. 64

C. 56

D. 65

SSBCrack EXAMS

**A man sold his book for ₹ 891, thereby gaining 1/10 of its cost price. Find his cost price.**

A. ₹ 850

B. ₹ 810

C. ₹ 851

D. ₹ 840

SSBCrack EXAMS

**A man sold his book for ₹ 891, thereby gaining 1/10 of its cost price. Find his cost price.**

A. ₹ 850

**B. ₹ 810**

C. ₹ 851

D. ₹ 840

SSBCrack EXAMS

**A dishonest fruit seller professes to sell his goods at the cost price but weighs 800 grams for a kg weight. Find his gain percent.**

A. 25 %

B. 150 %

C. 50 %

D. 200 %

SSBCrack EXAMS

**A dishonest fruit seller professes to sell his goods at the cost price but weighs 800 grams for a kg weight. Find his gain percent.**

A. 25 %

B. 150 %

C. 50 %

D. 200 %

SSBCrack EXAMS

**A man sold two steel chairs for ₹ 500 each. On one he gains 20% and on other, he loses 12%. How much does he gain or lose in the whole transaction ?**

A. 1.5% gain

B. 2% gain

C. 1.5% loss

D. 2% loss

SSBCrack EXAMS

**A man sold two steel chairs for ₹ 500 each. On one he gains 20% and on other, he loses 12%. How much doeshe gain or lose in the whole transaction ?**

A. **1.5% gain**

B. 2% gain

C. 1.5% loss

D. 2% loss

SSBCrack EXAMS

**Groundnut oil is now being sold at ₹ 27 per kg. During last month its cost was ₹ 24 per kg. Find by how much % a family should reduce its consumption , so as to keep the expenditure same.**

A. $11\frac{1}{9}\%$

B. $11\frac{1}{11}\%$

C. $11\frac{9}{10}\%$

D. $9\frac{1}{10}\%$

SSBCrack EXAMS

**Groundnut oil is now being sold at ₹ 27 per kg. During last month its cost was ₹ 24 per kg. Find by how much % a family should reduce its consumption , so as to keep the expenditure same.**

A. $11\frac{1}{9}\%$

B. $11\frac{1}{11}\%$

C. $11\frac{9}{10}\%$

D. $9\frac{1}{10}\%$

SSBCrack EXAMS

**If the price of sugar is increased by 7%, then by how much per cent should a housewife reduce her consumption of sugar, to have no extra expenditure ?**

A. 7 over 107%

B. 107 over 100%

C. 100 over 107%

D. 7%

SSBCrack EXAMS

**If the price of sugar is increased by 7%, then by how much per cent should a housewife reduce her consumption of sugar, to have no extra expenditure ?**

A. **7 over 107%**

B. 107 over 100%

C. 100 over 107%

D. 7%

SSBCrack EXAMS

**In an election between two candidates, 75% of the voters cast their votes, out of which 2% of the votes were declared invalid. A candidate got 9261 votes which where 75% of total valid votes. Find the total number of votes enrolled in that election.**

A. 16080

B. 16800

C. 18600

D. 16008

SSBCrack EXAMS

**In an election between two candidates, 75% of the voters cast their votes, out of which 2% of the votes were declared invalid. A candidate got 9261 votes which where 75% of total valid votes. Find the total number of votes enrolled in that election.**

A. 16080

**B. 16800**

C. 18600

D. 16008

SSBCrack EXAMS

**Out of a certain sum, 1/3rd is invested at 3%, 1/6$^{th}$ at 6% and the rest at 8%. If the simple interest for 2 years from all these investments amounts to ₹ 600, find the original sum.**

A. ₹ 4000

B. ₹ 5000

C. ₹ 6000

D. ₹ 7000

SSBCrack EXAMS

**Out of a certain sum, 1/3rd is invested at 3%, 1/6$^{th}$ at 6% and the rest at 8%. If the simple interest for 2 years from all these investments amounts to ₹ 600, find the original sum.**

A. ₹ 4000

**B. ₹ 5000**

C. ₹ 6000

D. ₹ 7000

SSBCrack EXAMS

**A sum of money doubles itself in 10 years at simple interest. In how many years would it triple itself ?**

A. 10

B. 15

C. 20

D. 25

SSBCrack EXAMS

**A sum of money doubles itself in 10 years at simple interest. In how many years would it triple itself ?**

A. 10

B. 15

**C. 20**

D. 25

SSBCrack EXAMS

**A sum of money lent out at simple interest amounts to ₹ 720 after 2 years and to ₹ 1,020 after a further period of 5 years. Find the sum and the rate %.**

A. ₹ 500, 10%

B. ₹ 600, 10%

C. ₹ 500, 12%

D. ₹ 600, 12%

SSBCrack EXAMS

**A sum of money lent out at simple interest amounts to ₹ 720 after 2 years and to ₹ 1,020 after a further period of 5 years. Find the sum and the rate %.**

A. ₹ 500, 10%

**B. ₹ 600, 10%**

C. ₹ 500, 12%

D. ₹ 600, 12%

SSBCrack EXAMS

# SSB Interview Online Coaching 2025

SSB Interview: Live Classes In-Depth Lectures SSB Notes Mock Tests Current Affairs Defence Current Affairs.

5.0 (253)

## Content 18

Search in bundle

FILTER BY TYPE

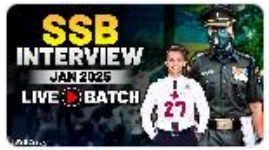

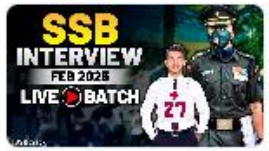

SSB Live Batch January 2025

Course • 969 Lessons 11 Trials

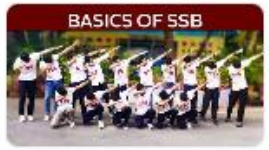

SSB Live Batch February 2025 - Enroll Now

Course • 1 Lessons 1 Trial

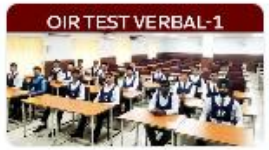

Basics of SSB Interview

Course • 68 Lessons

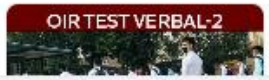

OIR Test - Verbal Reasoning - Part 1

Course • 618 Lessons

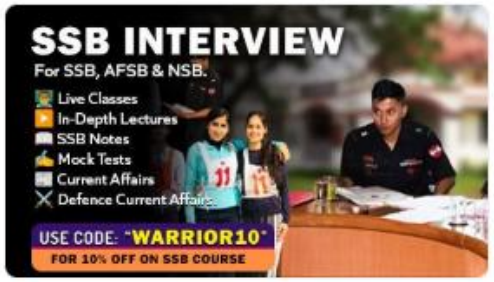

OIR Test - Verbal Reasoning - Part 2

Course • 401 Lessons

365 Days validity

₹ 6,999 ~~₹ 9,999~~ 30% OFF

BUY BUNDLE START A FREE TRIAL

What's included

18 Courses

Other Pricing Plans

Validity 30 Days

30 Days Validity

Details

₹4,999 ~~₹5,999~~ 17% off

BUY NOW

SSBCrack EXAMS

# AFCAT Exam Online Coaching 2025

AFCAT 2025: 🏫 Live Classes ▶️ In-Depth Lectures 📖 Study Notes ✍️ Mock Tests 📰 Current Affairs ⚔️ Defence Current Affairs.

★★★★★ 5.0 (147)

## Content 22

Search in bundle

FILTER BY TYPE

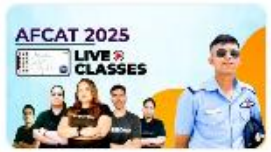


AFCAT 1 2025 Live Batch - 2

Course • 331 Lessons

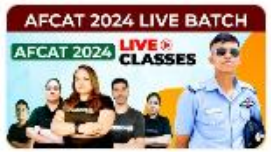


AFCAT 2 2024 Exam Answerkey | 09 - 11 Aug 2024 | Shift 1 & 2

Course • 228 Lessons 1 Trial

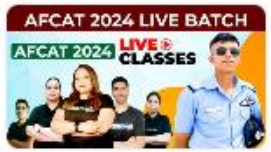


AFCAT 1 2024 Live Batch - 2

Course • 148 Lessons 2 Trials

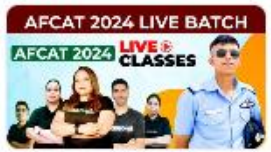


AFCAT 1 2024 Live Batch - 1

Course • 315 Lessons 1 Trial

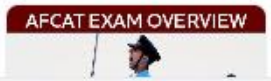


AFCAT Exam Overview

Course • 26 Lessons

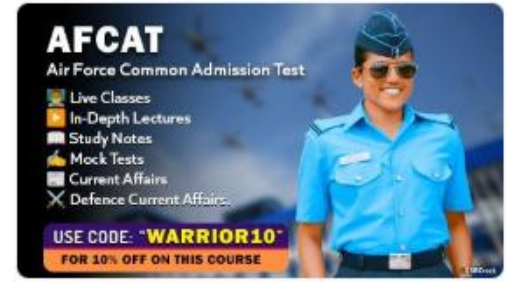


180 Days validity

₹ 4,999 ~~₹ 5,999~~ 17% OFF

BUY BUNDLE

START A FREE TRIAL

What's included

22 Courses

Other Pricing Plans

Validity 12 Months

365 Days Validity

Details

₹5,999 ~~₹7,999~~ 25% off

BUY NOW

## Bundles 13

View All

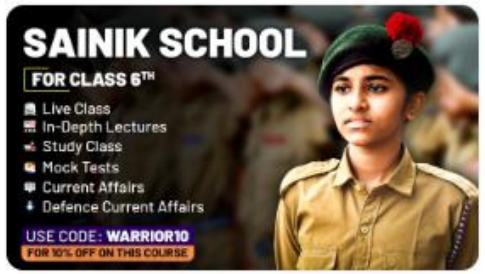


Sainik School Exam Course for Class 6

5 Courses

₹ 2,999 ~~₹ 5,999~~ 50% OFF

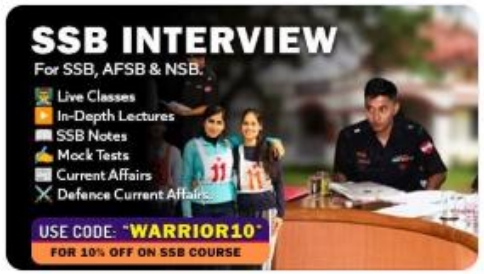


SSB Interview Online Coaching 2025

18 Courses

₹ 6,999 ~~₹ 9,999~~ 30% OFF

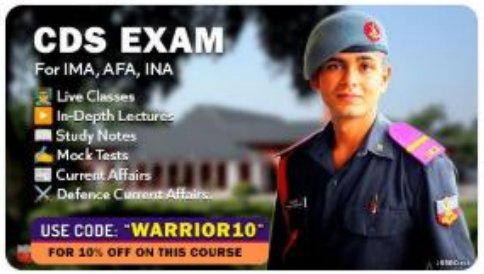


CDS Exam Online Coaching 2025

23 Courses

₹ 4,999 ~~₹ 5,999~~ 17% OFF

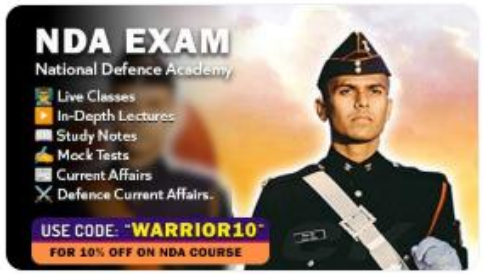


NDA Exam Online Coaching 2025

23 Courses

₹ 4,999 ~~₹ 5,999~~ 17% OFF

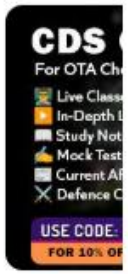

CDS Ex
Coachi

22 Cours

₹ 4,499

## Test series 07

View All

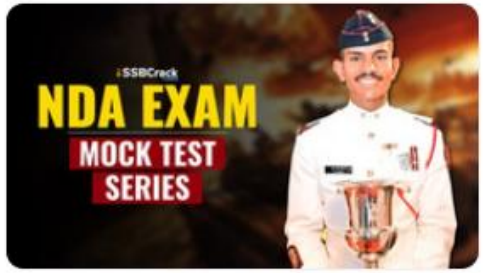


NDA Mock Test Series 2025

40 Tests

₹ 499 ~~₹ 999~~ 50% OFF

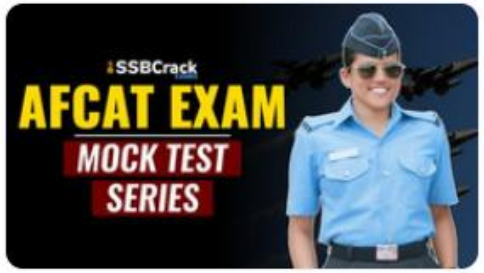


AFCAT Mock Test Series 2025

20 Tests

₹ 499 ~~₹ 999~~ 50% OFF

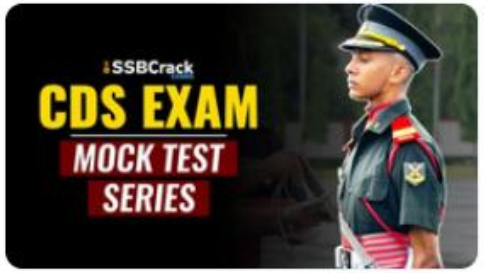


CDS Exam Mock Test Series 2025

30 Tests

₹ 499 ~~₹ 999~~ 50% OFF

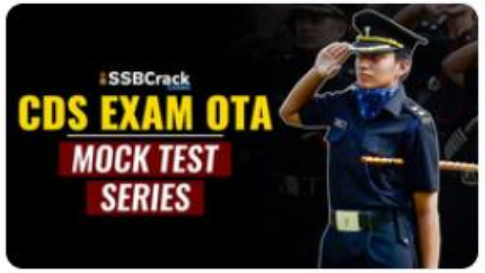


CDS OTA Exam Mock Test Series 2025

20 Tests

₹ 499 ~~₹ 999~~ 50% OFF

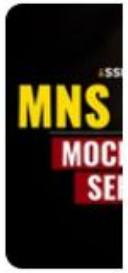

MNS M

20 Tests

₹ 499

SSBCrack EXAMS

# India's Most Popular Portal for Defence Exam Preparation

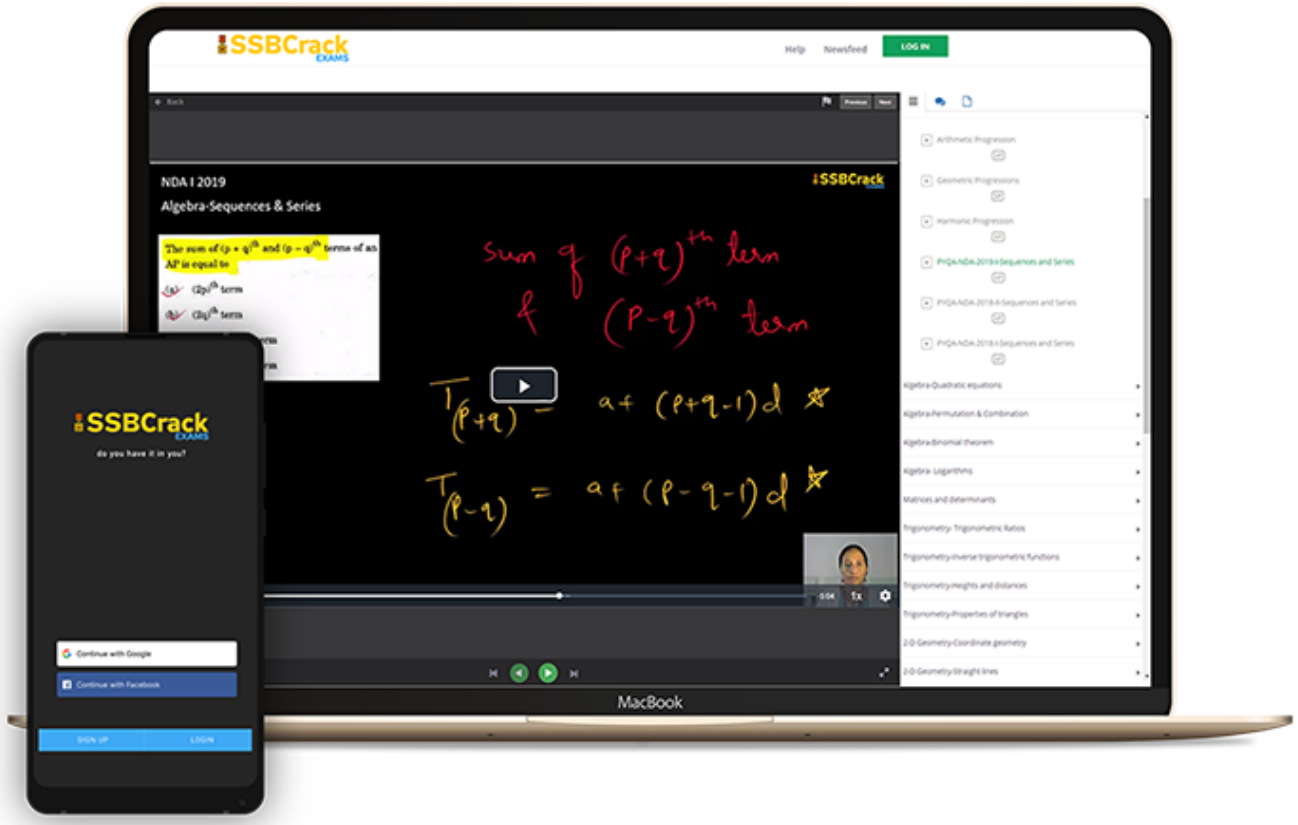

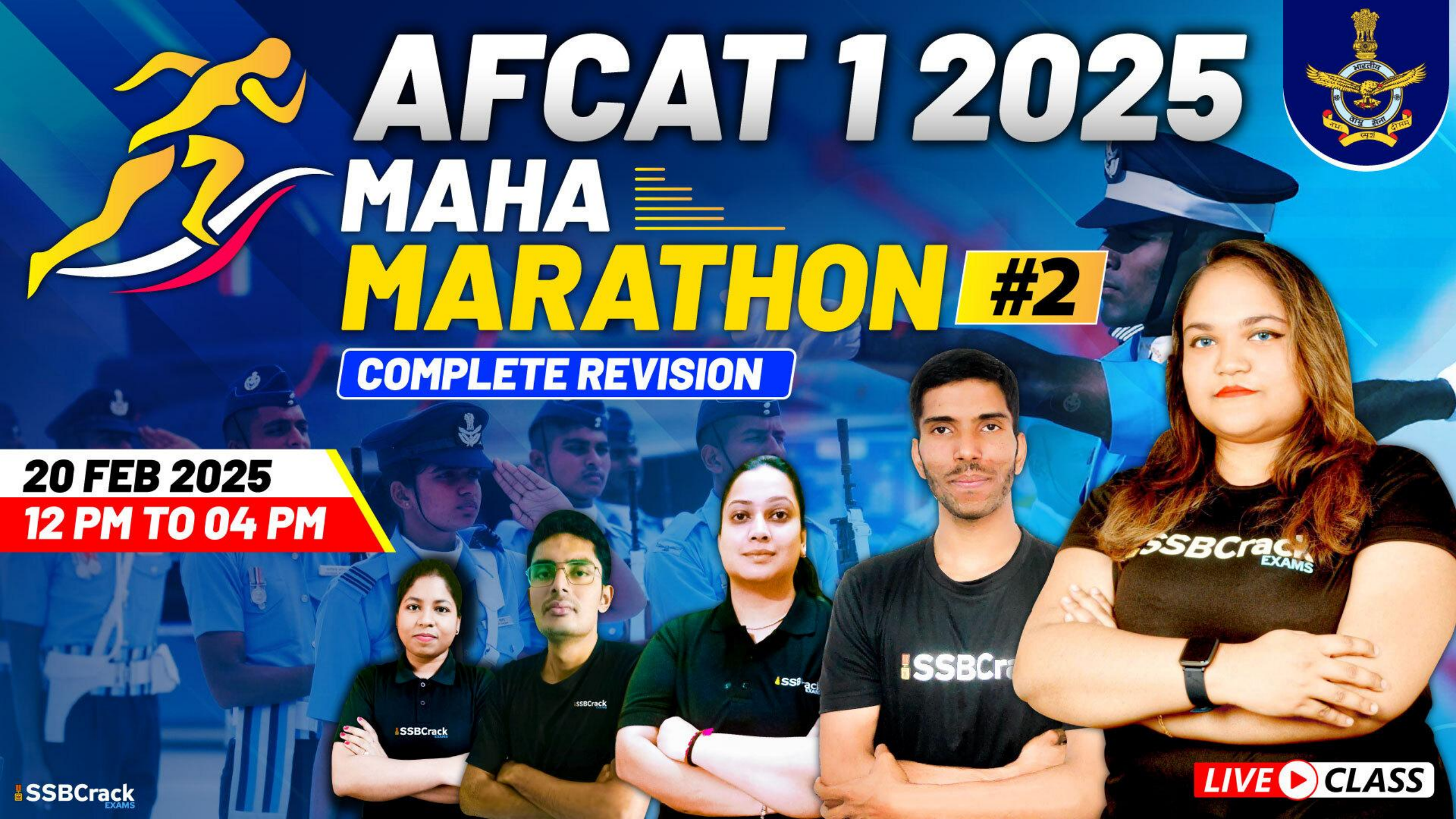

www.ssbcrackexams.com

**CODE: WARRIOR10**

get an extra 10% off on all courses

GET IT ON Google Play

Get it on Windows 10

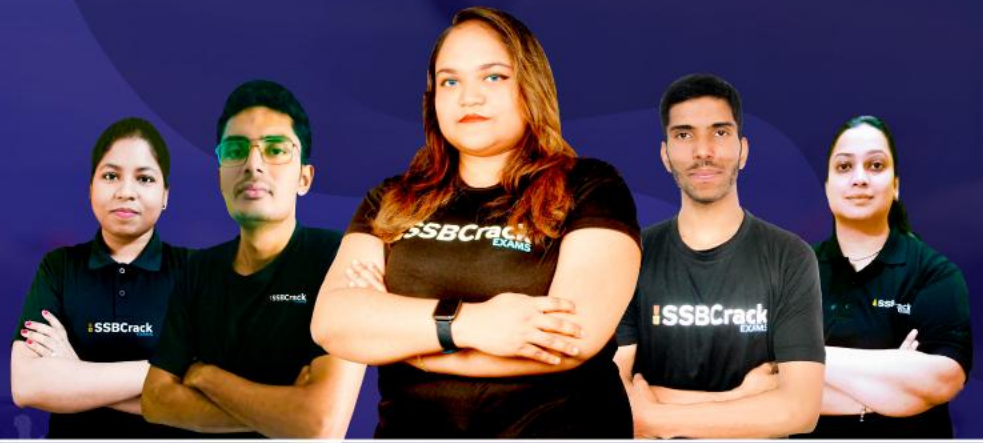

AFCAT 1 2025
MAHA
MARATHON #2
COMPLETE REVISION
20 FEB 2025
12 PM TO 04 PM
LIVE CLASS
SSBCrack EXAMS

# AFCAT 1 2025

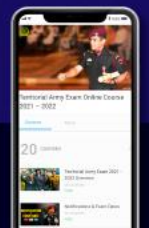

## MAHA MARATHON

19 TO 21 FEB 2025

**12 PM TO 01 PM**
MATHS - NAVJYOTI SIR

**01 PM TO 02 PM**
ENGLISH - ANURADHA MA'AM

**02 PM TO 03 PM**
REASONING - RUBY MA'AM

**03 PM TO 04 PM**
STATIC GK - DIVYANSHU SIR

CALL US: 080-69185400

GET IT ON Google Play | DOWNLOAD THE APP NOW

SSBCrack EXAMS

# AFCAT Exam Online Coaching 2025

AFCAT 2025: Live Classes In-Depth Lectures Study Notes Mock Tests Current Affairs Defence Current Affairs.

5.0 (147)

## Content 22

Search in bundle

FILTER BY TYPE

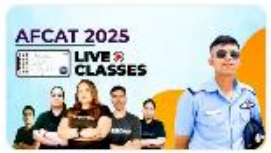


AFCAT 1 2025 Live Batch - 2

Course • 331 Lessons

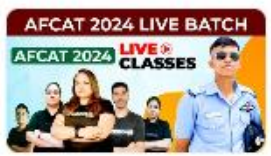


AFCAT 2 2024 Exam Answerkey | 09 - 11 Aug 2024 | Shift 1 & 2

Course • 228 Lessons 1 Trial

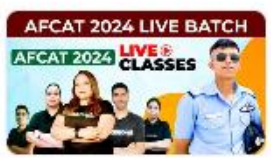


AFCAT 1 2024 Live Batch - 2

Course • 148 Lessons 2 Trials

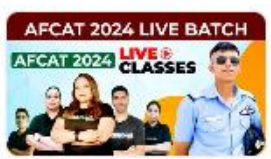


AFCAT 1 2024 Live Batch - 1

Course • 315 Lessons 1 Trial

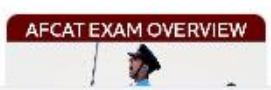


AFCAT Exam Overview

Course • 26 Lessons

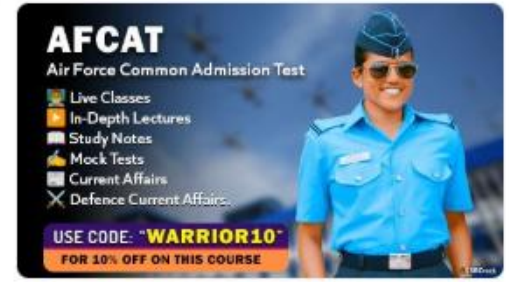


180 Days validity

₹ 4,999 ~~₹ 5,999~~ 17% OFF

BUY BUNDLE

START A FREE TRIAL

What's included

22 Courses

Other Pricing Plans

Validity 12 Months

365 Days Validity

Details

₹5,999 ~~₹7,999~~ 25% off

BUY NOW

## Bundles 13

View All

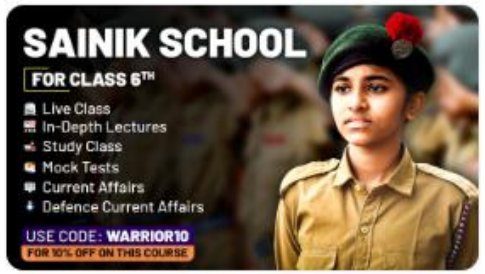


Sainik School Exam Course for Class 6

5 Courses

₹ 2,999 ~~₹ 5,999~~ 50% OFF

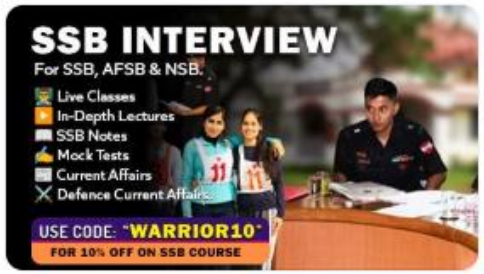


SSB Interview Online Coaching 2025

18 Courses

₹ 6,999 ~~₹ 9,999~~ 30% OFF

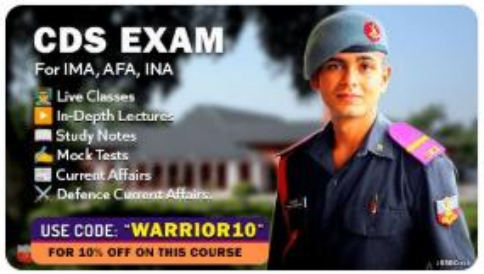


CDS Exam Online Coaching 2025

23 Courses

₹ 4,999 ~~₹ 5,999~~ 17% OFF

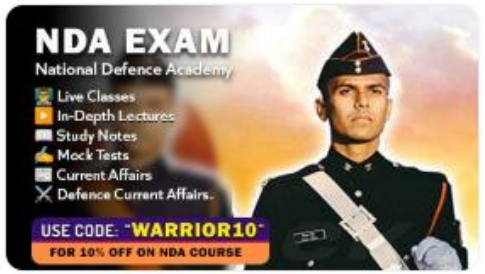


NDA Exam Online Coaching 2025

23 Courses

₹ 4,999 ~~₹ 5,999~~ 17% OFF

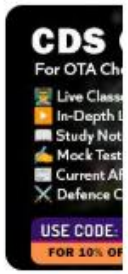

CDS Ex
Coachi

22 Cours

₹ 4,499

## Test series 07

View All

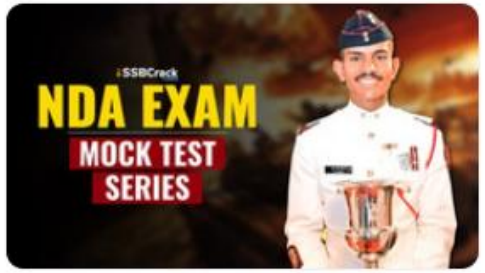


NDA Mock Test Series 2025

40 Tests

₹ 499 ~~₹ 999~~ 50% OFF

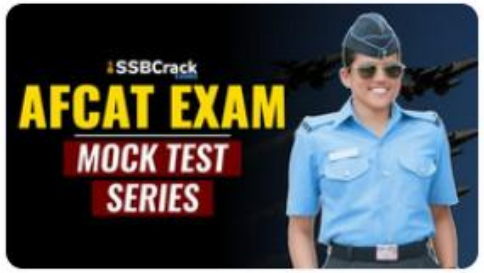


AFCAT Mock Test Series 2025

20 Tests

₹ 499 ~~₹ 999~~ 50% OFF

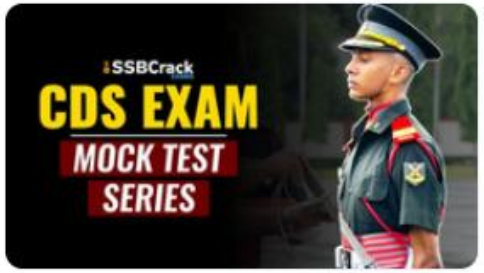


CDS Exam Mock Test Series 2025

30 Tests

₹ 499 ~~₹ 999~~ 50% OFF

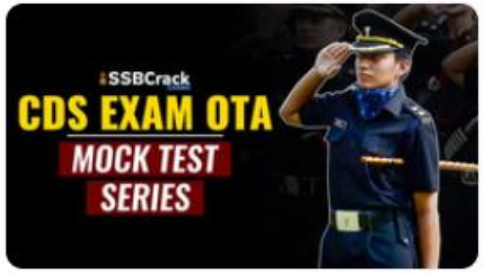


CDS OTA Exam Mock Test Series 2025

20 Tests

₹ 499 ~~₹ 999~~ 50% OFF

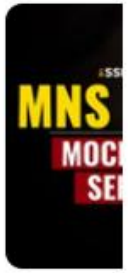

MNS M

20 Tests

₹ 499

SSBCrack EXAMS

# India's Most Popular Portal for Defence Exam Preparation

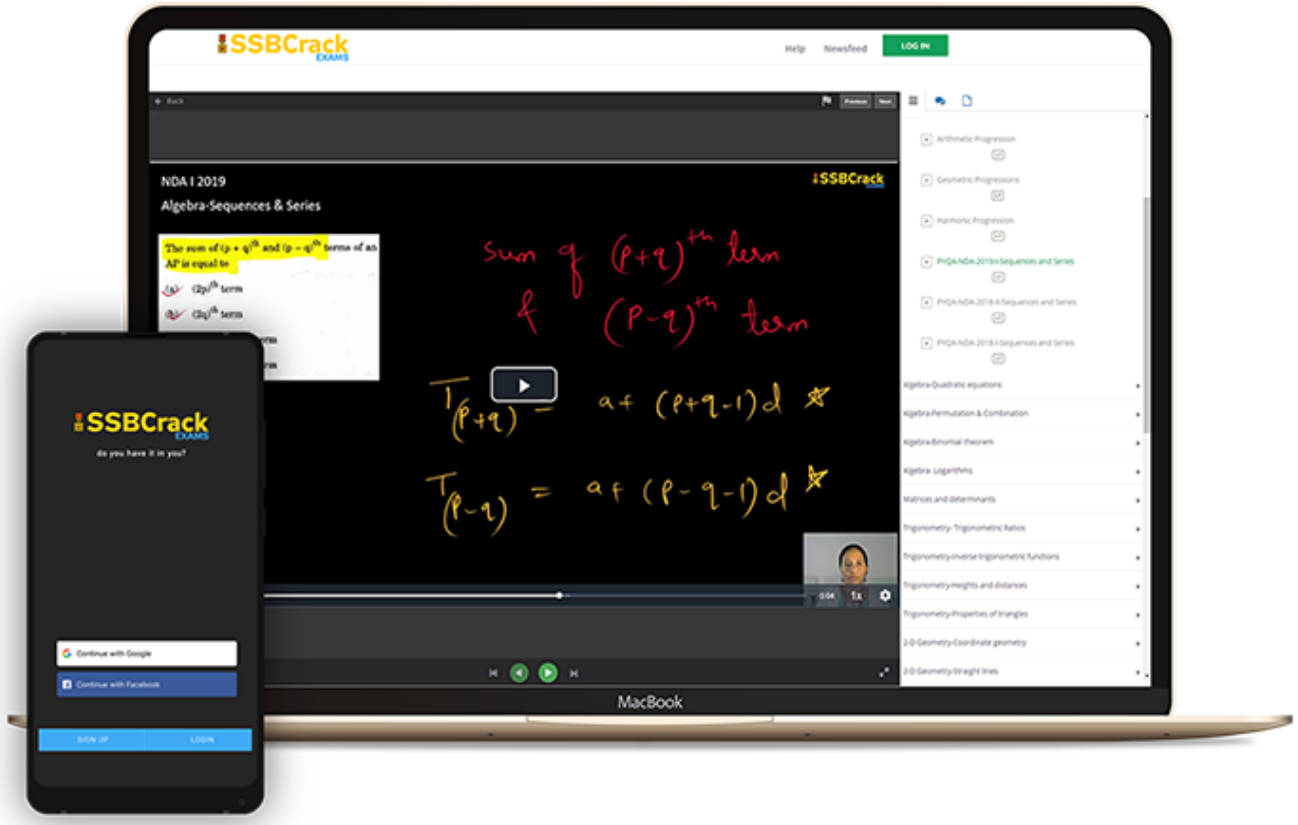


www.ssbcrackexams.com

**CODE: WARRIOR10**

get an extra 10% off on all courses

GET IT ON Google Play

Get it on Windows 10

SSBCrack EXAMS

# DIRECTIONS

**In the following question, out of the four alternatives, select the alternative which is the best substitute of the given phrase.**

SSBCrack EXAMS

**Q.** Making a long high-pitched cry for complaining about something is called –

(a) Rebel

(b) Whine

(c) Venial

(d) Illicit

0:20

SSBCrack EXAMS

**Q.** Making a long high-pitched cry for complaining about something is called –

(a) Rebel

(b) Whine

(c) Venial

(d) Illicit

**Ans. (b)**

SSBCrack EXAMS

**Q.** One who helps people is called –

(a) Tannery

(b) Veteran

(c) Samaritan

(d) Neigh

0:20

SSBCrack EXAMS

**Q.** One who helps people is called –

(a) Tannery

(b) Veteran

(c) Samaritan

(d) Neigh

**Ans. (c)**

SSBCrack EXAMS

**Q.** Actions that show great disrespect for a holy place or object is called –

(a) Theist

(b) Obituary

(c) Honk

(d) Sacrilege

0:20

SSBCrack EXAMS

**Q.** Actions that show great disrespect for a holy place or object is called –

(a) Theist

(b) Obituary

(c) Honk

(d) Sacrilege

**Ans. (d)**

SSBCrack EXAMS

**Q.** Using the same word is called –

(a) Turncoat

(b) Biped

(c) Verbatim

(d) Opaque

0:20

SSBCrack EXAMS

**Q.** Using the same word is called –

(a) Turncoat

(b) Biped

(c) Verbatim

(d) Opaque

**Ans. (c)**

SSBCrack EXAMS

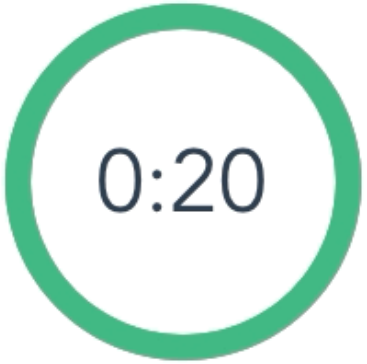

**Q.** One who damages other's property is called –

(a) Vandal

(b) Axiom

(c) Elegy

(d) Lynch

SSBCrack EXAMS

**Q.** One who damages other's property is called –

(a) Vandal

(b) Axiom

(c) Elegy

(d) Lynch

**Ans. (a)**

SSBCrack EXAMS

# DIRECTIONS

**Read the passage carefully and answer the questions given below.**

SSBCrack EXAMS

John had never thought much about the origin of wealth or inequalities in life. It was his firm belief that if this world was not good, the next would be good and this faith sustained him. He was not like some others whom he knew, who would sell their souls to the devil.

He always thought of God before doing anything. He lived the life of an honest man. He had not married, but did not desire another man's wife. He believed that women weakened men as was described in the story of Samson and Delilah.

SSBCrack EXAMS

**Q.** ‘‘To sell one’s soul to the devil’’ means

(a) suppressing one’s conscience

(b) giving up goodness in exchange for evil

(c) giving up one’s honesty for the sake of monetary benefits

(d) to sell oneself to earn livelihood

0:20

SSBCrack EXAMS

**Q.** ‘‘To sell one’s soul to the devil’’ means

(a) suppressing one’s conscience

(b) giving up goodness in exchange for evil

(c) giving up one’s honesty for the sake of monetary benefits

(d) to sell oneself to earn livelihood

**Ans. (c)**

SSBCrack EXAMS

**Q.** John thought that women weakened men because

(a) he thought that women were evil

(b) he believed that a woman was a fancy devil

(c) he thought that a woman would spoil his life

(d) he was convinced that what the story of Samson and Delilah illustrates is correct

0:20

SSBCrack EXAMS

**Q.** John thought that women weakened men because

(a) he thought that women were evil

(b) he believed that a woman was a fancy devil

(c) he thought that a woman would spoil his life

(d) he was convinced that what the story of Samson and Delilah illustrates is correct

**Ans. (d)**

SSBCrack EXAMS

**Q.** It was John's belief that

(a) one can be happy only by remaining a bachelor

(b) the world is a happy place

(c) there is no other world

(d) one must lead an honest life

0:20

SSBCrack EXAMS

**Q.** It was John's belief that

(a) one can be happy only by remaining a bachelor

(b) the world is a happy place

(c) there is no other world

(d) one must lead an honest life

**Ans. (d)**

SSBCrack EXAMS

**Q.** By not desiring another man's wife John showed that

(a) he wanted to get married

(b) he was a man of principles

(c) he felt sorry for other men

(d) he had no desire for another's wealth

0:20

SSBCrack EXAMS

**Q.** By not desiring another man's wife John showed that

(a) he wanted to get married

(b) he was a man of principles

(c) he felt sorry for other men

(d) he had no desire for another's wealth

**Ans. (b)**

SSBCrack EXAMS

**Q.** From the above passage we understand that John was

(a) not highly educated

(b) a man of simple faith

(c) a deeply pessimistic man

(d) a scholar of scriptures

0:20

SSBCrack EXAMS

**Q.** From the above passage we understand that John was

(a) not highly educated

(b) a man of simple faith

(c) a deeply pessimistic man

(d) a scholar of scriptures

**Ans. (b)**

SSBCrack EXAMS

# DIRECTIONS

**In the following passage some of the words have been left out. Read the passage carefully and choose the correct out of four alternatives.**

SSBCrack EXAMS

Perspiration is one of the ways (1) _____ keeping our body furnace (2) _____ a nice normal temperature. Actually (3) _____ body temperature is controlled by a centre in the brain (4) _____ as the thermostat. It (5) _____ of three parts: a control centre, a beating Centre, and a cooling centre.

1. (a) to (b) with (c) of (d) for

0:20

SSBCrack EXAMS

Perspiration is one of the ways (1) _____ keeping our body furnace (2) _____ a nice normal temperature. Actually (3) _____ body temperature is controlled by a centre in the brain (4) _____ as the thermostat. It (5) _____ of three parts: a control centre, a beating Centre, and a cooling centre.

1. (a) to (b) with (c) of (d) for

**Ans. (c)**

SSBCrack EXAMS

Perspiration is one of the ways (1) _____ keeping our body furnace (2) _____ a nice normal temperature. Actually (3) _____ body temperature is controlled by a centre in the brain (4) _____ as the thermostat. It (5) _____ of three parts: a control centre, a beating Centre, and a cooling centre.

2. (a) at (b) in (c) on (d) with

0:20

SSBCrack EXAMS

Perspiration is one of the ways (1) _____ keeping our body furnace (2) _____ a nice normal temperature. Actually (3) _____ body temperature is controlled by a centre in the brain (4) _____ as the thermostat. It (5) _____ of three parts: a control centre, a beating Centre, and a cooling centre.

2. (a) at (b) in (c) on (d) with

**Ans. (a)**

SSBCrack EXAMS

Perspiration is one of the ways (1) _____ keeping our body furnace (2) _____ a nice normal temperature. Actually (3) _____ body temperature is controlled by a centre in the brain (4) _____ as the thermostat. It (5) _____ of three parts: a control centre, a beating Centre, and a cooling centre.

3. (a) a (b) an (c) some (d) our

0:20

SSBCrack EXAMS

Perspiration is one of the ways (1) _____ keeping our body furnace (2) _____ a nice normal temperature. Actually (3) _____ body temperature is controlled by a centre in the brain (4) _____ as the thermostat. It (5) _____ of three parts: a control centre, a beating Centre, and a cooling centre.

3. (a) a (b) an (c) some (d) our

**Ans. (d)**

SSBCrack EXAMS

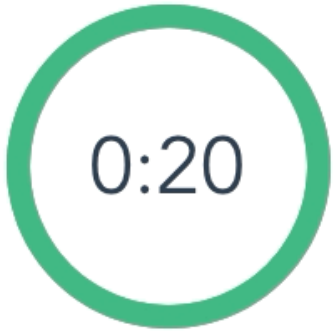

Perspiration is one of the ways (1) _____ keeping our body furnace (2) _____ a nice normal temperature. Actually (3) _____ body temperature is controlled by a centre in the brain (4) _____ as the thermostat. It (5) _____ of three parts: a control centre, a beating Centre, and a cooling centre.

4. (a) known (b) knew (c) knowing (d) is known

SSBCrack EXAMS

Perspiration is one of the ways (1) _____ keeping our body furnace (2) _____ a nice normal temperature. Actually (3) _____ body temperature is controlled by a centre in the brain (4) _____ as the thermostat. It (5) _____ of three parts: a control centre, a beating Centre, and a cooling centre.

4. (a) known (b) knew (c) knowing (d) is known

**Ans. (a)**

SSBCrack EXAMS

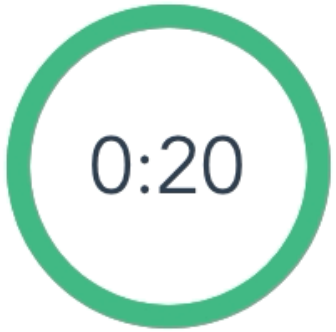

Perspiration is one of the ways (1) _____ keeping our body furnace (2) _____ a nice normal temperature. Actually (3) _____ body temperature is controlled by a centre in the brain (4) _____ as the thermostat. It (5) _____ of three parts: a control centre, a beating Centre, and a cooling centre.

5. (a) consist (b) consists (c) is consisting (d) consisted

SSBCrack EXAMS

Perspiration is one of the ways (1) _____ keeping our body furnace (2) _____ a nice normal temperature. Actually (3) _____ body temperature is controlled by a centre in the brain (4) _____ as the thermostat. It (5) _____ of three parts: a control centre, a beating Centre, and a cooling centre.

5. (a) consist (b) consists (c) is consisting (d) consisted

**Ans. (b)**

SSBCrack EXAMS

# DIRECTIONS

**In the following questions, the sentence given with blank to be filled in with an appropriate word. Select the correct alternative out of the four and indicate it by selecting the appropriate option.**

SSBCrack EXAMS

**Q.** It's a …… that young people are inspired by celebrities.

(a) Lie

(b) Myth

(c) Bluff

(d) Mistake

0:20

SSBCrack EXAMS

**Q.** It's a …… that young people are inspired by celebrities.

(a) Lie

(b) Myth

(c) Bluff

(d) Mistake

**Ans. (a)**

SSBCrack EXAMS

**Q.** He decided to ..... his matric examination in order to get a higher score.

(a) Redo

(b) Reappear

(c) Rewrite

(d) Remake

0:20

SSBCrack EXAMS

**Q.** He decided to …….. his matric examination in order to get a higher score.

(a) Redo

(b) Reappear

(c) Rewrite

(d) Remake

**Ans. (b)**

SSBCrack EXAMS

**Q.** The police pushed the people back to make …… for Prime Minister's car to pass.

(a) Passage

(b) Way

(c) Place

(d) Area

0:20

SSBCrack EXAMS

**Q.** The police pushed the people back to make …… for Prime Minister's car to pass.

(a) Passage

(b) Way

(c) Place

(d) Area

**Ans. (b)**

SSBCrack EXAMS

**Q.** The Greenland ice sheet is ..... at the rate of about 12 cubic miles a year.

(a) Smelting

(b) Condensing

(c) Melting

(d) Freezing

0:20

SSBCrack EXAMS

**Q.** The Greenland ice sheet is …….. at the rate of about 12 cubic miles a year.

(a) Smelting

(b) Condensing

(c) Melting

(d) Freezing

**Ans. (c)**

SSBCrack EXAMS

**Q.** The …….. crowd gave the victorious team a tumultuous welcome.

(a) Jubilant

(b) Troublesome

(c) Noisy

(d) Arrogant

0:20

SSBCrack EXAMS

**Q.** The …….. crowd gave the victorious team a tumultuous welcome.

(a) Jubilant

(b) Troublesome

(c) Noisy

(d) Arrogant

**Ans. (a)**

SSBCrack EXAMS

# DIRECTIONS

**Choose the alternative which best expresses the meaning of the Idiom/ Phrase that is your answer.**

SSBCrack EXAMS

**Q.** Hang together

(a) confirm each other

(b) live together

(c) hang with each other

(d) go together

0:20

SSBCrack EXAMS

**Q.** Hang together

(a) confirm each other

(b) live together

(c) hang with each other

(d) go together

**Ans. (a)**

SSBCrack EXAMS

**Q.** Hard boiled

(a) boiled hard

(b) extremely hot

(c) Hardened

(d) hardly boiled

0:20

SSBCrack EXAMS

**Q.** Hard boiled

(a) boiled hard

(b) extremely hot

(c) Hardened

(d) hardly boiled

**Ans. (c)**

SSBCrack EXAMS

**Q.** Get cold feet

(a) to run for life

(b) to get cold

(c) to be afraid

(d) to become discourteous

0:20

SSBCrack EXAMS

**Q.** Get cold feet

(a) to run for life

(b) to get cold

(c) to be afraid

(d) to become discourteous

**Ans. (c)**

SSBCrack EXAMS

**Q.** Make no bones about

(a) to make no effort

(b) to admit something readily

(c) to make fuss about

(d) to create no hindrance

0:20

SSBCrack EXAMS

**Q.** Make no bones about

(a) to make no effort

(b) to admit something readily

(c) to make fuss about

(d) to create no hindrance

**Ans. (b)**

SSBCrack EXAMS

**Q.** Turn out crabs

(a) end in failure

(b) to be successful

(c) to bring up crabs

(d) to be victorious

0:20

SSBCrack EXAMS

**Q.** Turn out crabs

(a) end in failure

(b) to be successful

(c) to bring up crabs

(d) to be victorious

**Ans. (a)**

SSBCrack EXAMS

# DIRECTIONS

**In the following questions, choose the correct antonym.**

SSBCrack EXAMS

**Q.** Abash

(a) Beneficent

(b) Erotic

(c) Clamorous

(d) Encourage

0:20

SSBCrack EXAMS

**Q.** Abash

(a) Beneficent

(b) Erotic

(c) Clamorous

(d) Encourage

**Ans. (d)**

SSBCrack EXAMS

**Q.** Abate

(a) Disguise

(b) Aggravate

(c) Fascinate

(d) Agitation

0:20

SSBCrack EXAMS

**Q.** Abate

(a) Disguise

(b) Aggravate

(c) Fascinate

(d) Agitation

**Ans. (d)**

SSBCrack EXAMS

**Q.** Abettor

(a) Enemy

(b) Taint

(c) Severe

(d) Calamity

0:20

SSBCrack EXAMS

**Q.** Abettor

(a) Enemy

(b) Taint

(c) Severe

(d) Calamity

**Ans. (a)**

SSBCrack EXAMS

**Q.** Abject

(a) Fascinate

(b) Mimicry

(c) Exalted

(d) Equal

0:20

SSBCrack EXAMS

**Q.** Abject

(a) Fascinate

(b) Mimicry

(c) Exalted

(d) Equal

**Ans. (c)**

SSBCrack EXAMS

**Q.** Abjure

(a) Agitation

(b) Approve

(c) Loud

(d) Considerate

0:20

SSBCrack EXAMS

**Q.** Abjure

(a) Agitation

(b) Approve

(c) Loud

(d) Considerate

**Ans. (b)**

SSBCrack EXAMS

# DIRECTIONS

**In each of the question part, find out which part has an error. If there is no mistake, the answer is 'No error'.**

SSBCrack EXAMS

**Q.** This town has an ancient temple (A)/ and beautiful waterfall (B)/ so many tourists come here. (C)/ No error (D)

0:20

SSBCrack EXAMS

**Q.** This town has an ancient temple (A)/ and beautiful waterfall (B)/ so many tourists come here. (C)/ No error (D)

**Ans. (B)**

SSBCrack EXAMS

**Q.** All the furnitures (A)/ has been replaced (B)/ by the landlord. (C)/ No error (D)

0:20

SSBCrack EXAMS

**Q.** All the furnitures (A)/ has been replaced (B)/ by the landlord. (C)/ No error (D)

**Ans. (A)**

SSBCrack EXAMS

**Q.** He only plays a subsidiary (A)/ role in the management (B)/ of this organization. (C)/ No error (D)

0:20

SSBCrack EXAMS

**Q.** He only plays a subsidiary (A)/ role in the management (B)/ of this organization. (C)/ No error (D)

**Ans. (D)**

SSBCrack EXAMS

**Q.** It was like (A)/ reading a (B)/ open book. (C)/ No error (D)

0:20

SSBCrack EXAMS

**Q.** It was like (A)/ reading a (B)/ open book. (C)/ No error (D)

**Ans. (B)**

SSBCrack EXAMS

**Q.** The plane was too (A)/ far away that it was (B)/ just a dot in the sky. (C)/ No error (D)

0:20

SSBCrack EXAMS

**Q.** The plane was too (A)/ far away that it was (B)/ just a dot in the sky. (C)/ No error (D)

**Ans. (A)**

SSBCrack EXAMS

# DIRECTIONS

**In the following questions, choose the correct synonym.**

SSBCrack EXAMS

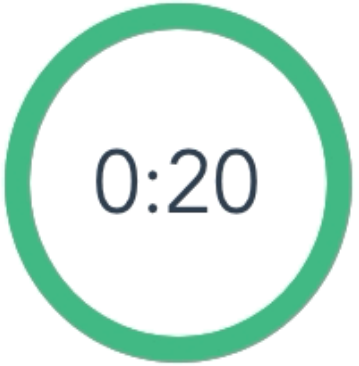

**Q.** Zealot

(a) Repudiate

(b) Traitor

(c) Destitute

(d) Heedless

SSBCrack EXAMS

**Q.** Zealot

(a) Repudiate

(b) Traitor

(c) Destitute

(d) Heedless

**Ans. (b)**

SSBCrack EXAMS

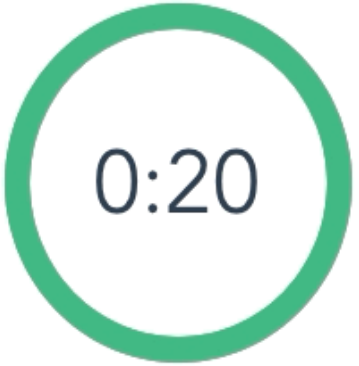

**Q.** Zest

(a) Fictitious

(b) Allow

(c) Strong

(d) Flavour

SSBCrack EXAMS

**Q.** Zest

(a) Fictitious

(b) Allow

(c) Strong

(d) Flavour

**Ans. (d)**

SSBCrack EXAMS

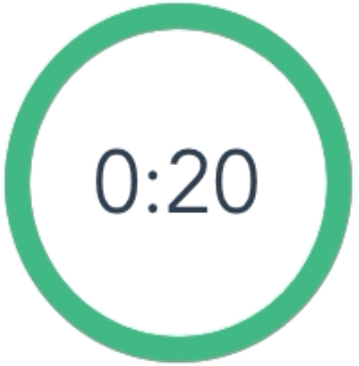

**Q.** Zenith

(a) Climax

(b) Persuade

(c) Calm

(d) Bombastic

SSBCrack EXAMS

**Q.** Zenith

(a) Climax

(b) Persuade

(c) Calm

(d) Bombastic

**Ans. (a)**

SSBCrack EXAMS

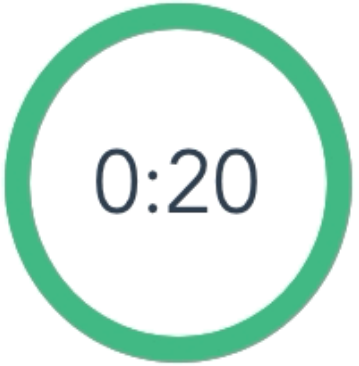

**Q.** Zeal

(a) Bright

(b) Defend

(c) Enthusiasm

(d) Weakness

SSBCrack EXAMS

**Q.** Zeal

(a) Bright

(b) Defend

(c) Enthusiasm

(d) Weakness

**Ans. (c)**

SSBCrack EXAMS

**Q.** Yoke

(a) Comfort

(b) Strengthen

(c) Proper

(d) Bond

0:20

SSBCrack EXAMS

**Q.** Yoke

(a) Comfort

(b) Strengthen

(c) Proper

(d) Bond

**Ans. (d)**

SSBCrack EXAMS

# SSB Interview Online Coaching 2025

SSB Interview: Live Classes In-Depth Lectures SSB Notes Mock Tests Current Affairs Defence Current Affairs.

5.0 (253)

## Content 18

Search in bundle

FILTER BY TYPE

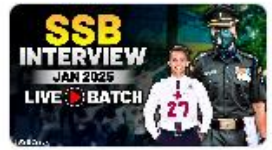


SSB Live Batch January 2025

Course • 969 Lessons 11 Trials

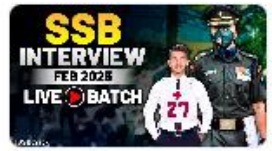


SSB Live Batch February 2025 - Enroll Now

Course • 1 Lessons 1 Trial

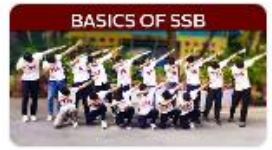


Basics of SSB Interview

Course • 68 Lessons

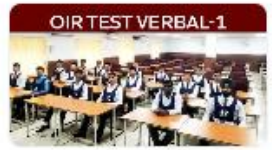


OIR Test - Verbal Reasoning - Part 1

Course • 618 Lessons

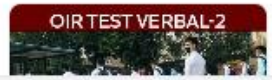


OIR Test - Verbal Reasoning - Part 2

Course • 401 Lessons

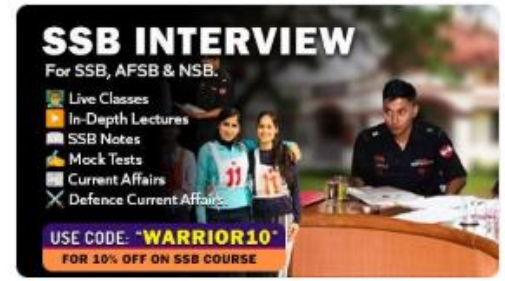


365 Days validity

₹ 6,999 ~~₹ 9,999~~ 30% OFF

BUY BUNDLE START A FREE TRIAL

What's included

18 Courses

Other Pricing Plans

Validity 30 Days

Details

30 Days Validity

₹4,999 ~~₹5,999~~ 17% off

BUY NOW

SSBCrack EXAMS

# AFCAT Exam Online Coaching 2025

AFCAT 2025: Live Classes In-Depth Lectures Study Notes Mock Tests Current Affairs Defence Current Affairs.

5.0 (147)

## Content 22

Search in bundle

FILTER BY TYPE

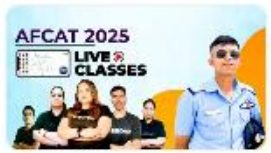

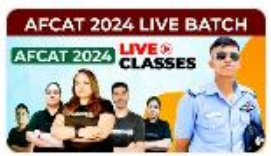

AFCAT 1 2025 Live Batch - 2

Course • 331 Lessons

AFCAT 2 2024 Exam Answerkey | 09 - 11 Aug 2024 | Shift 1 & 2

Course • 228 Lessons 1 Trial

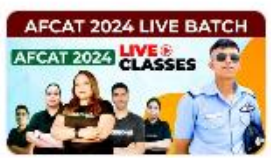


AFCAT 1 2024 Live Batch - 2

Course • 148 Lessons 2 Trials

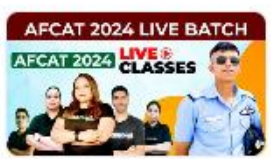


AFCAT 1 2024 Live Batch - 1

Course • 315 Lessons 1 Trial

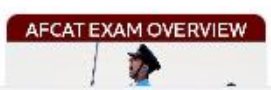


AFCAT Exam Overview

Course • 26 Lessons

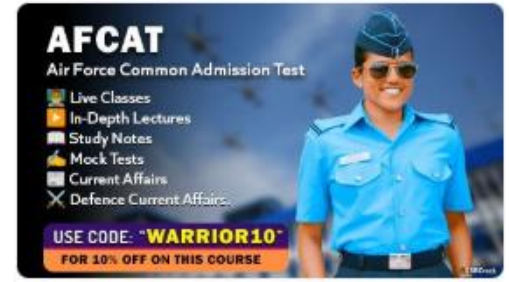


180 Days validity

₹ 4,999 ~~₹ 5,999~~ 17% OFF

BUY BUNDLE

START A FREE TRIAL

What's included

22 Courses

Other Pricing Plans

Validity 12 Months

365 Days Validity

Details

₹5,999 ~~₹7,999~~ 25% off

BUY NOW

## Bundles 13

View All

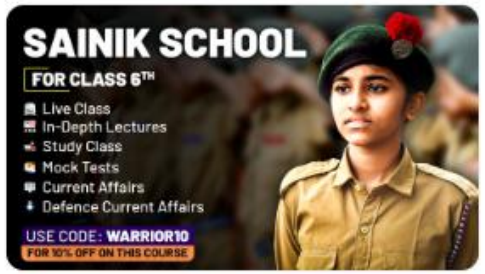


Sainik School Exam Course for Class 6

5 Courses

₹ 2,999 ~~₹ 5,999~~ 50% OFF

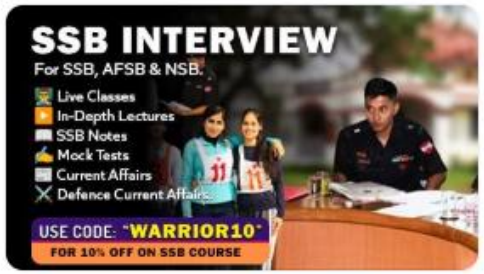


SSB Interview Online Coaching 2025

18 Courses

₹ 6,999 ~~₹ 9,999~~ 30% OFF

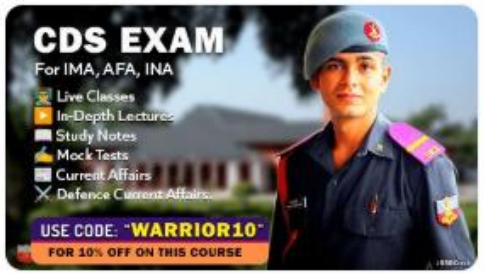


CDS Exam Online Coaching 2025

23 Courses

₹ 4,999 ~~₹ 5,999~~ 17% OFF

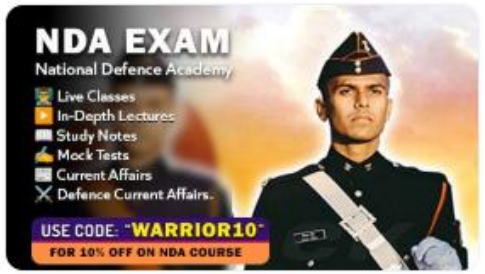


NDA Exam Online Coaching 2025

23 Courses

₹ 4,999 ~~₹ 5,999~~ 17% OFF

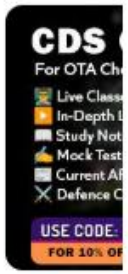

CDS Ex
Coachi

22 Cours

₹ 4,499

## Test series 07

View All

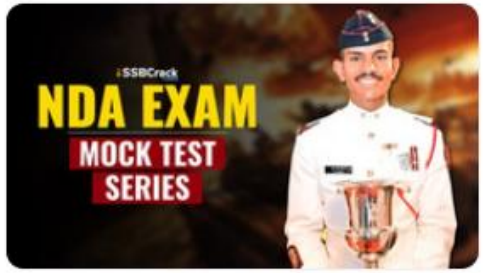


NDA Mock Test Series 2025

40 Tests

₹ 499 ~~₹ 999~~ 50% OFF

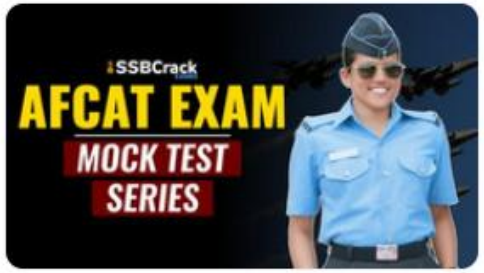


AFCAT Mock Test Series 2025

20 Tests

₹ 499 ~~₹ 999~~ 50% OFF

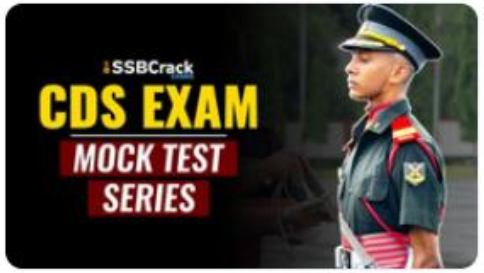


CDS Exam Mock Test Series 2025

30 Tests

₹ 499 ~~₹ 999~~ 50% OFF

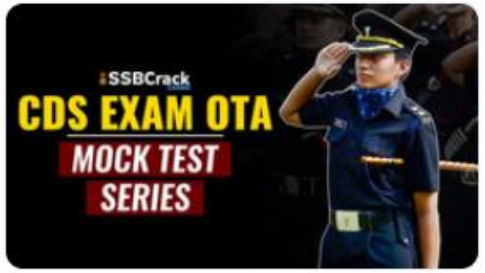


CDS OTA Exam Mock Test Series 2025

20 Tests

₹ 499 ~~₹ 999~~ 50% OFF

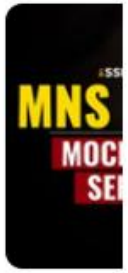

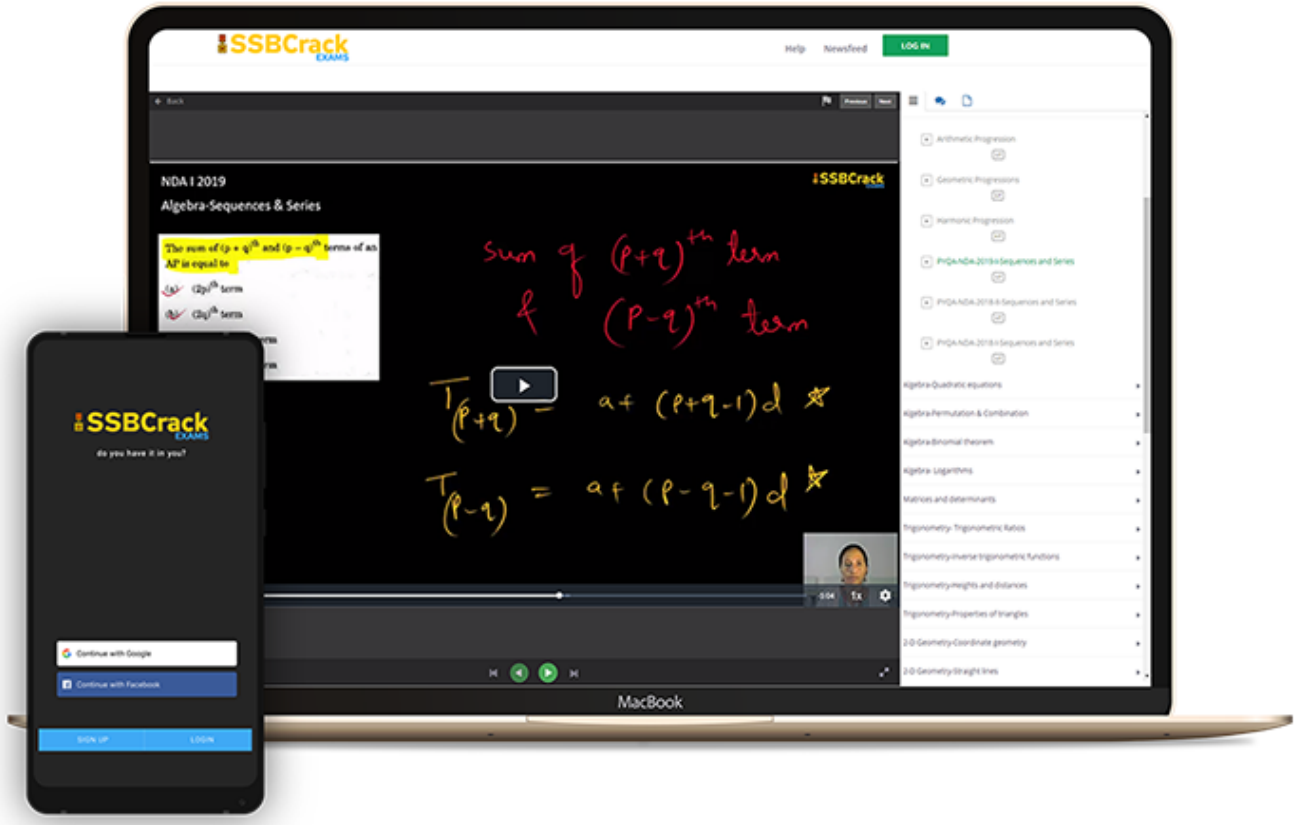

MNS M

20 Tests

₹ 499

SSBCrack EXAMS

# India's Most Popular Portal for Defence Exam Preparation

www.ssbcrackexams.com

**CODE: WARRIOR10**

get an extra 10% off on all courses

GET IT ON Google Play

Get it on Windows 10

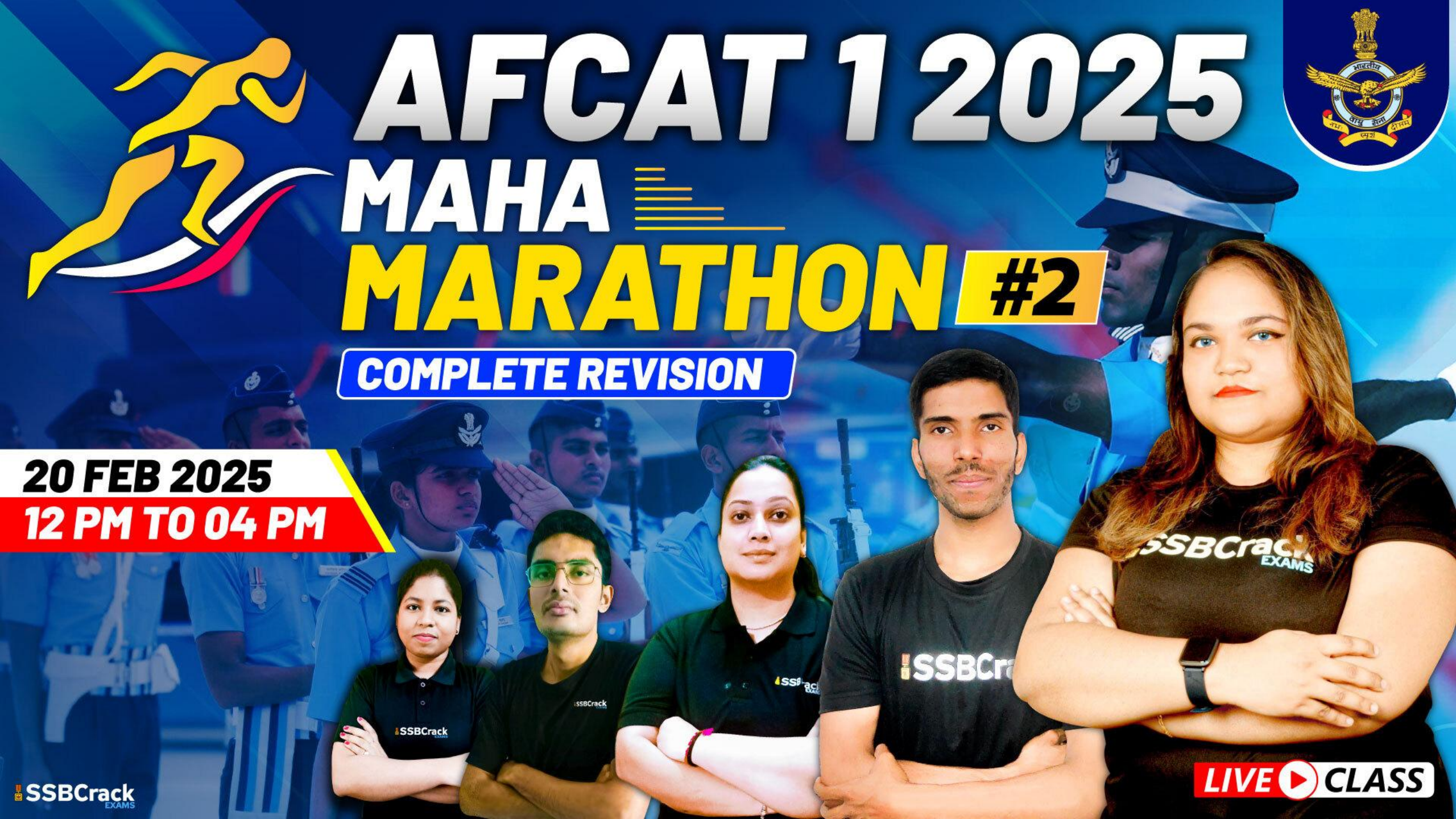

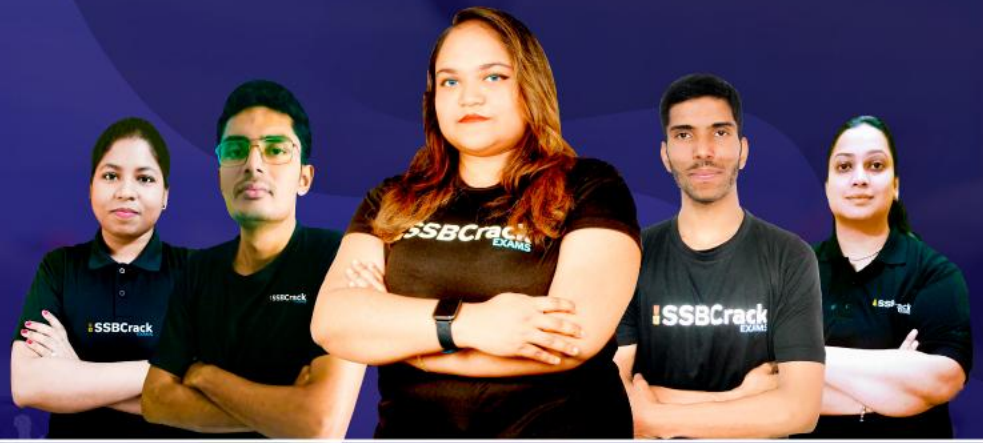

AFCAT 1 2025
MAHA
MARATHON #2
COMPLETE REVISION
20 FEB 2025
12 PM TO 04 PM
LIVE CLASS
SSBCrack EXAMS

# AFCAT 1 2025

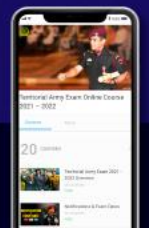

## MAHA MARATHON

19 TO 21 FEB 2025

**12 PM TO 01 PM**
MATHS - NAVJYOTI SIR

**01 PM TO 02 PM**
ENGLISH - ANURADHA MA'AM

**02 PM TO 03 PM**
REASONING - RUBY MA'AM

**03 PM TO 04 PM**
STATIC GK - DIVYANSHU SIR

CALL US: 080-69185400

GET IT ON Google Play | DOWNLOAD THE APP NOW

## Problem Figures

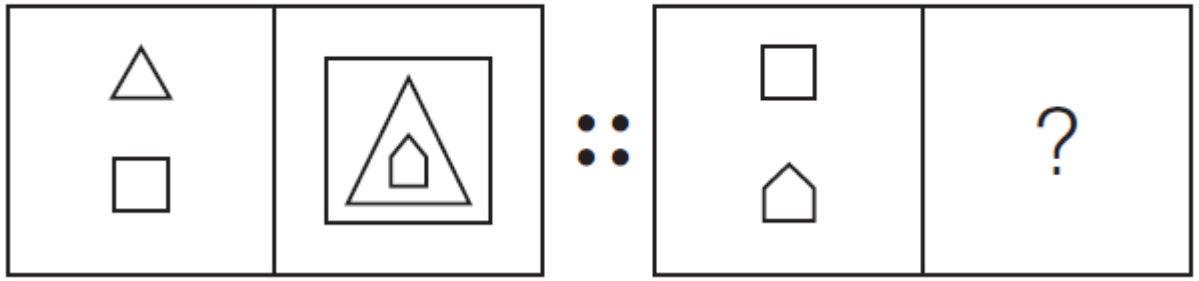

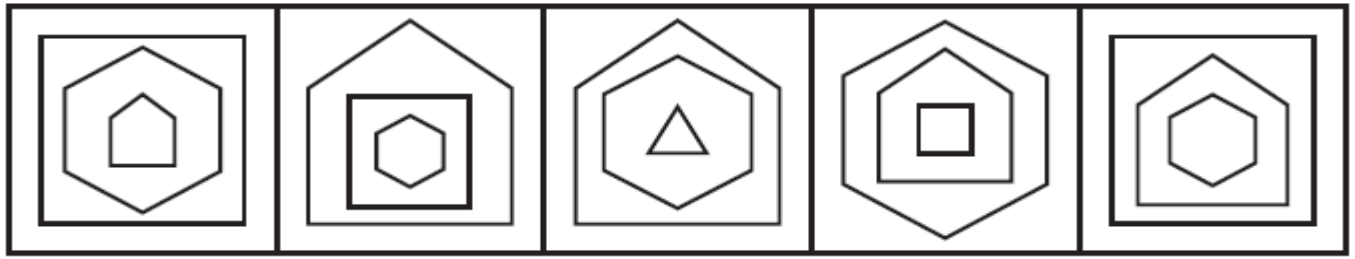

## Answer Figures

(a) (b) (c) (d) (e)

## Problem Figures

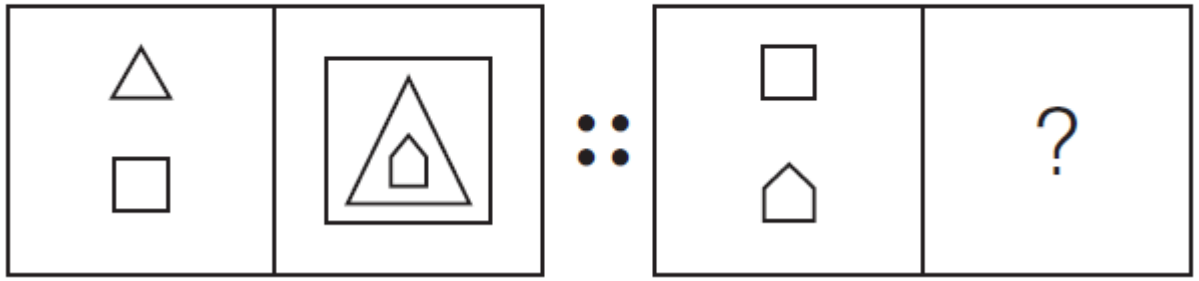

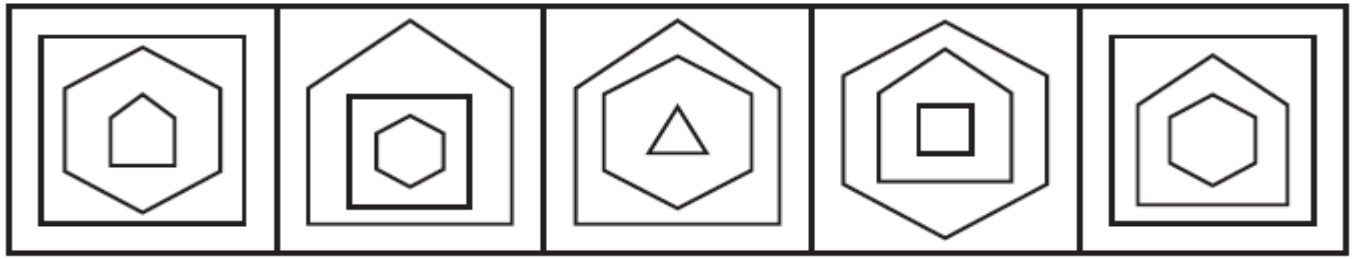

## Answer Figures

(a) (b) (c) (d) (e)

**Ans: (b)**

## Problem Figures

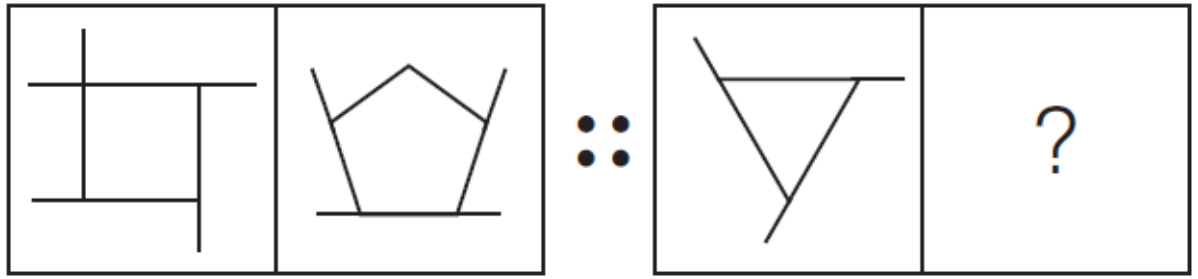

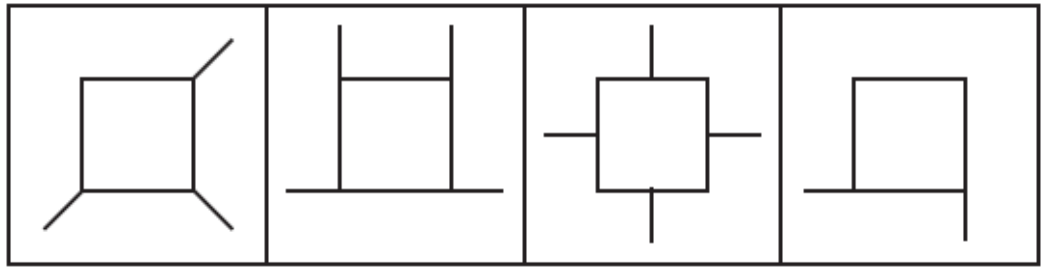

## Answer Figures

(a) (b) (c) (d)

## Problem Figures

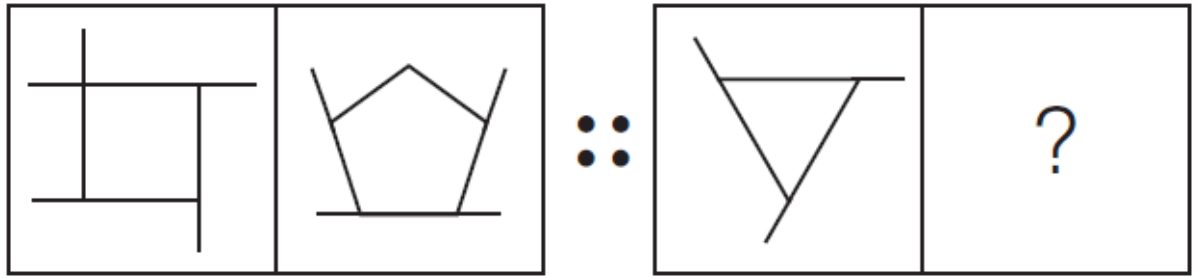

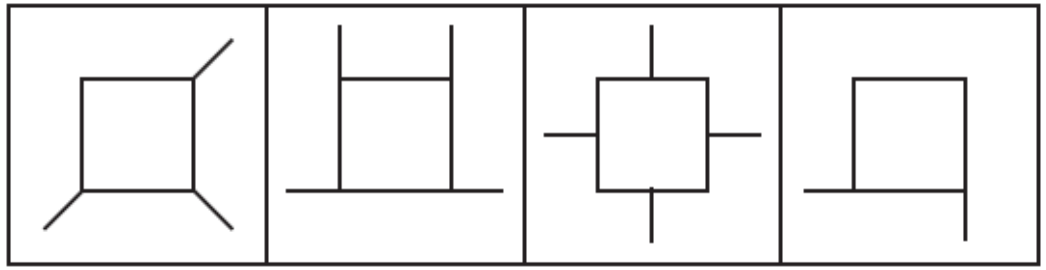

## Answer Figures

(a) (b) (c) (d)

**Ans: (d)**

SSBCrack EXAMS

Q) **Statements** Some dogs are cats.
All cats are pigs.

**Conclusions** I. Some cats are dogs.
II. Some dogs are pigs.

(a) Only Conclusion I follows
(b) Only Conclusion II follows
(c) Either Conclusion I or II follows
(d) Both Conclusions I and II follow

SSBCrack EXAMS

Q) **Statements** Some dogs are cats.
All cats are pigs.

**Conclusions** I. Some cats are dogs.
II. Some dogs are pigs.

(a) Only Conclusion I follows
(b) Only Conclusion II follows
(c) Either Conclusion I or II follows
(d) Both Conclusions I and II follow

**Ans: (d)**

SSBCrack EXAMS

Q) **Statements:**

All shirts are skirts.

No skirt is top.

All tops are kurta.

**Conclusions:**

**I.** All shirts are kurta

**II.** Some kurta are skirts.

**Give answer**

(a) If only conclusion I follows.

(b) If only conclusion II follows.

(c) If either conclusion I or II follows.

(d) If neither conclusion I nor II follows.

SSBCrack EXAMS

Q) **Statements:**

All shirts are skirts.

No skirt is top.

All tops are kurta.

**Conclusions:**

**I.** All shirts are kurta

**II.** Some kurta are skirts.

**Give answer**

(a) If only conclusion I follows.

(b) If only conclusion II follows.

(c) If either conclusion I or II follows.

(d) If neither conclusion I nor II follows.

**Ans: (d)**

SSBCrack EXAMS

Q) **Statements:**

Some teachers are philosophers.

Some philosophers are writers.

**Conclusions:**

I. Some writers are teachers.

II. No writer is a teacher.

(a) Only conclusion II follows

(b) Either conclusion I or II follows

(c) Neither conclusion I nor II follows

(d) Only conclusion I follows

SSBCrack EXAMS

Q) **Statements:**

Some teachers are philosophers.

Some philosophers are writers.

**Conclusions:**

I. Some writers are teachers.

II. No writer is a teacher.

(a) Only conclusion II follows

(b) Either conclusion I or II follows

(c) Neither conclusion I nor II follows

(d) Only conclusion I follows

**Ans: (b)**

SSBCrack EXAMS

Q) Read all the conclusions and then decide which of the given conclusions logically follows from the given statements disregarding commonly known facts.

(a) If only conclusion I follows.

(b) If only conclusion II follows.

(c) If either conclusion I or II follows.

(d) If both conclusions I and II follow.

**Statements:**

Some Noise are steel

No steel is Blood

Some steel is Free

**Conclusion:**

I: Some noise are not Blood

II: All Blood is noise

SSBCrack EXAMS

Q) Read all the conclusions and then decide which of the given conclusions logically follows from the given statements disregarding commonly known facts.

(a) If only conclusion I follows.

(b) If only conclusion II follows.

(c) If either conclusion I or II follows.

(d) If both conclusions I and II follow.

**Statements:**

Some Noise are steel

No steel is Blood

Some steel is Free

**Conclusion:**

I: Some noise are not Blood

II: All Blood is noise

**Ans: (a)**

SSBCrack EXAMS

Q) **Statements** All desks are benches.
No bench is a chair.
All chairs are roads.

**Conclusions** I. Some roads are chairs.
II. No chair is a desk.

(a) Only conclusion I is true
(b) Neither conclusion I nor II is true
(c) Only conclusion II is true
(d) Both conclusions I and II are true

SSBCrack EXAMS

Q) **Statements** All desks are benches.
No bench is a chair.
All chairs are roads.

**Conclusions** I. Some roads are chairs.
II. No chair is a desk.

(a) Only conclusion I is true
(b) Neither conclusion I nor II is true
(c) Only conclusion II is true
(d) Both conclusions I and II are true

**Ans: (d)**

SSBCrack EXAMS

Q) **Statements** All forces are energies.
All energies are powers.
No power is heat.

**Conclusions** I. Some forces are definitely not powers.
II. No heat is force.

(a) Only conclusion I is true
(b) Neither conclusion I nor II is true
(c) Only conclusion II is true
(d) Both conclusions I and II are true

SSBCrack EXAMS

Q) **Statements** All forces are energies.
All energies are powers.
No power is heat.

**Conclusions** I. Some forces are definitely not powers.
II. No heat is force.

(a) Only conclusion I is true
(b) Neither conclusion I nor II is true
(c) Only conclusion II is true
(d) Both conclusions I and II are true

**Ans: (c)**

## Problem Figures

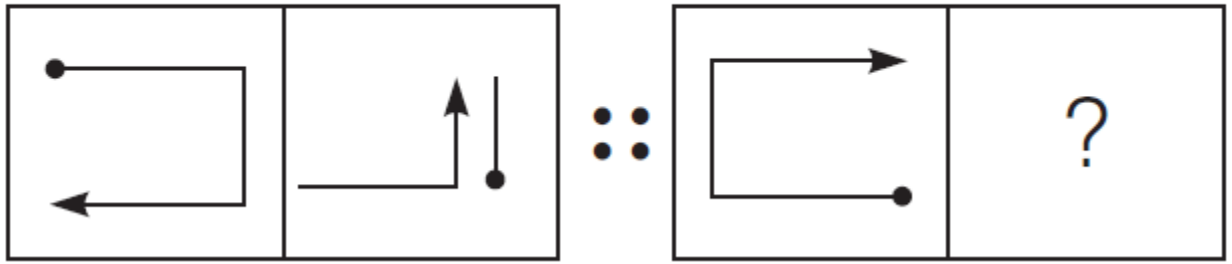


## Answer Figures

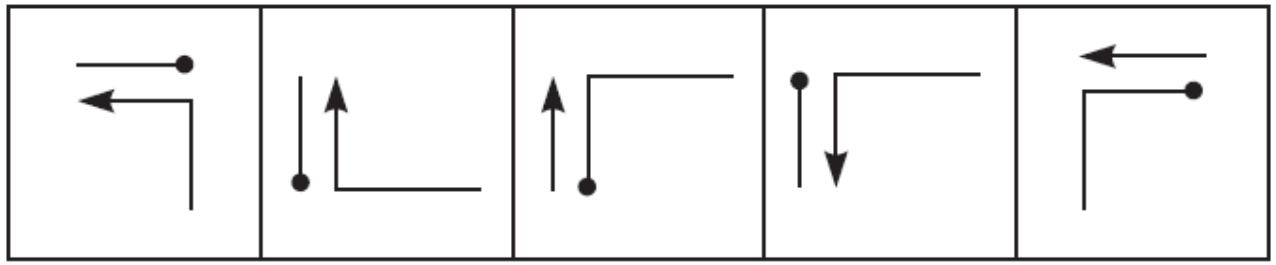

(a) (b) (c) (d) (e)

## Problem Figures

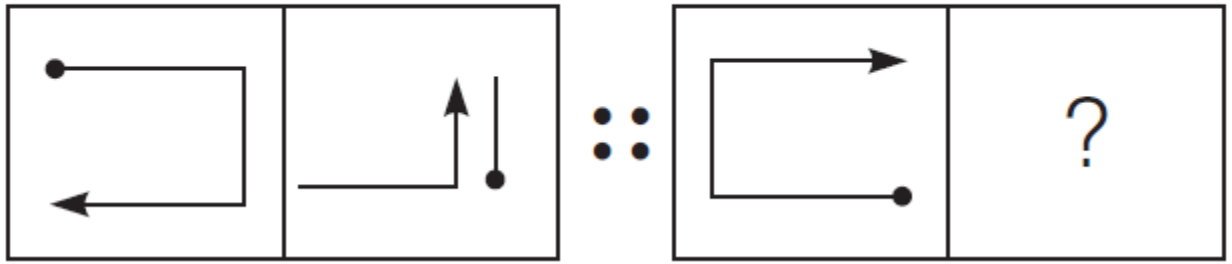


## Answer Figures

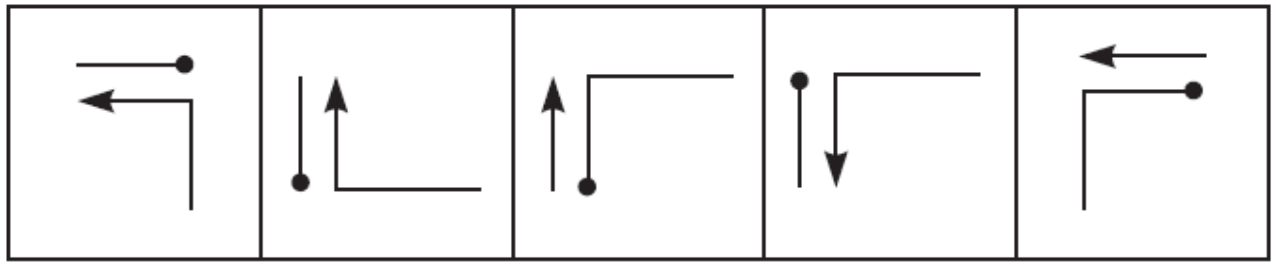

(a) (b) (c) (d) (e)

**Ans: (d)**

Q) **Question Figure:**

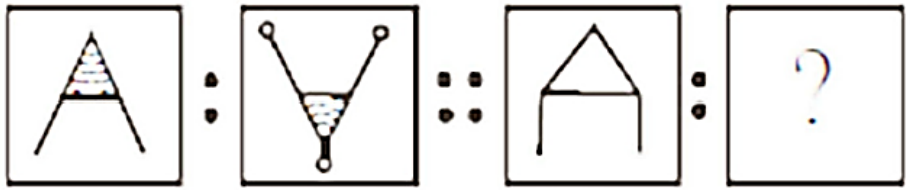

**Answer Figure:**

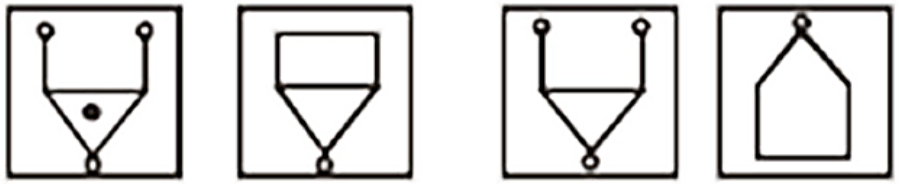

(a) (b) (c) (d)

Q) **Question Figure:**

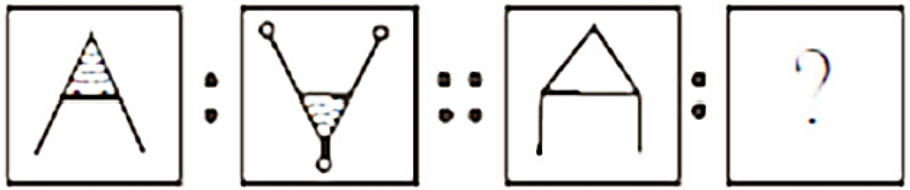

**Answer Figure:**

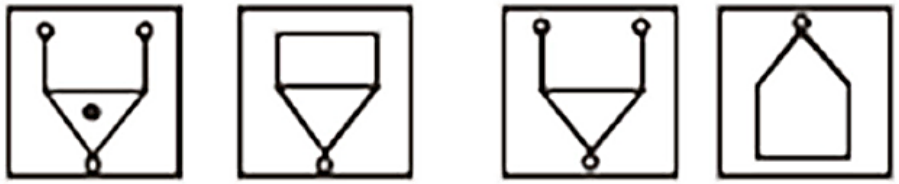

(a) (b) (c) (d)

**Ans: (c)**

Q) **Question Figure:**

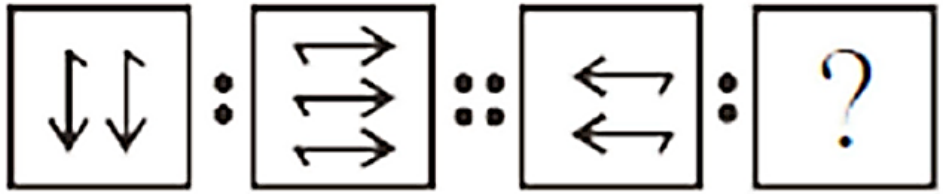

**Answer Figure:**

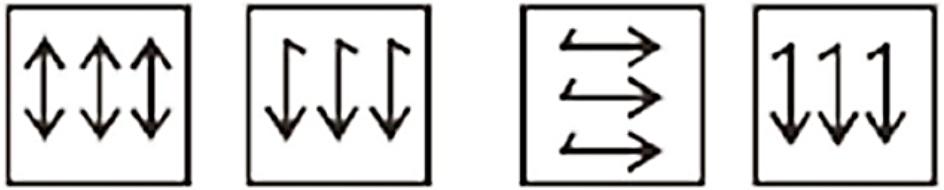

(a) (b) (c) (d)

Q) **Question Figure:**

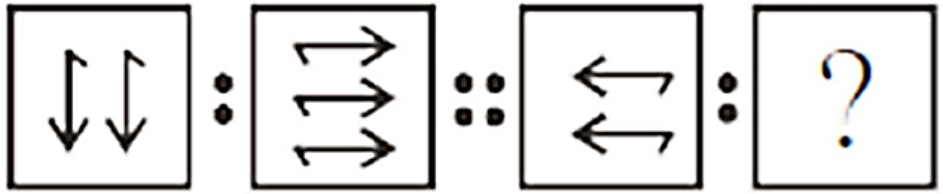

**Answer Figure:**

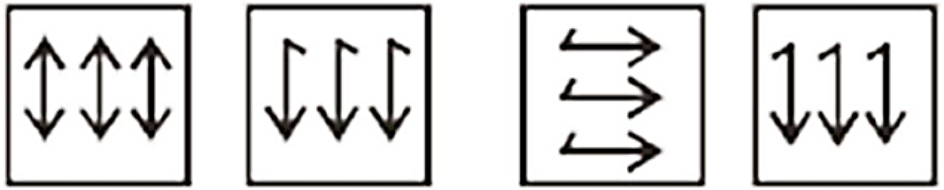

(a) (b) (c) (d)

**Ans: (d)**

Q) **Question Figure:**

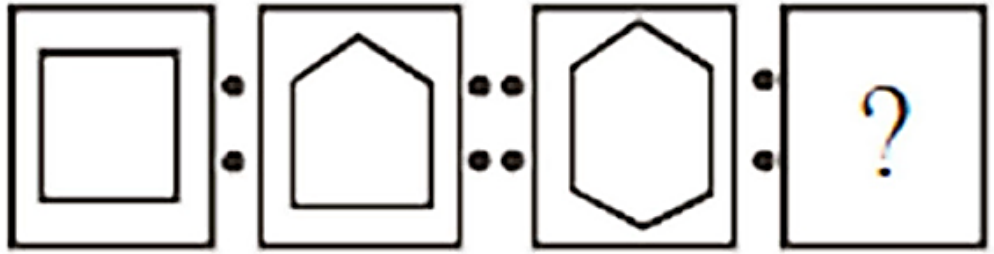


**Answer Figure:**

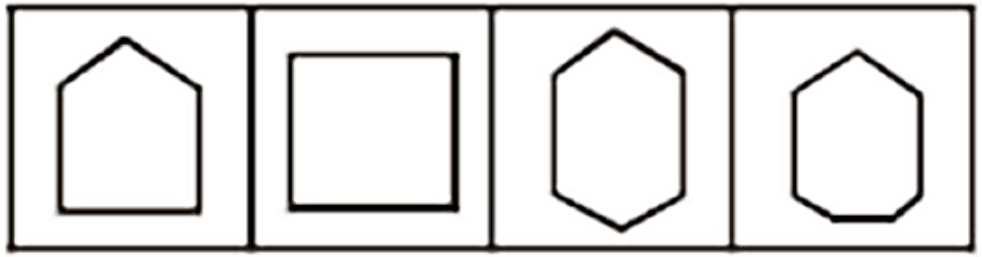

(a) (b) (c) (d)

Q) **Question Figure:**

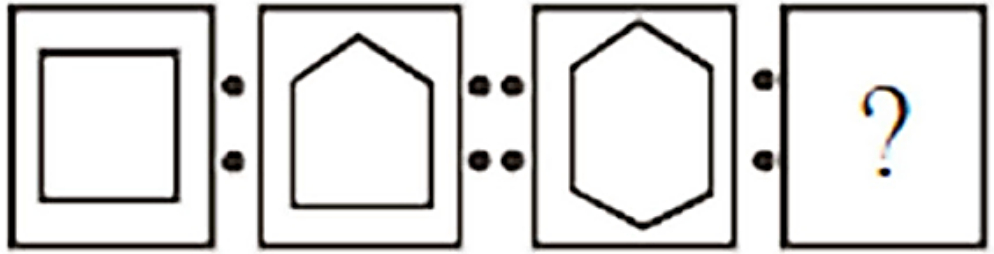


**Answer Figure:**

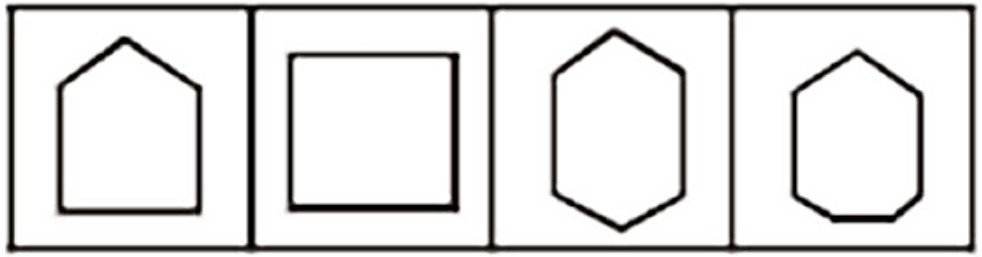

(a) (b) (c) (d)

**Ans: (d)**

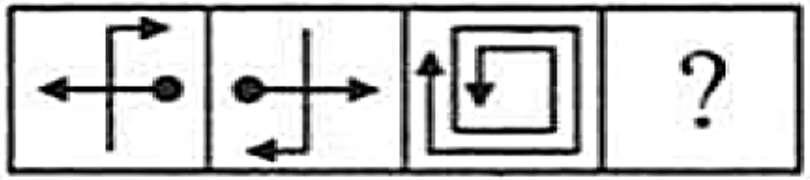

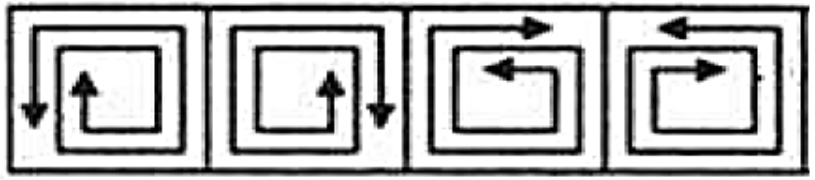

Q)

Problem Figures:

(1) (2) (3) (4)

Answer Figures:

(a) (b) (c) (d)

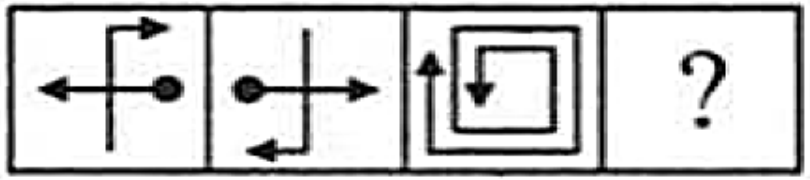

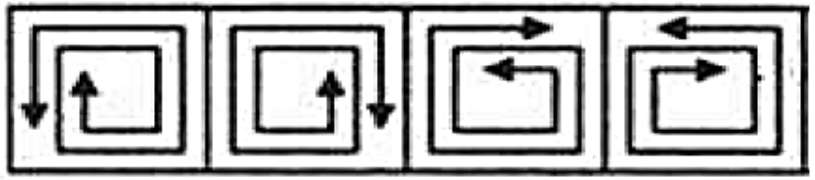

Q)

Problem Figures:

(1) (2) (3) (4)

Answer Figures:

(a) (b) (c) (d)

**Ans: (b)**

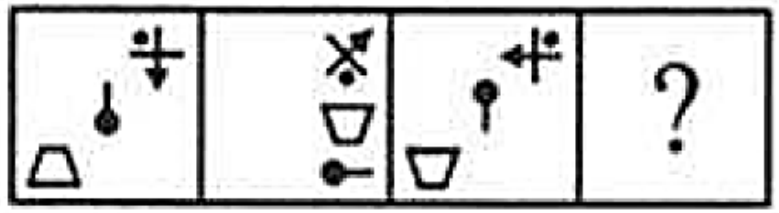

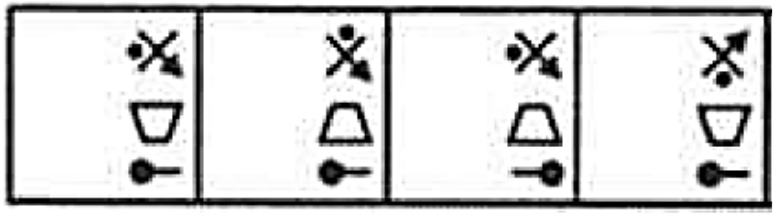

Q)

Problem Figures:

(1) (2) (3) (4)

Answer Figures:

(a) (b) (c) (d)

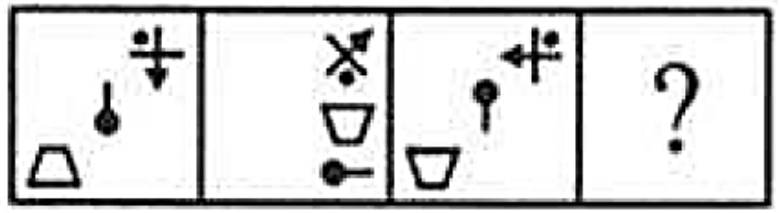

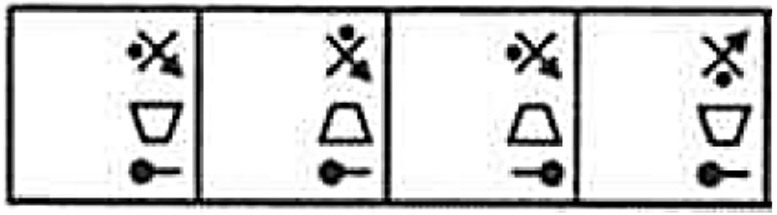

Q)

Problem Figures:

(1) (2) (3) (4)

Answer Figures:

(a) (b) (c) (d)

**Ans: (c)**

SSBCrack EXAMS

Q) **Statement:**

No right is a left.

All up are left.

Some down are up.

**Conclusions:**

I. No up is a right.

II. At least some down are left.

(a) Only conclusion I is true

(b) Neither conclusion I nor II is true

(c) Only conclusion II is true

(d) Both conclusions I and II are true

**Ans: (d)**

SSBCrack EXAMS

Q) **Statements:**

All September are October.

No October is November.

No November is December.

**Conclusions:**

**I.** Some September are not Novembers

**II.** No October is December.

**Give answer**

(a) If only conclusion I follows.

(b) If only conclusion II follows.

(c) If either conclusion I or II follows.

(d) If neither conclusion I nor II follows.

SSBCrack EXAMS

Q) **Statements:**

All September are October.

No October is November.

No November is December.

**Conclusions:**

**I.** Some September are not Novembers

**II.** No October is December.

**Give answer**

(a) If only conclusion I follows.

(b) If only conclusion II follows.

(c) If either conclusion I or II follows.

(d) If neither conclusion I nor II follows.

**Ans: (a)**

SSBCrack EXAMS

Q) **Statements** Some dogs are cats.
All cats are pigs.

**Conclusions** I. Some cats are dogs.
II. Some dogs are pigs.

(a) Only Conclusion I follows
(b) Only Conclusion II follows
(c) Either Conclusion I or II follows
(d) Both Conclusions I and II follow

SSBCrack EXAMS

Q) **Statements** Some dogs are cats.
All cats are pigs.

**Conclusions** I. Some cats are dogs.
II. Some dogs are pigs.

(a) Only Conclusion I follows
(b) Only Conclusion II follows
(c) Either Conclusion I or II follows
(d) Both Conclusions I and II follow

**Ans: (d)**

SSBCrack EXAMS

Q) **Statements:**

All shirts are skirts.

No skirt is top.

All tops are kurta.

**Conclusions:**

**I.** All shirts are kurta

**II.** Some kurta are skirts.

**Give answer**

(a) If only conclusion I follows.

(b) If only conclusion II follows.

(c) If either conclusion I or II follows.

(d) If neither conclusion I nor II follows.

SSBCrack EXAMS

Q) **Statements:**

All shirts are skirts.

No skirt is top.

All tops are kurta.

**Conclusions:**

**I.** All shirts are kurta

**II.** Some kurta are skirts.

**Give answer**

(a) If only conclusion I follows.

(b) If only conclusion II follows.

(c) If either conclusion I or II follows.

(d) If neither conclusion I nor II follows.

**Ans: (d)**

SSBCrack EXAMS

# Choose The Odd Pair Of Letters From The Given List.

A. PQT

B. DEH

C. UVY

D. IJN

SSBCrack EXAMS

# Choose The Odd Pair Of Letters From The Given List.

A. PQT

B. DEH

C. UVY

**D. IJN**

Option D Has A Three-letter Gap Between The Second And Third Letters, Separating Them From The Rest Of The Letters. The Other Three Options Have A Two-letter Gap Between The Second And Third Letters.

SSBCrack EXAMS

# Choose The Odd Word From The Given List.

A. C.V. Raman

B. B. Acharya Kripalani

C. C. Radhakrishnan

D. D. Rajagopalachari

SSBCrack EXAMS

# Choose The Odd Word From The Given List.

A. C.V. Raman

**B. B. Acharya Kripalani**

C. C. Radhakrishnan

D. D. Rajagopalachari

SSBCrack EXAMS

# Choose The Unusual Word From The Below List.

A. Granite

B. Basalt

C. Pumice

D. Sandstone

SSBCrack EXAMS

# Choose The Unusual Word From The Below List.

A. Granite

B. Basalt

C. Pumice

**D. Sandstone**

Sandstone Is A Sedimentary Rock, While The Others Are Igneous Rocks Created By The Cooling Of Magma.

SSBCrack EXAMS

# Choose The Word Which Is Different From The Rest

A. Cap

B. Turban

C. Helmet

D. Veil

SSBCrack EXAMS

# Choose The Word Which Is Different From The Rest

A. Cap

B. Turban

C. Helmet

**D. Veil**

SSBCrack EXAMS

# Pick The Odd Word From The Given List.

A. Lamprey

B. Rhea

C. Bass

D. Trout

SSBCrack EXAMS

# Find The Odd Number In The Below List.

A. 7121

B. 7061

C. 8154

D. 7391

SSBCrack EXAMS

# Find The Odd Number In The Below List.

A. 7121

B. 7061

**C. 8154**

D. 7391

All The Other Numbers, Except For Option C, Start With 7 And Ends With 1.

Q)

(a) 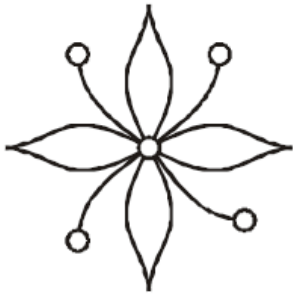

(b) 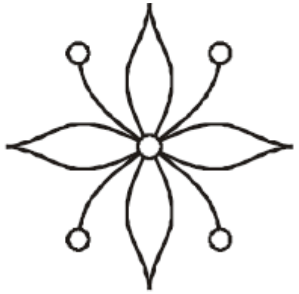

(c) 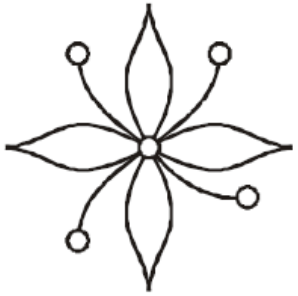

(d) 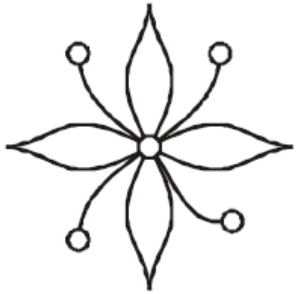

Q)

(a) 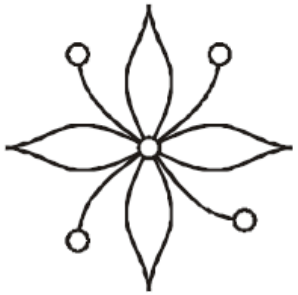

(b) 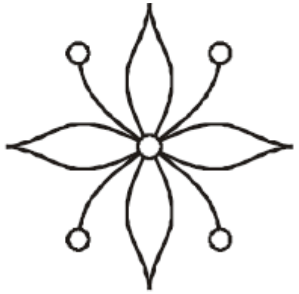

(c) 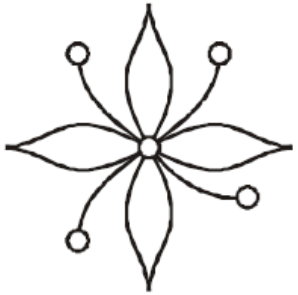

(d) 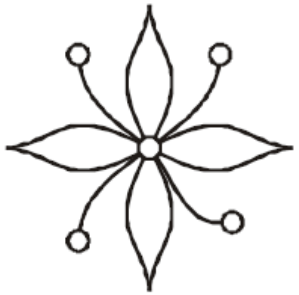

**Ans: (b)**

Q)

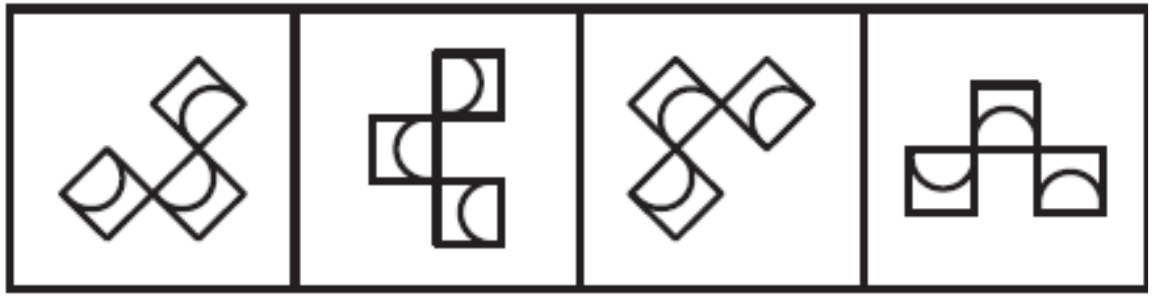

(a) (b) (c) (d)

Q)

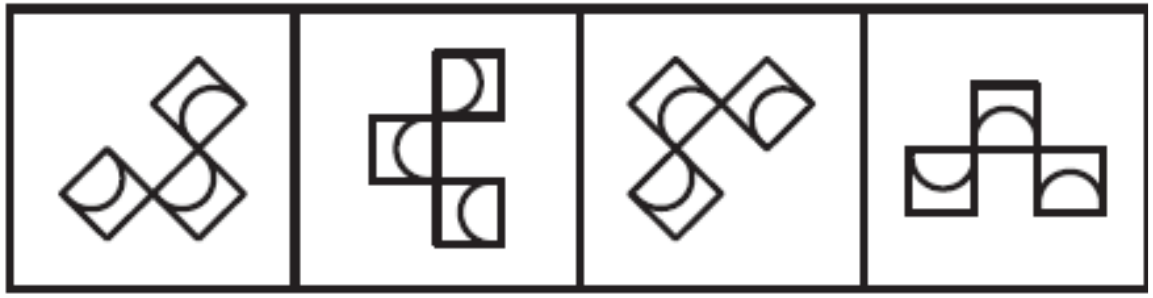

(a) (b) (c) (d)

**Ans: (b)**

Q)

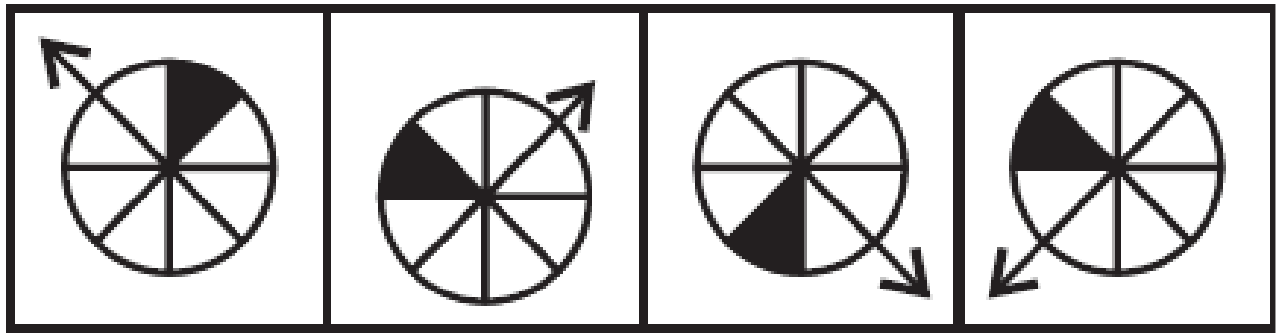

(a) (b) (c) (d)

Q)

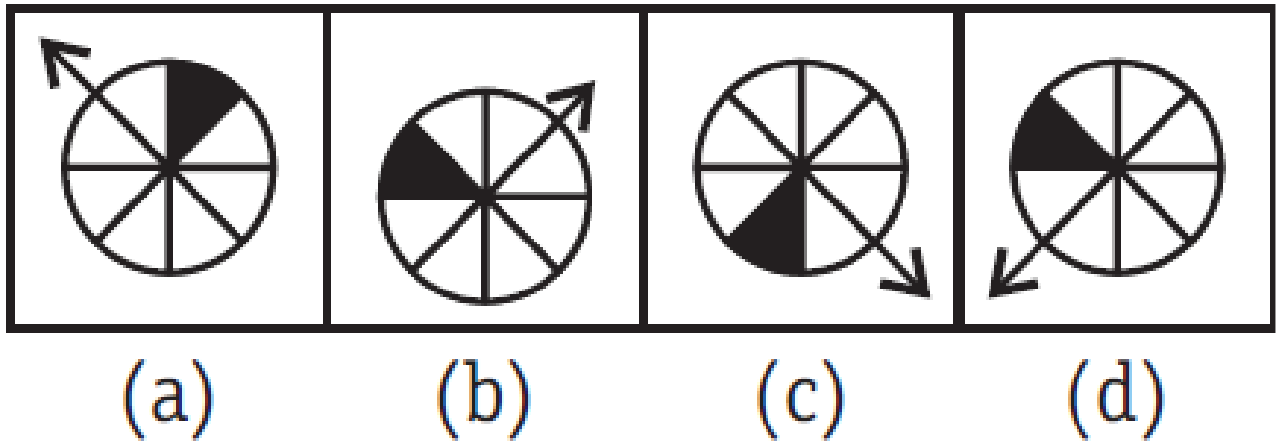


**Ans: (b)**

Q)

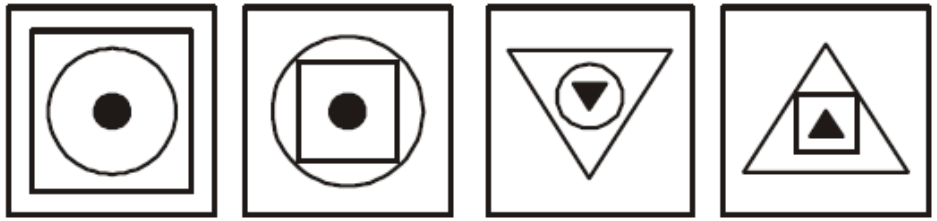

(a) (b) (c) (d)

Q)

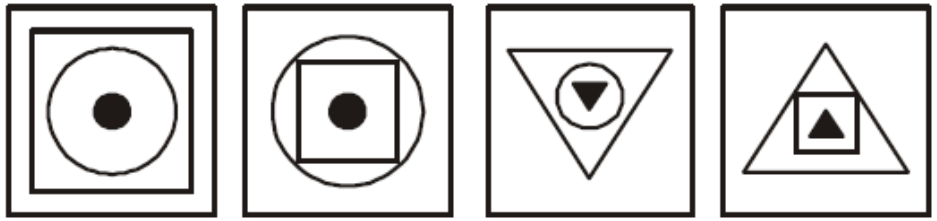

(a) (b) (c) (d)

**Ans: (a)**

Q)

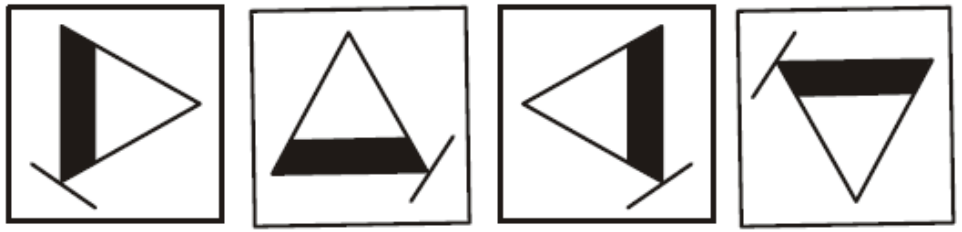

(a) (b) (c) (d)

Q)

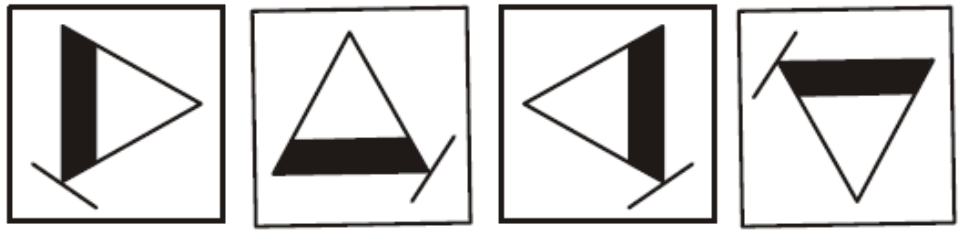

(a) (b) (c) (d)

**Ans: (c)**

Q)

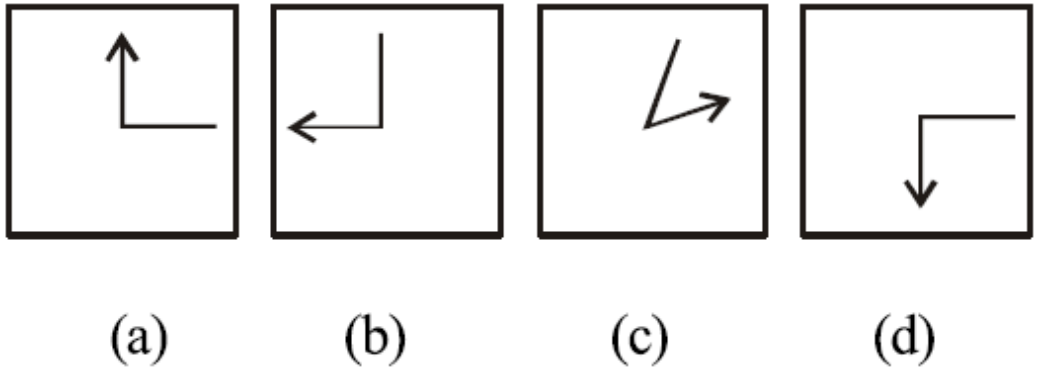

Q)

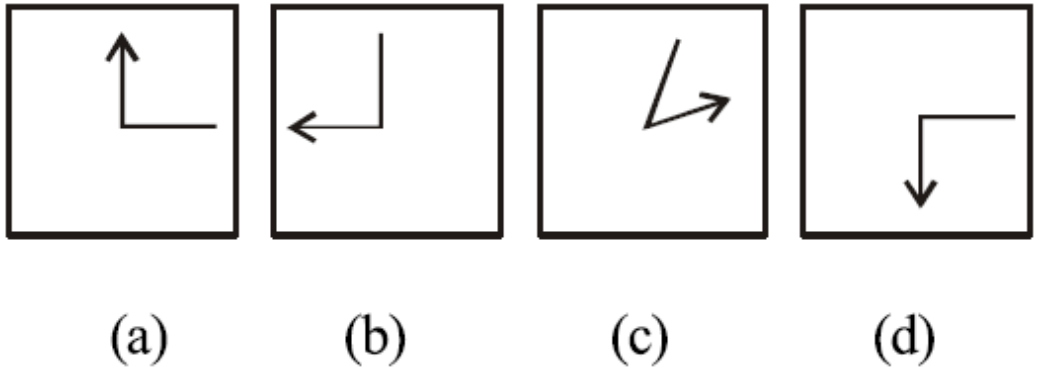


**Ans: (c)**

Q)

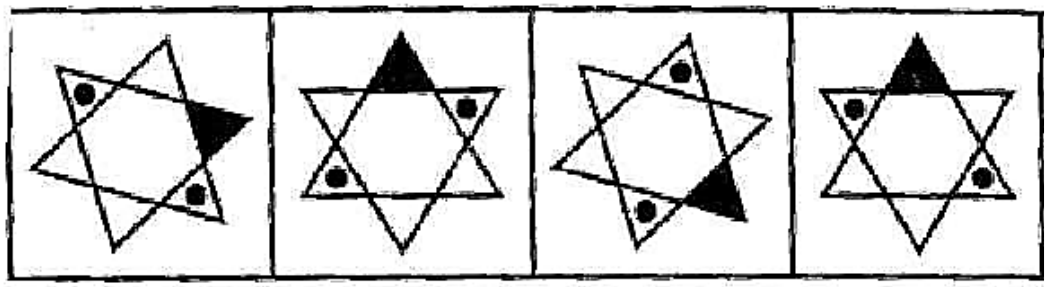

(a) (b) (c) ` (d)

Q)

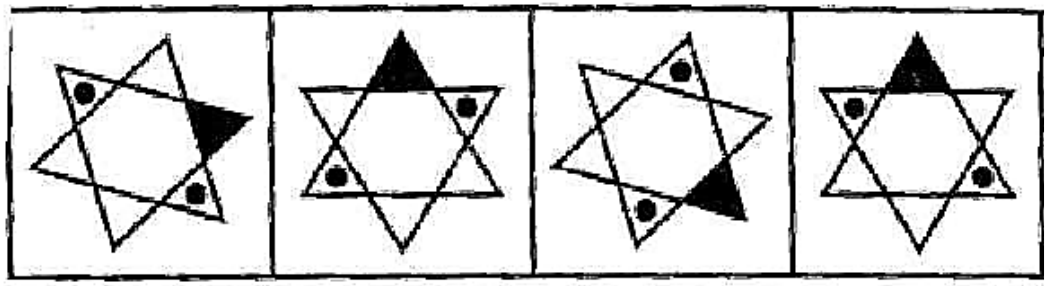

(a) (b) (c) ` (d)

**Ans: (d)**

Q)

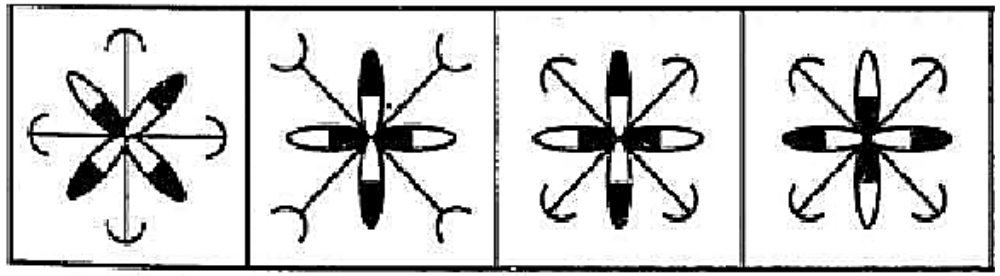

(a) (b) (c) (d)

Q)

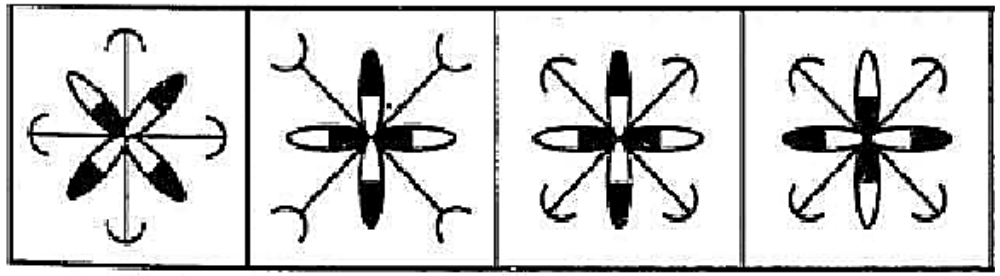

(a) (b) (c) (d)

**Ans: (a)**

SSBCrack EXAMS

# Choose The Word Which Is Different From The Rest.

A. Moth

B. Bee

C. Lizard

D. Aphid

SSBCrack EXAMS

# Choose The Word Which Is Different From The Rest.

A. Moth

B. Bee

**C. Lizard**

D. Aphid

SSBCrack EXAMS

# Choose The Word Which Is Different From The Rest.

A. Frost

B. Dew

C. Fog

D. Monsoon

SSBCrack EXAMS

# Choose The Word Which Is Different From The Rest.

A. Frost

B. Dew

C. Fog

**D. Monsoon**

Q)

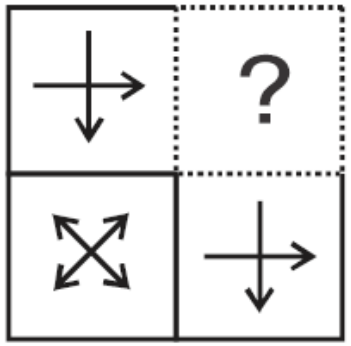


(a) 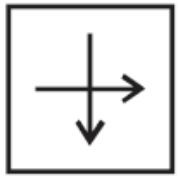

(b) 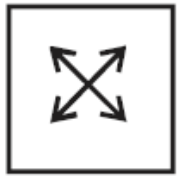

(c) 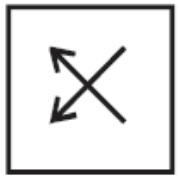

(d) 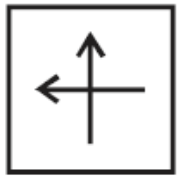

Q)

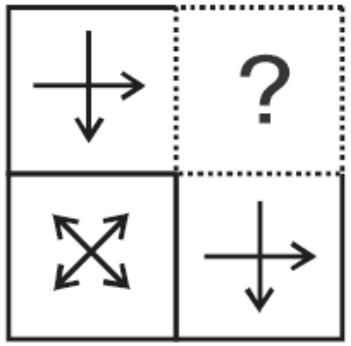


(a) 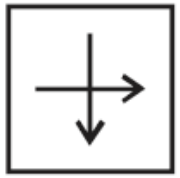

(b) 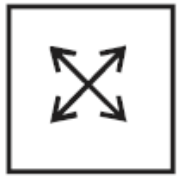

(c) 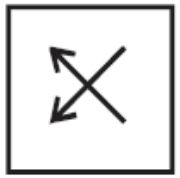

(d) 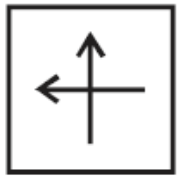

**Ans: (b)**

Q)

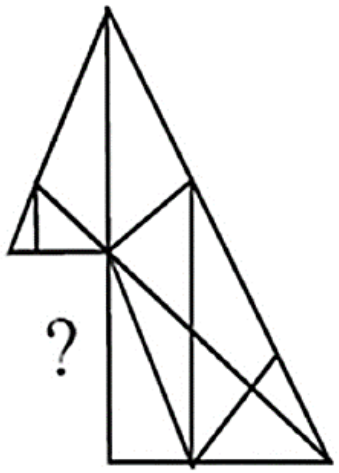


(a) 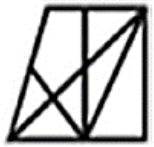

(b) 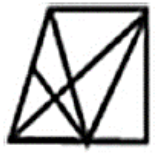

(c) 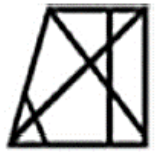

(d) 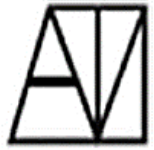

Q)

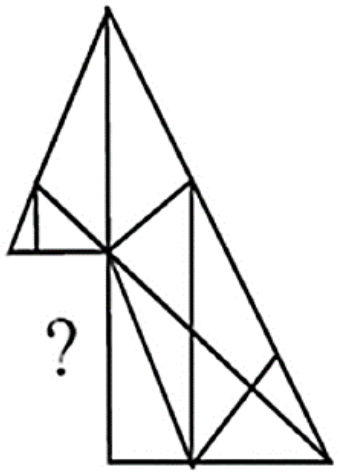


(a) 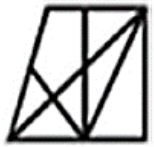

(b) 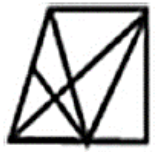

(c) 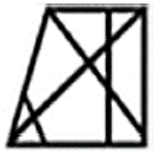

(d) 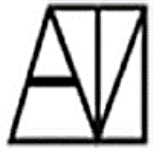

**Ans: (a)**

Q)

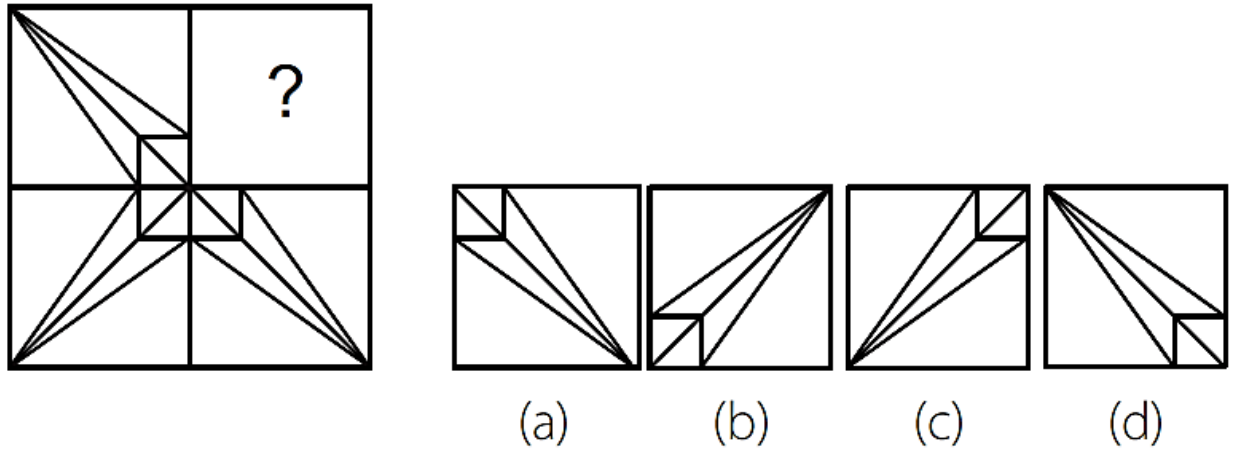

Q)

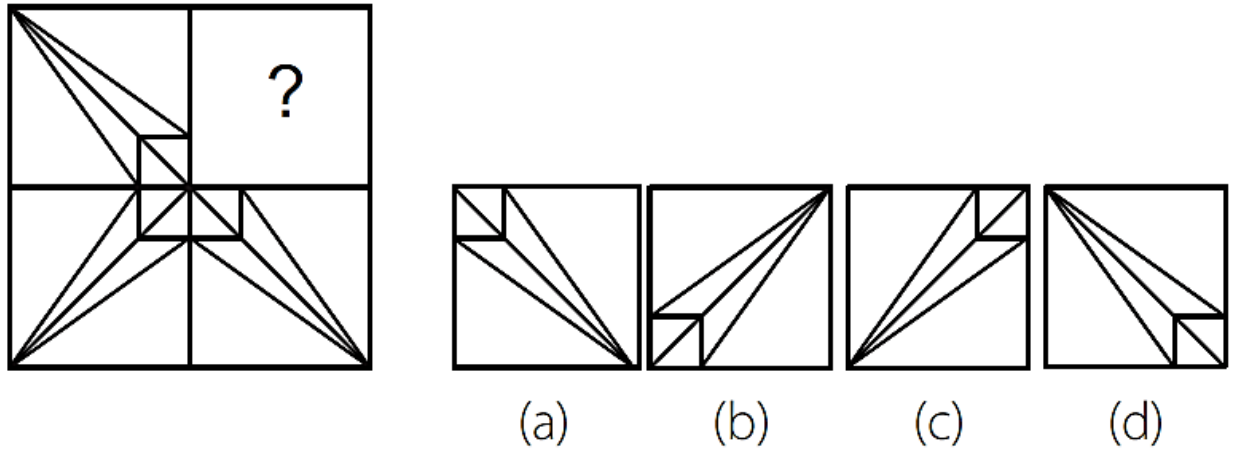


**Ans: (b)**

Q) **Question Figures:**

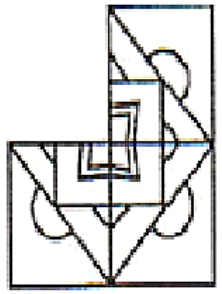

**Answer Figures:**

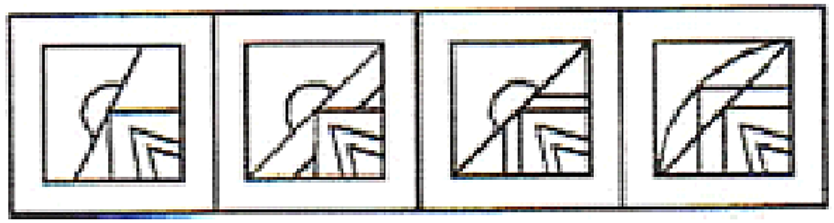

(a) (b) (c) (d)

Q) **Question Figures:**

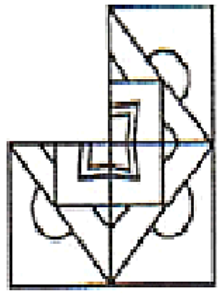

**Answer Figures:**

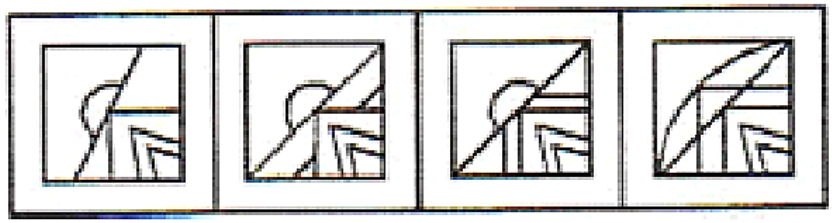

(a) (b) (c) (d)

**Ans: (b)**

Q) **Question Figure:**

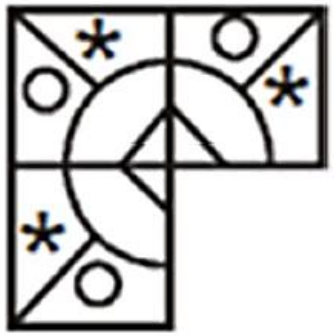

**Answer Figure:**

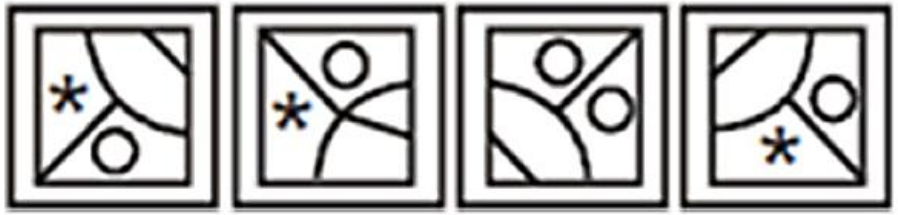

(a) (b) (c) (d)

Q) **Question Figure:**

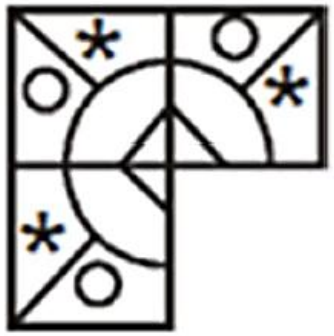

**Answer Figure:**

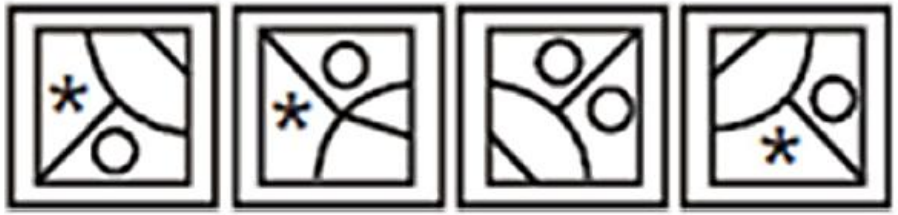

(a) (b) (c) (d)

**Ans: (d)**

Q)

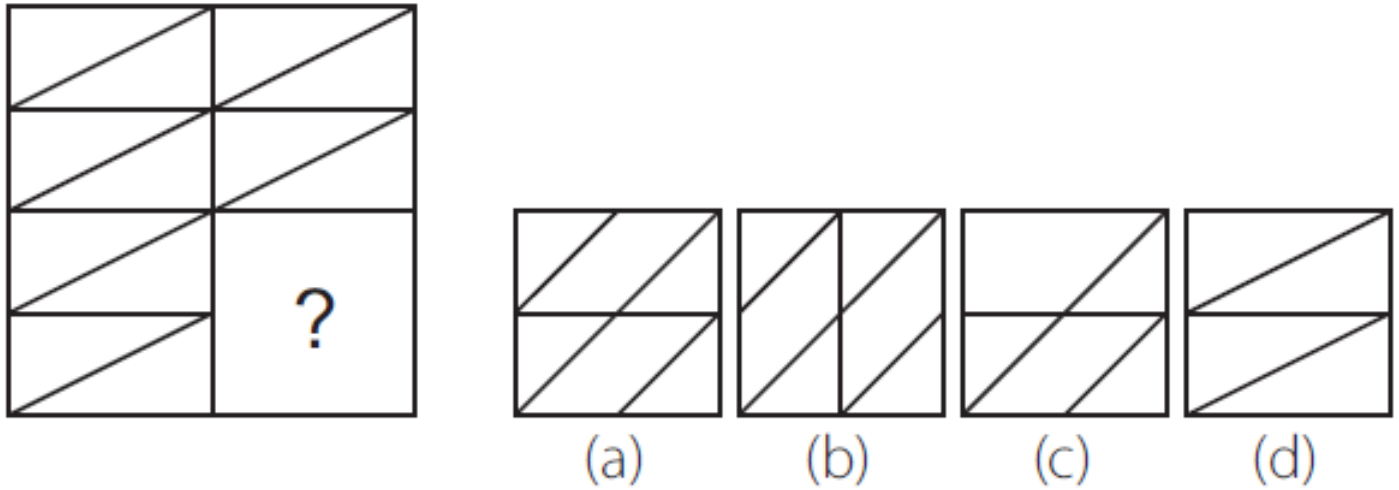

Q)

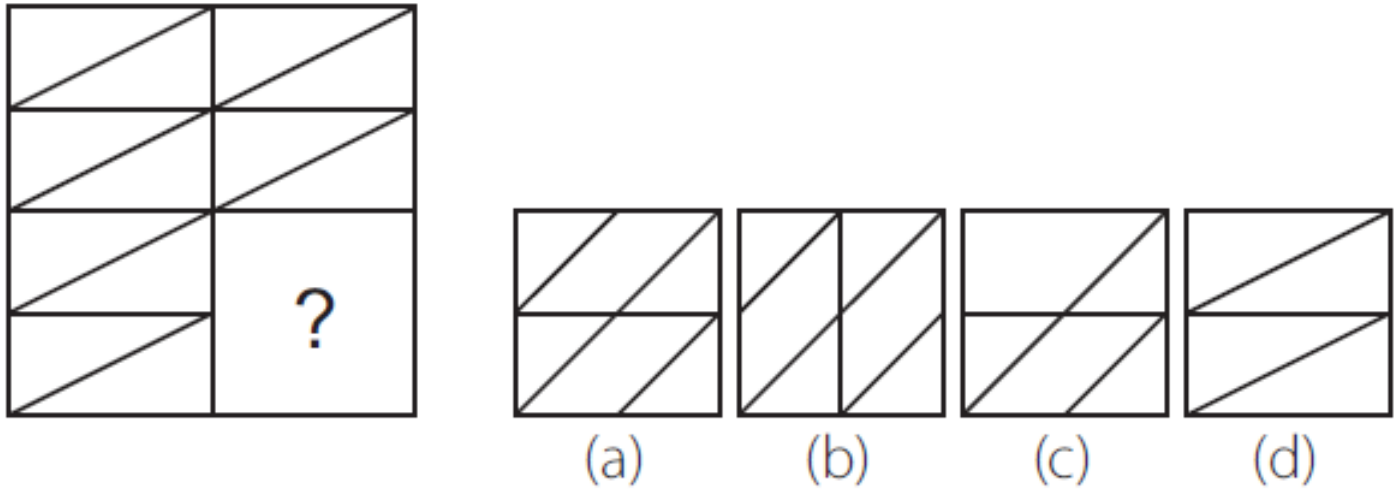


**Ans: (d)**

Q)

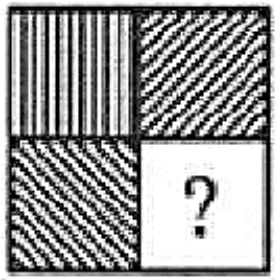


(X)

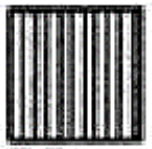

(a)

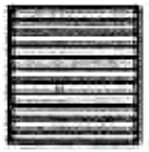

(b)

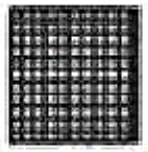

(c)

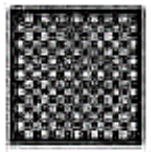

(d)

Q)

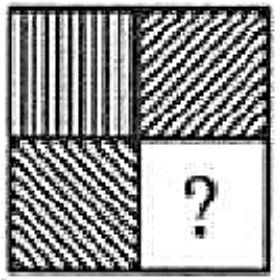


(X)

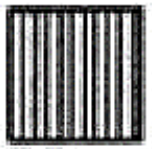

(a)

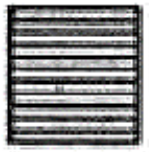

(b)

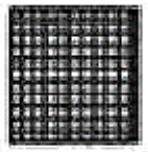

(c)

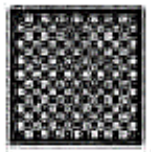

(d)

**Ans: (b)**

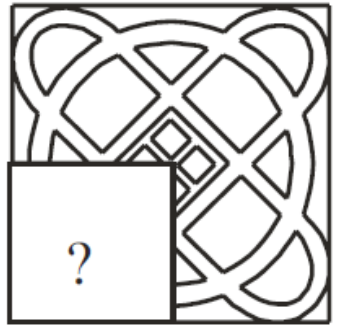

Q) **Question Figure:**

X

**Answer Figures:**

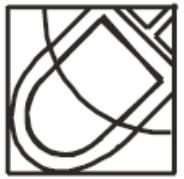

(a)

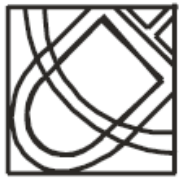

(b)

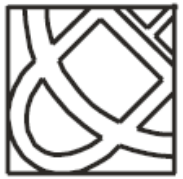

(c)

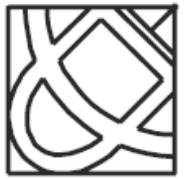

(d)

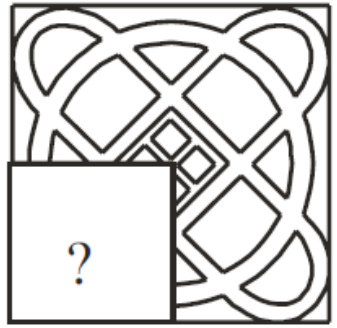

Q) **Question Figure:**

X

**Answer Figures:**

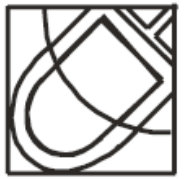

(a)

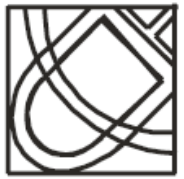

(b)

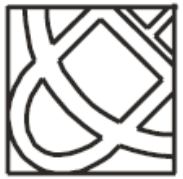

(c)

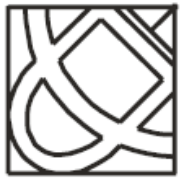

(d)

**Ans: (c)**

SSBCrack EXAMS

# AFCAT Exam Online Coaching 2025

AFCAT 2025: 🏫 Live Classes ▶️ In-Depth Lectures 📖 Study Notes ✍️ Mock Tests 📰 Current Affairs ⚔️ Defence Current Affairs.

★★★★★ 5.0 (147)

## Content 22

Search in bundle

FILTER BY TYPE

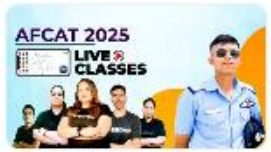


AFCAT 1 2025 Live Batch - 2

Course • 331 Lessons

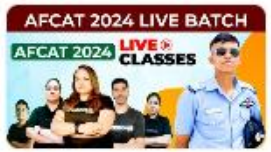


AFCAT 2 2024 Exam Answerkey | 09 - 11 Aug 2024 | Shift 1 & 2

Course • 228 Lessons 1 Trial

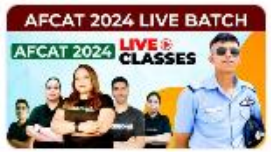


AFCAT 1 2024 Live Batch - 2

Course • 148 Lessons 2 Trials

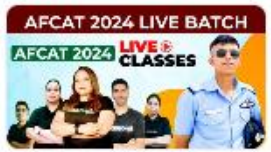


AFCAT 1 2024 Live Batch - 1

Course • 315 Lessons 1 Trial

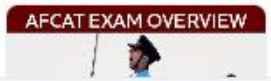


AFCAT Exam Overview

Course • 26 Lessons

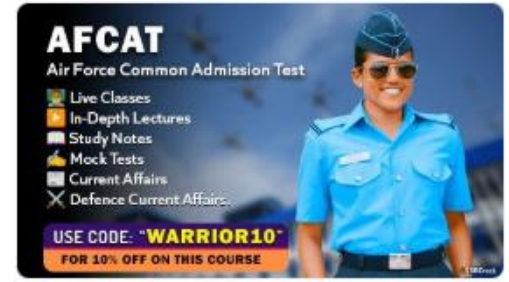


180 Days validity

₹ 4,999 ~~₹ 5,999~~ 17% OFF

BUY BUNDLE

START A FREE TRIAL

What's included

22 Courses

Other Pricing Plans

Validity 12 Months

365 Days Validity

Details

₹5,999 ~~₹7,999~~ 25% off

BUY NOW

## Bundles 13

View All

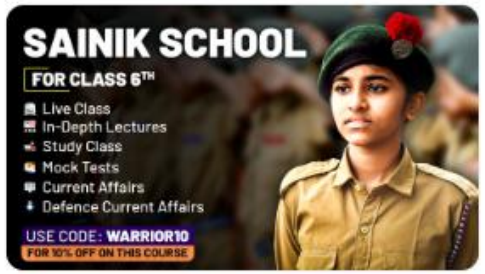


Sainik School Exam Course for Class 6

5 Courses

₹ 2,999 ~~₹ 5,999~~ 50% OFF

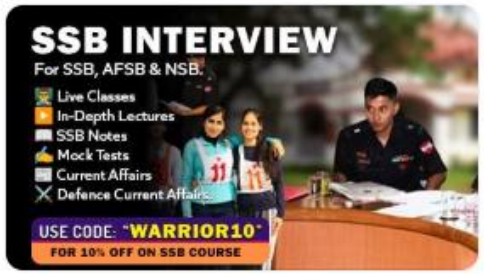


SSB Interview Online Coaching 2025

18 Courses

₹ 6,999 ~~₹ 9,999~~ 30% OFF

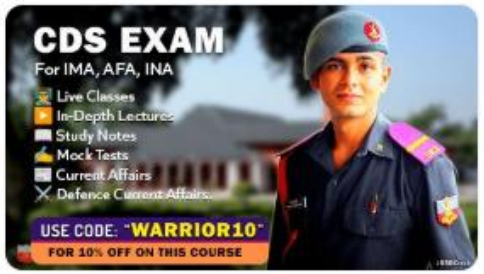


CDS Exam Online Coaching 2025

23 Courses

₹ 4,999 ~~₹ 5,999~~ 17% OFF

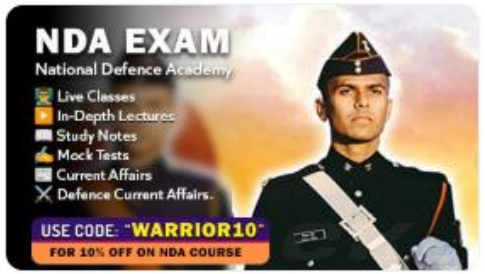


NDA Exam Online Coaching 2025

23 Courses

₹ 4,999 ~~₹ 5,999~~ 17% OFF

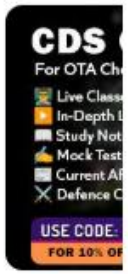

CDS Ex
Coachi

22 Cours

₹ 4,499

## Test series 07

View All

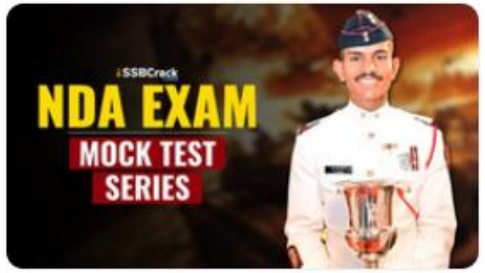


NDA Mock Test Series 2025

40 Tests

₹ 499 ~~₹ 999~~ 50% OFF

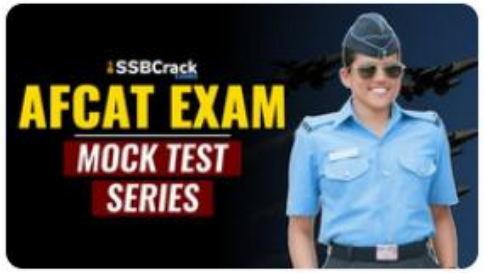


AFCAT Mock Test Series 2025

20 Tests

₹ 499 ~~₹ 999~~ 50% OFF

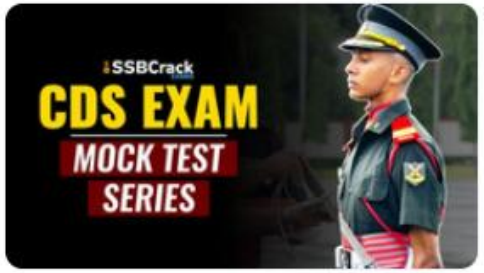


CDS Exam Mock Test Series 2025

30 Tests

₹ 499 ~~₹ 999~~ 50% OFF

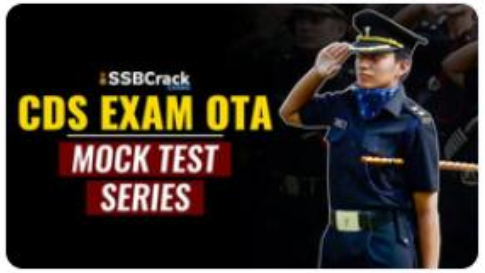


CDS OTA Exam Mock Test Series 2025

20 Tests

₹ 499 ~~₹ 999~~ 50% OFF

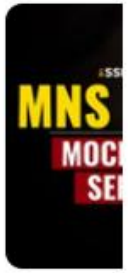

MNS M

20 Tests

₹ 499

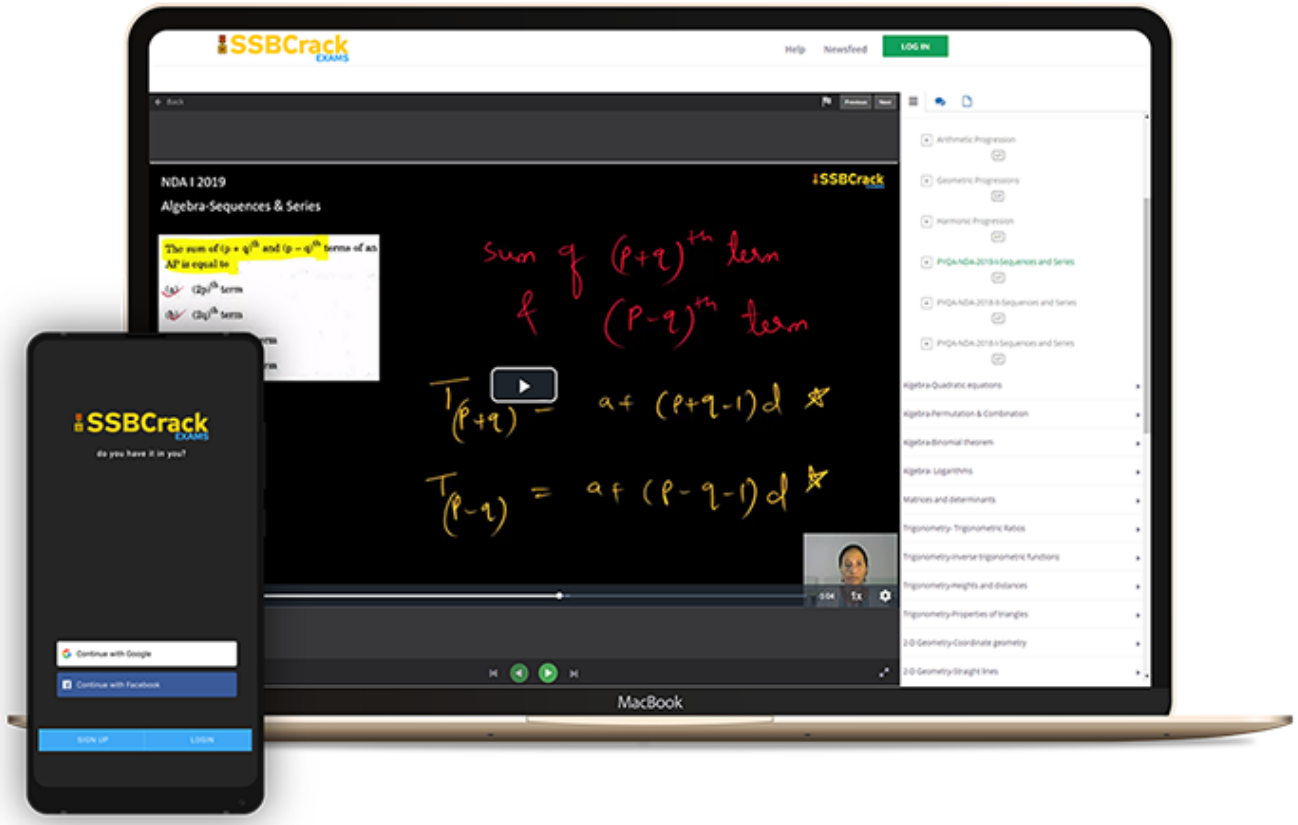

SSBCrack EXAMS

# India's Most Popular Portal for Defence Exam Preparation

www.ssbcrackexams.com

**CODE: WARRIOR10**

get an extra 10% off on all courses

GET IT ON Google Play

Get it on Windows 10

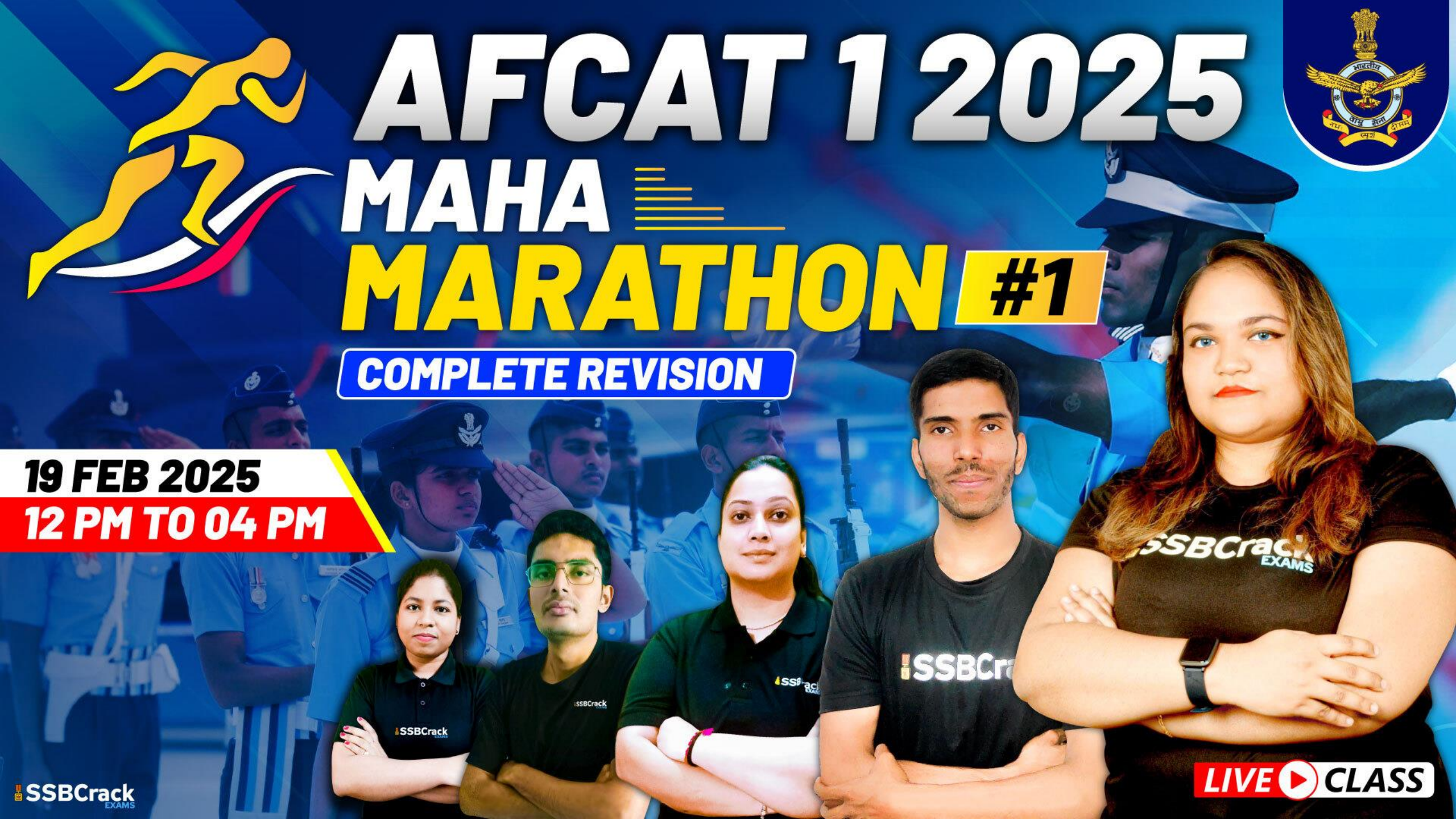

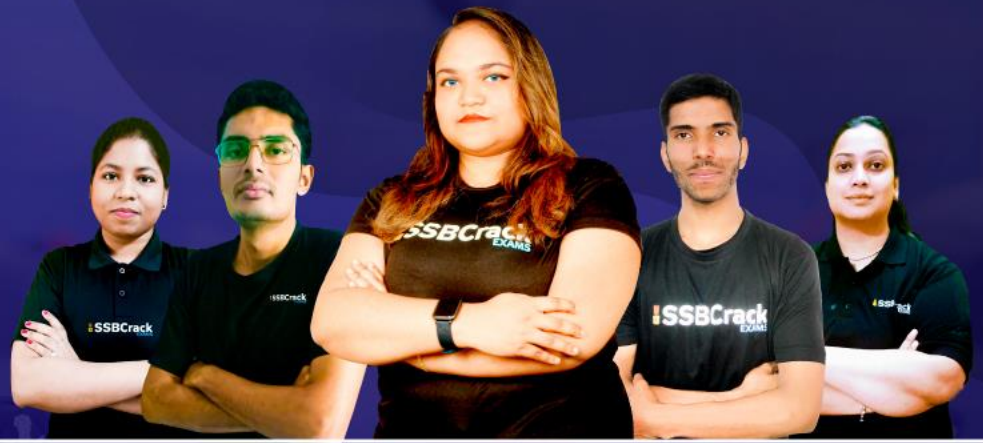

AFCAT 1 2025
MAHA
MARATHON
#1
COMPLETE REVISION
19 FEB 2025
12 PM TO 04 PM
SSBCrack EXAMS
LIVE CLASS

SSBCrack EXAMS

# AFCAT 1 2025

## MAHA MARATHON

19 TO 21 FEB 2025

**12 PM TO 01 PM**
MATHS - NAVJYOTI SIR

**01 PM TO 02 PM**
ENGLISH - ANURADHA MA'AM

**02 PM TO 03 PM**
REASONING - RUBY MA'AM

**03 PM TO 04 PM**
STATIC GK - DIVYANSHU SIR

CALL US: 080-69185400

GET IT ON Google Play | DOWNLOAD THE APP NOW

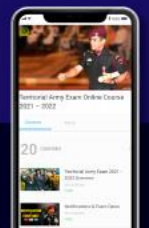

SSBCrack EXAMS

# AFCAT Exam Online Coaching 2025

AFCAT 2025: 🎥 Live Classes ▶️ In-Depth Lectures 📖 Study Notes ✍️ Mock Tests 📰 Current Affairs ⚔️ Defence Current Affairs.

★★★★★ 5.0 (147)

## Content 22

Search in bundle

FILTER BY TYPE

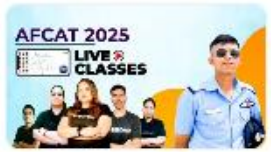


AFCAT 1 2025 Live Batch - 2

Course • 331 Lessons

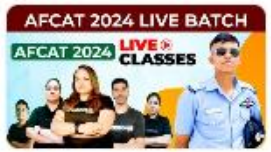


AFCAT 2 2024 Exam Answerkey | 09 - 11 Aug 2024 | Shift 1 & 2

Course • 228 Lessons 1 Trial

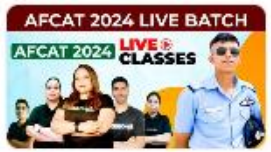


AFCAT 1 2024 Live Batch - 2

Course • 148 Lessons 2 Trials

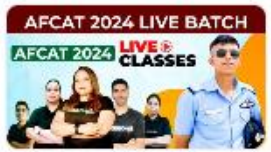


AFCAT 1 2024 Live Batch - 1

Course • 315 Lessons 1 Trial

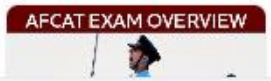


AFCAT Exam Overview

Course • 26 Lessons

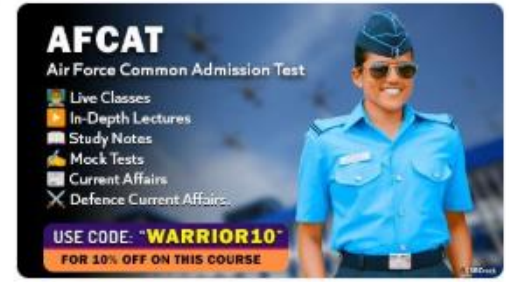


180 Days validity

₹ 4,999 ~~₹ 5,999~~ 17% OFF

BUY BUNDLE

START A FREE TRIAL

What's included

22 Courses

Other Pricing Plans

Validity 12 Months

365 Days Validity

Details

₹5,999 ~~₹7,999~~ 25% off

BUY NOW

## Bundles 13

View All

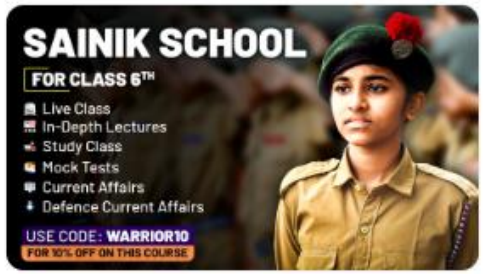


Sainik School Exam Course for Class 6

5 Courses

₹ 2,999 ~~₹ 5,999~~ 50% OFF

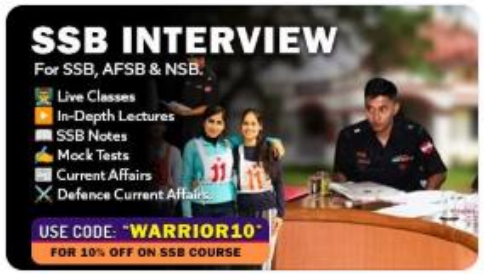


SSB Interview Online Coaching 2025

18 Courses

₹ 6,999 ~~₹ 9,999~~ 30% OFF

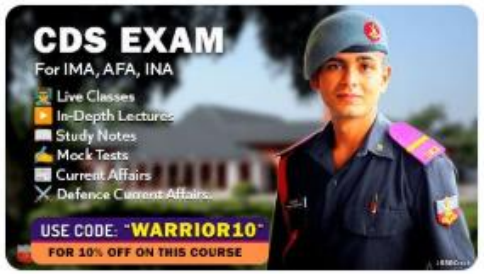


CDS Exam Online Coaching 2025

23 Courses

₹ 4,999 ~~₹ 5,999~~ 17% OFF

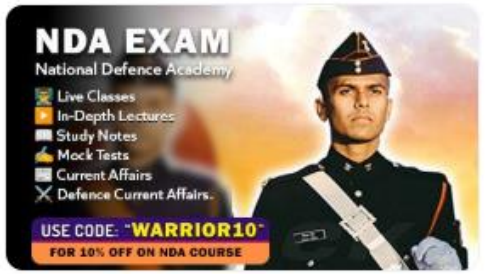


NDA Exam Online Coaching 2025

23 Courses

₹ 4,999 ~~₹ 5,999~~ 17% OFF

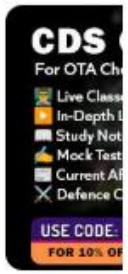

CDS Ex
Coachi

22 Cours

₹ 4,499

## Test series 07

View All

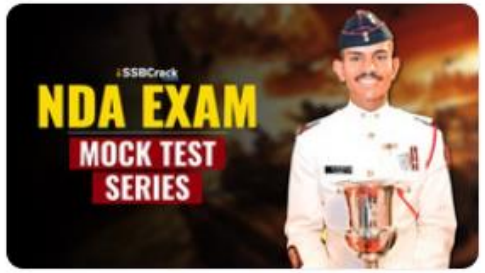


NDA Mock Test Series 2025

40 Tests

₹ 499 ~~₹ 999~~ 50% OFF

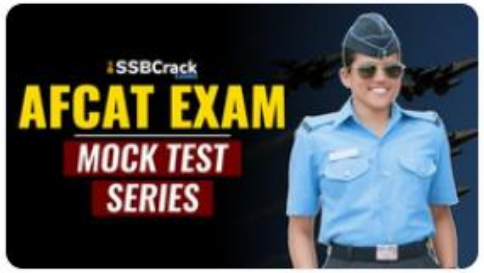


AFCAT Mock Test Series 2025

20 Tests

₹ 499 ~~₹ 999~~ 50% OFF

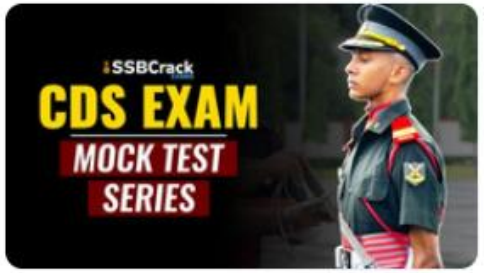


CDS Exam Mock Test Series 2025

30 Tests

₹ 499 ~~₹ 999~~ 50% OFF

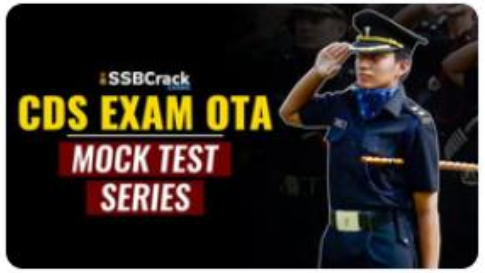


CDS OTA Exam Mock Test Series 2025

20 Tests

₹ 499 ~~₹ 999~~ 50% OFF

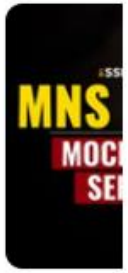

MNS M

20 Tests

₹ 499

SSBCrack EXAMS

# SSBCrack EXAMS

## India's Most Popular Portal for Defence Exam Preparation

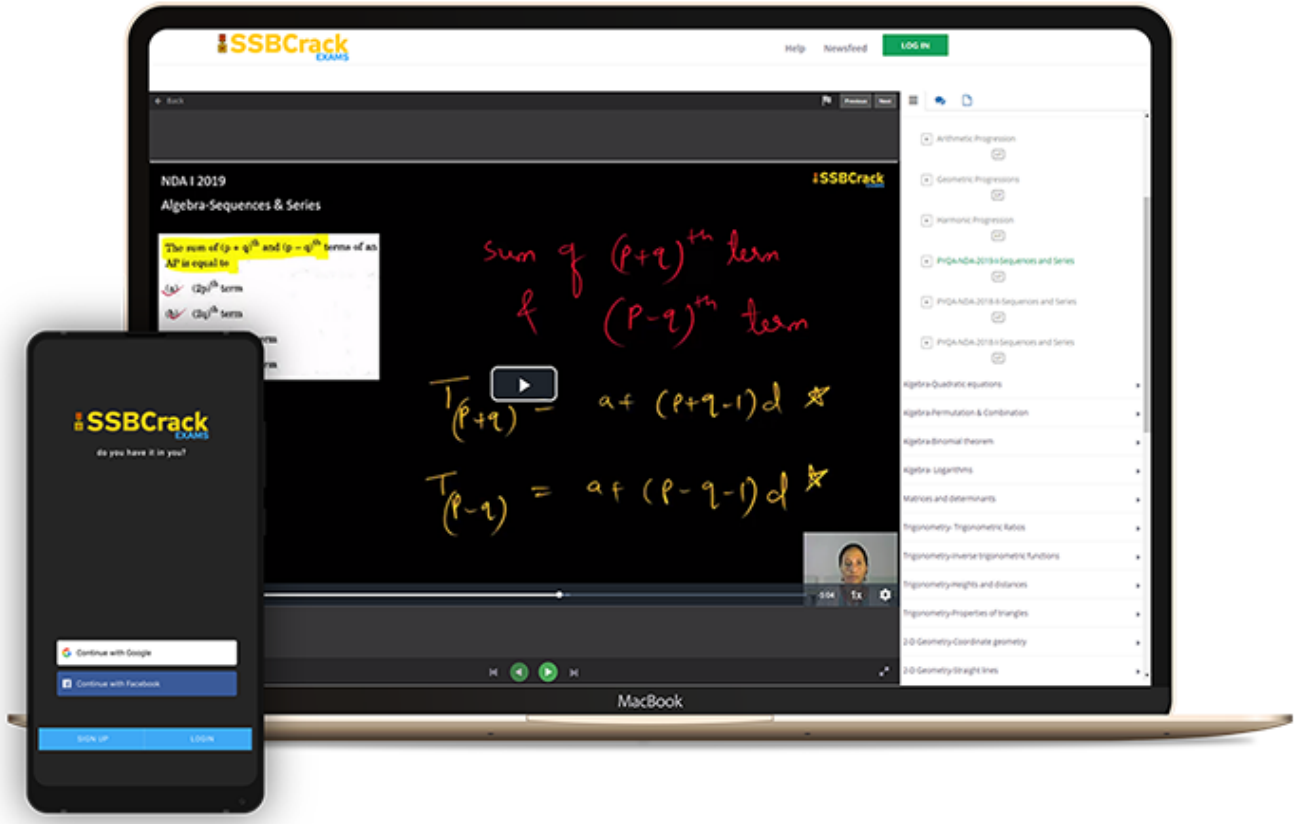


www.ssbcrackexams.com

**CODE: WARRIOR10**

get an extra 10% off on all courses

GET IT ON Google Play

Get it on Windows 10

SSBCrack EXAMS

**Q. Which strait separates India and Sri Lanka?**

A. Malacca Strait

B. Sunda Strait

C. Palk Strait

D. Bering Strait

SSBCrack EXAMS

**Q. Which strait separates India and Sri Lanka?**

A. Malacca Strait

B. Sunda Strait

**C. Palk Strait**

D. Bering Strait

SSBCrack EXAMS

**Q. The 49th parallel is the international boundary between which two countries?**

A. India and Pakistan

B. USA and Canada

C. Russia and China

D. North Korea and South Korea

SSBCrack EXAMS

**Q. The 49th parallel is the international boundary between which two countries?**

A. India and Pakistan

**B. USA and Canada**

C. Russia and China

D. North Korea and South Korea

SSBCrack EXAMS

**Q. Which strait lies between Japan and South Korea?**

A. Taiwan Strait

B. Korea Strait

C. Sunda Strait

D. Tsushima Strait

SSBCrack EXAMS

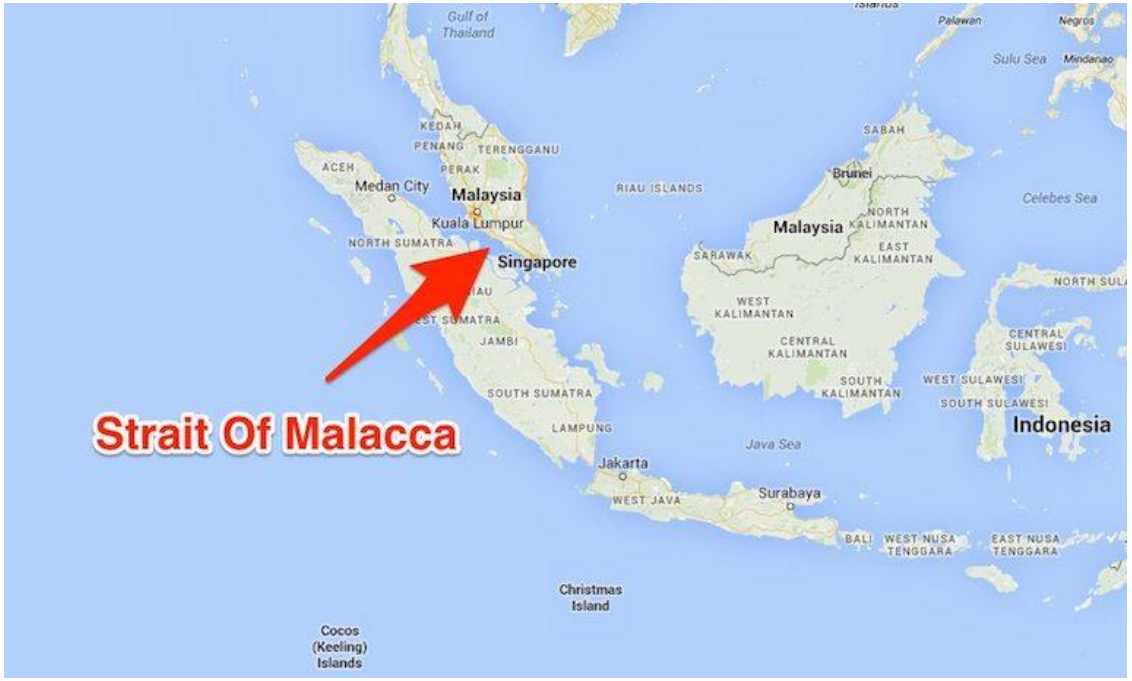

**Q. The Strait of Malacca separates ____.**

A. Malaysia and China

B. Malaysia and Indonesia

C. Malaysia and Sri Lanka

D. None of these

SSBCrack EXAMS

**Q. The Strait of Malacca separates ____.**

A. Malaysia and China

**B. Malaysia and Indonesia**

C. Malaysia and Sri Lanka

D. None of these

SSBCrack EXAMS

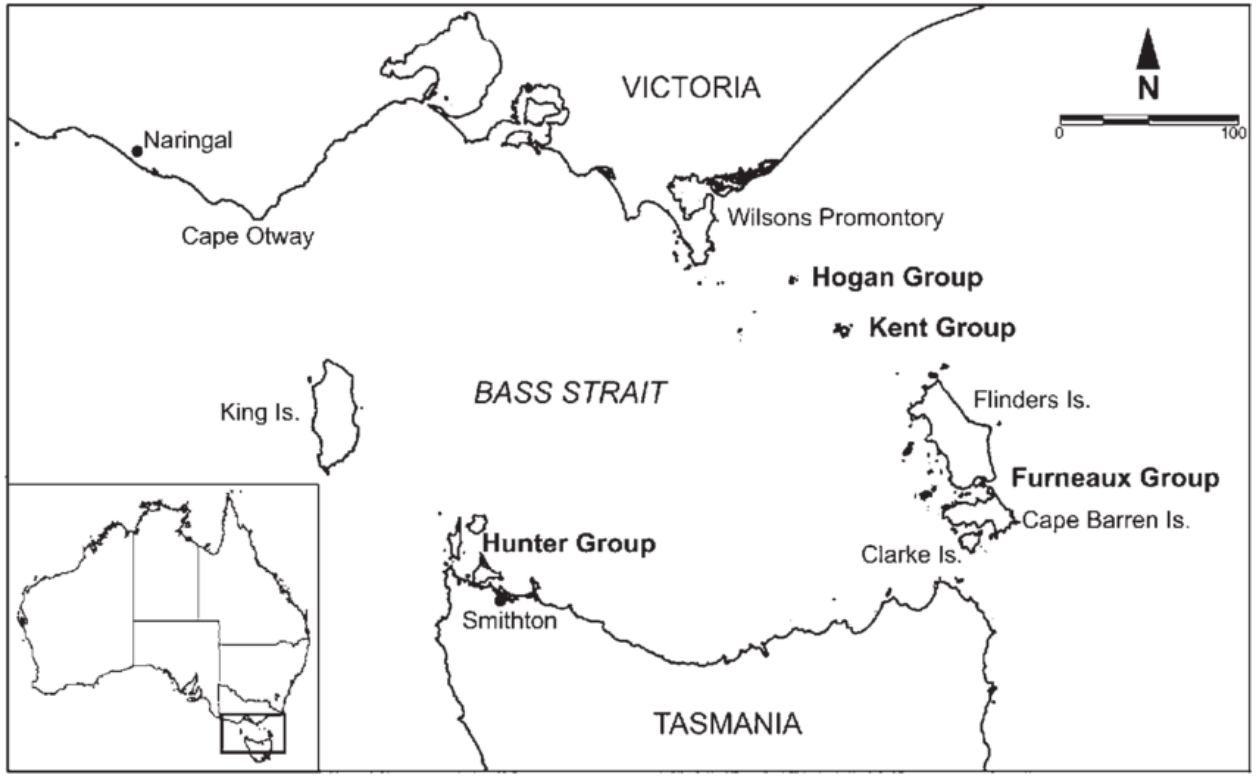

**Q. Bass strait separates Australia from ___.**

A. New Zealand

B. Papua New Guinea

C. Tasmania

D. None of these

SSBCrack EXAMS

**Q. Bass strait separates Australia from ___.**

A. New Zealand

B. Papua New Guinea

C. Tasmania

D. None of these

SSBCrack EXAMS

**Q. Cook strait separates South New Zealand from ____.**

A. North Australia

B. North New Zealand

C. Papua New Guinea

D. None of these

SSBCrack EXAMS

**Q. Cook strait separates South New Zealand from ____.**

A. North Australia

**B. North New Zealand**

C. Papua New Guinea

D. None of these

SSBCrack EXAMS

**Q. English channel separates England from _____.**

A. Italy

B. France

C. Germany

D. Sicily

SSBCrack EXAMS

**Q. English channel separates England from _____.**

A. Italy

B. France

C. Germany

D. Sicily

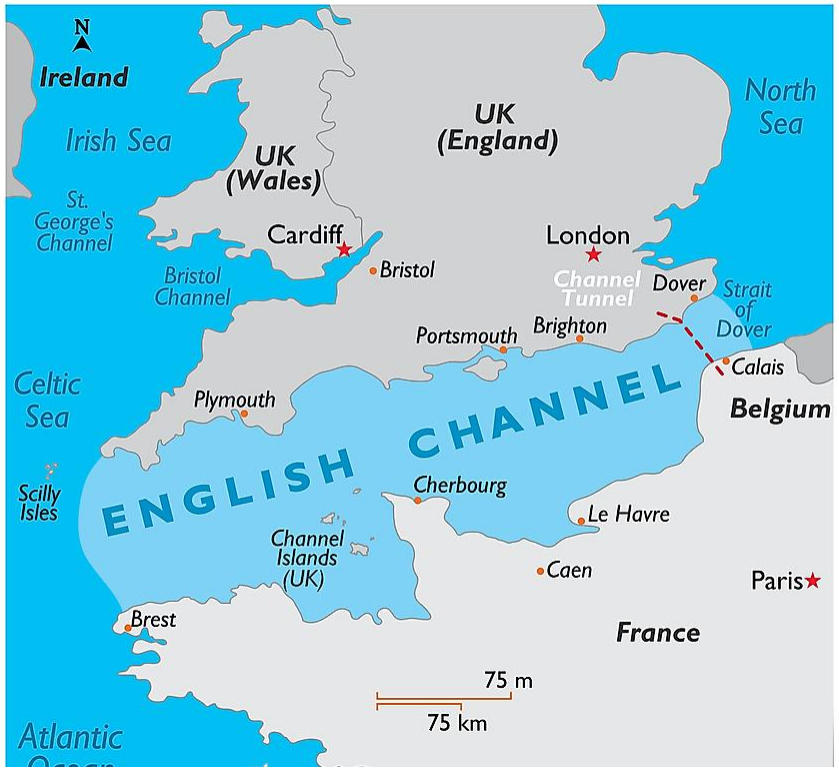

SSBCrack EXAMS

**Q. Identify the famous strait located in the Mediterranean sea.**

A. Bering Strait

B. China Strait

C. Strait of Gibraltar

D. Hormuz Strait

SSBCrack EXAMS

**Q. Identify the famous strait located in the Mediterranean sea.**

A. Bering Strait

B. China Strait

C. **Strait of Gibraltar**

D. Hormuz Strait

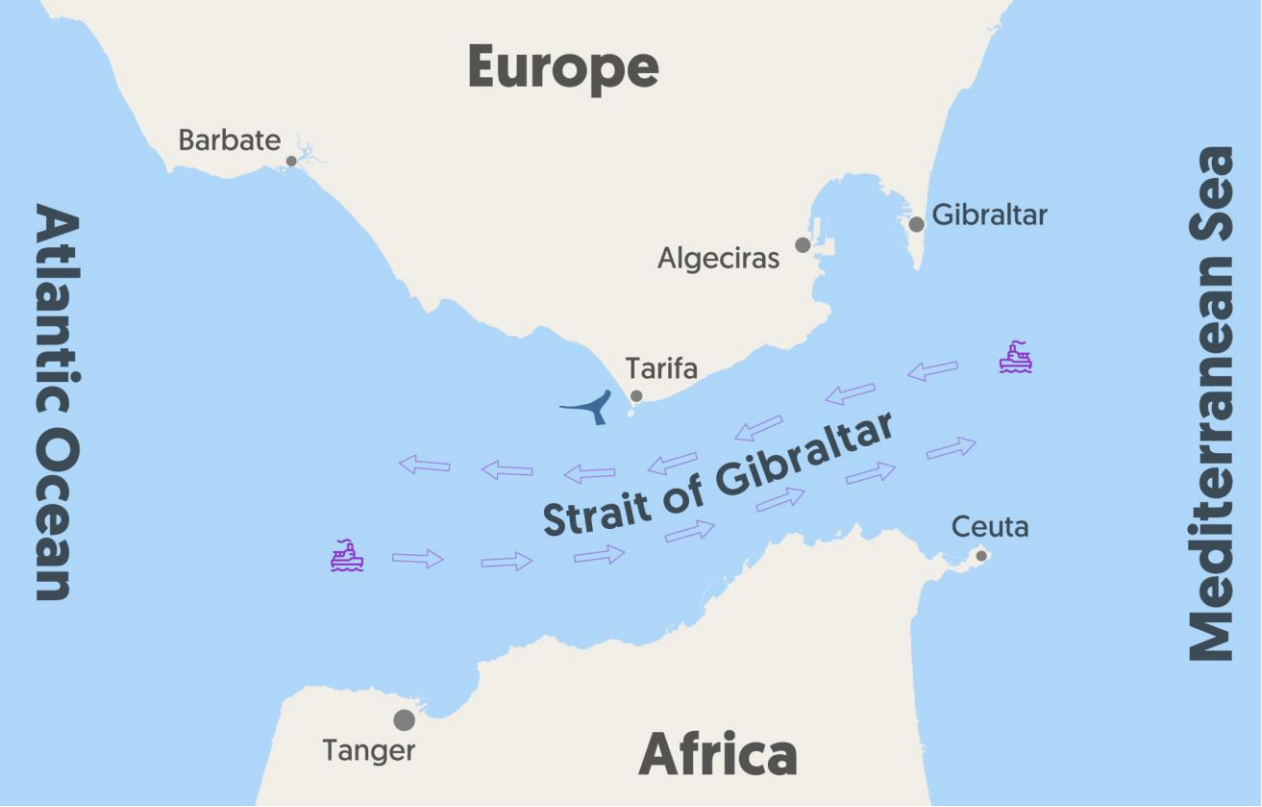

SSBCrack EXAMS

**Q. Which of the following strait separates Asia from North America?**

A. Bering Strait

B. Palk Strait

C. Hormoz Strait

D. None of these

SSBCrack EXAMS

**Q. Which of the following strait separates Asia from North America?**

A. Bering Strait

B. Palk Strait

C. Hormoz Strait

D. None of these

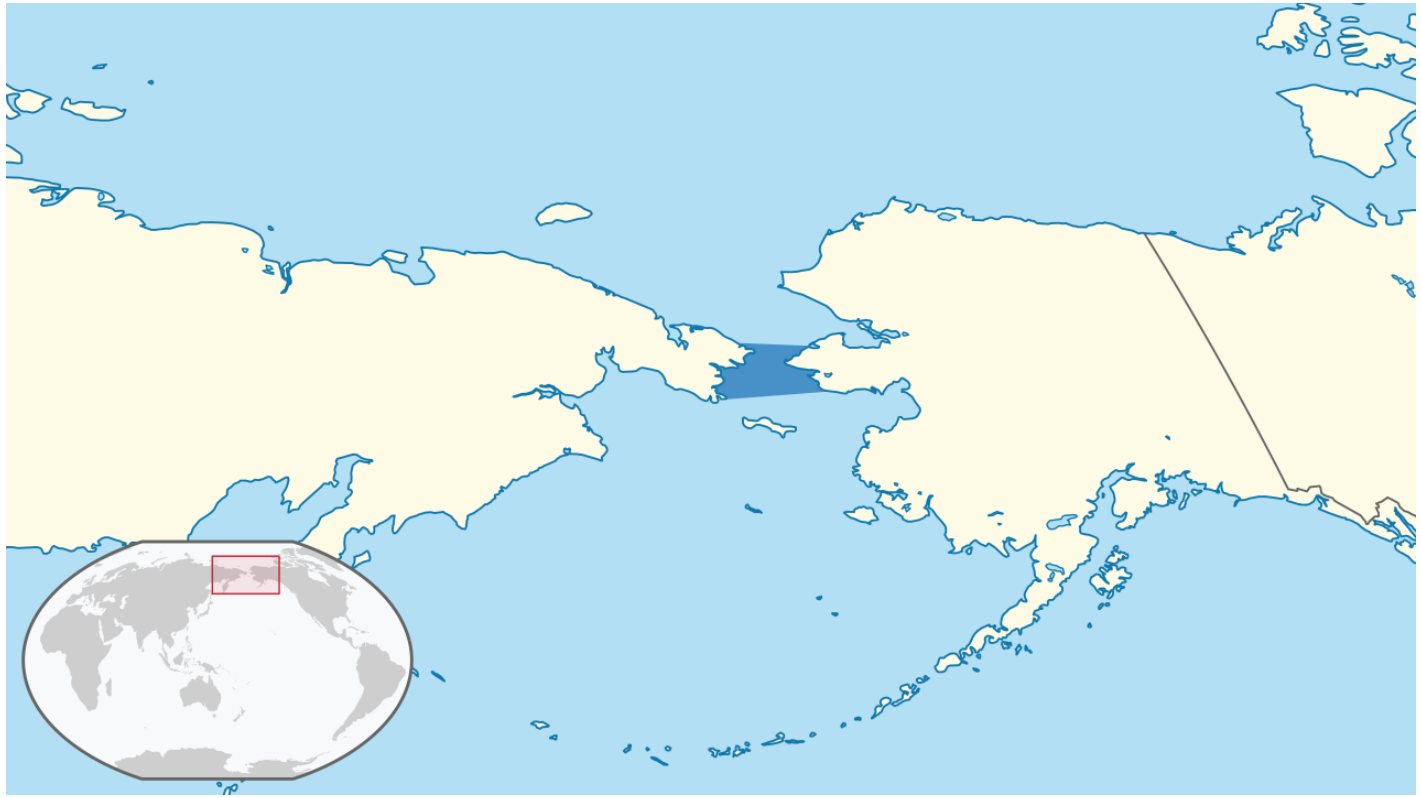

SSBCrack EXAMS

**Q. Which is the Broadest strait in the world?**

A. Palk Strait

B. Messina Strait

C. Mozambique Strait

D. None of these

SSBCrack EXAMS

# Q. Which is the Broadest strait in the world?

A. Palk Strait

B. Messina Strait

C. **Mozambique Strait**

D. None of these

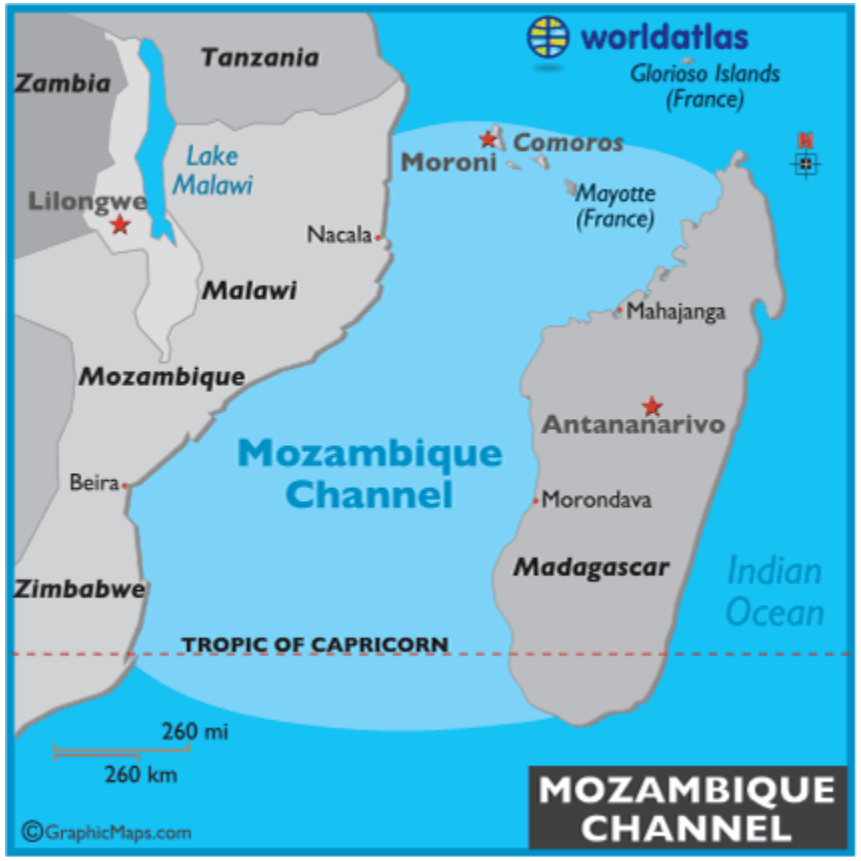

SSBCrack EXAMS

**Q. The historic city of Kyoto in Japan is a UNESCO World Heritage Site primarily recognized for its?**

A. Traditional tea houses

B. Samurai castles

C. Shinto shrines and Buddhist temples

D. Modern skyscrapers

SSBCrack EXAMS

**Q. The historic city of Kyoto in Japan is a UNESCO World Heritage Site primarily recognized for its?**

A. Traditional tea houses

B. Samurai castles

**C. Shinto shrines and Buddhist temples**

D. Modern skyscrapers

SSBCrack EXAMS

**Q. Name an astronomical observatory built in 18th-century Rajasthan.**

A. Red Ford

B. Qutub Minar

C. Jantar Mantar

D. None of these

SSBCrack EXAMS

**Q. Name an astronomical observatory built in 18th-century Rajasthan.**

A. Red Ford

B. Qutub Minar

**C. Jantar Mantar**

D. None of these

SSBCrack EXAMS

**Q. Which European city is home to the historic Palace and Park of Versailles, a UNESCO World Heritage Site.**

A. London

B. Paris

C. Rome

D. Madrid

SSBCrack EXAMS

**Q. Which European city is home to the historic Palace and Park of Versailles, a UNESCO World Heritage Site.**

A. London

**B. Paris**

C. Rome

D. Madrid

SSBCrack EXAMS

**Q. In Which Year Rani Ki Vav (The Queen's Stepwell ) is as declared UNESCO World Heritage Site?**

A. 2016

B. 2007

C. 2014

D. 2018

SSBCrack EXAMS

**Q. In Which Year Rani Ki Vav (The Queen's Stepwell ) is as declared UNESCO World Heritage Site?**

A. 2016

B. 2007

**C. 2014**

D. 2018

SSBCrack EXAMS

**Q. Which of the following is not a UNESCO Heritage Site?**

A. Ellora Caves

B. Amarnath Caves

C. Elephanta Caves

D. Ajanta Caves

SSBCrack EXAMS

**Q. Which of the following is not a UNESCO Heritage Site?**

A. Ellora Caves

**B. Amarnath Caves**

C. Elephanta Caves

D. Ajanta Caves

SSBCrack EXAMS

**Q. In which State Rock Shelters of Bhimbetka is situated?**

A. Madhya Pradesh

B. Uttar Pardesh

C. Tamil Nadu

D. Bihar

SSBCrack EXAMS

**Q. In which State Rock Shelters of Bhimbetka is situated?**

A. **Madhya Pradesh**

B. Uttar Pardesh

C. Tamil Nadu

D. Bihar

SSBCrack EXAMS

**Q. Which UNESCO Heritage site is not situated in Tamil Nadu?**

A. Airavatesvara Temple

B. Champaner - Pavagadh Archaeological Park

C. Shore Temple

D. Pancha Ratha

SSBCrack EXAMS

**Q. Which UNESCO Heritage site is not situated in Tamil Nadu?**

A. Airavatesvara Temple

B. Champaner - Pavagadh Archaeological Park**(Gujrat)**

**C. Shore Temple**

D. Pancha Ratha

The state of Tamil Nadu has at least five world heritage sites; these are the big **temple of Brihdeeshwarar Temple, Airavateshwarar Temple, Mahabalipuram monuments and Nilgiri Mountain Railways**.
The Shore Temple is a complex of temples and shrines that overlooks the shore of the Bay of Bengal. It is located in Mahabalipuram, about 60 km south of Chennai in Tamil Nadu, India. It is a structural temple, built with blocks of granite, dating from the 8th century AD.

SSBCrack EXAMS

**Q. Which of the following statement is not true about Ajanta caves?**

A. Ajanta caves were tagged as the UNESCO World Heritage Sites in 1983.

B. Currently, these caves are taken care of by the Archeological Survey of India.

C. The general style of paintings at The Ajanta caves seems to have influenced paintings in Tibet and Sri Lanka.

D. Ajanta caves were excavated between the 12th century and 16th centuries.

SSBCrack EXAMS

**Q. Which of the following statement is not true about Ajanta caves?**

A. Ajanta caves were tagged as the UNESCO World Heritage Sites in 1983.

B. Currently, these caves are taken care of by the Archeological Survey of India.

C. The general style of paintings at The Ajanta caves seems to have influenced paintings in Tibet and Sri Lanka.

**D. Ajanta caves were excavated between the 12th century and 16th centuries.**

SSBCrack EXAMS

**Q. Which of the following statement is true about Ajanta caves?**

A. Ajanta caves were excavated between the 2nd century and 6th century.

B. They depict the story of Jainism

C. Ajanta caves are excavated in an elephant shoe-shaped rock surface.

D. The caves are believed to be made in 2 distinct periods: Gupta period and Vakataka, period.

SSBCrack EXAMS

**Q. Which of the following statement is true about Ajanta caves?**

A. **Ajanta caves were excavated between the 2nd century and 6th century.**

B. They depict the story of Jainism

C. Ajanta caves are excavated in an elephant shoe-shaped rock surface.

D. The caves are believed to be made in 2 distinct periods: Gupta period and Vakataka, period.

SSBCrack EXAMS

**Q. Where Ellora caves are situated?**

A. Madhya Pradesh

B. Maharashtra

C. Andhra Pradesh

D. Rajasthan

SSBCrack EXAMS

**Q. Where Ellora caves are situated?**

A. Madhya Pradesh

**B. Maharashtra**

C. Andhra Pradesh

D. Rajasthan

SSBCrack EXAMS

**Q. Where are The Elephanta Caves situated in India?**

A. Kerala

B. Tamil Nadu

C. Maharashtra

D. Madhya Pradesh

SSBCrack EXAMS

**Q. Where are The Elephanta Caves situated in India?**

A. Kerala

B. Tamil Nadu

**C. Maharashtra**

D. Madhya Pradesh

SSBCrack EXAMS

**Q. Which of the following statement is not true about Sanchi Stupa?**

A. It is situated at Sanchi in Raisen district of Madhya Pradesh.

B. It is situated in Aurangabad district of Maharashtra

C. Sanchi tagged as the World Heritage site by UNESCO in 1989.

D. Stupa at Sanchi is the oldest stone composition in India and was originally commissioned by the emperor Bindusara.

SSBCrack EXAMS

**Q. Which of the following statement is not true about Sanchi Stupa?**

A. It is situated at Sanchi in Raisen district of Madhya Pradesh.

**B. It is situated in Aurangabad district of Maharashtra**

C. C. Sanchi tagged as a World Heritage site by UNESCO in 1989.

**D. Stupa at Sanchi is the oldest stone composition in India and was originally commissioned by the emperor Bindusara.**

SSBCrack EXAMS

**Q. Who is the Architect of the Taj Mahal?**

A. Ustad Ahmed Lahori

B. Mumtaj Mahal

C. Shah Jahan

D. Shershah Suri

SSBCrack EXAMS

# Q. Who is the Architect of the Taj Mahal?

A. **Ustad Ahmed Lahori**

B. Mumtaj Mahal

C. Shah Jahan

D. Shershah Suri

Ustad Ahmad Lahori was an architect from the South Asia-based Mughal Empire, who is said to have been the chief architect of the Taj Mahal in Agra, built between 1632 and 1648 during the rule of Emperor Shah Jahan.

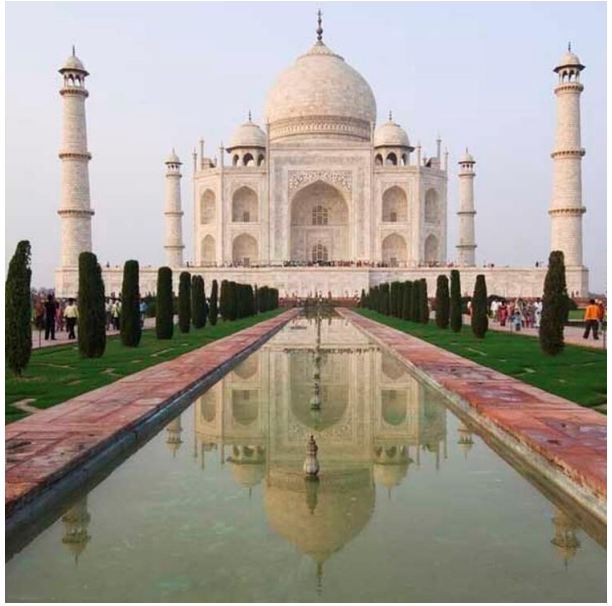

SSBCrack EXAMS

**Q. Neora Valley National Park is known as the land of which of the following elegant species?**

A. One Horned Rhino

B. Slender Billed Vulture

C. Red Panda

D. Great Indian Bustard

SSBCrack EXAMS

**Q. Neora Valley National Park is known as the land of which of the following elegant species?**

A. One Horned Rhino

B. Slender Billed Vulture

**C. Red Panda**

D. Great Indian Bustard

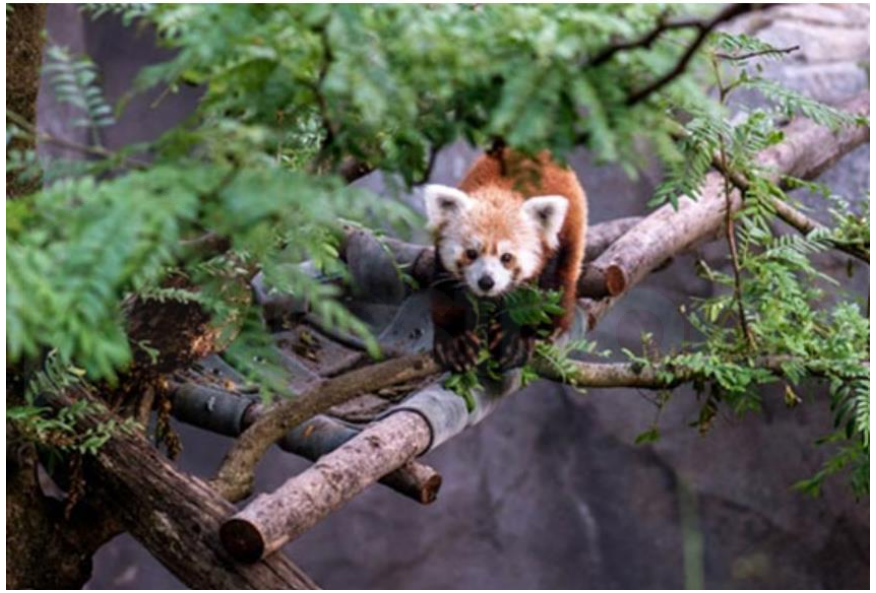

•It is situated in the **Kalimpong subdivision under Darjeeling District, West Bengal.**
•**The land of elegant Red Panda** in the pristine undisturbed natural habitat with rugged inaccessible hilly terrain and rich diverse flora and fauna together make the park an important wilderness zone.
•**Neora River,** which is a major source of water in Kalimpong flows through the park.

SSBCrack EXAMS

**Q. Consider the following statements regarding Ranthambhore National Park:**

**1. The park lies at the junction of the Aravali and Vindhya hill ranges.**

**2. River Luni flows through the park, enriching its landscape and supporting the diverse ecosystem in the area.**

**Which of the statements given above is/are correct?**

A. 1 only

B. 2 only

C. Both 1 and 2

D. Neither 1 nor 2

SSBCrack EXAMS

**Q. Consider the following statements regarding Ranthambhore National Park:**

**1. The park lies at the junction of the Aravali and Vindhya hill ranges.**

**2. River Luni flows through the park, enriching its landscape and supporting the diverse ecosystem in the area.**

**Which of the statements given above is/are correct?**

A. **1 only**

B. 2 only

C. Both 1 and 2

D. Neither 1 nor 2

SSBCrack EXAMS

**Q. Which one of the following protected areas is included in the Northern Aravalli leopard wildlife corridor?**

A. Asola-Bhati Wildlife Sanctuary

B. Kutch Desert Wildlife Sanctuary

C. Takhni Rehampur Wildlife Sanctuary

D. Bandli Wildlife Sanctuary

SSBCrack EXAMS

**Q. Which one of the following protected areas is included in the Northern Aravalli leopard wildlife corridor?**

A. Asola-Bhati Wildlife Sanctuary

B. Kutch Desert Wildlife Sanctuary

C. Takhni Rehampur Wildlife Sanctuary

D. Bandli Wildlife Sanctuary

SSBCrack EXAMS

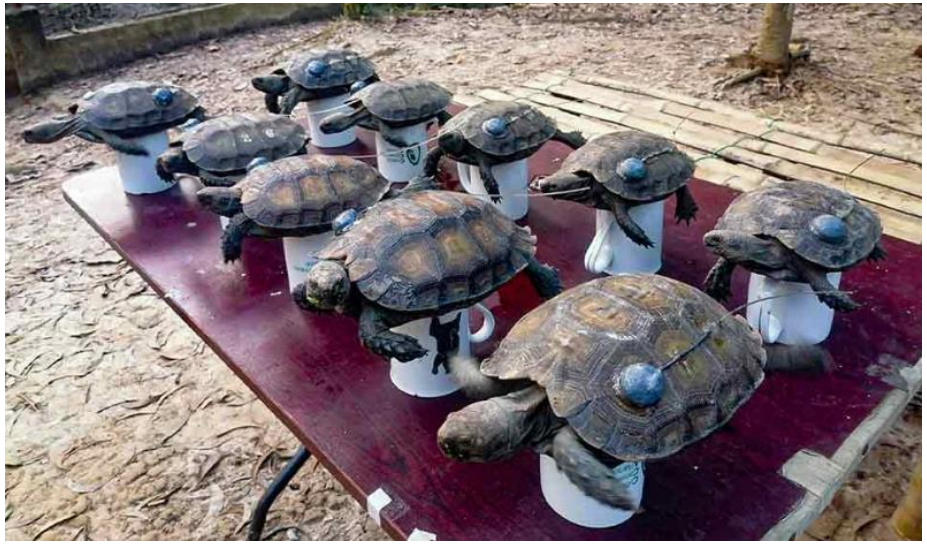

**Q. Ten captive-bred Asian Giant Tortoises (Manouria emys), one of the largest tortoise species in mainland Asia, were recently released into which National Park of India?**

A. Ntangki National Park

B. Periyar National Park

C. Pench National Park

D. More than one of the above

SSBCrack EXAMS

**Q. Ten captive-bred Asian Giant Tortoises (Manouria emys), one of the largest tortoise species in mainland Asia, were recently released into which National Park of India?**

A. **Ntangki National Park**

B. Periyar National Park

C. Pench National Park

D. More than one of the above

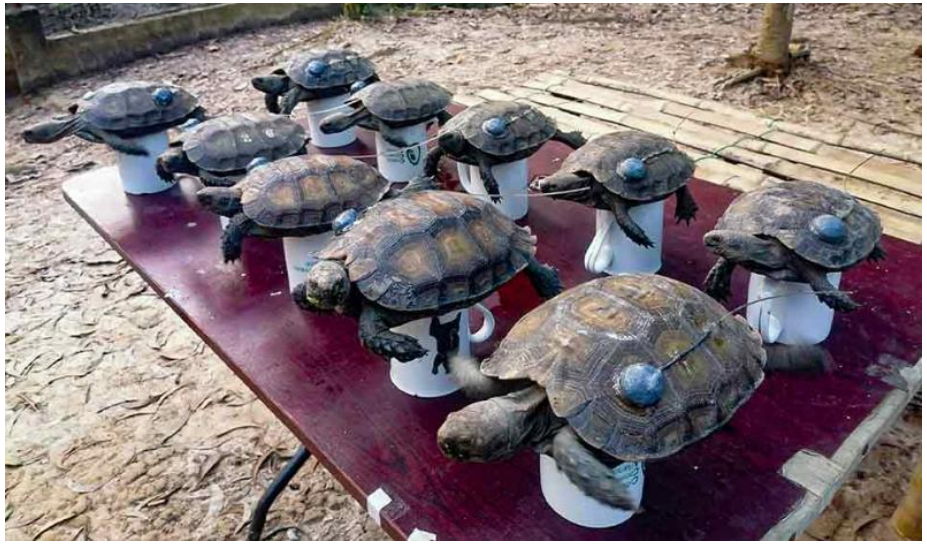

•In an effort to conserve one of the largest tortoise species in mainland Asia, **ten captive-bred Asian Giant Tortoises (Manouria emys) were recently released into Ntangki National Park in Peren district, India.**

SSBCrack EXAMS

**Q. Keibul Lamjao National Park is located on which lake?**

A. Kolleru Lake

B. Wular Lake

C. Dal Lake

D. Loktak Lake

SSBCrack EXAMS

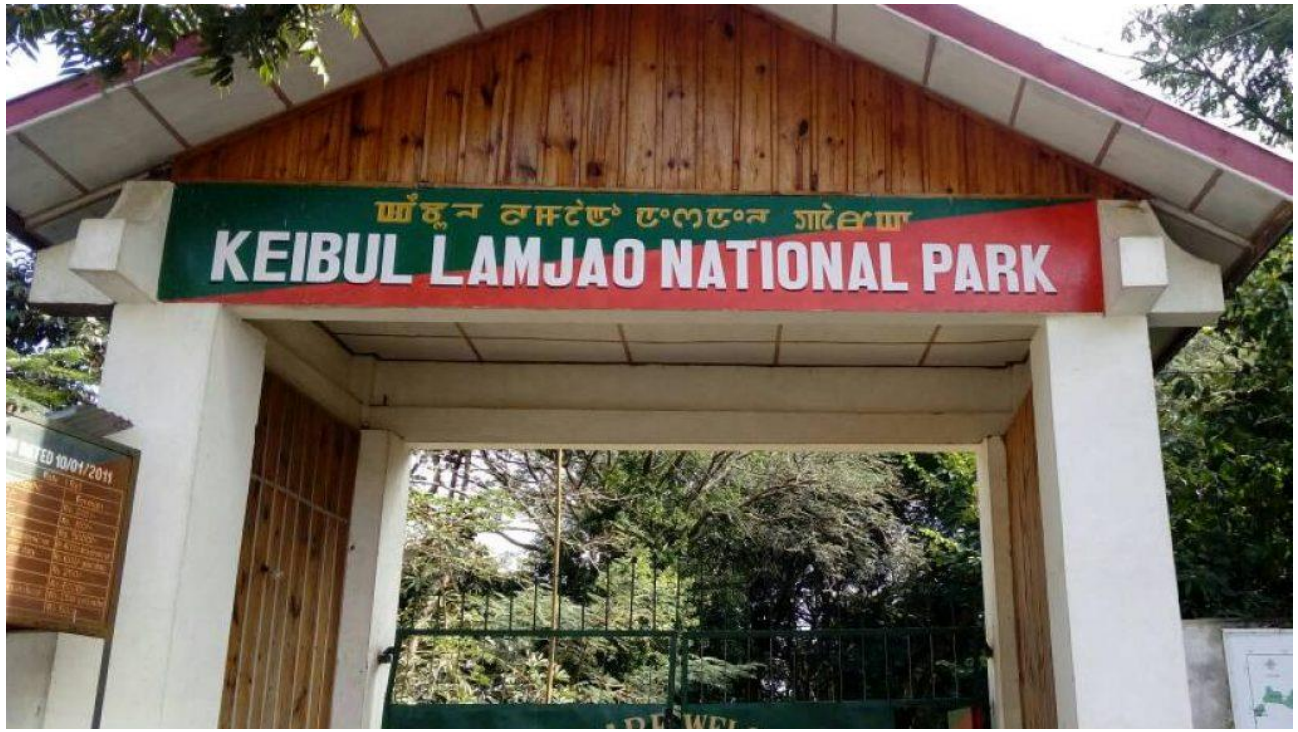

**Q. Keibul Lamjao National Park is located on which lake?**

A. Kolleru Lake

B. Wular Lake

C. Dal Lake

**D. Loktak Lake**

SSBCrack EXAMS

**Q. Pin Valley National Park is located in**

A. Himachal Pradesh

B. Jammu & Kashmir

C. Punjab

D. Gujarat

SSBCrack EXAMS

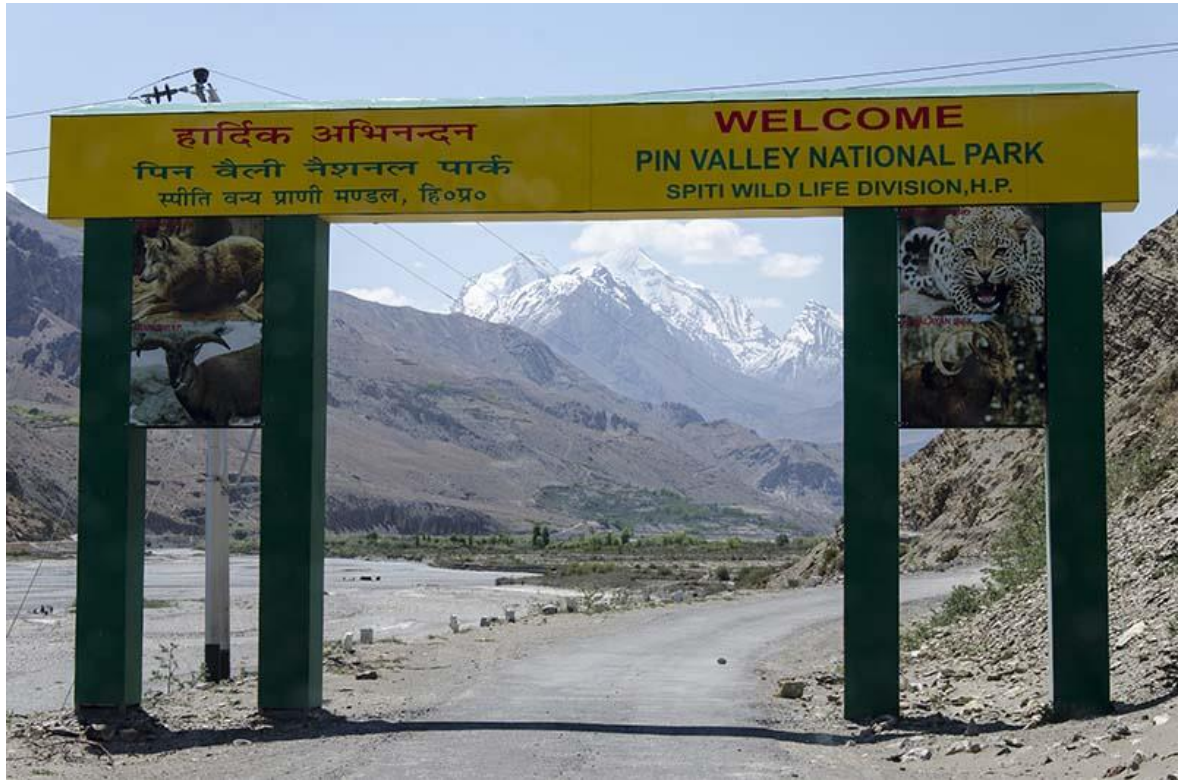

**Q. Pin Valley National Park is located in**

A. Himachal Pradesh

B. Jammu & Kashmir

C. Punjab

D. Gujarat

SSBCrack EXAMS

**Q. Which of the following parks is located in Jammu & Kashmir?**

A. Dachigam National Park

B. Rajaji National Park

C. Jim Corbett National Park

D. Nameri National park

SSBCrack EXAMS

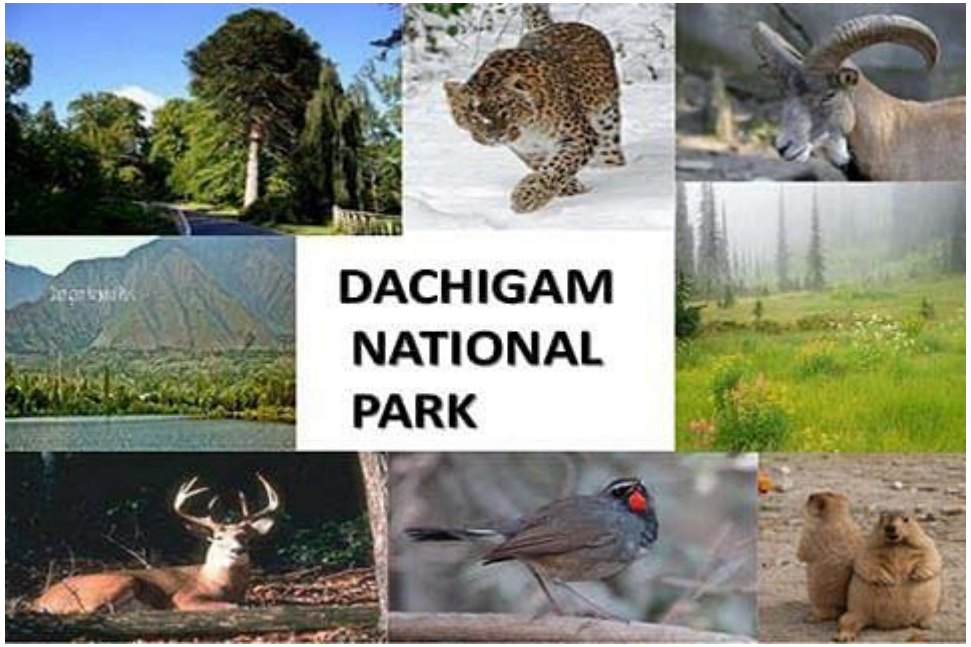

**Q. Which of the following parks is located in Jammu & Kashmir?**

A. Dachigam National Park

B. Rajaji National Park

C. Jim Corbett National Park

D. Nameri National park

SSBCrack EXAMS

**Q. Bandipur National Park Is In**

A. Kerala

B. Rajasthan

C. Tamil Nadu

D. Karnataka

SSBCrack EXAMS

# Q. Bandipur National Park Is In

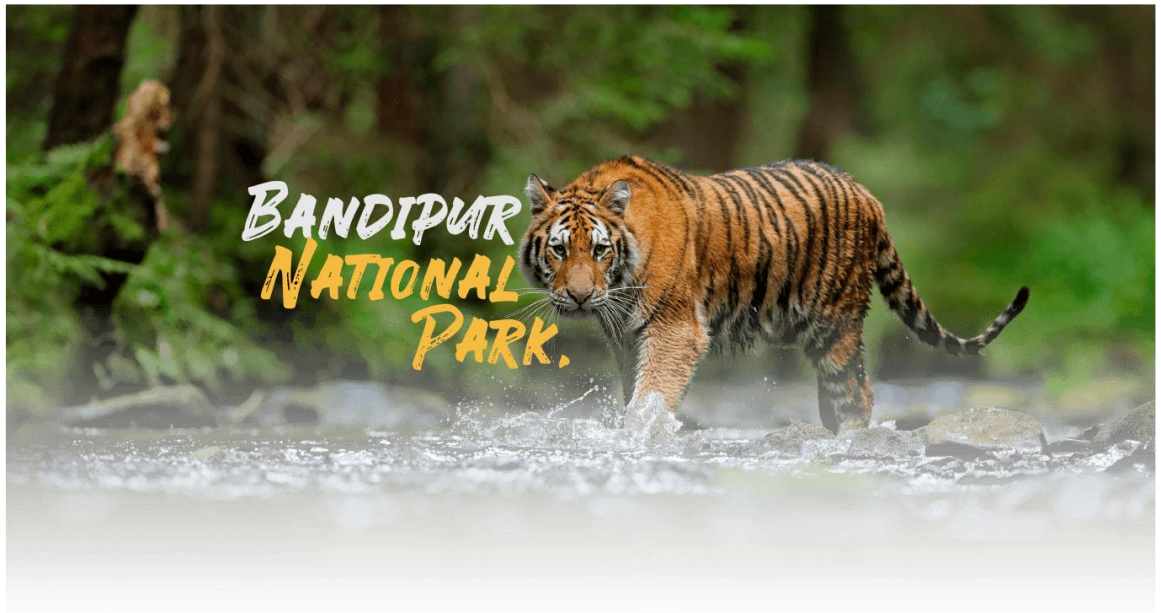

A. Kerala

B. Rajasthan

C. Tamil Nadu

**D. Karnataka**

SSBCrack EXAMS

**Q. Valmiki National Park located at**

A. Himachal Pradesh

B. Punjab

C. Uttarakhand

D. Bihar

SSBCrack EXAMS

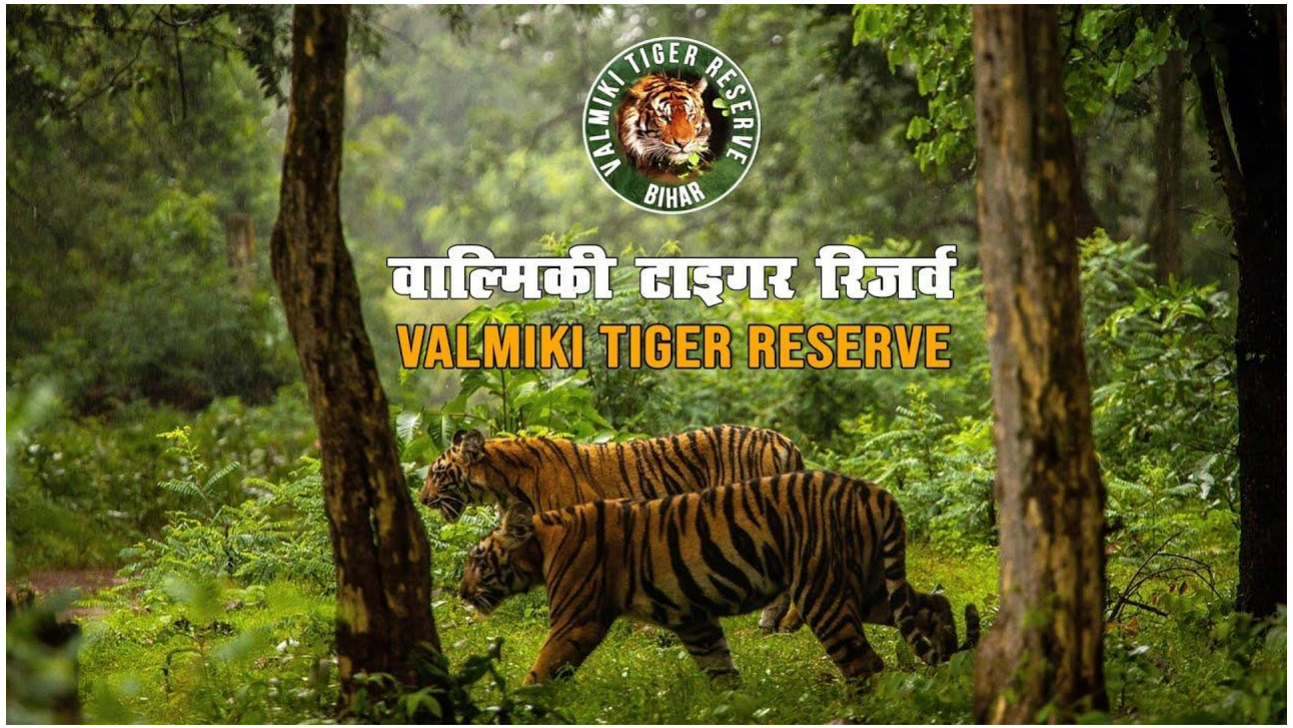

**Q. Valmiki National Park located at**

A. Himachal Pradesh

B. Punjab

C. Uttarakhand

**D. Bihar**

SSBCrack EXAMS

**Q. Ranthambore National Park Is Located In-**

A. Himachal Pradesh

B. Punjab

C. Uttarakhand

D. Rajasthan

SSBCrack EXAMS

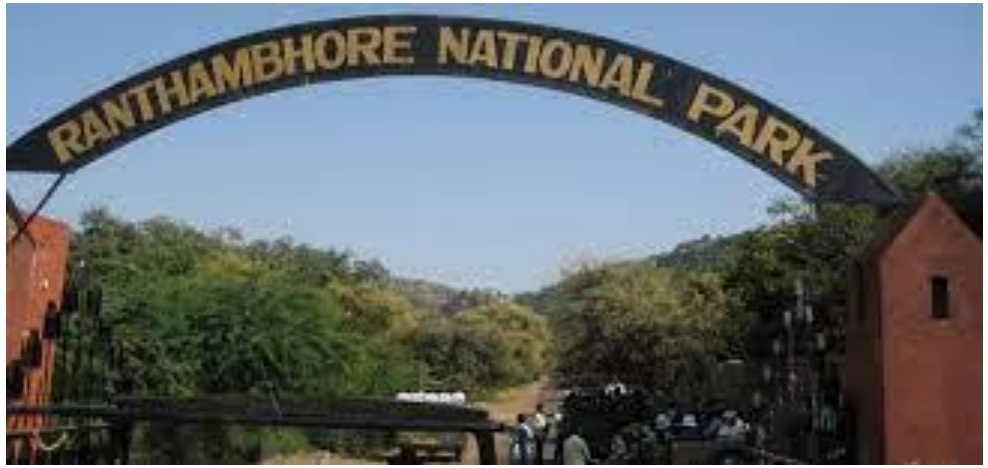

**Q. Ranthambore National Park Is Located In-**

A. Himachal Pradesh

B. Punjab

C. Uttarakhand

**D. Rajasthan**

SSBCrack EXAMS

**Q. Article _____ of the Constitution of India deals with the freedom to manage religious affairs.**

A. 21

B. 26

C. 51

D. 56

SSBCrack EXAMS

**Q. Article _____ of the Constitution of India deals with the freedom to manage religious affairs.**

A. 21

**B. 26**

C. 51

D. 56

- Article 26 of the Indian constitution is related to 'freedom to manage religious affairs '.
- Article 26 is available to only Citizens of India and not to aliens.
- In the Indian constitution, the right to freedom of religion is described from Article 25 to Article 28.
- Article 26 is a fundamental right in the Indian constitution.
- Article 26 allows every religious group to establish and maintain institutions for religious and charitable purposes.

SSBCrack EXAMS

**Q. Which Fundamental Right talks about the protection of the interest of minorities?**

A. Right to Education

B. Right Against Exploitation

C. Right to Constitutional Remedies

D. Cultural and Educational Rights

SSBCrack EXAMS

**Q. Which Fundamental Right talks about the protection of the interest of minorities?**

A. Right to Education

B. Right Against Exploitation

C. Right to Constitutional Remedies

**D. Cultural and Educational Rights**

- Two articles 29 and 30 have been kept in the original constitution for cultural & educational rights.
- According to which all have been given the fundamental right to follow their culture and propagate and get a compulsory basic education.
- People of different religions and cultures live in our country, in which minorities have also been given special rights so that they can adapt and propagate their religion, culture, and education.

SSBCrack EXAMS

**Q. The original Constitution of India was handwritten by _____.**

A. Rafi Ahmed Kidwai

B. Kailash Nath Katju

C. Prem Behari Narain Raizada

D. Kanaiyalal Meneklal Munshi

SSBCrack EXAMS

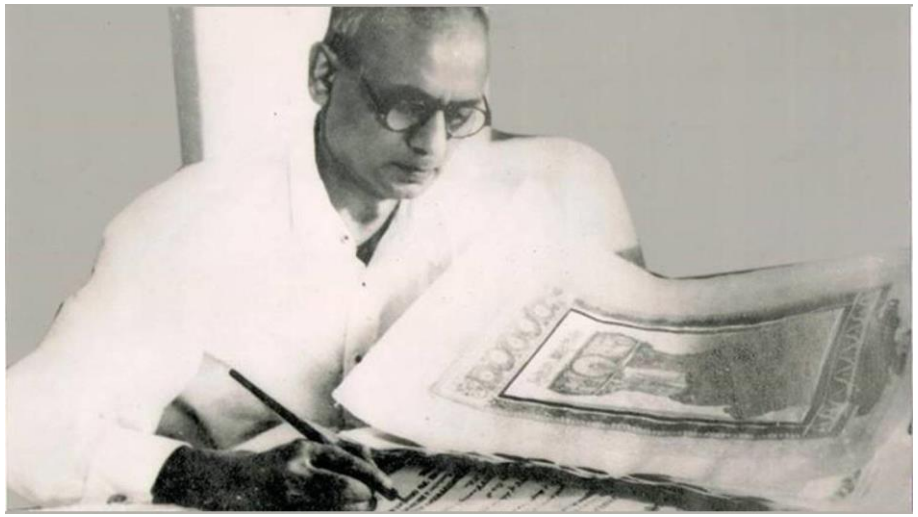

**Q. The original Constitution of India was handwritten by _____.**

A. Rafi Ahmed Kidwai

B. Kailash Nath Katju

**C. Prem Behari Narain Raizada**

D. Kanaiyalal Meneklal Munshi

SSBCrack EXAMS

**Q. The Tenth schedule to the constitution is:**

A. Provisions regarding validation of certain Acts and Regulations

B. Provisions regarding disqualification on ground of defection

C. Provisions regarding the Administration and Control of Scheduled Areas and Scheduled Tribes

D. Provisions regarding the Administration of Tribal Areas in the States of Assam, Meghalaya, Tripura, and Mizoram

SSBCrack EXAMS

**Q. The Tenth schedule to the constitution is:**

A. Provisions regarding validation of certain Acts and Regulations

**B. Provisions regarding disqualification on ground of defection**

C. Provisions regarding the Administration and Control of Scheduled Areas and Scheduled Tribes

D. Provisions regarding the Administration of Tribal Areas in the States of Assam, Meghalaya, Tripura, and Mizoram

SSBCrack EXAMS

**Q. The Central Government's initiative aimed at bringing masses within the formal banking system is called:**

A. Jan Bank Yojana

B. Jan Dhan Yojana

C. Jan Aadmi Yojana

D. Jan Rupaya Yojana

SSBCrack EXAMS

**Q. The Central Government's initiative aimed at bringing masses within the formal banking system is called:**

A. Jan Bank Yojana

**B. Jan Dhan Yojana**

C. Jan Aadmi Yojana

D. Jan Rupaya Yojana

•The Pradhan Mantri **Jan Dhan Yojana** was launched on 28th August 2014 by Prime Minister Narendra Modi.
•It also entered into the **Guinness Book of World Record** for having **most bank accounts opened in one week.**
•The scheme sought to financially empower the poor by providing them access to the formal banking system.

SSBCrack EXAMS

**Q. When did PM Narendra Modi announce National Hydrogen Mission to generate hydrogen from green energy sources?**

A. May 2021

B. November 2021

C. August 2021

D. January 2021

SSBCrack EXAMS

**Q. When did PM Narendra Modi announce National Hydrogen Mission to generate hydrogen from green energy sources?**

A. May 2021

B. November 2021

C. **August 2021**

D. January 2021

- **Prime Minister launched the National Hydrogen Mission on India's 75th Independence Day i.e. 15th August 2021.**
- The Mission aims to aid the government in meeting its climate targets and making India a green hydrogen hub.
- This will help in meeting the target of production of 5 million tonnes of Green hydrogen by 2030 and the related development of renewable energy capacity.

SSBCrack EXAMS

**Q. Pradhan Mantri Awas Yojana is under which Ministry?**

A. Ministry of Housing and Urban Affairs

B. Ministry of Finance

C. Ministry of Human resource development

D. None of the above

SSBCrack EXAMS

**Q. Pradhan Mantri Awas Yojana is under which Ministry?**

A. Ministry of Housing and Urban Affairs

B. Ministry of Finance

C. Ministry of Human resource development

D. None of the above

SSBCrack EXAMS

**Q. When was Jal Shakti Abhiyan launched?**

A. 26th January 2021

B. 14th January 2022

C. 22 March 2021

D. 22 March 2022

SSBCrack EXAMS

**Q. When was Jal Shakti Abhiyan launched?**

A. 26th January 2021

B. 14th January 2022

**C. 22 March 2021**

D. 22 March 2022

SSBCrack EXAMS

**Q. Which of the following scheme come under the Ministry of Commerce and Industry?**

A. Swachh Bharat Abhiyan

B. National Bal Swachhta

C. National Digital Heath Mission

D. Make in India

SSBCrack EXAMS

**Q. Which of the following scheme come under the Ministry of Commerce and Industry?**

A. Swachh Bharat Abhiyan

B. National Bal Swachhta

C. National Digital Heath Mission

**D. Make in India**

SSBCrack EXAMS

**Q. Pradhan Mantri Garib Kalyan Yojana was launched in which year?**

A. 2014

B. 2016

C. 2017

D. 2019

SSBCrack EXAMS

**Q. Pradhan Mantri Garib Kalyan Yojana was launched in which year?**

A. 2014

**B. 2016**

C. 2017

D. 2019

The Pradhan Mantri Garib Kalyan Yojana was launched in 2016 and came into effect on 17 December 2016 under the Ministry of Finance.

SSBCrack EXAMS

**Q. Which of the following are the benefits of the Pradhan Mantri Garib Kalyan Package?**

A. An insurance cover of Rs 50 Lakh

B. Free LPG Cylinders to the BPL families for one month

C. Free Pulses for the next three months under PM Garib Kalyan Ann Yojana

D. Both A and C are correct

SSBCrack EXAMS

**Q. Which of the following are the benefits of the Pradhan Mantri Garib Kalyan Package?**

A. An insurance cover of Rs 50 Lakh

B. Free LPG Cylinders to the BPL families for one month

C. Free Pulses for the next three months under PM Garib Kalyan Ann Yojana

**D. Both A and C are correct**

SSBCrack EXAMS

**Q. Which of the following statement is/are true regarding the Aarogya Setu app?**

A. It uses GPS and Bluetooth features of smartphones to track the infection.

B. Aarogya Setu is a COVID-19 tracking app

C. The government has launched the app in 11 different languages.

D. All the above are correct

SSBCrack EXAMS

**Q. Which of the following statement is/are true regarding the Aarogya Setu app?**

A. It uses GPS and Bluetooth features of smartphones to track the infection.

B. Aarogya Setu is a COVID-19 tracking app

C. The government has launched the app in 11 different languages.

**D. All the above are correct**

SSBCrack EXAMS

# Which was the first Indian product to get the geographical indication tag?

A. Aranmula Kannadi

B. Darjeeling Tea

C. Katarina Rice

D. Madhubani Paintings

SSBCrack EXAMS

# Which was the first Indian product to get the geographical indication tag?

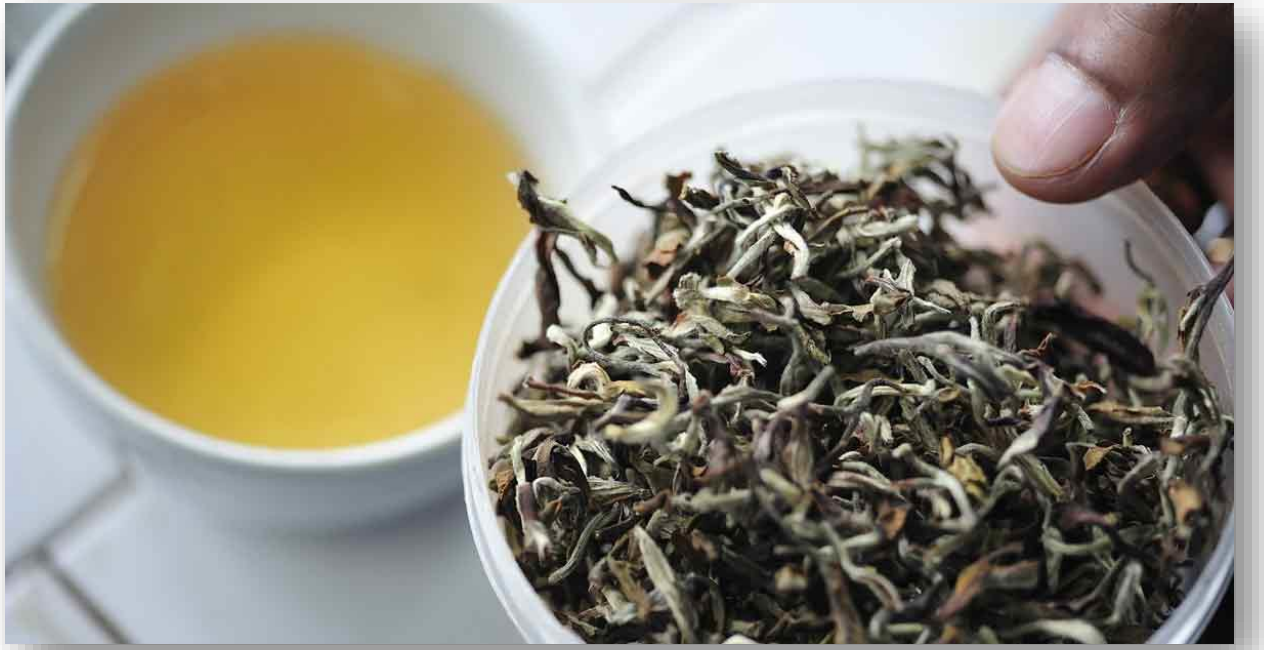

A. Aranmula Kannadi

**B. Darjeeling Tea**

C. Katarina Rice

D. Madhubani Paintings

SSBCrack EXAMS

# Geographical Indication (GI) tag is given as per the ...

A. Indian Copyright Act, 1957

B. New Design Act, 2000

C. Patent Act, 1970

D. Geographical Indications (Registration and Protection) Act,1999

SSBCrack EXAMS

# Geographical Indication (GI) tag is given as per the ...

A. Indian Copyright Act, 1957

B. New Design Act, 2000

C. Patent Act, 1970

**D. Geographical Indications (Registration and Protection) Act,1999**

SSBCrack EXAMS

# Who issues GI tag in India?

A. Geographical Indication Registry

B. The patent authority of India

C. World Trade Organisation

D. Ministry of Finance, Govt. of India

SSBCrack EXAMS

# Who issues GI tag in India?

A. **Geographical Indication Registry**

B. The patent authority of India

C. World Trade Organisation

D. Ministry of Finance, Govt. of India

सत्यमेव जयते

Geographical Indications Registry

SSBCrack EXAMS

# Which of the following is not matched correctly?

A. Chak-Hao (Black Rice): Manipur

B. Bandar Laddu: Andhra Pradesh

C. Aranmula Kannadi: Andhra Pradesh

D. Bardhaman Sitabhog: West Bengal

SSBCrack EXAMS

# Which of the following is not matched correctly?

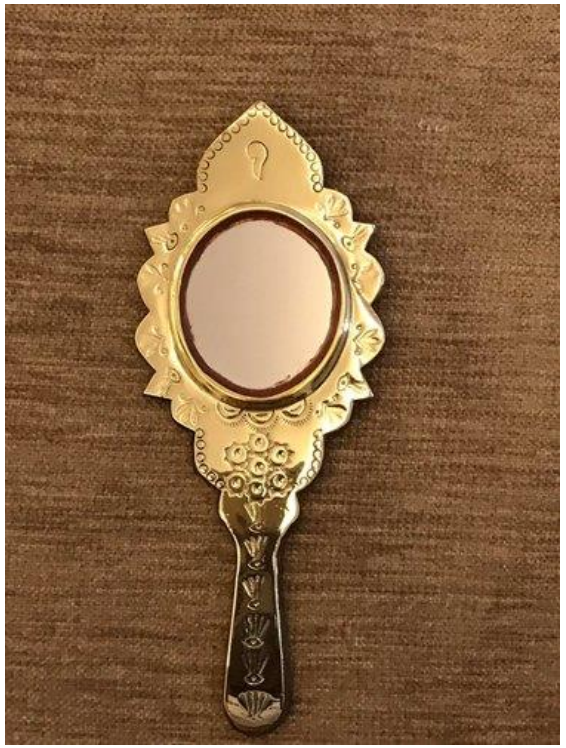

A. Chak-Hao (Black Rice): Manipur

B. Bandar Laddu: Andhra Pradesh

**C. Aranmula Kannadi: Andhra Pradesh**

D. Bardhaman Sitabhog: West Bengal

**Explanation:-** The second GI tag in India was given to Aranmula Kannadi (Handicraft) which is a mirror made in Kerala.

SSBCrack EXAMS

# Which of the following is matched correctly?

A. Tezpur Litchi: Nagaland

B. Patan Patola: Gujarat

C. Bhalia Wheat: West Bengal

D. Bomkai Saree & Fabrics: Andhra Pradesh

SSBCrack EXAMS

# Which of the following is matched correctly?

A. Tezpur Litchi: Nagaland

**B. Patan Patola: Gujarat**

C. Bhalia Wheat: West Bengal

D. Bomkai Saree & Fabrics: Andhra Pradesh

**Explanation:-** Patola is a double ikat woven sari, made in Patan, Gujarat. Patola Sarees are very expensive because these Sarees are worn only by those belonging to royal and aristocratic families during the Monarchy regime in India.

SSBCrack EXAMS

# Pokkali is a unique saline tolerant rice variety that is cultivated in which of the following state?

A. Andhra Pradesh

B. Odisha

C. Kerala

D. Karnataka

SSBCrack EXAMS

# Pokkali is a unique saline tolerant rice variety that is cultivated in which of the following state?

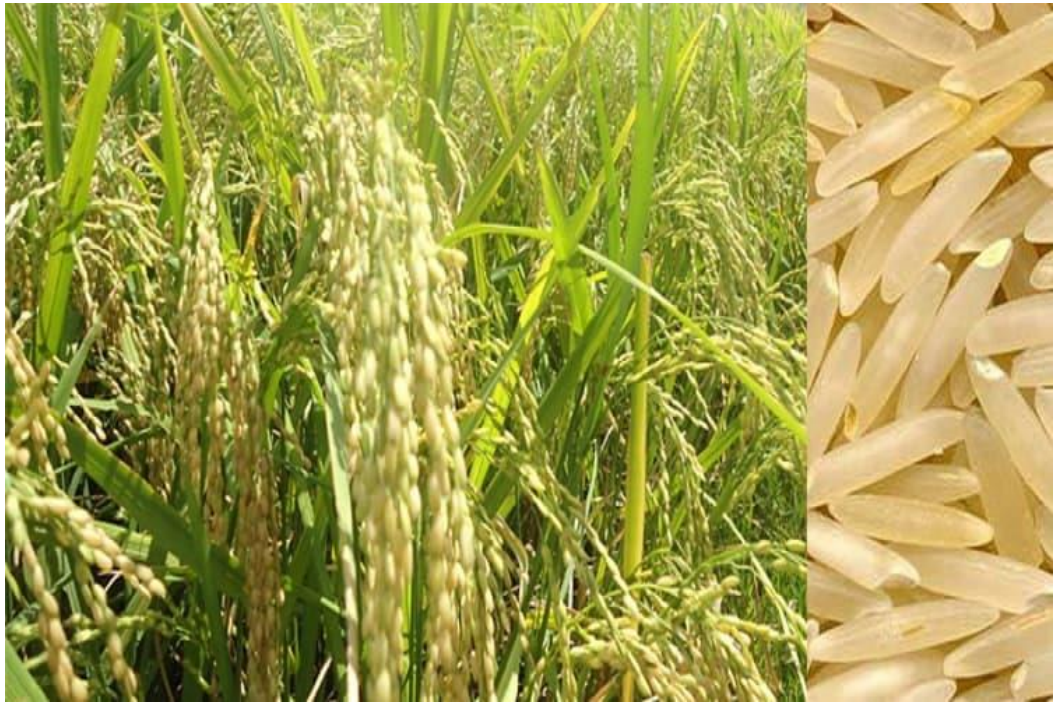

A. Andhra Pradesh

B. Odisha

C. **Kerala**

D. Karnataka

SSBCrack EXAMS

# What is the time limit of the GI tag?

A. 10 years

B. 20 years

C. 50 years

D. For an unlimited time

SSBCrack EXAMS

# What is the time limit of the GI tag?

A. **10 years**

B. 20 years

C. 50 years

D. For an unlimited time

SSBCrack EXAMS

# Where does the Banaganapalle mango hail from?

A. TN

B. Andhra Pradesh

C. Kerala

D. Karnataka

SSBCrack EXAMS

# Where does the Banaganapalle mango hail from?

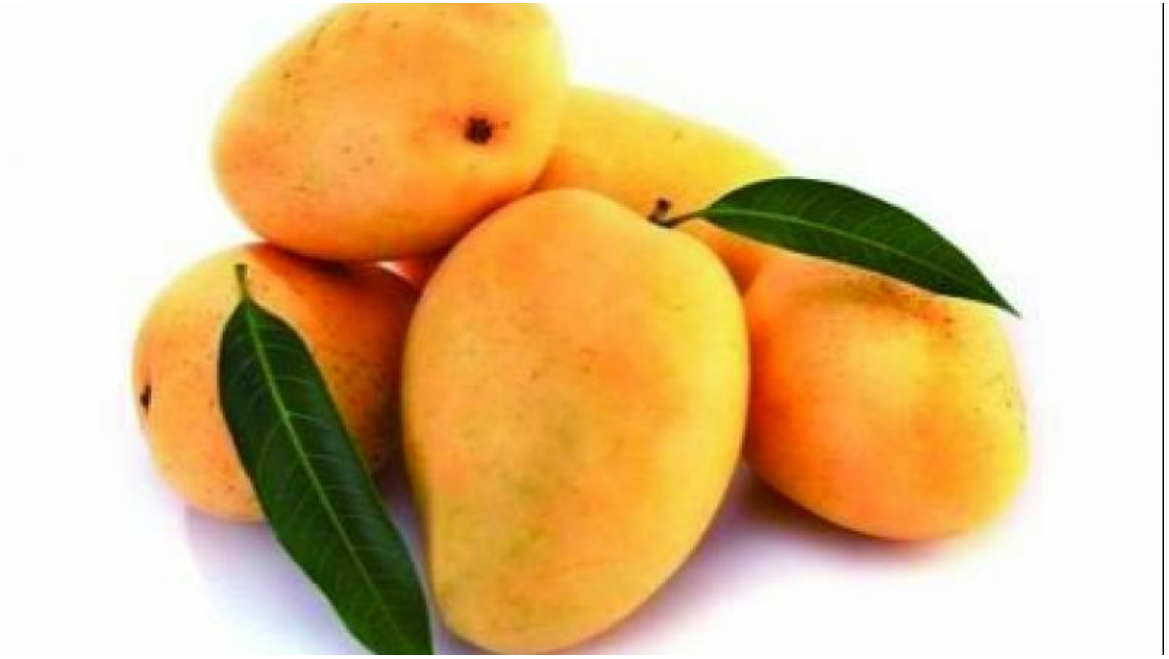

A. TN

**B. Andhra Pradesh**

C. Kerala

D. Karnataka

SSBCrack EXAMS

# SSB Interview Online Coaching 2025

SSB Interview: Live Classes In-Depth Lectures SSB Notes Mock Tests Current Affairs Defence Current Affairs.

5.0 (253)

## Content 18

Search in bundle

FILTER BY TYPE

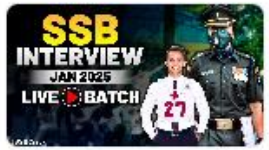


SSB Live Batch January 2025

Course • 969 Lessons 11 Trials

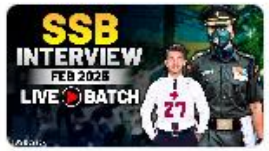


SSB Live Batch February 2025 - Enroll Now

Course • 1 Lessons 1 Trial

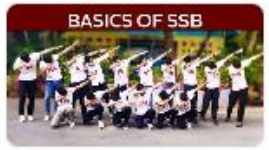


Basics of SSB Interview

Course • 68 Lessons

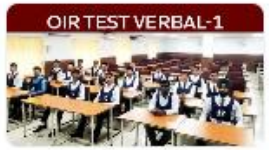


OIR Test - Verbal Reasoning - Part 1

Course • 618 Lessons

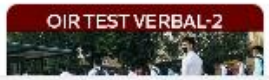


OIR Test - Verbal Reasoning - Part 2

Course • 401 Lessons

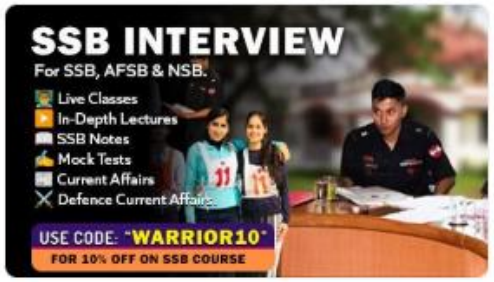


365 Days validity

₹ 6,999 ~~₹ 9,999~~ 30% OFF

BUY BUNDLE START A FREE TRIAL

What's included

18 Courses

Other Pricing Plans

Validity 30 Days

30 Days Validity

Details

₹4,999 ~~₹5,999~~ 17% off

BUY NOW

SSBCrack EXAMS

# AFCAT Exam Online Coaching 2025

AFCAT 2025: 🎥 Live Classes ▶️ In-Depth Lectures 📖 Study Notes ✍️ Mock Tests 📰 Current Affairs ⚔️ Defence Current Affairs.

★★★★★ 5.0 (147)

## Content 22

Search in bundle

FILTER BY TYPE

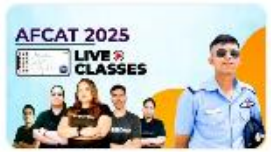


AFCAT 1 2025 Live Batch - 2

Course • 331 Lessons

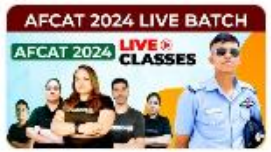


AFCAT 2 2024 Exam Answerkey | 09 - 11 Aug 2024 | Shift 1 & 2

Course • 228 Lessons 1 Trial

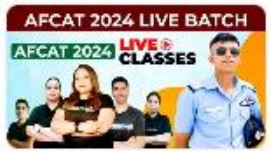


AFCAT 1 2024 Live Batch - 2

Course • 148 Lessons 2 Trials

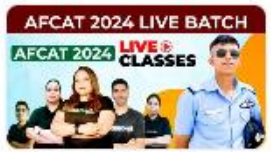


AFCAT 1 2024 Live Batch - 1

Course • 315 Lessons 1 Trial

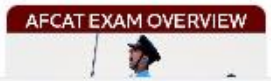


AFCAT Exam Overview

Course • 26 Lessons

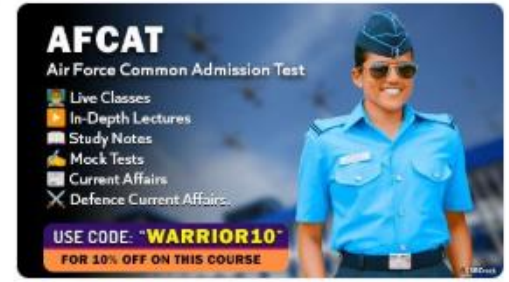


180 Days validity

₹ 4,999 ~~₹ 5,999~~ 17% OFF

BUY BUNDLE

START A FREE TRIAL

What's included

22 Courses

Other Pricing Plans

Validity 12 Months

365 Days Validity

Details

₹5,999 ~~₹7,999~~ 25% off

BUY NOW

## Bundles 13

View All

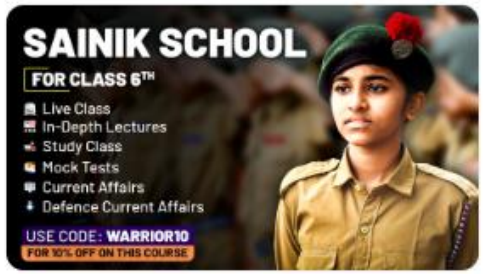


Sainik School Exam Course for Class 6

5 Courses

₹ 2,999 ~~₹ 5,999~~ 50% OFF

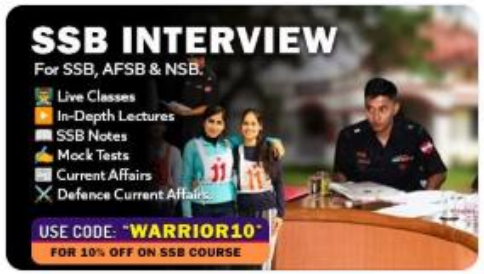


SSB Interview Online Coaching 2025

18 Courses

₹ 6,999 ~~₹ 9,999~~ 30% OFF

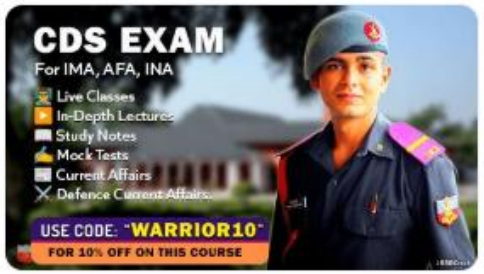


CDS Exam Online Coaching 2025

23 Courses

₹ 4,999 ~~₹ 5,999~~ 17% OFF

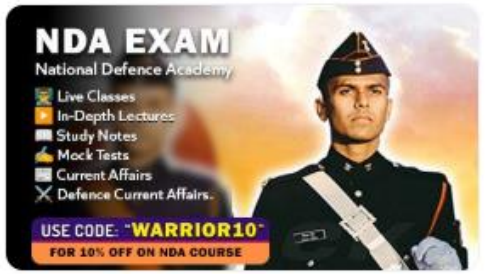


NDA Exam Online Coaching 2025

23 Courses

₹ 4,999 ~~₹ 5,999~~ 17% OFF

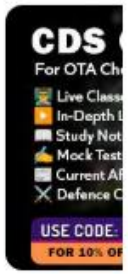

CDS Ex
Coachi

22 Cours

₹ 4,499

## Test series 07

View All

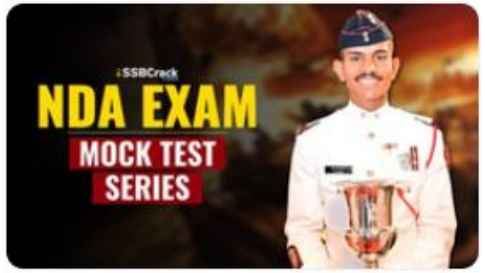


NDA Mock Test Series 2025

40 Tests

₹ 499 ~~₹ 999~~ 50% OFF

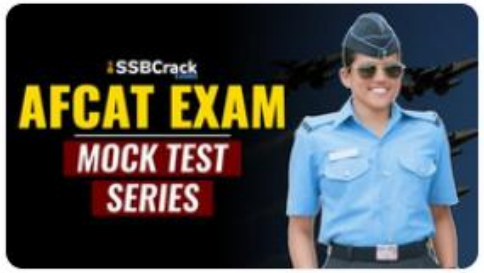


AFCAT Mock Test Series 2025

20 Tests

₹ 499 ~~₹ 999~~ 50% OFF

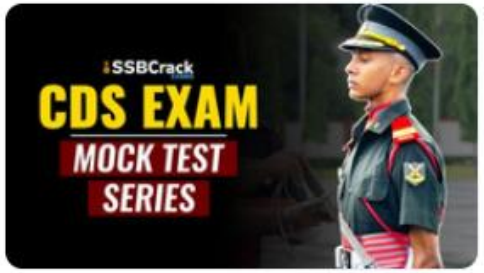


CDS Exam Mock Test Series 2025

30 Tests

₹ 499 ~~₹ 999~~ 50% OFF

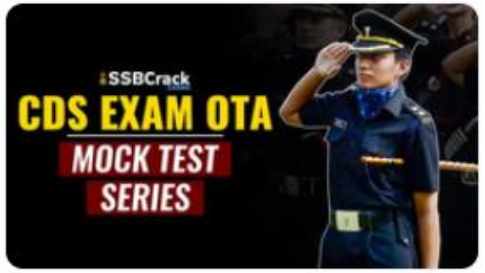


CDS OTA Exam Mock Test Series 2025

20 Tests

₹ 499 ~~₹ 999~~ 50% OFF

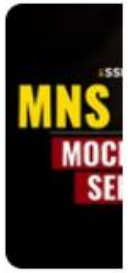

MNS M

20 Tests

₹ 499

SSBCrack EXAMS

# India's Most Popular Portal for Defence Exam Preparation

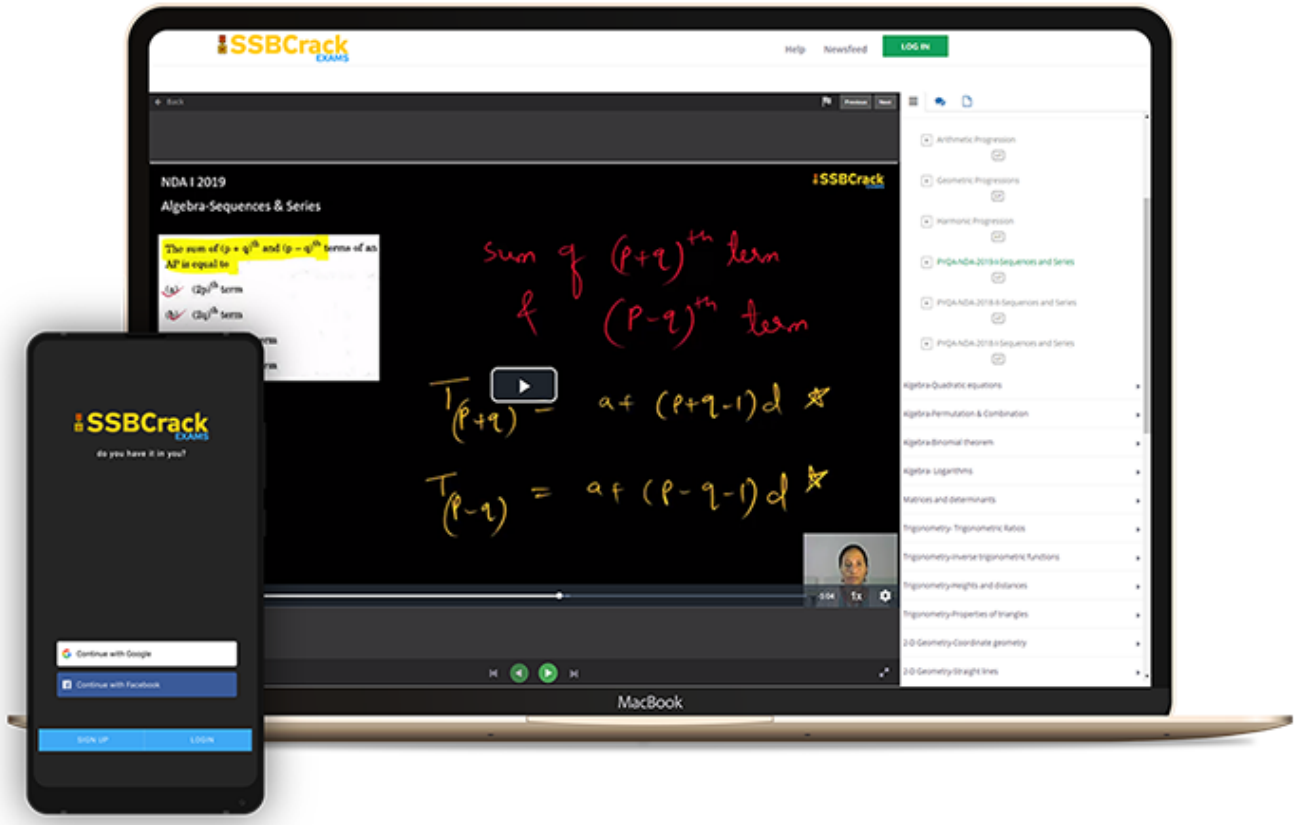


www.ssbcrackexams.com

**CODE: WARRIOR10**

get an extra 10% off on all courses

GET IT ON Google Play

Get it on Windows 10